Name: _____

Cross off the letter that does NOT belong.

C, J, D, M, E, F, P, F, S, G, V

Why does _____ not belong in the pattern?

Cross off the number that does NOT belong.

38, 42, 47, 53, 59, 60, 68, 77, 87, 98, 110

Why does _____ not belong in the pattern?

Name: _____

This puzzle has a large number in the middle, which is the sum of the four numbers that surround it.

Example:
6.8 + 14 + 4.2 + 2.8 = 27.8

Example:
2.8 + 14 + 4.2 + 5.6 = 26.6

Sample:

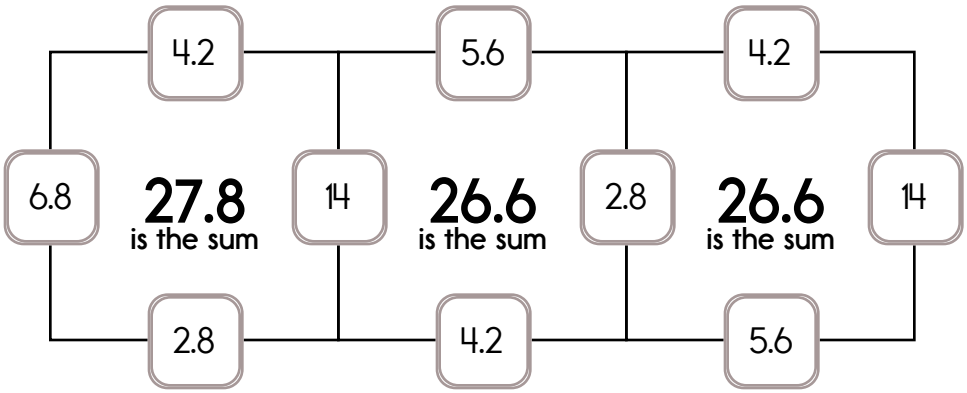

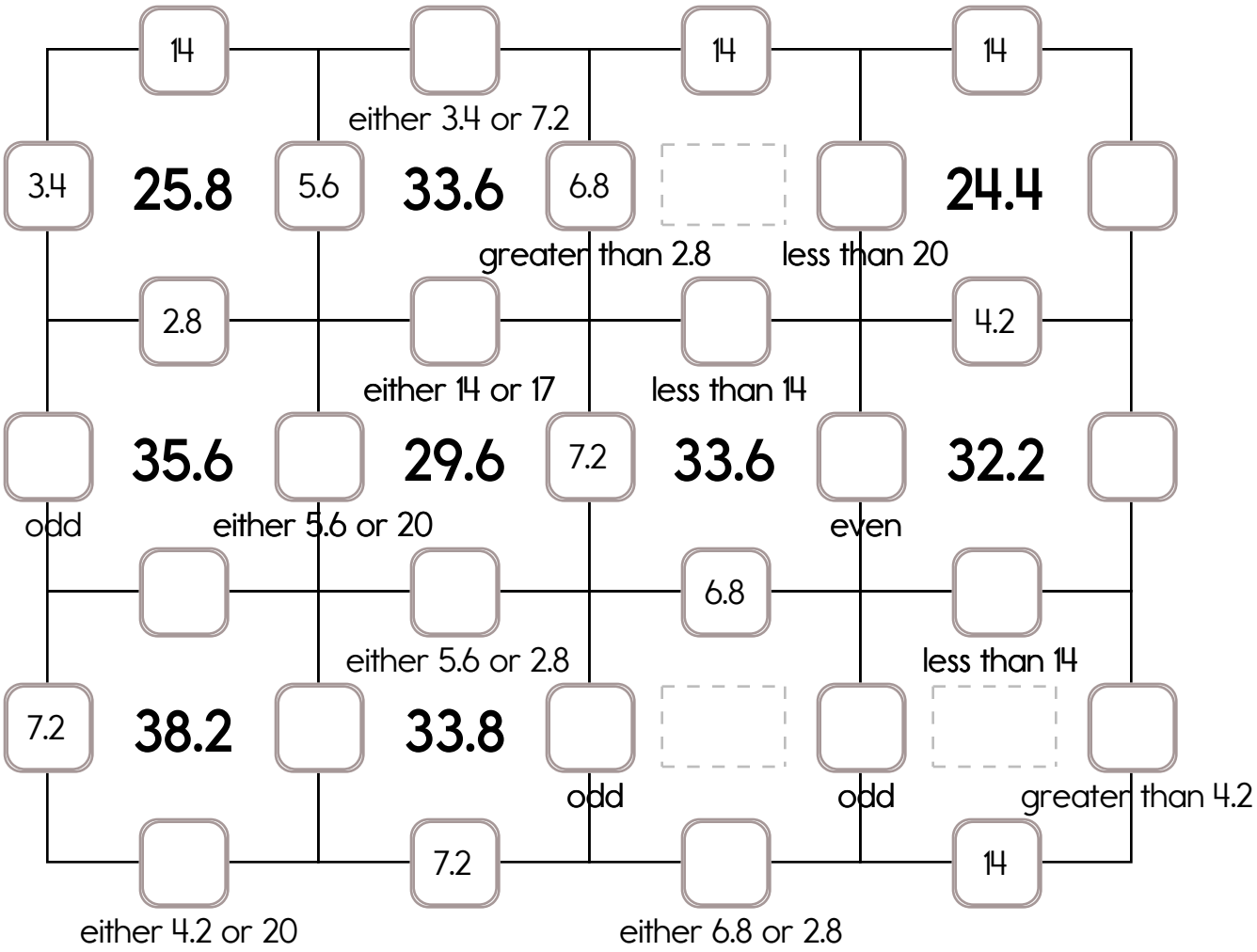

Fill in the missing numbers. How? The sum of the four surrounding numbers is in the center of each square.

Exactly one of the four numbers has to be one of these numbers: 14, 20, or 17.

The other three numbers have to all be DIFFERENT and must be from these: 6.8, 7.2, 5.6, 2.8, 4.2, or 3.4.

Name: _____

Fill in the missing numbers. How? The sum of the four surrounding numbers is in the center of each square.

Exactly one of the four numbers has to be one of these numbers: 28, 29, or 15.

The other three numbers have to all be DIFFERENT and must be from these: 0.8, 1.8, 2.6, 6.6, 8.2, 4.4, or 3.4.

	15		3.4				28	
					even			
3.4	23.6	4.4	24.6	15	33.2	8.2	42.2	
			greater than 2.6					odd
	0.8		1.8		3.4			
							even	
	27.4		22		21			8.2
greater than 2.6		less than 29		either 0.8 or 8.2				
	even		even		odd		either 0.8 or 6.6	
	39.6		42.6		41.8		38.2	
even		either 2.6 or 6.6				either 15 or 6.6		greater than 28
	even		either 6.6 or 15		less than 29		less than 15	
	40.4		40.8		43.4		38.2	
		odd		greater than 1.8		less than 15		either 29 or 3.4
			less than 3.4		odd		either 15 or 0.8	
	36.6		37.2					
odd		less than 8.2		greater than 6.6		even		
	even				odd			

Name: _____

There were 10 green lizards in the tree. Half of the lizards ran away. How many lizards are still in the tree?

Amanda has a garden. She planted 3 tomato plants. Each plant had 6 tomatoes. How many tomatoes were there in all?

April asked Gavin how many cows he saw. He said there were fewer than 18. There were more than 16. How many cows did Gavin see?

$$\begin{array}{r} 22 \\ 43 \\ +\ 21 \\ \hline \end{array}$$

Thirteen is an even number.

true false

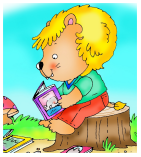

30 - 22 = _____

t	e	x	a	a	v	r	e	l	n
e	k	i	h	l	l	e	f	g	o
r	o	k	o	l	r	c	k	d	a
e	h	e	t	o	v	f	o	o	o
p	c	o	e	c	z	d	o	l	e
y	d	a	l	l	o	o	f	k	t
c	m	d	n	i	w	e	e	j	f
y	r	t	e	v	e	a	o	a	r

Look for these words BACKWARDS in the word search:

lady vote choke fool wind try

$$\begin{array}{r} 38 \\ +\ 93 \\ \hline \end{array} \qquad \begin{array}{r} 96 \\ +\ 30 \\ \hline \end{array} \qquad \begin{array}{r} 94 \\ +\ 24 \\ \hline \end{array}$$

Ms. Robinson has thirty-three lollipops. She gave nineteen to her students. How many lollipops does she have left?

400+7+40

83 - 8 = _____

Write the missing sign.

9 ___ 7 = 16

Name: _____

The students in Mr. White's class are making little bags of candy to give to the preschool students in the Little Steps program. They are putting five pieces of candy in each bag. They have twenty-one bags to fill. How many pieces of candy do they need to fill the bags?

Emily is showing her class how to do the Chicken Dance today. She even bought a beak to wear while she does the dance! The beak cost $1.55. She gave the clerk $5. How much change did she get?

Jacob said that he had more books than anyone in his class. Jack said that he had more books. Adam said that he had even more books. Jack has 22 books. Jacob has 2 more books than Jack. Adam has 8 fewer books than Jacob. How many books does Adam have?

$$\begin{array}{r} 47 \\ -\ 11 \\ \hline \end{array} \qquad \begin{array}{r} 81 \\ -\ 23 \\ \hline \end{array} \qquad \begin{array}{r} 94 \\ -\ 42 \\ \hline \end{array} \qquad \begin{array}{r} 77 \\ -\ 53 \\ \hline \end{array}$$

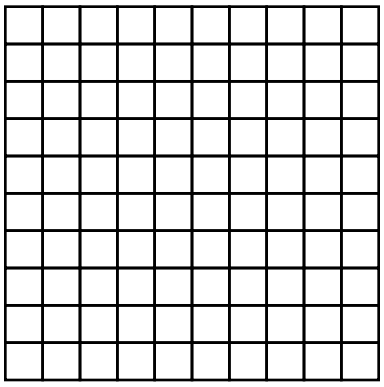

Color $\frac{50}{100}$.

Add the correct end punctuation for this sentence.

I can't believe I got first place in the competition

Mary and April ran a race. Mary came in fiftieth place. April was seven runners after Mary. Write the ordinal number for the place that April came in.

_____

$$\begin{array}{r} 22 \\ 53 \\ +\ 31 \\ \hline \end{array}$$

How many seconds are in two minutes?

_____

Add the correct end punctuation for this sentence.

Jen, please come inside now

Name: _____

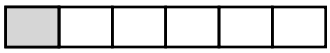

Write a fraction to represent what is shaded.

_____

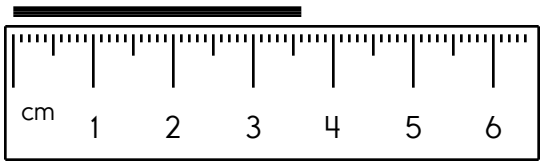

Write the length in centimeters.

_____

How many 9s are in 54?

_____

Do parallel lines intersect?

_____

Round to the nearest ten.

37,159 is rounded to _____

5,978 is rounded to _____

2,339 is rounded to _____

Which number is three hundred fifty-one?

1,530 351 315

3,501

- ○ pehne
- ○ pehnee
- ○ penny
- ○ peny

Write the number for one thousand, nine hundred eight.

_____

Round 582,647 to the nearest ten-thousand.

_____

If you add 8 to me, the sum is 59. What number am I?

_____

$$\begin{array}{r} 84 \\ -\ 47 \\ \hline \end{array}$$

Fill in the missing fraction.

$\frac{3}{9}$, _____ , $\frac{5}{9}$, $\frac{6}{9}$

Write + or - in the circles.

4 ◯ 3 ◯ 4 = 5 ◯ 2 ◯ 0

1 ◯ 9 ◯ 2 = 9 ◯ 10 ◯ 11

Name: _____

Can you draw ONE line going through ALL the circles? Your line can go left, right, up, or down. It cannot go diagonally. Your line cannot cross over any part of the line you have already drawn.
You MUST TURN in a BLACK circle. Do NOT TURN in a WHITE circle.

The first puzzle shows a correct line going through all the circles.

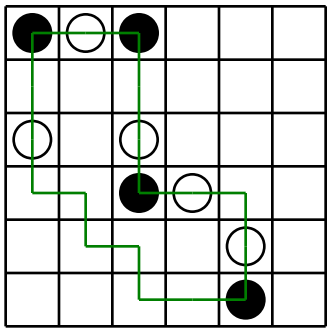

Example:

Finish the line:

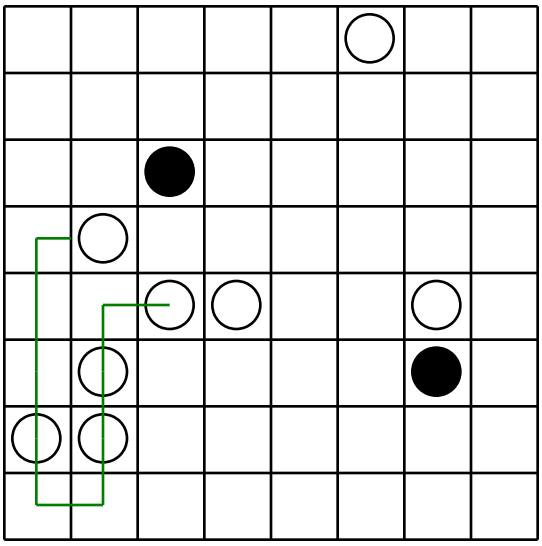

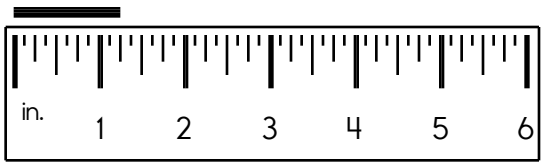

Write the length in inches.

_____

If b = 18, then what does b - 5 equal?

_____

$$\begin{array}{r} 5 \\ \times\ 3 \\ \hline \end{array}$$

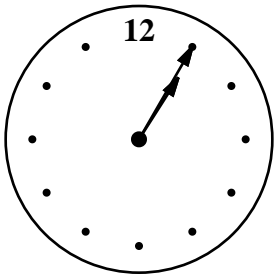

current time (pm)

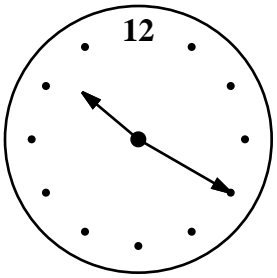

time party starts (pm)

How long until the party? _____

Write the ordinal number that comes after fifty-third.

_____

Name: _____

6,269 − 1,806	4,805 − 2,719	9,172 + 5,913	1,271 + 7,778
6,634 − 4,734	6,173 + 6,264	9,852 + 7,690	6,725 + 9,113
7,719 − 5,860	12,621 − 9,116	14,676 − 6,945	1,123 + 8,019
9,705 + 3,214	3,755 − 2,148	2,757 − 1,559	7,850 + 5,315
5,091 − 3,897	9,545 + 4,013	6,057 − 2,468	10,355 − 3,800
9,931 + 7,748	4,918 + 3,201	6,544 + 7,128	12,374 − 5,216
9,929 − 6,993	4,236 + 2,198	5,677 + 1,949	14,015 − 4,980

1
+ 7
□
+ 2
□
+ 3
13
+ □
18
+ □
20
+ □
28
+ 9
□
− 7
□
− 2
28
+ □
32
− □
23

Name: _____

2 • 8 • ÷ • 1 • 2 • 0 • 4 • 2 • = • 4 • = • 8 • 9 • ÷ • 8 • 6
3

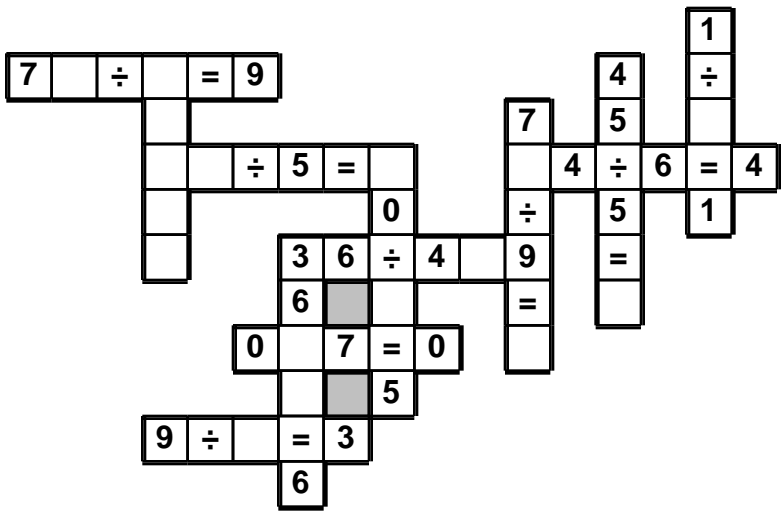

Use the pieces above to help you fill in the runaway math puzzle.

Which is smaller, $\frac{1}{4}$ or $\frac{2}{4}$?

_____

Write the correct symbol.

< = >

429 ◯ 439

$$\begin{array}{r} 40 \\ +\ 10 \\ \hline \end{array}$$

The sum of two whole numbers is twenty-five. The difference between the two numbers is five. What are these two numbers?

_____

The month before me has thirty-one days. The month after me has thirty days. What month am I?

August June

February March

Choose the answer that best completes the sentence.

You (can/must) catch a cold if your immune system is weak.

Is 24 smaller than 42?

_____

Name: _____

7) 35	5) 20	2) 16	7) 56
3) 15	3) 6	6) 48	4) 36
2) 14	8) 32	4) 24	4) 28

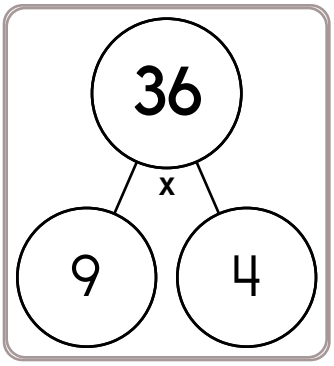

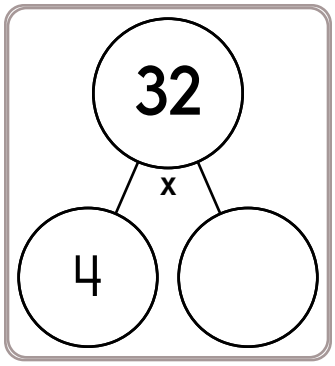

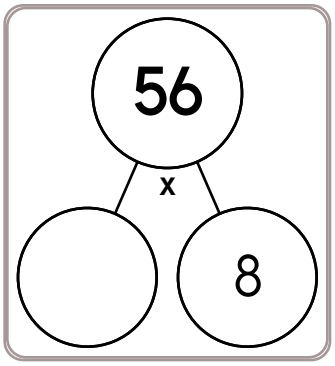

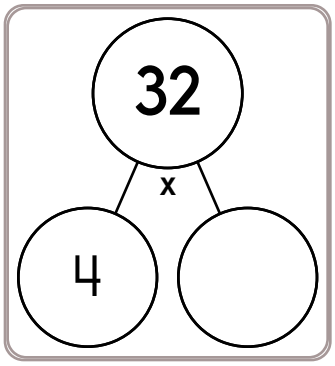

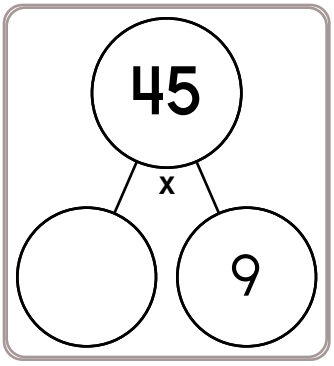

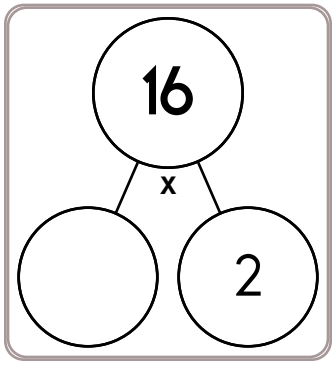

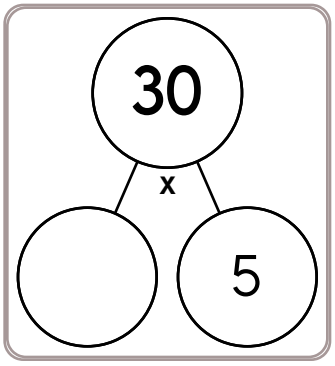

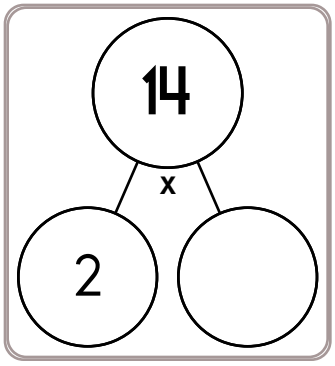

Name: _____

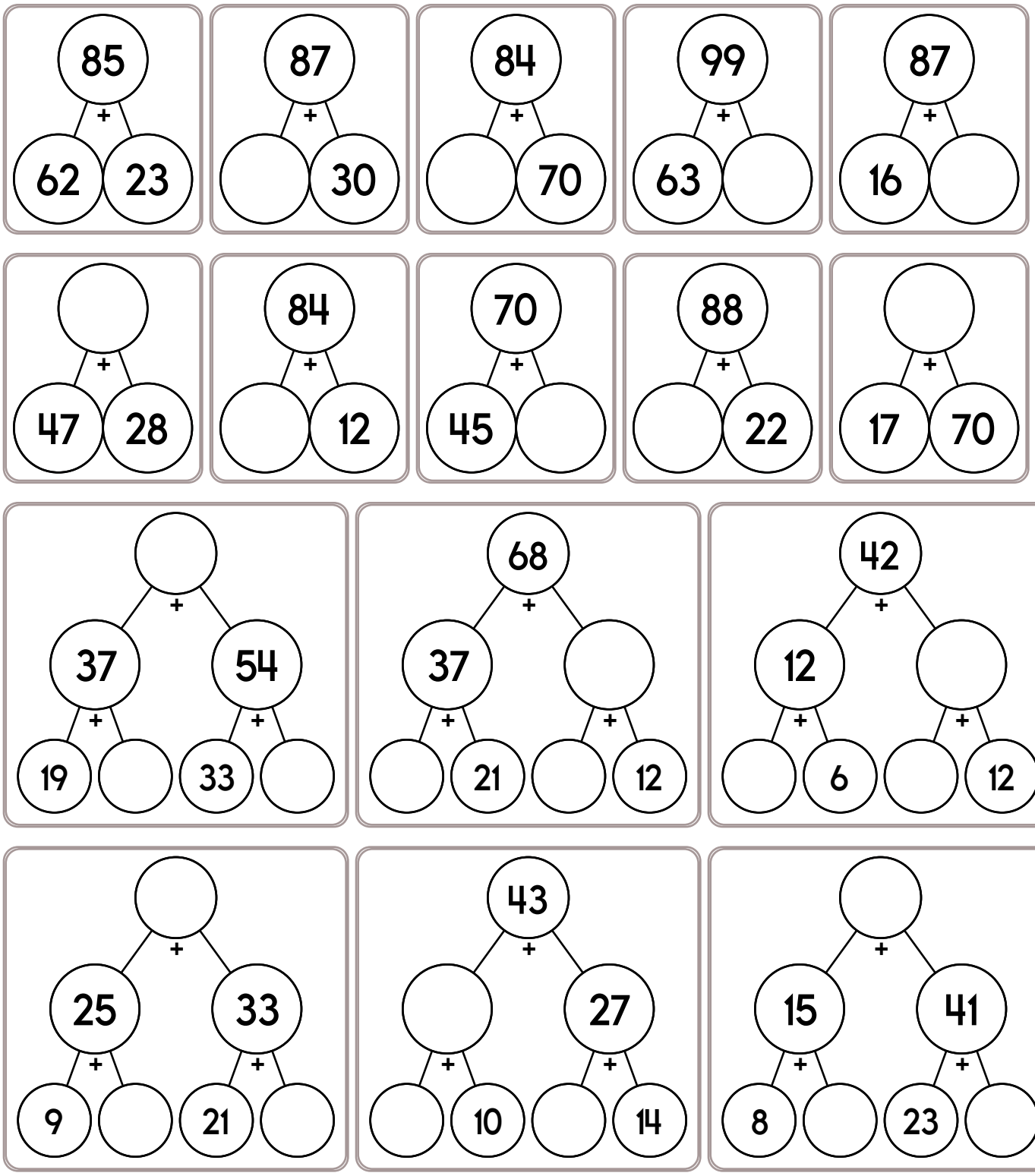

35 ÷ 5 =

Write the number that is one hundred less than 4,911.

6 - 4 + 5

Name: _____

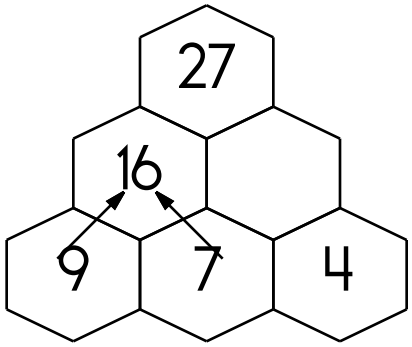

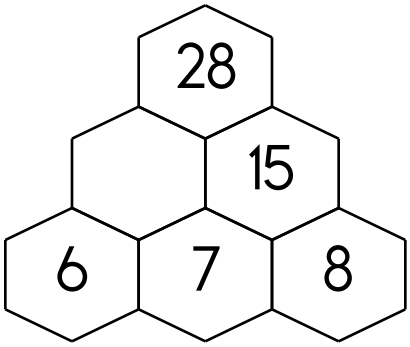

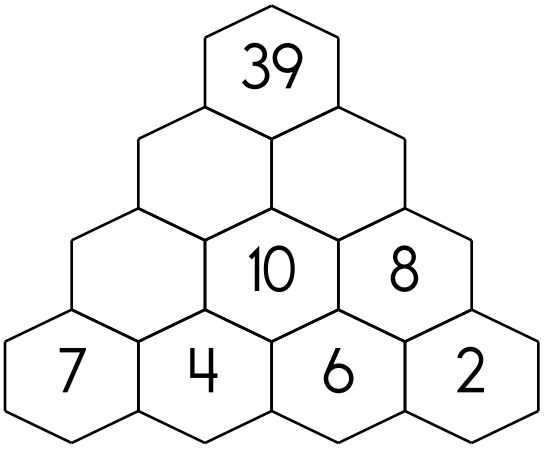

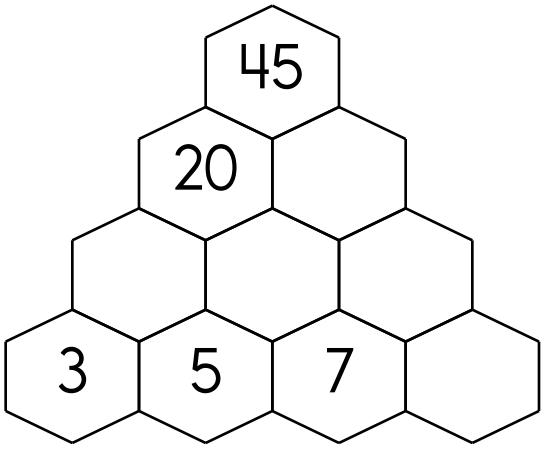

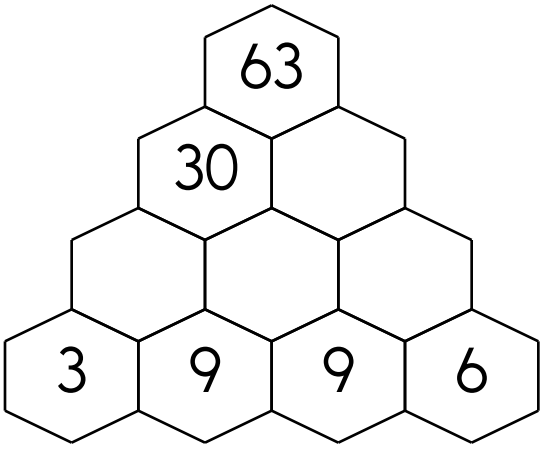

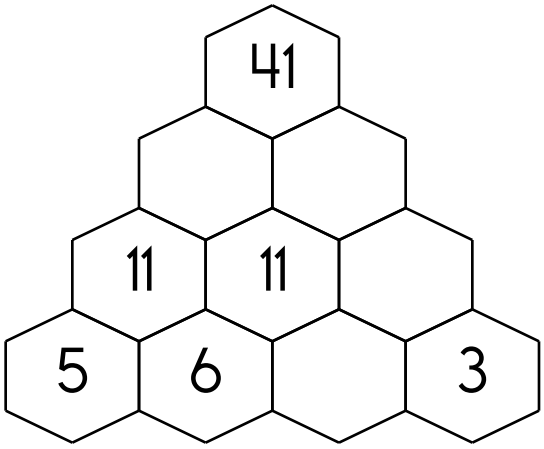

Fill in the blanks by adding the two numbers below each hexagon.

168 is how much more than 573?

Find the difference between 666 and 115.

Find the difference between 5040 and 203.

Name: _____

Each row, column, and box must have the numbers 1 through 6. The first box is done.

1	2	3			
5	4	6		2	1
3		2	4	6	
		5			6
4					

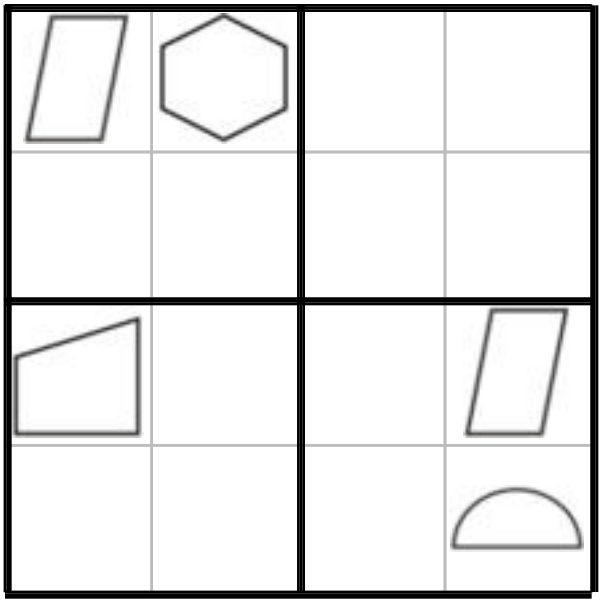

Each row, column, and box must have 4 different pictures.

Name: _____

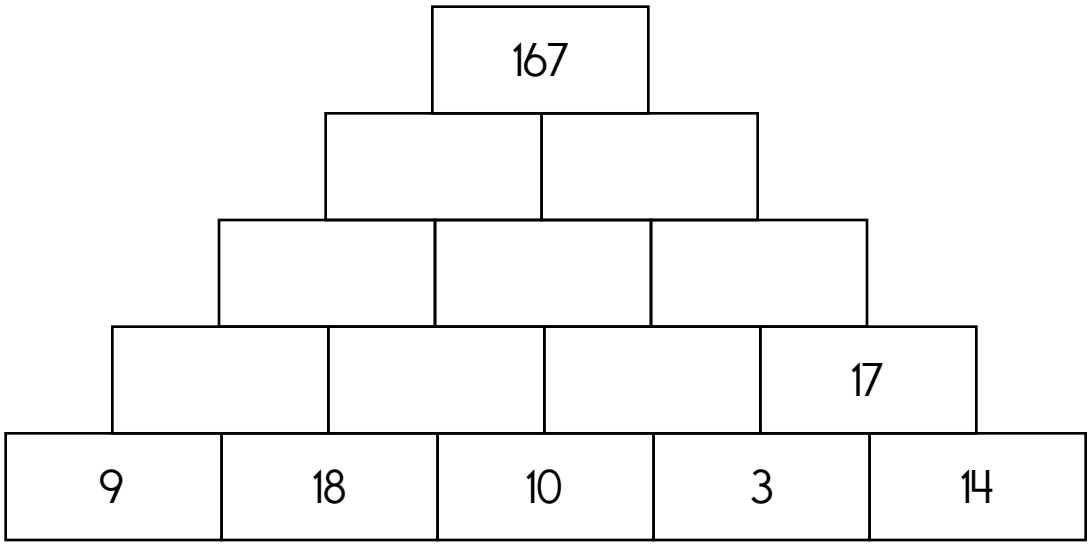

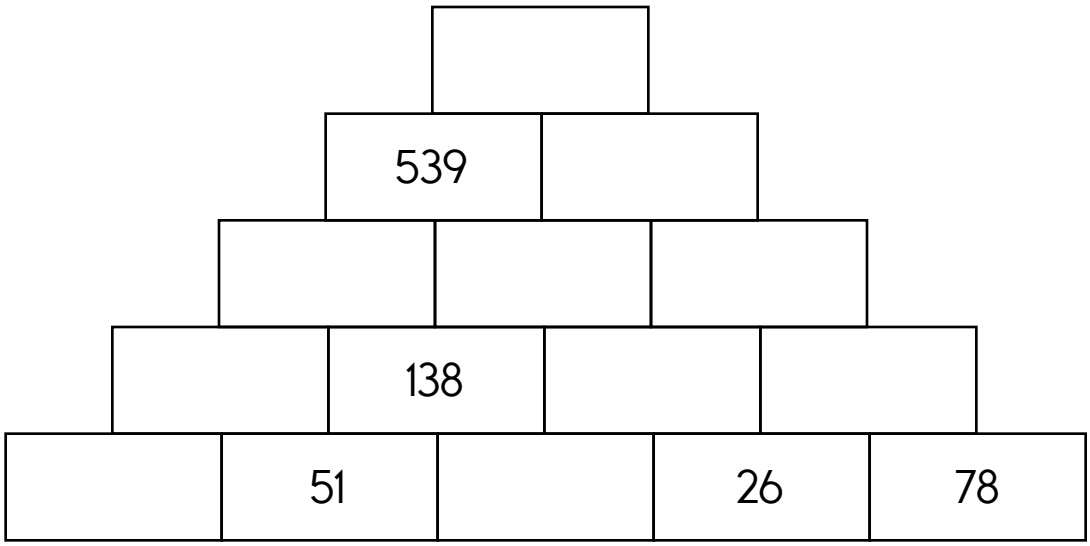

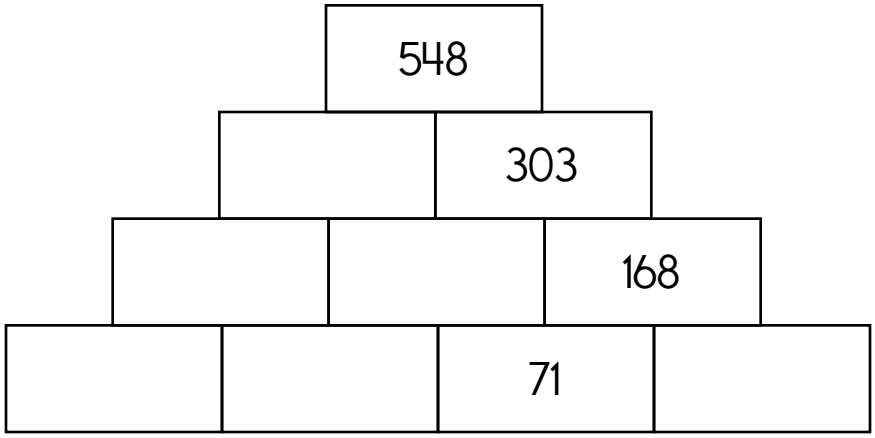

The block above is the sum of the two blocks below. Fill in the missing blocks.

Circle the correct answer.
I (have/halve) a surprise for you!

Name: _____

Draw a line to match each problem with the same answer.

82 + 86 + 79 =	27 + 23 + 39 =
18 + 39 + 36 =	65 + 53 + 43 =
35 + 19 + 39 =	59 + 46 + 64 =
45 + 63 + 53 =	67 + 49 + 53 =
95 + 78 + 74 =	36 + 16 + 37 =

Adam earns $20 an hour. He worked 5 hours. How much did he make?

How many total legs are on 15 elephants?

There are 4 groups of 5 rocks. How many rocks?

Write the number that has exactly 5 hundred thousands.

The number 56 is more than the number 8 by how much?

How much greater is 187 than 46?

Write a 3-digit even number.

Write the least possible 4-digit number without repeating any numbers.

368 + 6 =

Circle the largest number.

746	723	772
731	728	278

Name: _____

6 x 10 = 60

60 ÷ 6 = 10

7 x 2 = 14

14 ÷ ____ = ____

9 x 10 = 90

90 ÷ 9 = ____

2 x 8 = 16

____ ÷ 2 = ____

3 x 9 = 27

27 ÷ ____ = ____

12 x 7 = 84

84 ÷ ____ = ____

Write 284 in expanded notation.

_____

How many inches are in two feet?

_____

Would you use a ruler or a yardstick to measure the length of your shoes?

_____

$$\begin{array}{r} 6 \\ \times\ 4 \\ \hline \end{array}$$

$$\begin{array}{r} 5 \\ \times\ 1 \\ \hline \end{array}$$

20 is a multiple of 5 and 4.

24 is a multiple of _____ and _____.

24 is a multiple of _____ and _____.

42 is a multiple of _____ and _____.

30 is a multiple of _____ and _____.

30 is a multiple of _____ and _____.

In the number 352,947, what digit is in the thousands place?

_____

2 x 5 = _____

1 x 4 = _____

$$\begin{array}{r} 30 \\ -\ 10 \\ \hline \end{array}$$

Name: _____

Can you draw ONE line going through ALL the circles? Your line can go left, right, up, or down. It cannot go diagonally. Your line cannot cross over any part of the line you have already drawn.
You MUST TURN in a BLACK circle. Do NOT TURN in a WHITE circle.

The first puzzle shows a correct line going through all the circles.

Example:

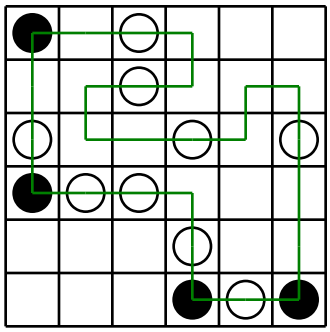

Finish the line:

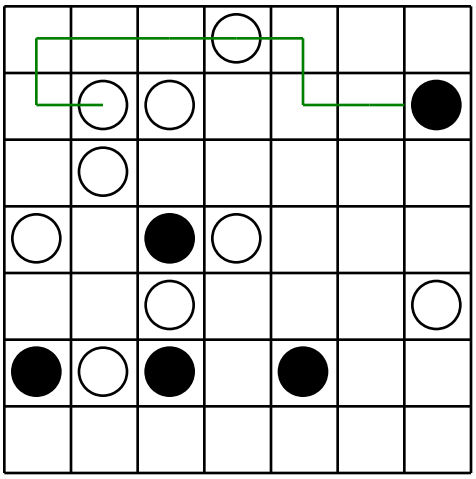

Circle the even numbers.

46	41	73	108
29	28	68	22
48	52	25	125

What is the value of the 4 in 42?

_____

$$\begin{array}{r} 26 \\ +\ 83 \\ \hline \end{array}$$

What Are You Wearing?

Long sleeve t-shirt	3
Short sleeve t-shirt	9
Sweatshirt	4

How many total students wore t-shirts?

_____

How many students wore sweatshirts?

_____

The factors of 12 are ____ ____ 3 ____ ____ 12

38 - 30 = _____

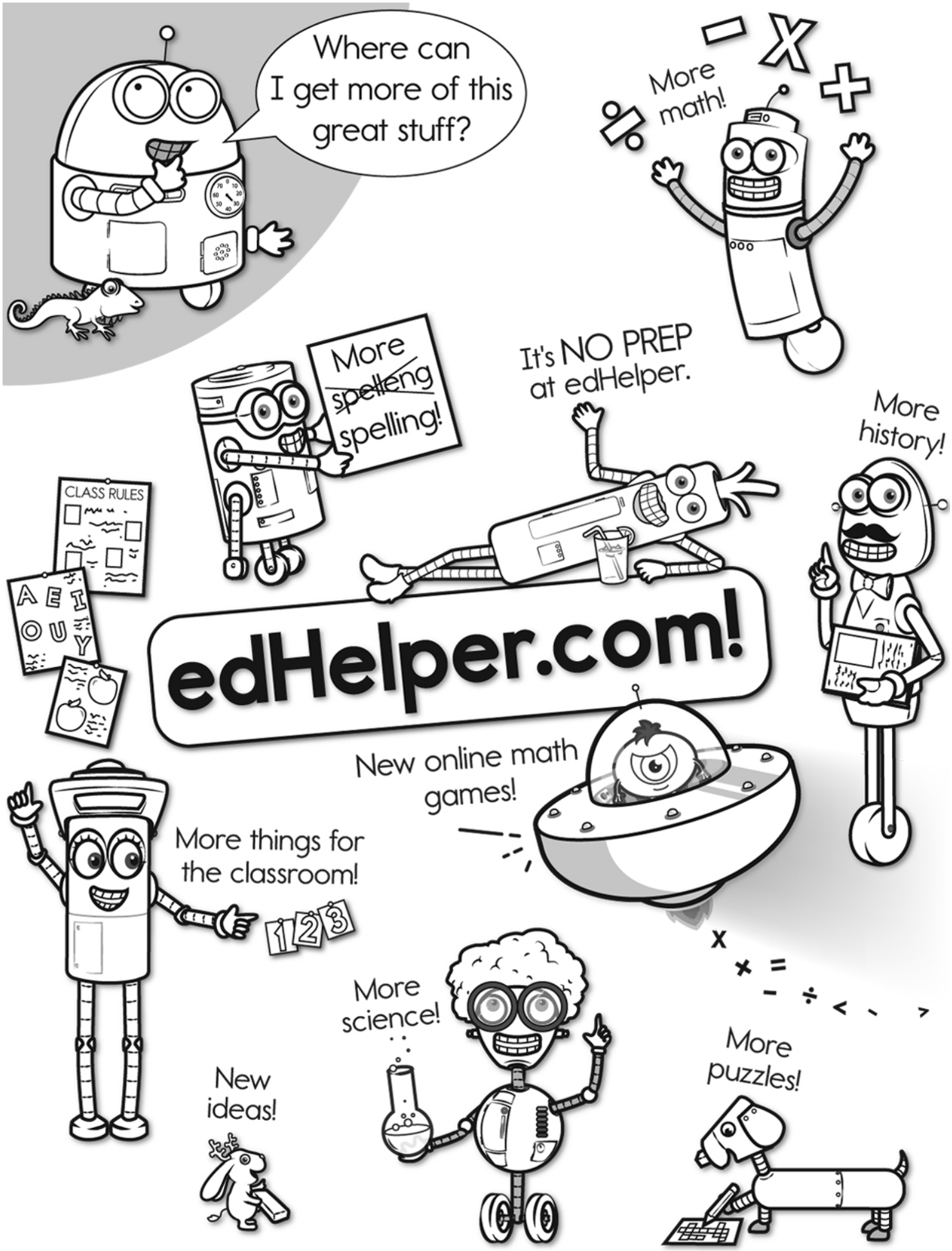
Where can I get more of this great stuff?
More math!
More spelleng spelling!
It's NO PREP at edHelper.
More history!
CLASS RULES
A E I O U Y
edHelper.com!
New online math games!
More things for the classroom!
1 2 3
More science!
More puzzles!
New ideas!

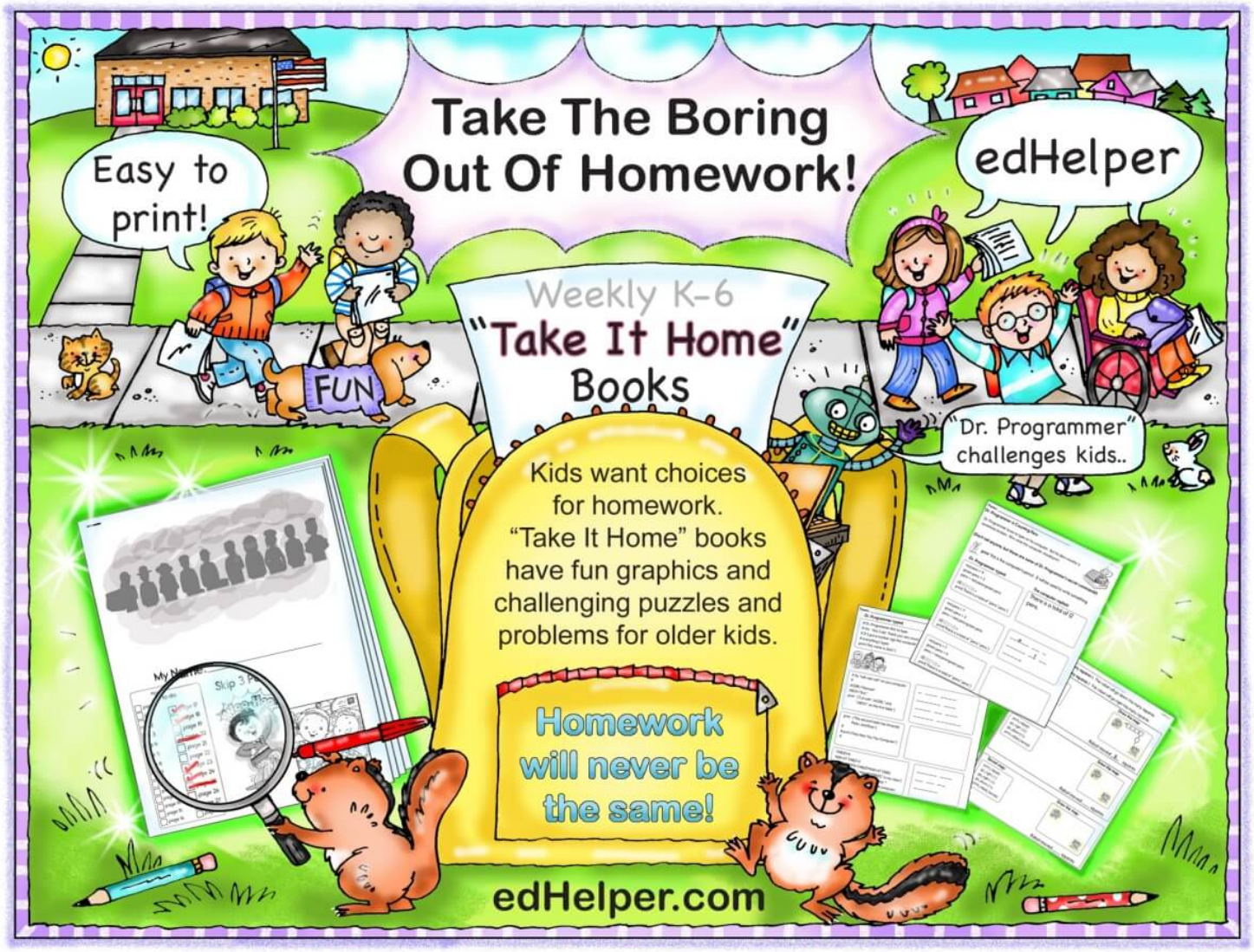
Take The Boring Out Of Homework!
Easy to print!
edHelper
Weekly K-6
"Take It Home" Books
FUN
"Dr. Programmer" challenges kids..
Kids want choices for homework. "Take It Home" books have fun graphics and challenging puzzles and problems for older kids.
Homework will never be the same!
edHelper.com