Name: _____

Ready to make equations? There is a missing equation in each box.
Circle the numbers once you find it!

A

59	13	81
14	68	43
20	96	58

Find a subtraction fact.

B

20	8	90
47	43	50
80	59	84

Find a subtraction fact.

C

60	88	87
61	99	92
28	17	16

Find a subtraction fact.

Equations:
Write the equation facts you found.

A	81	-	13	=	68
B	90	-		=	
C		-		=	60

5 + 4 + 12

The number 83 is more than the number 6 by how much?

You have a playdate in 300 minutes. How many hours is that?

A book has 4 pages. Each page has 12 dimes. How many dimes in the book?

triple 42 =

What is the sum of 5 and 59?

Name: _____

X		3	3	3			
	___ x ___	___ x 3	___ x 3	___ x 3	63 ___ x ___	___ x ___	27 ___ x ___
5	35 5 x ___	5 x 3	5 x 3	15 5 x 3	5 x ___	5 x ___	5 x ___
	___ x ___	___ x 3	24 ___ x 3	___ x 3	___ x ___	___ x ___	___ x ___
2	2 x ___	2 x 3	2 x 3	2 x 3	14 2 x ___	2 x ___	2 x ___
8	8 x ___	8 x 3	8 x 3	8 x 3	8 x ___	72 8 x ___	8 x ___
	___ x ___	___ x 3	15 ___ x 3	15 ___ x 3	___ x ___	___ x ___	___ x ___
	___ x ___	18 ___ x 3	___ x 3	___ x 3	___ x ___	___ x ___	___ x ___
	___ x ___	___ x 3	___ x 3	___ x 3	___ x ___	54 ___ x ___	___ x ___

Color in $\frac{1}{2}$ of the rectangle.

What is the value of the BIG digit?

85**8**,233,834

_____

5) 40

word root **post** can mean **after** **postscript**

Name: _____

Erin bought paper streamers for Blah Buster Day. Each streamer was $2\frac{3}{4}$ meters long. How many centimeters long was each streamer?

For the summer program 156 children came to the park. They were divided into 6 groups. How many children were in each group?

Robot April likes to be tricked. Show at least 5 different ways to make 6,500. One of your ways should be WRONG to trick Robot April.

Jack tried to write out the number for 2,074,900. He wrote two billion seventy-four million nine hundred thousand. Is anything wrong?

Name: _____

Get a fidget spinner! Spin it.

I needed to spin _____ time(s) to finish.

2 x 8 x 8 = _____

12 + 8 - 10 = _____

5 - 1 x 4 + 4 - 5 = _____

3 + 3 x 4 = _____

2 + 5 x 3 + (5 + 1) = _____

7 + 3 x 12 = _____

5 x (3 x 1) = _____

(12 x 3) + 1 = _____

8 - 1 + 54 ÷ 9 = _____

5 + 6 + 4 - 4 = _____

9 - 1 + 1 - 8 = _____

(2 + 2) x 6 = _____

6 x 3 - 1 = _____

9 + 7 + 3 = _____

1 x 9 x 7 = _____

7 x 11 + 4 = _____

4 x 4 + (9 x 7 - 4) = _____

(8 - 1) + 5 = _____

7 x 2 - 1 - 4 - 7 = _____

3 x 8 + 2 = _____

4 + (4 x 3) - 5 = _____

(11 + 10) - 9 = _____

4 x (1 + 3) = _____

4 + 6 - 7 = _____

4 x 6 + 42 ÷ 6 + 9 = _____

(5 + 10) x 9 = _____

9 x (7 + 3) = _____

3 + 2 x 8 = _____

1 x 8 - 3 + 9 = _____

2 x 1 + 10 = _____

8 + 4 x 7 = _____

6 x 3 - 9 = _____

7 x 7 - (7 + 5 x 3) = _____

(4 + 7) - 5 = _____

Name: _____

Justin has saved 3 dimes and 4 nickels to buy a notebook. What fraction of a dollar has he saved?

Ms. Smith went to the store to buy fruit. She wanted to make a salad for the picnic. She bought 2.4 pounds of bananas, 2.5 pounds of sugar, 3.5 pounds of hot dogs, 2.1 pounds of strawberries, 3.2 pounds of oranges, and 4.3 pounds of ground beef. How many pounds of fruit did she buy?

Holly is having a bad day. Her best friend moved to another city. Now it will take Holly 2 hours and 20 minutes to get to her friend's house. How many minutes will it take to get to her friend's house?

In the number 683,249, what digit is in the ten-thousands place?

_____

What are the first four multiples of 9?

_____

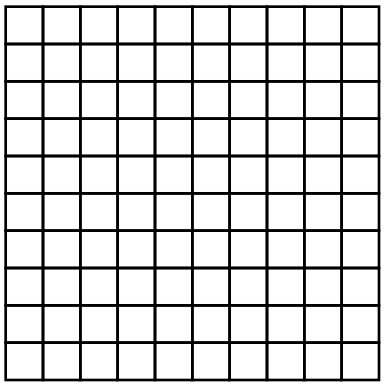

Color 0.57.

How many gallons are equal to 72 pints?

_____

What is the mode of these numbers?

24, 23, 29, 22, 29, 29, 21, 28, 29

_____

- ○ choose
- ○ choosi
- ○ coose
- ○ choz

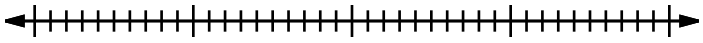

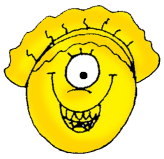

Locate where to put the number 395,000 and label the point M.

Name: _____

The vowels are missing in the word search.
Fill in the missing vowels and circle the words.

T		R	R		B	L		R	T
	M	P		R	T		N	T	F
C	G	G			S		R	W	L
	X		R	C		S			
	N	D		S	T	R	Y	V	N
			N	J		Y	J		C
J		N	S		R		D	S	H
S		F	F		C			N	T
L	N	N		S	T	L		T	L
W	H	O	L	E	R		L		R

SUFFICIENT • RULER • ENJOY
TERRIBLE • FLINCH • GOOSE
EXERCISE • WAVE • INDUSTRY
IMPORTANT • INSURE • NESTLE
WHOLE

$3\overline{)27}$ $8\overline{)72}$

Robert bought a chocolate football. It cost sixty-one cents. He gave the clerk a dollar. How much money did Robert get back?

Mr. Moore gave each of his 4 children 28 pennies. How many pennies did he give his children in all?

This is the look at one cube that is turned around a few times.

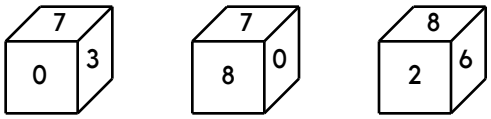

This pattern can be folded into the cube. Fill in the missing boxes.

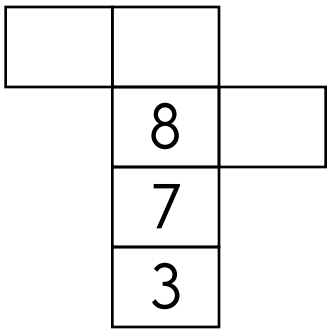

If there are two yellow marbles and five green marbles in a box, what is the probability that you will pick out a yellow one with your eyes shut?

_____

$$\begin{array}{r} 83 \\ -\ 42 \\ \hline \end{array}$$

word root **sect** can mean **cut** **dissect, intersect, intersection**

Name: _____

If you add 9 to me, the sum is 46. What number am I?

_____

What are 100 tens equal to?

_____

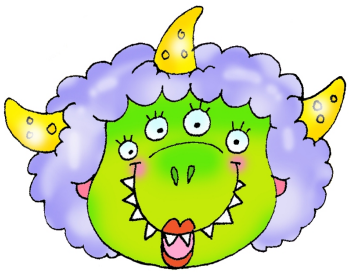

If ☐ = 9, then 11 - ☐ = _____

$$\begin{array}{r} 9 \\ \times\ 6 \\ \hline \end{array}$$

$$\begin{array}{r} 4 \\ \times\ 9 \\ \hline \end{array}$$

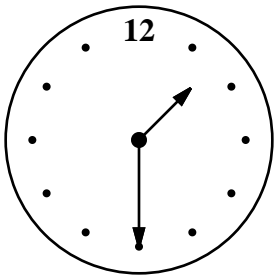

current time (pm)

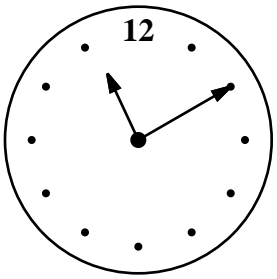

time party starts (pm)

How long until the party? _____

98 - 71 = _____

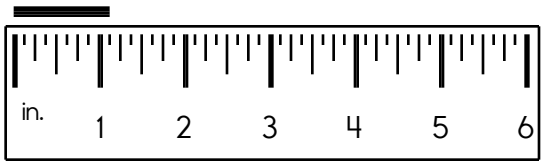

Write the length in inches.

_____

How many 5s are in 30?

_____

If you take 36 away from me, the difference is 46. What number am I?

_____

8) 32

7) 42

List the first four multiples of 10.

_____ _____ _____ _____

Is 13 prime or composite?

_____

2 x 8 = _____

3 x 6 = _____

2 x 5 = _____

5 x 3 = _____

$$\begin{array}{r} 4 \\ \times\ 3 \\ \hline \end{array}$$

word root **mar** can mean **sea** **submarine, marina**

Name: _____

778 − 389	1,410 − 589	1,348 − 538	985 + 315	209 + 697
282 + 545	811 + 587	1,328 − 344	506 + 523	1,642 − 766
1,557 − 798	325 + 565	320 + 965	851 − 399	862 + 430
997 − 272	748 − 369	171 + 536	1,602 − 738	754 − 231
1,137 − 515	890 + 648	916 + 530	909 + 894	809 − 525
1,401 − 814	837 + 796	599 + 713	571 + 604	717 − 329
1,573 − 767	678 + 690	1,296 − 441	372 + 591	969 + 207

3 + 3 = ☐

☐ + 4

8 + ☐ = 18

☐ + 20

28 + ☐ = 4

☐ − 6

26 − ☐ = 19

☐ + 25

29 − ☐ = 26

Name: _____

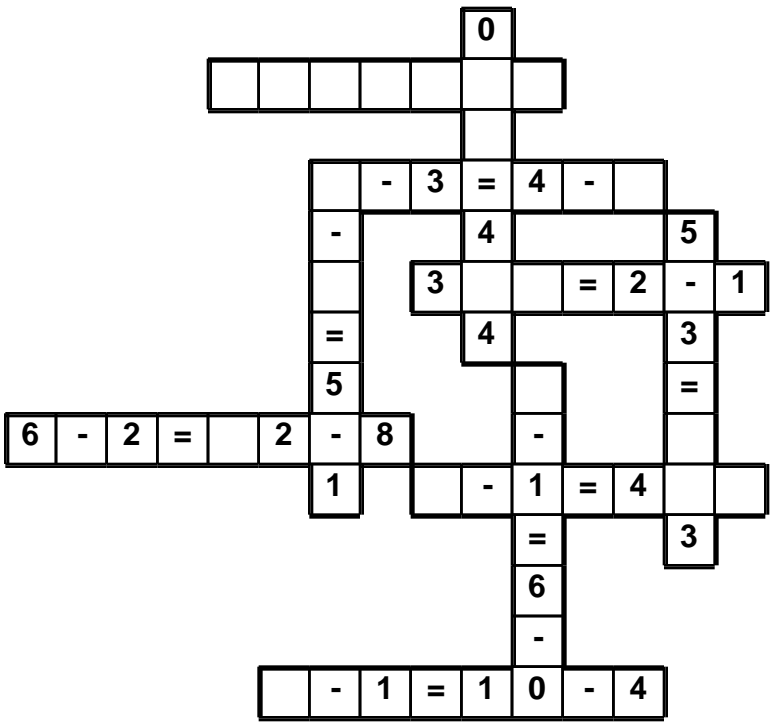

2 • - • 2 • = • 9 • - • 9 • 0 • 4 • 3 • 0 • - • 2 • 7 • 1 • 5
3 • - • 2 • 7

Use the pieces above to help you fill in the runaway math puzzle.

Do you use A.M. or P.M. to write the time you eat dinner?

_____

Which is smaller, $\frac{3}{4}$ or $\frac{1}{5}$?

_____

$$\begin{array}{r} 24 \\ 53 \\ +\ 11 \\ \hline \end{array}$$

There are seven cars parked in a row exactly the same distance from each other. The first car is 40 inches from the second car. The first car is 80 inches from the third car. How far is the fifth car from the second car?

_____

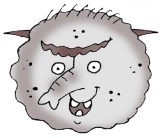

Make a pattern.
Start with 52.
Add 12.

_____ , _____ , _____ , _____ , _____ , _____

word root **viv** can mean **life** **vivacious, vivid**

Name: _____

Get a fidget spinner! Spin it.

I needed to spin _____ time(s) to finish.

Write the number that is one hundred less than 6,036.	42 ÷ 7 = 6	Is 13 a composite or a prime number?
Write the first 6 multiples of 7.	2, 2, 12, 16, 22, 30, 32, _____, 42, 58, 52, 72	H, L, I, _____, J, N, K, O, L, P, M, Q
How many minutes are there from 2:15 p.m. until 3:00 p.m.?	Draw a small clock that shows 20 minutes to 6:00.	Write a 4-digit even number.
Find the product of 9 and 4.	20 ÷ 4 =	Write the number that has exactly 5 ten thousands.

Name: _____

84 = 12 x 7	___ = 10 x 9	___ = 12 x 8	___ = 10 x 5	___ = 7 x 6
63 = 7 x ___	63 = ___ x 9	___ = 8 x 6	___ = 6 x 8	55 = ___ x 5
54 = ___ x 9	54 = 9 x ___	96 = ___ x 8	45 = ___ x 9	72 = ___ x 8
64 = 8 x ___	64 = 8 x ___	99 = 11 x ___	___ = 9 x 7	70 = 10 x ___

If you exchange 60 dimes for dollars, then how many dollars would you get?

36 ÷ ____ = 9

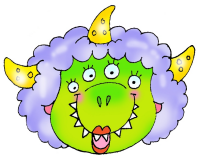

What number is halfway between 0 and 22?

Name: _____

42 - 23 = _____

71 - 44 = _____

```
  25,461
+ 83,674
```

```
  38,005
+ 48,653
```

9,805 - 6,339 = _____

2,328 + 8,790 = _____

27 + 7 = _____

8 + 5 + 8 = _____

```
  8,796
- 7,012
```

```
  4,996
- 4,419
```

```
  64
- 22
```

```
  22
+
  64
```

11 - 8 = _____

8 + _____ = 11

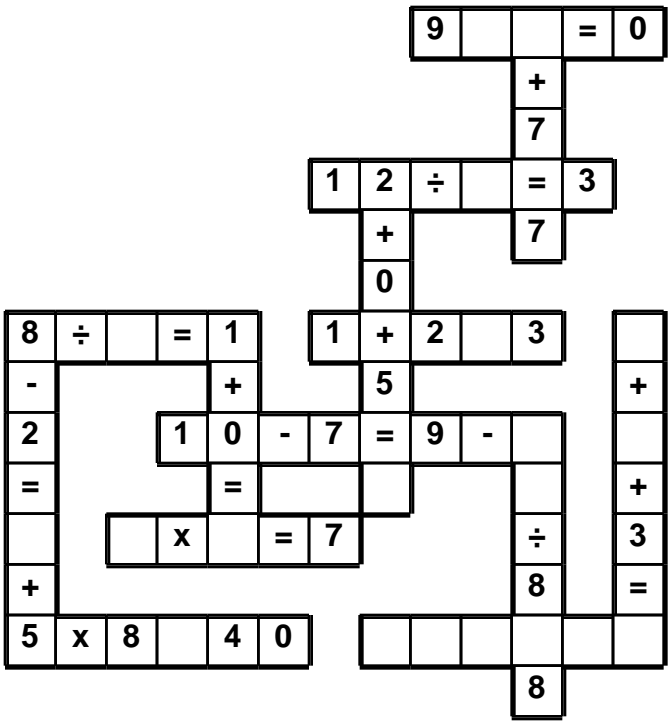

x • 0 • 4 • 8 • = • 0 • 6 • 2 • 7 • 4 • 1 • 7 • 1 • = • 7 • x
5 • = • 3 • 5

Use the pieces above to help you fill in the runaway math puzzle.

Name: _____

53 - 16 = _____

Circle each equal to 12.

3 x 4	2 x 6	9 x 8
4 x 3	6 x 2	5 + 7

5 + 15 = _____

_____ - 15 = 5

985 + 405 = _____

38 - 2 = _____

6 x 10 = _____

6 ÷ 3 = _____

13	16	22
- 8	- 7	- 5

7
+ 9
[ ]

[ ]
- 7
9

Write how many should go into each box.

Put 132 toys into 12 boxes. 11 toys per box

Put 54 toys into 6 boxes. _____

Put 81 toys into 9 boxes. _____

Put 12 toys into 2 boxes. _____

Put 28 toys into 4 boxes. _____

Put 45 toys into 5 boxes. _____

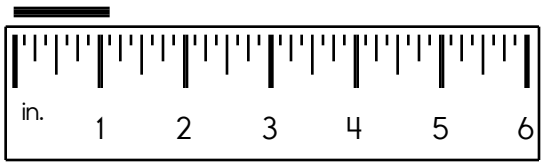

Write the length in inches.

_____

Which is smaller, $\frac{2}{3}$ or $\frac{3}{6}$?

_____

Emily likes to read. She is reading a book about President Lincoln. She reads 12 pages in an hour. Based on this rate, how many pages does she read in 3 hours?

One package of bologna costs $2.30. How much will 7 packages cost?

Name: _____

Fill in the missing numbers.
Only rule - The same number CAN NOT be next to each other, in ANY direction.

Dark lines surround a block. Numbers to use in a block:
A block with 1 space has to be the number 1.
A block with 2 spaces must have the numbers 1 and 2.
A block with 3 spaces must have the numbers 1, 2, and 3.
A block with 4 spaces must have the numbers 1, 2, 3, and 4.

4	1	4	3	2	1
2	3	2	1	4	3
4	1				
2	3	2	1	4	3

An entire block with 4 spaces is blank. Since the block is 4 spaces it uses the numbers 1-4.

2 4 1 3

1	2	1	3		
4	3	4	2		
1	2	1	3	1	2

An entire block with 4 spaces is blank. Since the block is 4 spaces it uses the numbers 1-4.

2 1 4 3

2	1		3	4	3
4	3	2			
	1	4		4	3
	3	2	1	2	

Hint - These numbers are missing:

1 2 3 4 2 1 4 1

	2	1	2	1	
3		3		3	4
	2	1	2	1	2
4		4		4	

Hint - These numbers are missing:

3 1 3 4 4 1 3 2

Name: _____

Fill in the missing numbers.

Only rule - The same number CAN NOT be next to each other, in ANY direction.

1	4		2	1		1
	2	1		3	4	3
1	4		2	1		1

Hint - These numbers are missing:

2 3 3 4 3 2

		2	4	2		1
2	4	1				
	3	2	4		3	1

Hint - These numbers are missing:

3 2 1 3 2 4 3 1 1

2	1				1
		3	4	3	
1	2			1	
4	3	4		4	3
	1	2			1

1			2		2
4			3		3
	1	2		2	
4	3		3		3
1		1		1	2

$$\begin{array}{r} 79 \\ +\ 34 \\ \hline \end{array}$$

6 + 2 + 9 + 7 =

$$\begin{array}{r} 595 \\ -\ 594 \\ \hline \end{array}$$

Name: _____

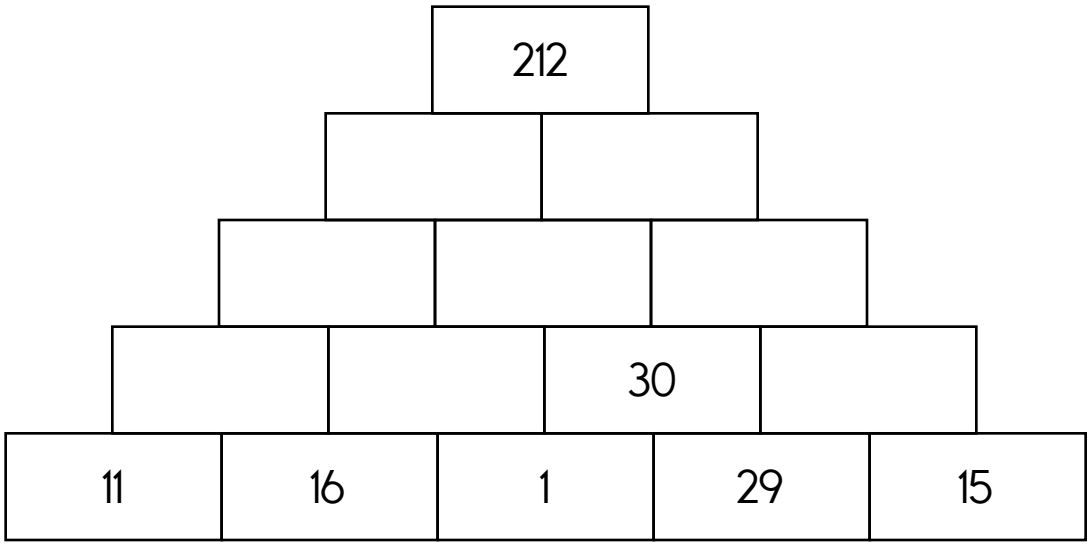

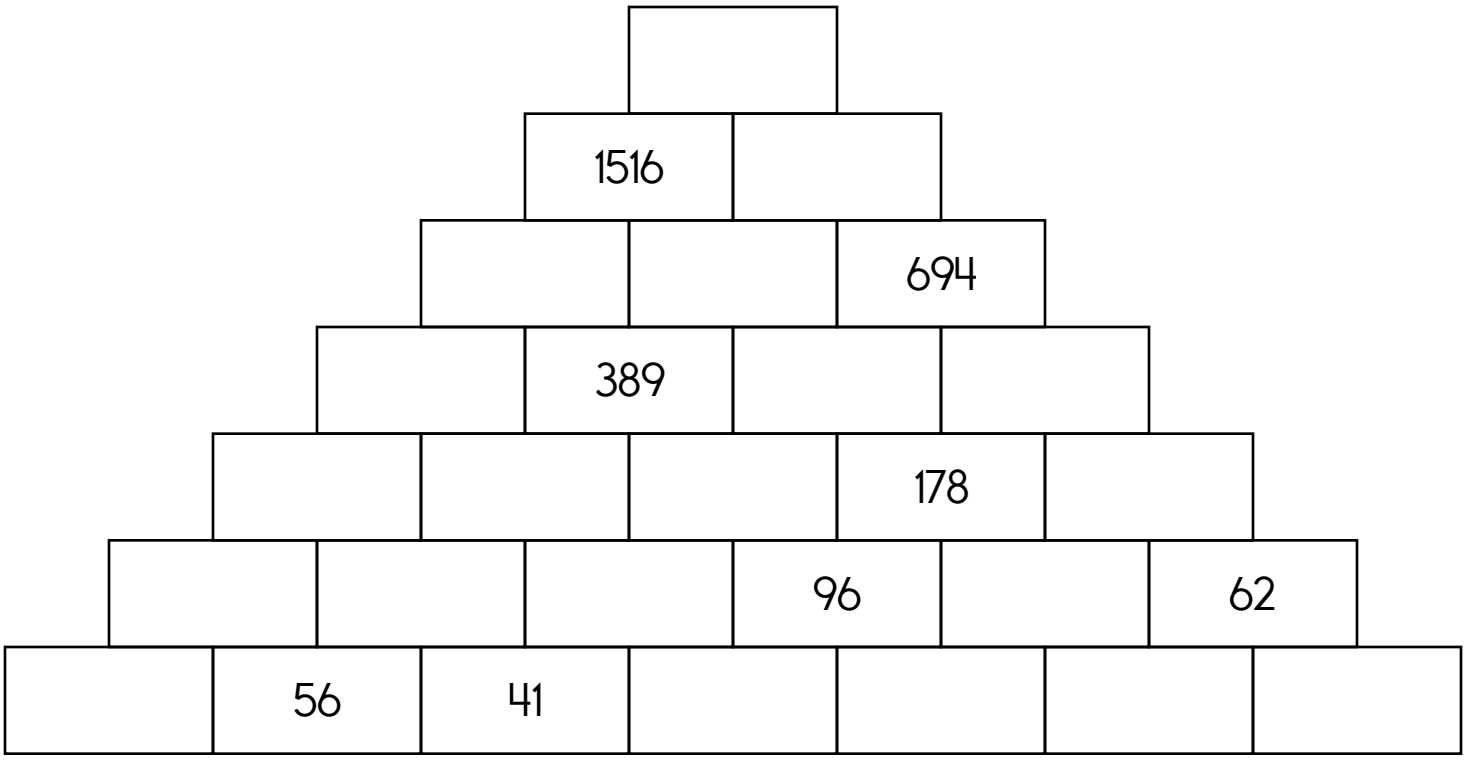

The block above is the sum of the two blocks below. Fill in the missing blocks.

Write as a decimal.
Eighteen and three hundredths

Write as a decimal.

$5\frac{8}{10}$

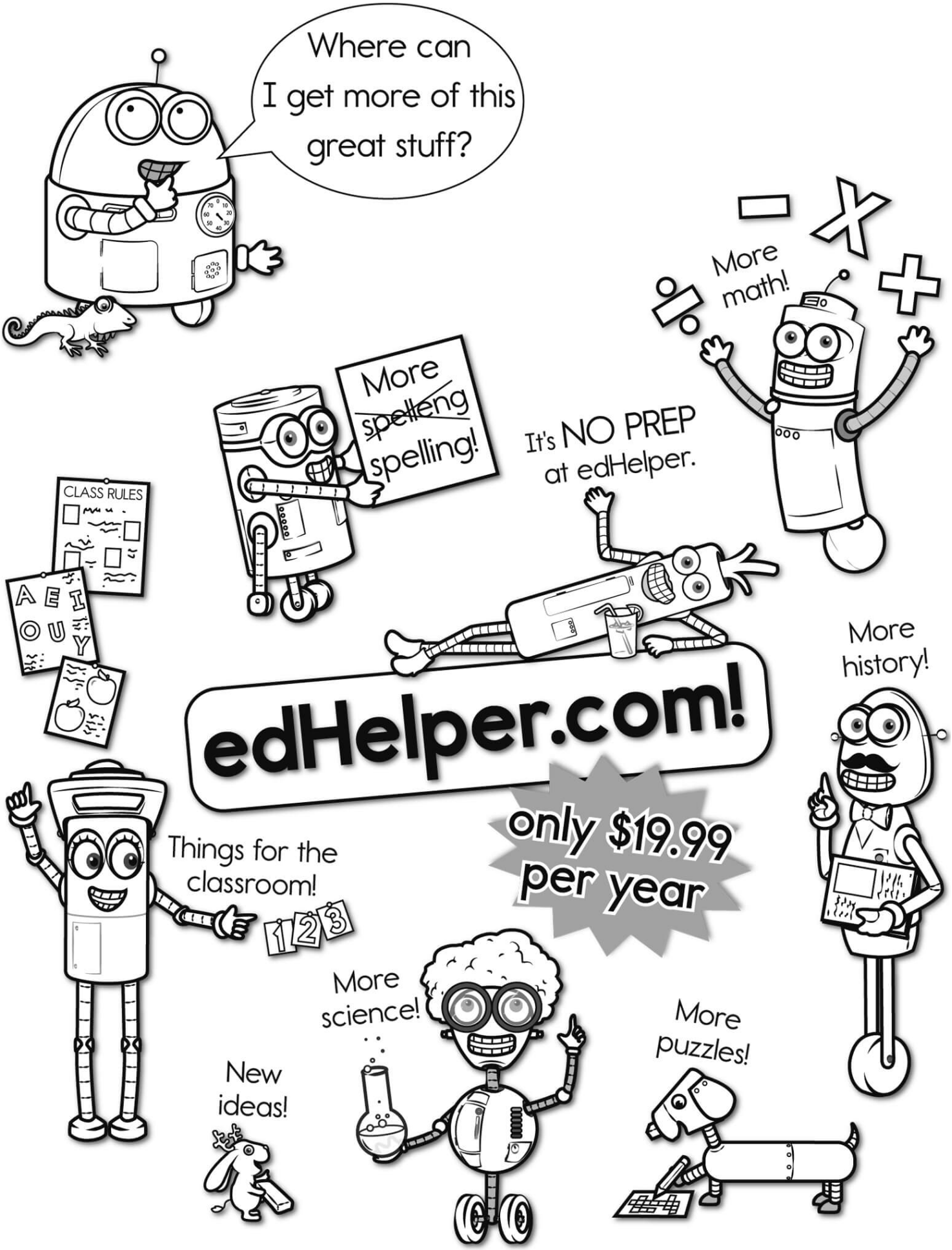

Write as a decimal.

$\frac{2}{10}$

Where can I get more of this great stuff?
More math!
More spelling!
It's NO PREP at edHelper.
CLASS RULES
A E I O U Y
edHelper.com!
only $19.99 per year
More history!
Things for the classroom!
1 2 3
More science!
More puzzles!
New ideas!

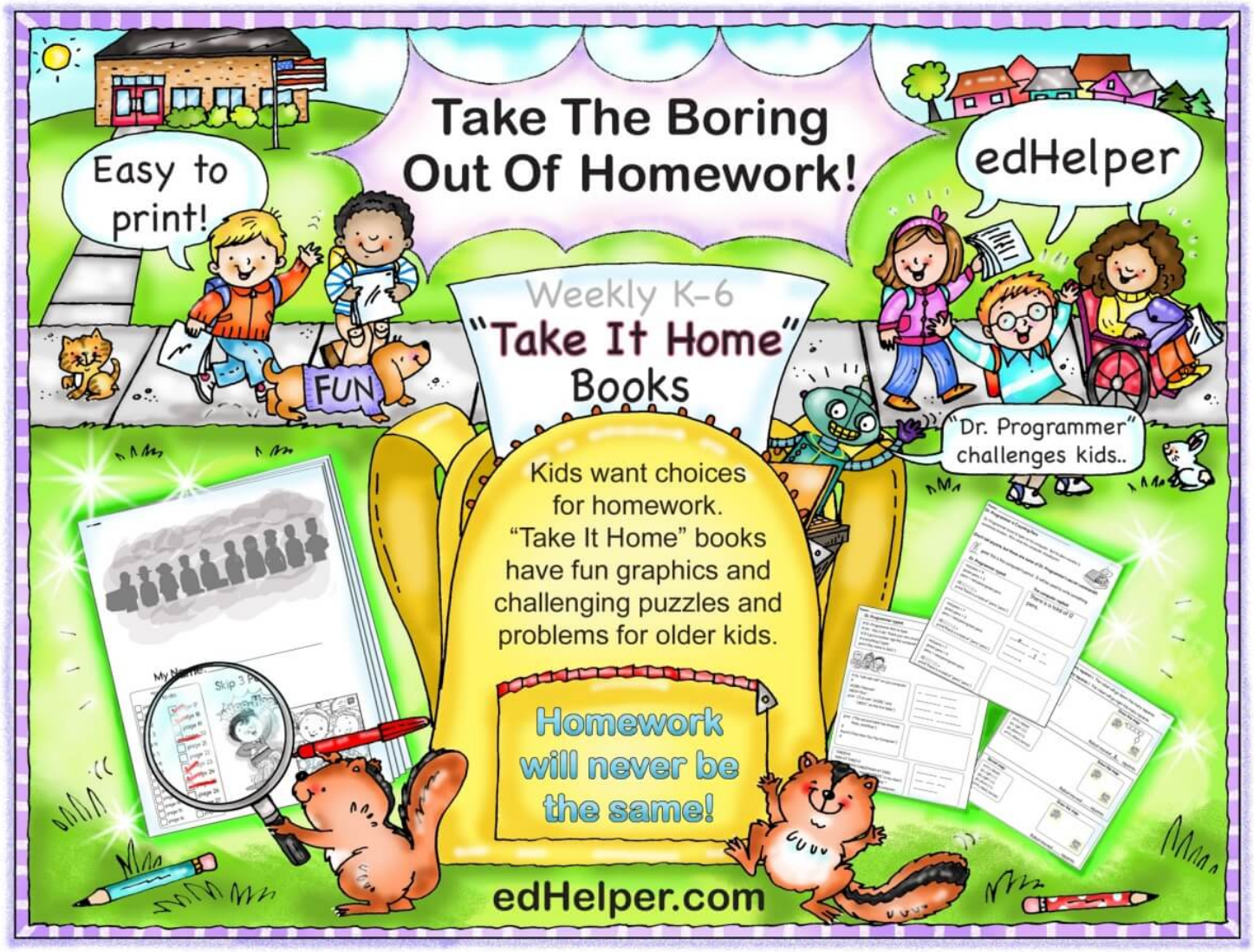
Take The Boring Out Of Homework!
Easy to print!
edHelper
Weekly K-6
"Take It Home" Books
FUN
"Dr. Programmer" challenges kids..
Kids want choices for homework. "Take It Home" books have fun graphics and challenging puzzles and problems for older kids.
Homework will never be the same!
edHelper.com