Name: _____

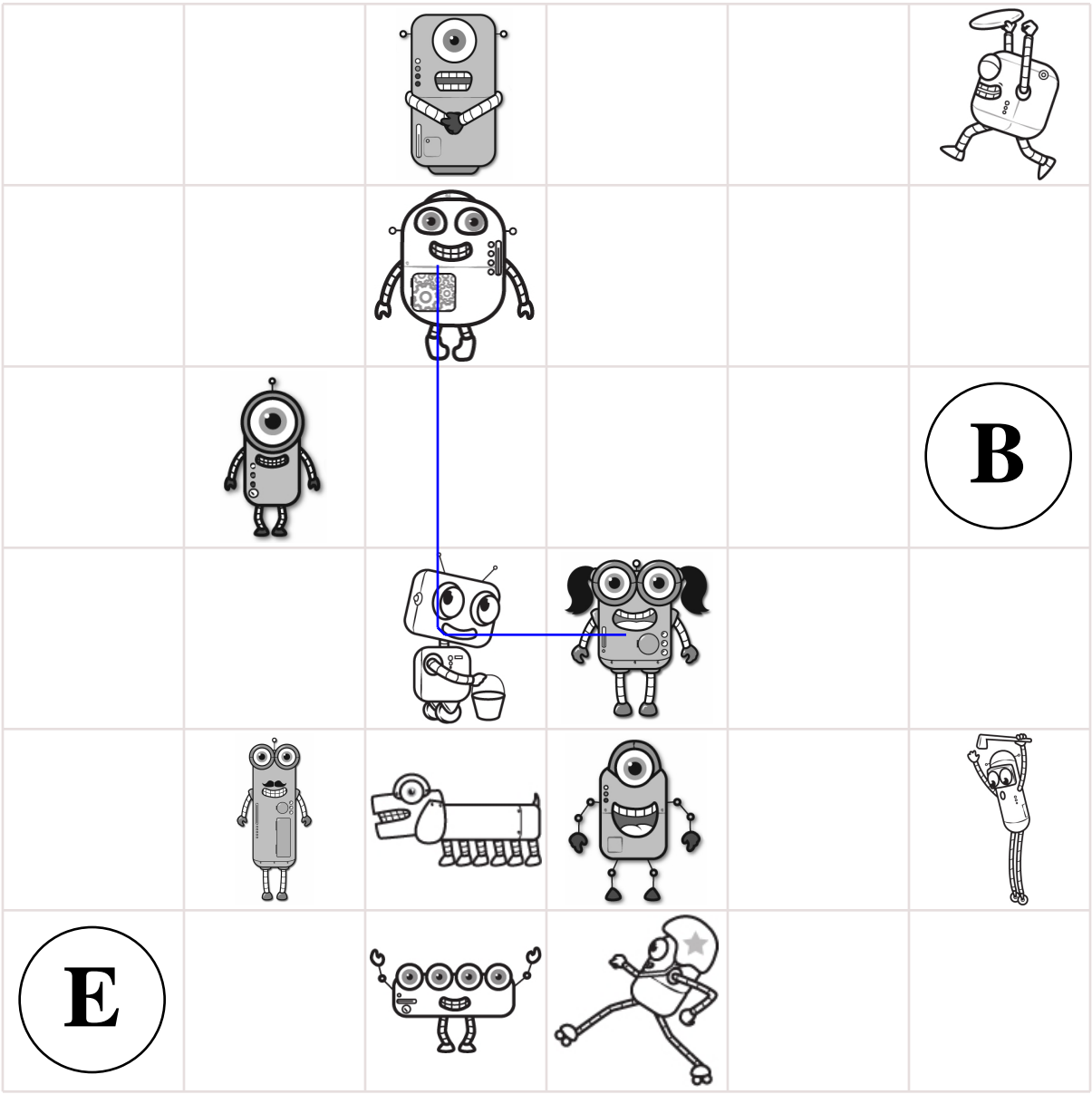

Pick up all of the robots from the game board. Start on the **B** circle. Do not pick up your pencil. Draw a line going left, right, up, or down. **Every line must end on a robot or the E circle. No stopping on an empty box.** Try to collect all the robots and end your last line on the **E** circle. You can go through a robot more than once.

Part of the line has already been drawn for you.

Didn't get them all? That's ok. This was hard. I missed only _____ robot/robots.

Name: _____

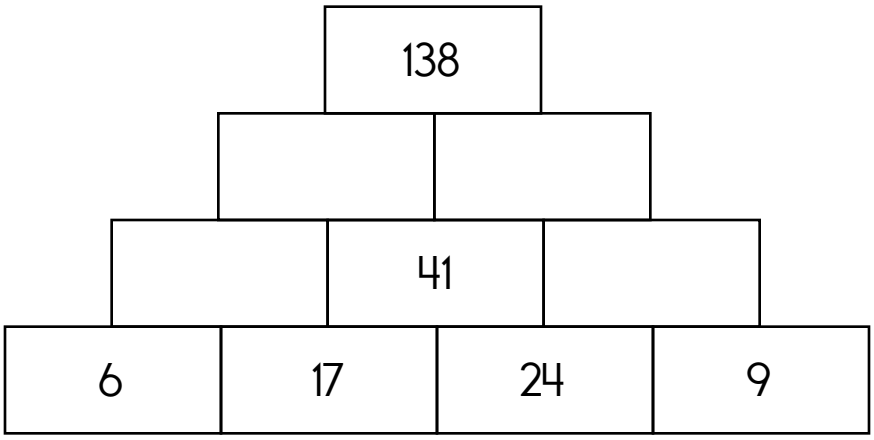

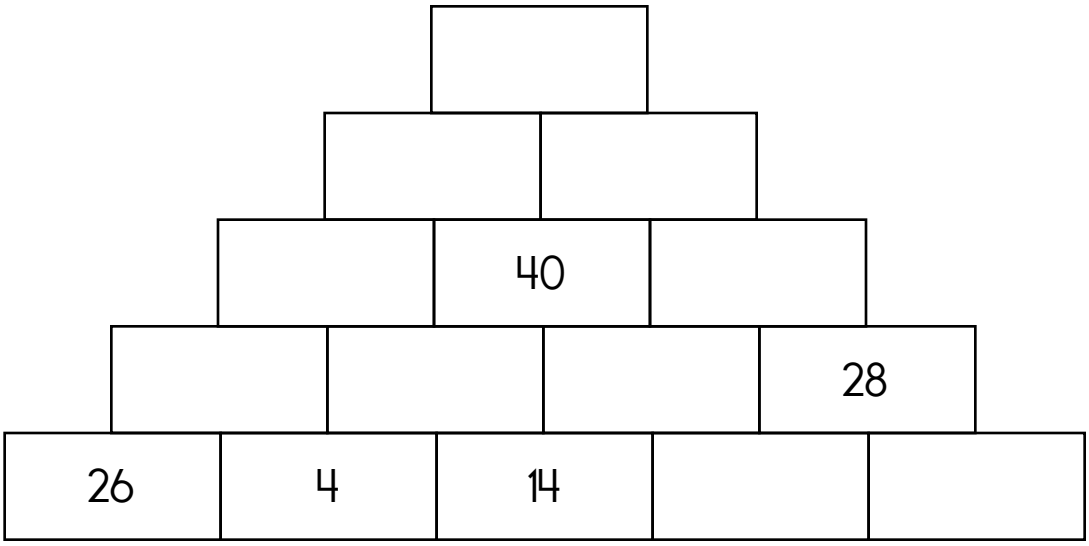

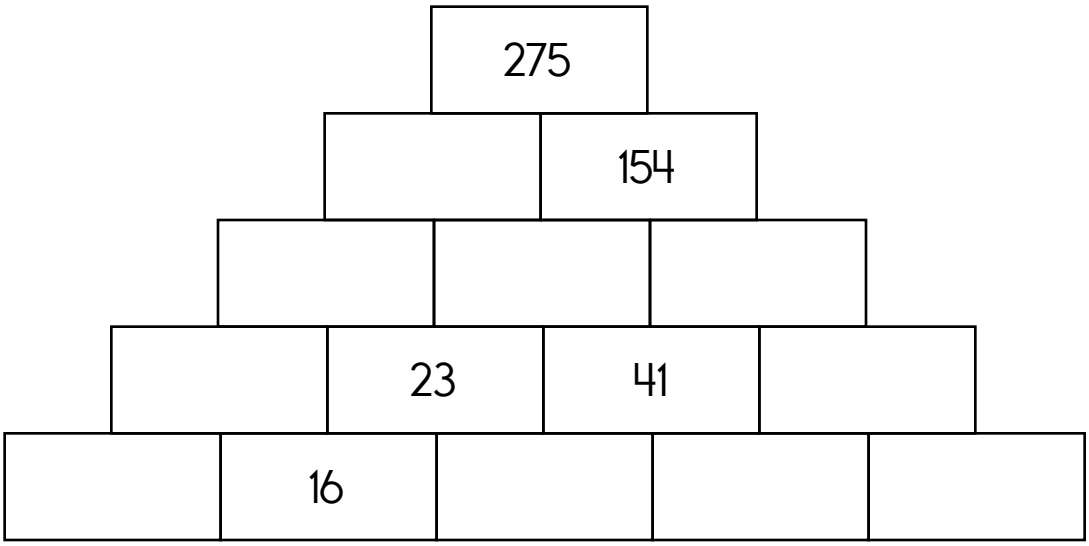

The block above is the sum of the two blocks below. Fill in the missing blocks.

Circle the abstract noun.
trust jacket letter dishwasher

Name: _____

2 • 1 • 3 • 7 • 1 • 0 • 2 • 3 • 6 • 4 • 2 • 2 • 3 • 7 • 4 • 6
3 • 2

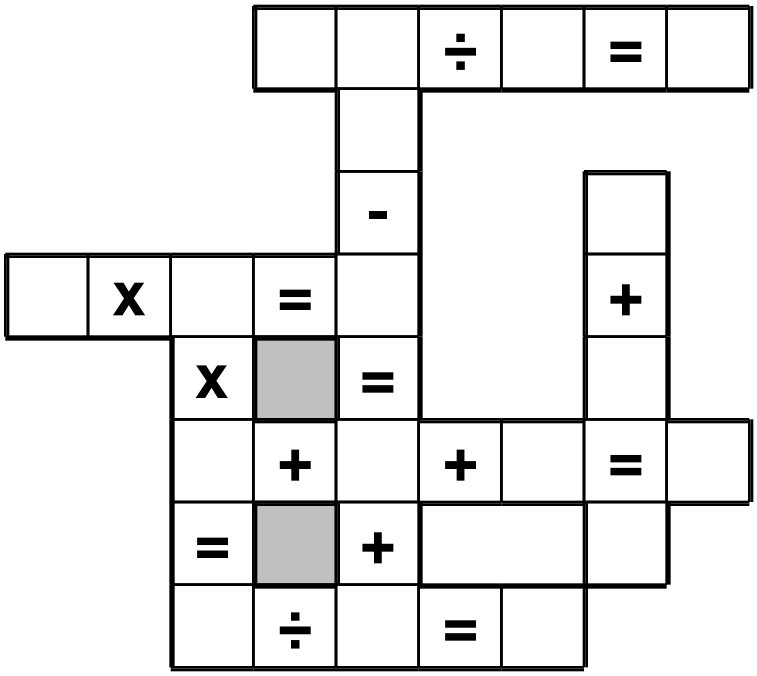

Use the pieces above to help you fill in the runaway math puzzle.

In seven hours it will be midnight. What time is it now?

5 more than 865

2 less than 642

A small city has a lot of people. Which number might make the most sense for the population?

2,400
33,007
760,072
9,900,729
58,007,293

Make your own equation.

___ x 3 + 7 = ___

Write this number:
9 thousands, 4 tens, 3 ones, 5 hundreds

Name: _____

Justin, Max, David, and Alex were having a hat-throwing contest. Justin threw his hat 1 foot 4 inches. Max threw his hat 2 feet 5 inches. David threw his hat 3 feet. Alex threw his hat 4 feet 8 inches and won the contest. How much further did Alex throw his hat than David threw his hat?

Megan and Rosa want to buy a goose down pillow for their mother. Their father told them that down pillows are very expensive and it would be very hard for them to save so much money. They still want to try to save the money by Christmas. Their father told them that if they save half of the money that he would pay for the other half of the cost. A goose down pillow costs $94.00. How much money will they have to save before Christmas?

Rosa is 55 inches tall. Anne is exactly 5 feet tall. Who is taller? By how much?

Write this number:
7 tens, 4 ones

What number multiplied by six is forty-eight?

double 700

word root **sect** can mean **cut** **dissect, intersection**

Name: _____

Draw a line to match each problem with the same answer.

___ + 6 = 13	●	●	___ + 5 = 8
___ + 2 = 4	●	●	___ + 9 = 10
___ + 2 = 5	●	●	___ + 3 = 12
___ + 1 = 7	●	●	___ + 3 = 5
___ + 3 = 8	●	●	___ + 5 = 6
___ + 8 = 17	●	●	___ + 1 = 8
___ + 9 = 15	●	●	___ + 4 = 9

Find a clock. What time is it right now?

Write this number:
5 tens, 3 ones, 7 hundreds

How many hours are there from 7 a.m. to 8 p.m.?

double 40

$$\begin{array}{r} 37 \\ +\ \ 9 \\ \hline \end{array}$$

A, C, E, G, I, K, M, O, Q, _____, U

Write an odd number.

Circle the number that is smallest.

8,800 8,080

8,008

5 - 3 + 2 - 3

word root **tact** can mean **touch** **contact, intact, tactile**

Name: _____

Sean has 2 dimes, 1 nickel, and 15 pennies. How much money does he have?	There was a picnic at the beach on Sandcastle Day. Everyone could have a hot dog, a hamburger, or a corn dog. Seven people chose corn dogs, nine chose hot dogs, and nine chose hamburgers. What number is the mode?	Mrs. Rodriguez asked her students to write about Charles Lindbergh. There are 30 students in her class. Three-fifths did not do the writing. How many students did write about Lindbergh?

Fill in the numbers.

		24

	56		58	
			68	
				79

45			48
	56		58

$$\begin{array}{r} 47 \\ 79 \\ +\ 22 \\ \hline \end{array}$$

Write the correct symbol.

< = >

97,725 ◯ 97,725

- ⬭ hyoojj
- ⬭ hugi
- ⬭ huuge
- ⬭ huge

$$\begin{array}{r} 81 \\ +\ 85 \\ \hline \end{array} \qquad \begin{array}{r} 31 \\ +\ 23 \\ \hline \end{array}$$

$5\overline{)35}$ $8\overline{)56}$

Count by 20s.

219 _____ _____ 279

word root **circum** can mean **around** **circumnavigate, circumvent**

Name: _____

Sudoku Sums of 10

Each row, column, and box must have the numbers 1 through 9.
Hint: Look for sudoku sums. The sum of the two boxes inside of the dashed lines is 10.

Here is an example of a sudoku sum of 10: | 1 | 9 |

						3	5	
			6					
8				3	7	2		4
9	5			1				7
3		6	4		9		1	
4	2					9		
2	3	9	7					
					3			5
				6	4			

$$\begin{array}{r} 1 \\ \times\ 7 \\ \hline \end{array}$$

06:47

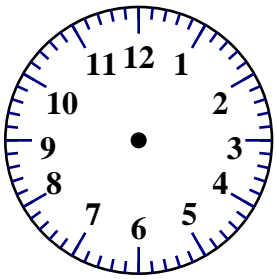

$$\begin{array}{r} 83 \\ -\ 18 \\ \hline \end{array}$$

$$\begin{array}{r} 9 \\ \times\ 12 \\ \hline \end{array}$$

$$\begin{array}{r} 12 \\ \times\ 7 \\ \hline \end{array}$$

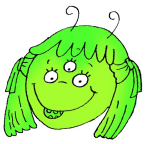

8 + ☐ = 20 14 + ☐ = 33 26 + ☐ = 28 7 + ☐ = 37

Name: _____

Fill in the boxes so each line equals 8.

8
80 ÷ ☐
☐ - 9
4 x ☐
(9 + ☐) - ☐
☐ + ☐ x 4

15
+ 43

77 + 74 = _____

10 x 12 = _____

10 x 2 = _____

7) 28

9) 45

Write the final part of each math analogy.

two nines : 18 :: five sixes : ☐

Explain why you think your answer is correct.

72 + 61 : odd :: 81 + 44 : ☐

Explain why you think your answer is correct.

79 - 15 = _____

Expand the number.

2,537 = _____ + _____ + _____ + _____

Circle the best estimate for the answer to:
163 + 16

270 220 250 180

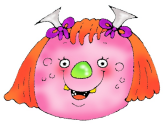

17 + 85 = _____

7 + ☐ = 10 7 + ☐ = 31 17 + ☐ = 23 11 + ☐ = 36

Name: _____

1,326 - 434	1,003 - 101	1,114 - 264	692 + 450	122 + 356
914 + 752	1,540 - 911	562 + 216	126 + 438	1,548 - 702
771 - 373	767 + 870	1,134 - 649	594 + 342	730 + 810
1,463 - 563	752 + 445	1,115 - 525	846 + 806	290 + 226
595 - 461	402 + 726	1,224 - 246	807 - 362	979 + 786
257 + 255	429 + 285	1,619 - 951	1,440 - 481	1,354 - 563
1,365 - 965	895 - 234	162 + 166	767 + 181	544 + 965

6 + 2 = ☐

+ 9 = ☐

+ 7 = ☐

+ 9 = ☐

+ 8 = ☐

41 - ☐ = ☐

32 - 7 = ☐

+ 9 = ☐

34 + ☐ = ☐

38 - ☐ = ☐

33 - 8 = ☐

Name: _____

Ready to make equations? There is a missing equation in each box.
Circle the numbers once you find it!

A

16	21	43
29	70	52
85	37	10

Find a subtraction fact.

B

31	13	57
43	27	98
18	78	17

Find a subtraction fact.

C

91	9	60
88	44	33
16	96	84

Find a subtraction fact.

Equations:
Write the equation facts you found.

A	37	-	21	=	16
B	31	-		=	
C	60	-		=	

Here is an example of shade box addition:

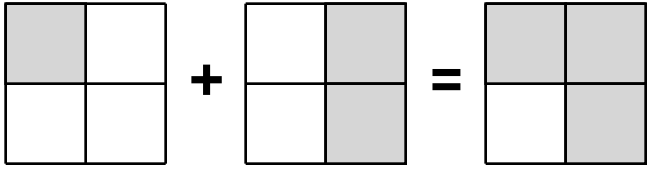

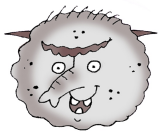

Color the correct squares.

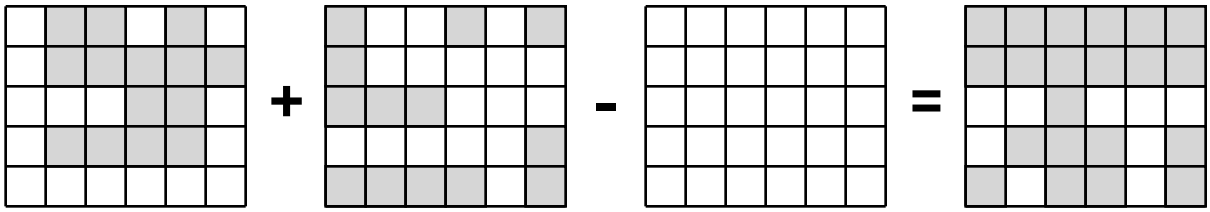

14 + 13 - ____ = 21

word root **bene** can mean **good or well** **benevolence, benevolent**

Name: _____

22 − 7	15 + 7	29 + 7	99 − 9	72 − 9	21 + 6
67 + 6	64 + 9	20 − 7	24 − 6	20 + 6	34 − 8

Together Rose and Erin found 32 unique names. Rose found 15 names. How many did Erin find?

360 347 379 357

Write the numbers in order from largest to smallest.

largest _____ _____ _____ smallest

Fill in the blanks with these numbers:
4, 2, 1

[ ]	[ ]	7
− [ ]	0	5
1	4	2

Fill in the blanks with these numbers:
8, 7, 3

4	[ ]	8
− 1	0	[ ]
[ ]	7	0

44
+ 15

6) 12

8) 64

75
− 63

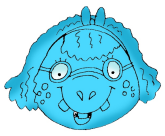

63 + 86 = _____

word root **ize** can mean **to act or to make** **memorize, recognize, vocalize**

Name: _____

Circle words to the RIGHT or DOWN. Every letter is used exactly ONCE.

W	S	W		W	A	I	T
I	P	I	O	F	H	E	R
N	E	T	P	O	W	E	R
W	E	H		B		B	T
H	C	O	E	E	D	A	I
E	H	U	A	S	Y	N	E
E	E	T	T	T	E	D	D
L	S	A	D	V	I	C	E

Write the words found.

ADVICE _____ TIED _____ _____ _____

_____ _____ _____ _____

_____ _____ _____ _____

_____ _____

Circle words to the RIGHT or DOWN. Every letter is used exactly ONCE.

	W	F	T		G	R	U
N	E	A	R	J	A	E	P
E	D	M	Y	O	R	S	S
I	D	I	F	I	D	P	U
T	I	L	O	N	E	E	P
H	N	Y	R	T	N	C	E
E	G	M	A	P	S	T	R
R	S	P	A	T	S	H	Y

Write the words found.

SHY _____ SUPER _____ _____ _____

_____ _____ _____ _____

_____ _____ _____ _____

_____

Name: _____

p p o w e r w i t h o u t b e n s
s e s u p e r r r o e j t n a e h
t n s r o f a m i l y r i w a o y
b e n c i y h e n d e c e i o d a
r g a r d e n c s j t r d n s o a
n e i t h e r w e s p e e c h e s
e e m w j o i n t o e t r y r w f
p f a e t i s b d y c i p h n e i
a o p m i y d e d d a a a e b d e
t r s t m p s s s f h i a r u d a
b a n d y u o t y i g n p i e i t
o u p d y e w d a d v i c e s n p
f t i o r v u p r e s p e c t g f
n n r r w a i t h w w a p n a s r

How many of the words can you find from the previous page?

Name: _____

Each column must contain different numbers.

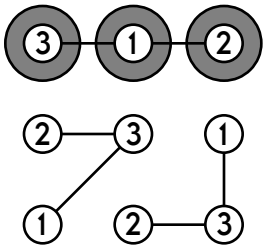

Each row must contain different numbers.

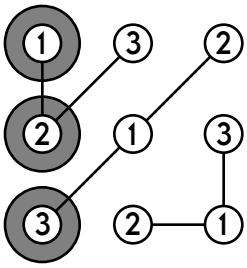

Each connected group must contain different numbers.

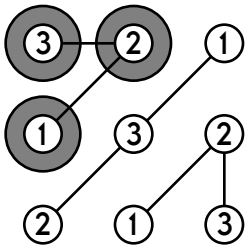

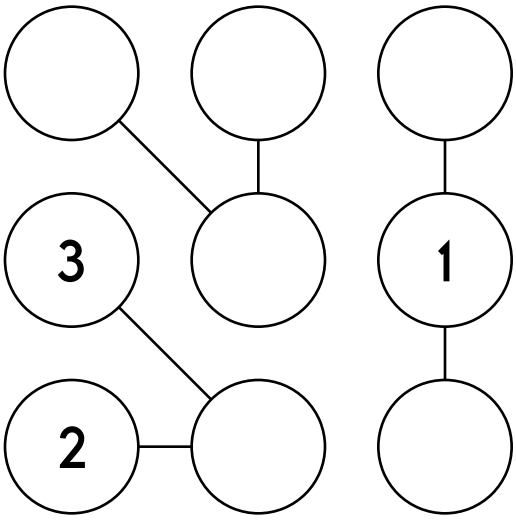

Use the numbers 1 through 3.

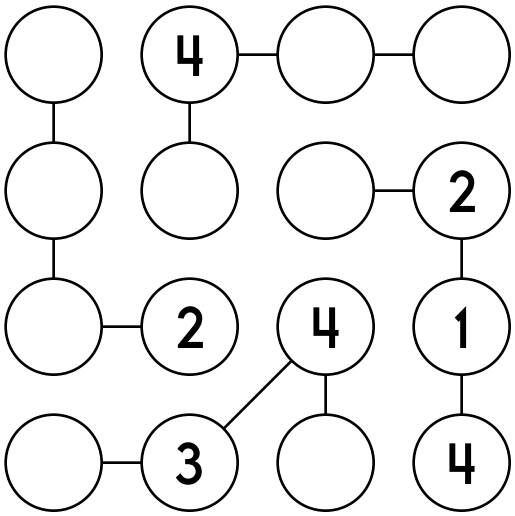

Use the numbers 1 through 4.

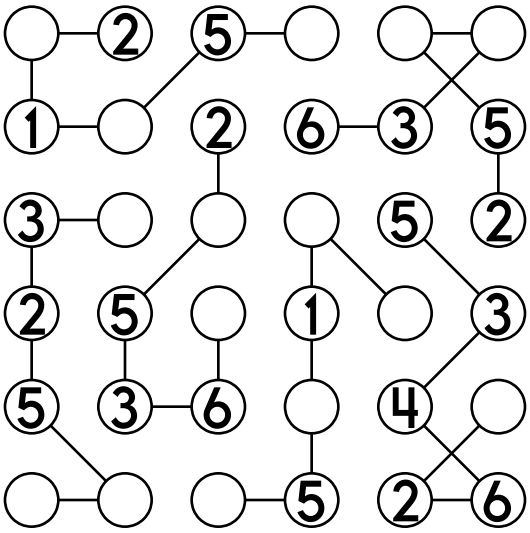

Use the numbers 1 through 6.

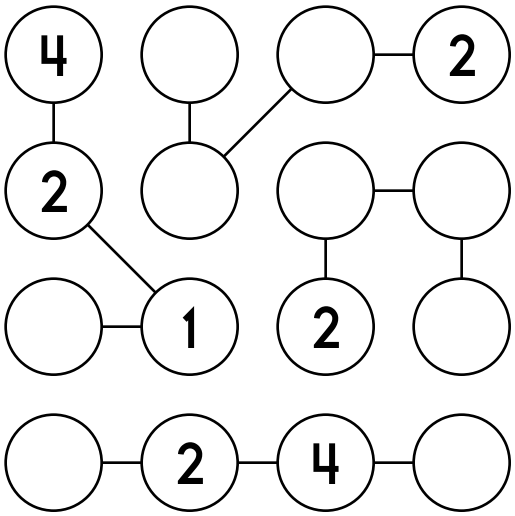

Use the numbers 1 through 4.

Name: _____

Each row, column, and box must have the numbers 1 through 4.

		2	
	3	1	
3			
	1		

Each row, column, and box must have the numbers 1 through 6.

					6
	3	6			1
					3
			6	4	
				1	
4		2	3		5

Expand the number.

1,653 = _____ + _____ + _____ + _____

Which number is three thousand, six hundred eighty-seven?

36,807 7,683

3,687 7,638

5 - 3 = ☐ 6 + 3 = ☐ 8 x 1 = ☐ 5 + 7 = ☐

Name: _____

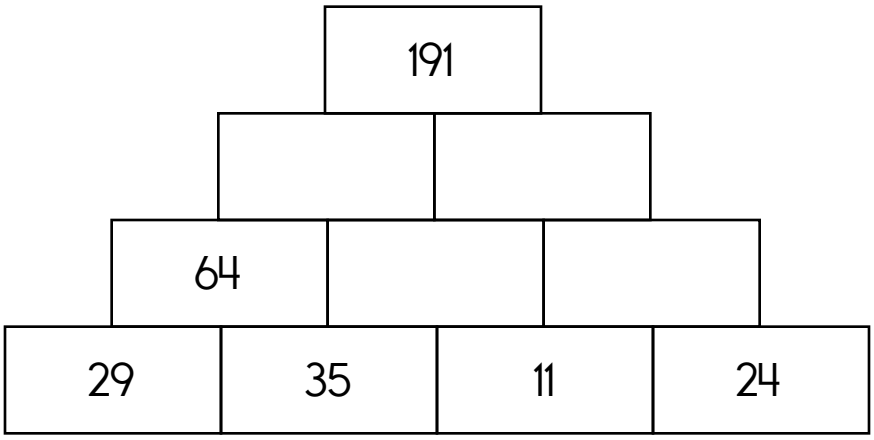

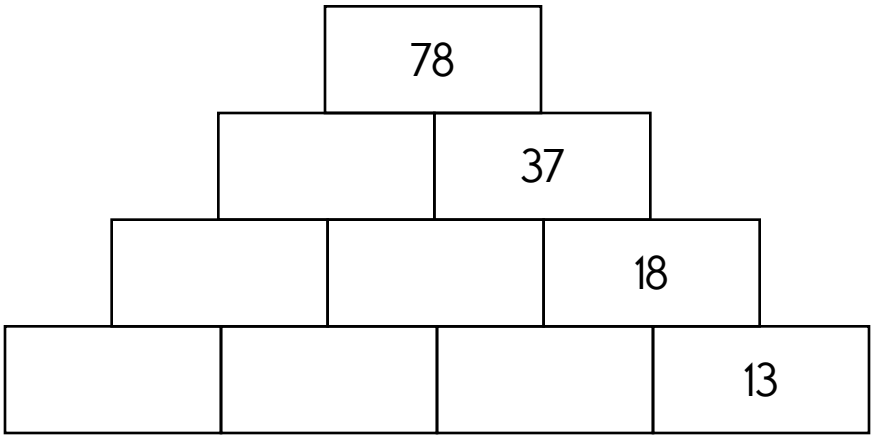

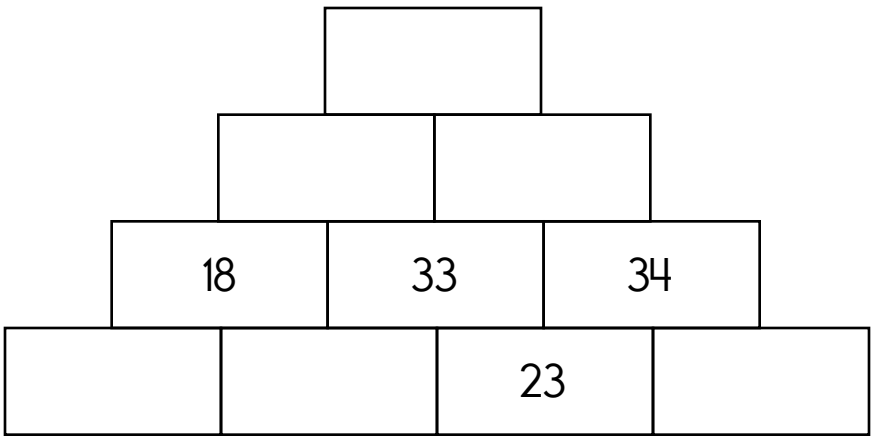

The block above is the sum of the two blocks below. Fill in the missing blocks.

You ask Amy for the time. She says it is three minutes past six. Write the time on your digital clock:

:

$$\begin{array}{r} 75 \\ -\ 37 \\ \hline \end{array} \qquad \begin{array}{r} 96 \\ -\ 48 \\ \hline \end{array} \qquad \begin{array}{r} 91 \\ -\ 32 \\ \hline \end{array} \qquad \begin{array}{r} 12 \\ \times\ \ 3 \\ \hline \end{array}$$

word root **struct** can mean **build** **construct, destruct**

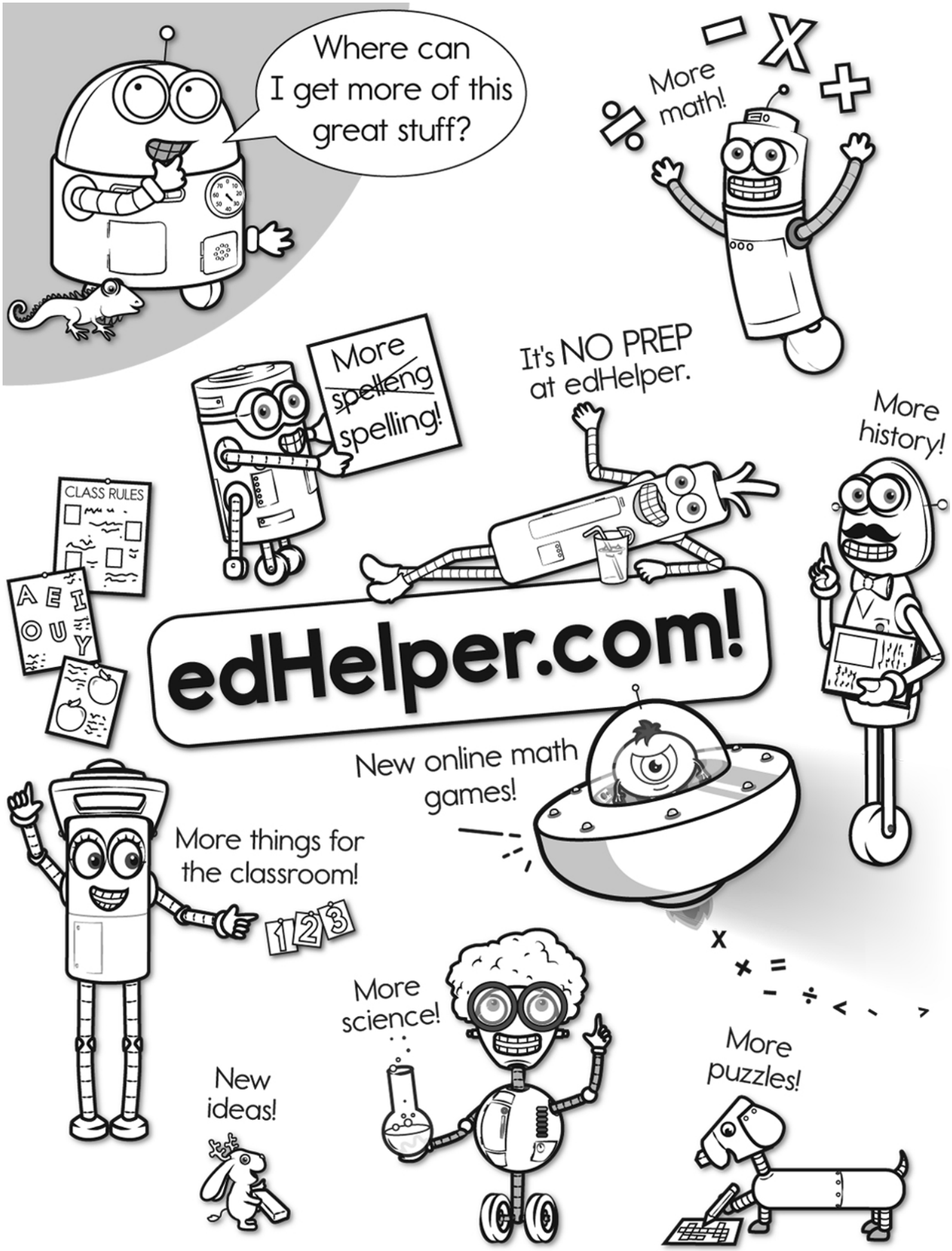
Where can I get more of this great stuff?
More math!
More spelleng spelling!
It's NO PREP at edHelper.
More history!
CLASS RULES
A E I O U Y
edHelper.com!
New online math games!
More things for the classroom!
1 2 3
More science!
More puzzles!
New ideas!

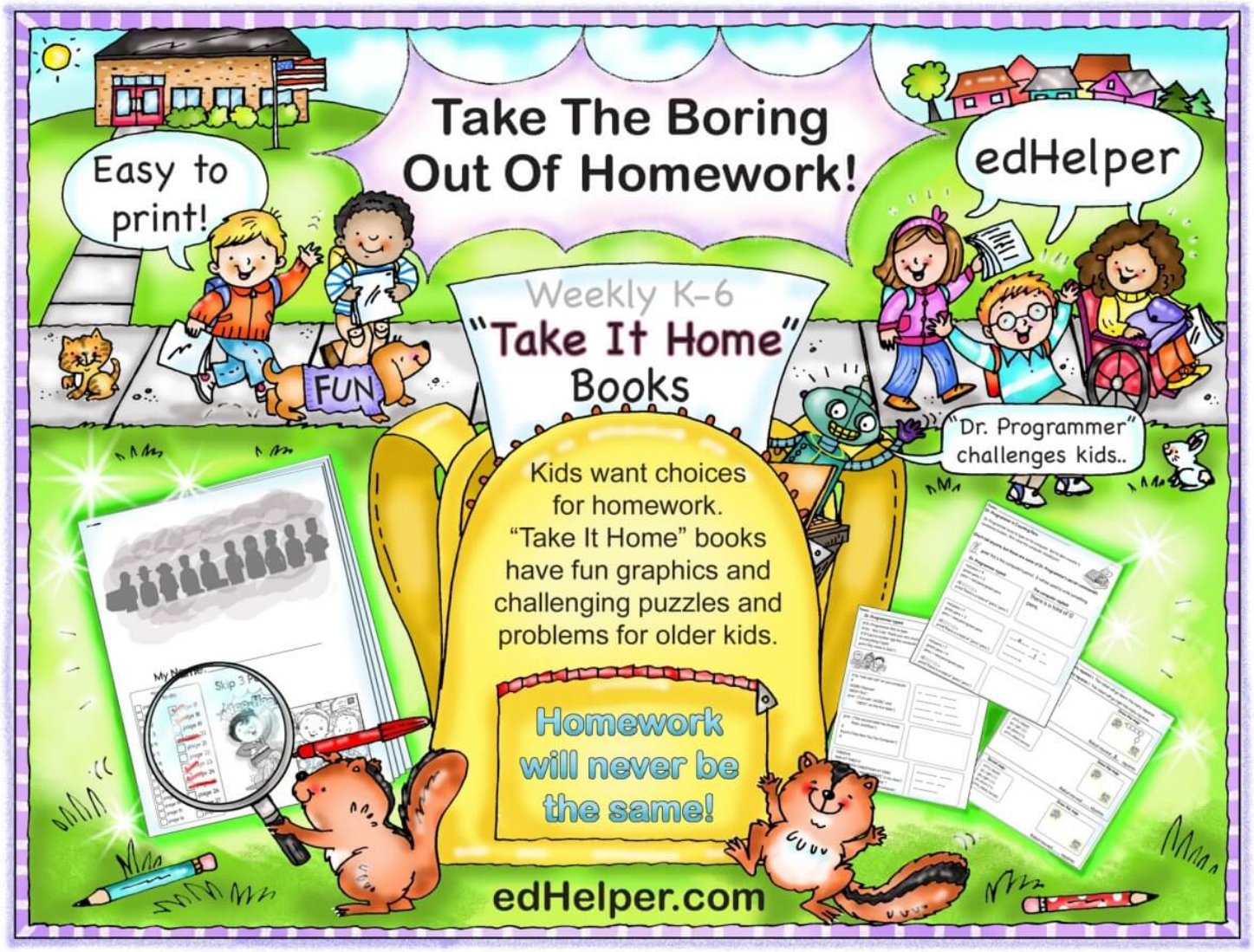
Take The Boring Out Of Homework!
Easy to print!
edHelper
Weekly K-6
"Take It Home" Books
FUN
"Dr. Programmer" challenges kids..
Kids want choices for homework. "Take It Home" books have fun graphics and challenging puzzles and problems for older kids.
Homework will never be the same!
edHelper.com