**Name:** _____

| + | 2 | | 5 | | | |
|---|---|---|---|---|---|---|
| | ___+2 | ___+___ | 7<br>___+5 | ___+___ | 8<br>___+___ | 9<br>___+___ |
| 2 | 2+2 | 10<br>2+___ | 7<br>2+5 | 2+___ | 2+___ | 2+___ |
| 6 | 6+2 | 6+___ | 6+5 | 8<br>6+___ | 12<br>6+___ | 6+___ |
| 8 | 8+2 | 8+___ | 13<br>8+5 | 8+___ | 8+___ | 8+___ |
| | 8<br>___+2 | ___+___ | ___+5 | ___+___ | ___+___ | ___+___ |
| | ___+2 | ___+___ | 11<br>___+5 | ___+___ | ___+___ | ___+___ |
| 9 | 9+2 | 9+___ | 9+5 | 11<br>9+___ | 9+___ | 9+___ |
| | 4<br>___+2 | ___+___ | ___+5 | ___+___ | ___+___ | ___+___ |

Fill in the missing double consonants or double vowels.

pe__s__ __s__imist

p_____ _____r

fu_____ _____

na_____ _____ow

mi_____ _____le

b_____ _____n

**Name:** _____

# Adding and Subtracting 7

| | | | |
|---|---|---|---|
| 7 + 3 = _____ | 29 - 7 = _____ | 8 - 7 = _____ | 32 - 25 = _____ |
| 11 + 7 = _____ | 23 - 7 = _____ | 36 - 7 = _____ | 31 - 24 = _____ |
| 7 + 28 = _____ | 27 - 20 = _____ | 28 - 21 = _____ | 17 - 7 = _____ |
| 22 + 7 = _____ | 9 + 7 = _____ | 7 + 21 = _____ | 25 - 18 = _____ |
| 19 - 7 = _____ | 26 - 19 = _____ | 30 - 7 = _____ | 22 - 15 = _____ |

| | | | | | | |
|---|---|---|---|---|---|---|
| 14 + 7 | 21 - 14 | 12 + 7 | 19 - 7 | 21 + 7 | 28 - 21 | 5 + 7 |
| 12 - 7 | 28 + 7 | 35 - 28 | 18 + 7 | 25 - 18 | 9 + 7 | 16 - 7 |
| 27 + 7 | 34 - 7 | 4 + 7 | 11 - 7 | 23 + 7 | 30 - 7 | 1 + 7 |
| 8 - 7 | 15 + 7 | 22 - 15 | 7 + 7 | 14 - 7 | 22 + 7 | 29 - 7 |
| 10 + 7 | 17 - 7 | 2 + 7 | 9 - 7 | 20 + 7 | 27 - 20 | 29 + 7 |

| | | | |
|---|---|---|---|
| 21 - 14 = _____ | 20 - 13 = _____ | 10 + 7 = _____ | 34 - 7 = _____ |
| 7 + 22 = _____ | 7 + 15 = _____ | 27 - 20 = _____ | 24 + 7 = _____ |
| 10 - 7 = _____ | 21 - 14 = _____ | 7 + 11 = _____ | 4 + 7 = _____ |

**Name:** _____

# Adding and Subtracting 7

| | | | |
|---|---|---|---|
| 25 + 7 = _____ | 16 - 7 = _____ | 23 - 7 = _____ | 3 + 7 = _____ |
| 13 - 6 = _____ | 31 - 24 = _____ | 7 - 7 = _____ | 2 + 7 = _____ |
| 30 - 7 = _____ | 9 - 7 = _____ | 7 + 5 = _____ | 13 - 6 = _____ |
| 11 - 7 = _____ | 9 - 7 = _____ | 10 - 7 = _____ | 14 - 7 = _____ |
| 2 + 7 = _____ | 7 + 5 = _____ | 24 - 17 = _____ | 7 - 7 = _____ |
| 21 + 7 = _____ | 7 + 14 = _____ | 16 - 7 = _____ | 33 - 7 = _____ |
| 6 + 7 = _____ | 35 - 28 = _____ | 7 + 1 = _____ | 7 + 22 = _____ |
| 22 - 7 = _____ | 19 - 7 = _____ | 8 - 7 = _____ | 30 - 7 = _____ |
| 24 - 17 = _____ | 7 + 3 = _____ | 34 - 7 = _____ | 20 - 7 = _____ |

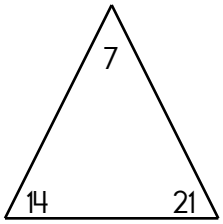

Fill in the blanks using numbers from the fact family.

☐ + ☐ = ☐

☐ + ☐ = ☐

☐ - ☐ = ☐

☐ - ☐ = ☐

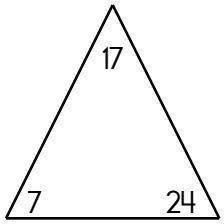

Fill in the blanks using numbers from the fact family.

☐ + ☐ = ☐

☐ + ☐ = ☐

☐ - ☐ = ☐

☐ - ☐ = ☐

**Name:** _____

April made 3 Play-Doh dogs. There are 2 ears on each dog. How many ears are on 3 dogs?

Jacob and his father made a bird feeder. The post was 42 inches tall. How many feet tall was it?

A box of oatmeal costs $1.62. Eric gave the clerk $2 for a box. How much change did he get?

$$\begin{array}{r} 41 \\ +\ 74 \\ \hline \end{array}$$

Color in $\frac{1}{2}$ of the rectangle.

$$\begin{array}{r} 12 \\ +\ 13 \\ \hline \end{array}$$

31 - 6 = _____

9 + ☐ = 15

Can you think of a five-letter word that has the vowel I in it?

_____

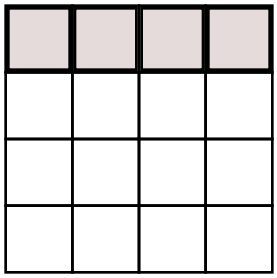

What fraction of the box is shaded?

☐/4

$$\begin{array}{r} 7 \\ 6 \\ +\ 49 \\ \hline \end{array}$$

$$\begin{array}{r} 47 \\ -\ 27 \\ \hline \end{array}$$

6 + ☐ = 11 11 + ☐ = 17 7 + ☐ = 12 4 + ☐ = 15

**Name:** _____

| | | | |
|---|---|---|---|
| 93 − 80 | 92 − 10 | 93 − 81 | 76 − 34 |

- ○ traot
- ○ troht
- ○ throat
- ○ thoat

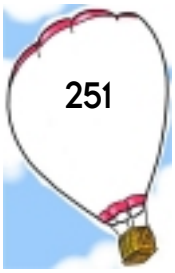

Anna planted 235 tulip bulbs. She planted 126 bulbs for red tulips. The rest of the bulbs were for yellow or purple tulips. How many bulbs were not for red tulips?

Write this number using words.

43 − 11

84 + 6 = _____

5 + ☐ = 8

18 + ☐ = 25

Dan and Matt hiked four miles each day. How many miles did they hike in seven days?

Fill in the blanks with these numbers:
**8, 4, 2**

6 ☐
+ ☐ 2
☐ 6

Fill in the blanks with these numbers:
**4, 0, 1**

8 ☐
+ ☐ 4
9 ☐

| | | | | |
|---|---|---|---|---|
| 10 + 90 | 33 + 44 | 29 + 27 | 49 + 94 | 69 + 29 |

**Name:** _____

Some vowels are missing in the word search.
Fill in the missing vowels and circle the words.

| | | | | | | | | | |
|---|---|---|---|---|---|---|---|---|---|
| A | M | | R | | P | T | E | E | E |
| H | H | R | O | R | R | O | Y | O | D |
| H | Z | L | C | T | | S | F | H | U |
| N | C | L | P | E | V | H | R | W | S |
| R | H | C | R | E | | | R | E | O |
| C | | B | | E | Z | F | | W | N |
| | P | I | C | F | Z | E | B | R | A |
| N | B | H | | R | P | A | Y | I | O |
| | M | P | C | | | N | T | Y | I |
| L | J | | L | L | Y | E | P | E | O |

MORE • PROVE • COUNTY • ZEBRA
PRICE • SHE • JOLLY • FEW
CANAL • CHOP

55 - 2 = _____

$$\begin{array}{r} 71 \\ -\ 44 \\ \hline \end{array} \qquad \begin{array}{r} 78 \\ -\ 60 \\ \hline \end{array}$$

$$\begin{array}{r} 57 \\ +\ 40 \\ \hline \end{array} \qquad \begin{array}{r} 74 \\ +\ 32 \\ \hline \end{array}$$

- ○ lirga
- ○ larj
- ○ large
- ○ lurgu

Color in $\frac{1}{3}$ of the rectangle.

64 + 2 = _____

Add. Fill in the blanks.

| + | 1 | 3 | 5 |
|---|---|---|---|
| 5 | | | 10 |
| 4 | 5 | 7 | |

$$\begin{array}{r} 69 \\ -\ 63 \\ \hline \end{array}$$

Write an even number with an eight in the thousands place.

_____

10 + ☐ = 16

4 + ☐ = 7

word root **clam** can mean **cry out** **clamor, exclamation**

**Name:** _____

| | | | | | |
|---|---|---|---|---|---|
| 80 + 28 | 116 - 37 | 106 - 87 | 45 + 99 | 188 - 92 | 78 + 14 |
| 92 + 84 | 103 - 23 | 16 + 14 | 81 - 16 | 39 + 61 | 56 - 25 |
| 32 + 66 | 67 + 66 | 34 + 54 | 133 - 65 | 95 - 63 | 149 - 54 |
| 188 - 94 | 122 - 28 | 167 - 85 | 28 + 57 | 62 + 57 | 63 + 76 |
| 150 - 75 | 47 + 85 | 53 + 29 | 27 + 67 | 58 - 32 | 177 - 85 |
| 11 + 60 | 66 - 35 | 39 + 91 | 86 - 44 | 71 + 72 | 70 - 55 |
| 45 + 88 | 44 + 58 | 16 + 19 | 122 - 47 | 38 - 19 | 94 - 55 |

6
+ 8
□

+ 3
□

+ 5
□

- 4
□

+ 4
22
+ □

31
+ 8
□

- 2
□

- 5
32
- □

29
+ □
34

**Name:** _____

Make change. You can use $20, $10, $5, $1, 25¢, 10¢, 5¢, or 1¢.

**Use the fewest bills and coins to make $43.46.**

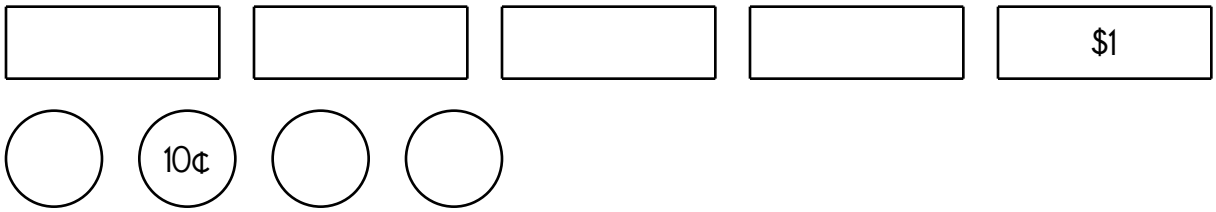


**Use the fewest bills and coins to make $46.13.**

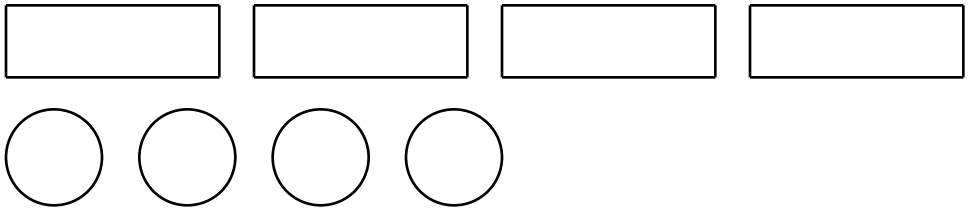

**Use the fewest bills and coins to make $43.13.**

**Use the fewest bills and coins to make $24.44.**

Which number is five hundred thirty-six?

653 5,036 536

5,306

7 + ☐ = 9

8 + ☐ = 12

10 + ☐ = 29

13 + ☐ = 26

**Name:** _____

| x | 0 | 1 | 2 | 3 | 4 | 5 |
|---|---|---|---|---|---|---|
| 0 | | | 0 | | | |
| 1 | | | | | | 5 |
| 2 | 0 | | | | | |
| 3 | | 3 | | | | |
| 4 | | | | | 16 | |
| 5 | | | | 15 | | |

Fill in the boxes so each line equals 11.

| 11 |
|---|
| 11 x ☐ |
| 77 ÷ ☐ |
| ☐ - 4 |
| ( ☐ - ☐ ) + 6 |

25 - 5 = _____

$$\begin{array}{r} 66 \\ +\ 84 \\ \hline \end{array} \qquad \begin{array}{r} 46 \\ +\ 70 \\ \hline \end{array}$$

$$\begin{array}{r} 56 \\ -\ 41 \\ \hline \end{array}$$

You ask Wendy for the time. She says in three minutes it will be one. Write the time on your digital clock:

:

Color in $\frac{1}{2}$.

☐ ☐ ☐ ☐
☐ ☐ ☐ ☐

4 + ☐ = 17

11 + ☐ = 13

word root **brev** can mean **short** **abbreviation, brevity**

**Name:** _____

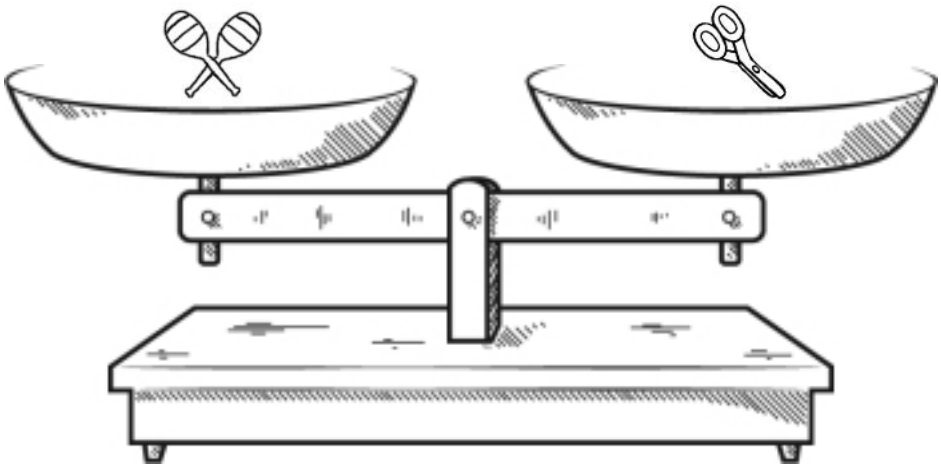

Look at the balance. What does it tell you? Write a sentence to explain.

_____

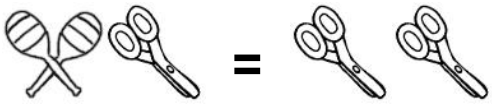

☐ True ☐ False

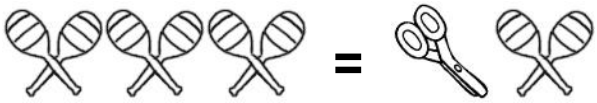

☐ True ☐ False

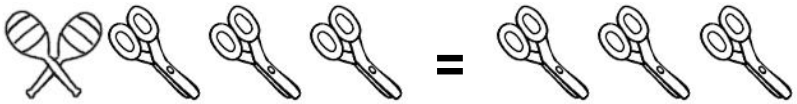

☐ True ☐ False

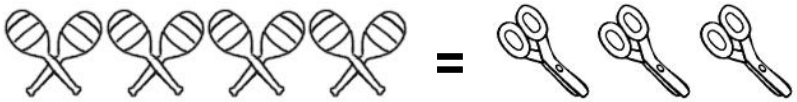

☐ True ☐ False

Did you find that one is true? If not, look again!
You should only mark TRUE if you are absolutely sure it is correct!

| | | |
|---|---|---|
| What is 19 less than 182? | Find a clock. What time is it right now? | 5 more than 565 |

word root **cede** can mean **go** **recede, precede**

**Name:** _____

Each row, column, and box must have the numbers 1 through 6. The first box is done.

| | | | | | |
|---|---|---|---|---|---|
| 1 | 3 | 4 | | 5 | |
| 5 | 6 | 2 | 3 | | |
| 4 | | | | | |
| | 5 | | | | |
| | | 6 | | 1 | |
| 3 | | | | | 2 |

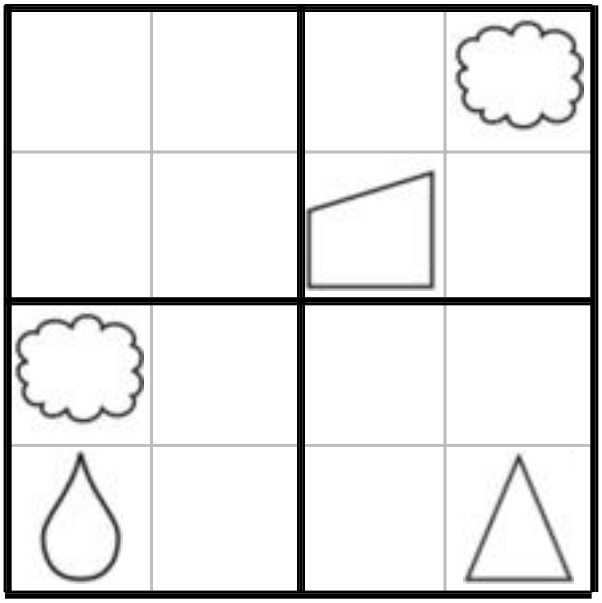

Each row, column, and box must have 4 different pictures.

**Name:** _____

Draw the missing emojis. Explain the rule.

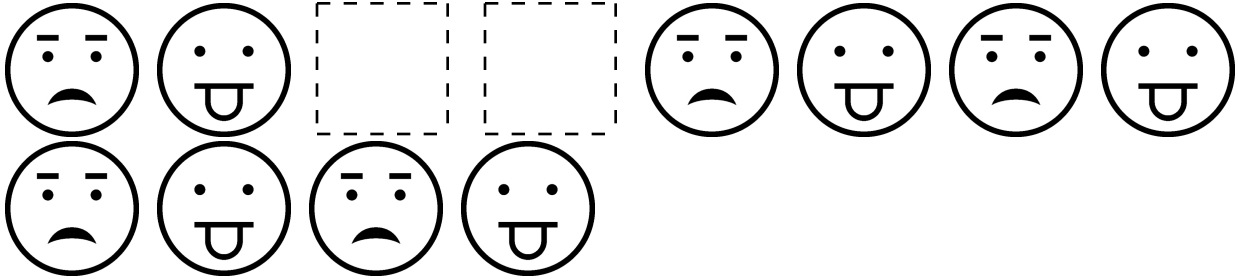

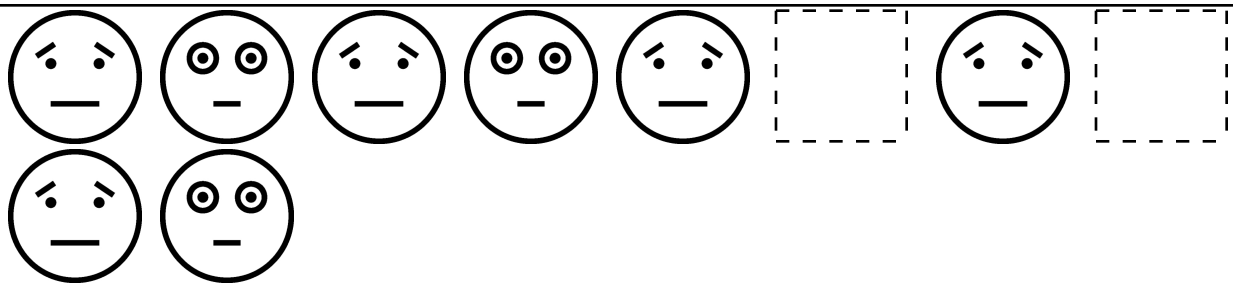

Draw the missing emojis. Explain the rule.

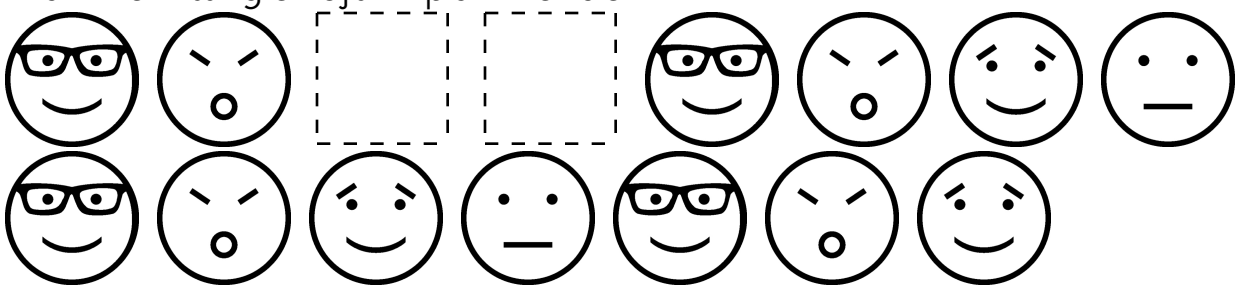

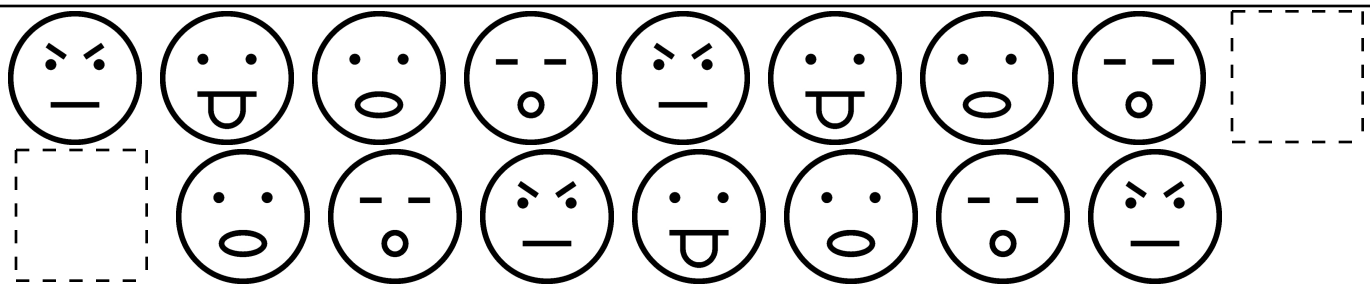

# Subscribe to Get Answer Keys

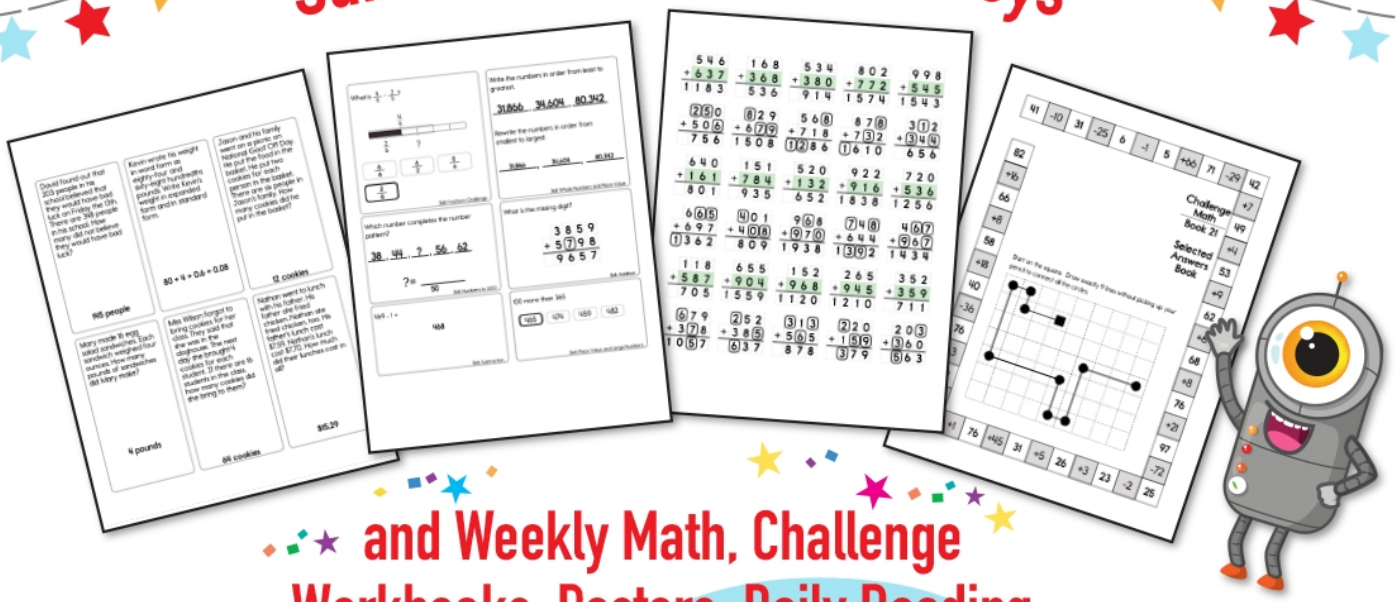

## and Weekly Math, Challenge Workbooks, Posters, Daily Reading, and so much more!

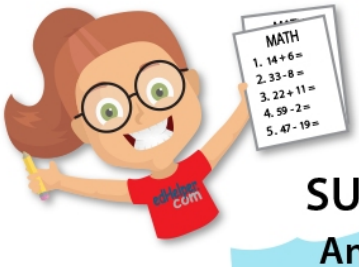


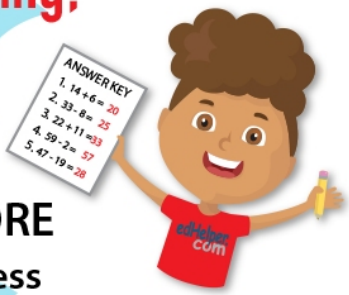


**SUBSCRIBE TO RECEIVE EVEN MORE**

**Answer Keys • Effective Activities • Access to as many printables as you need!**

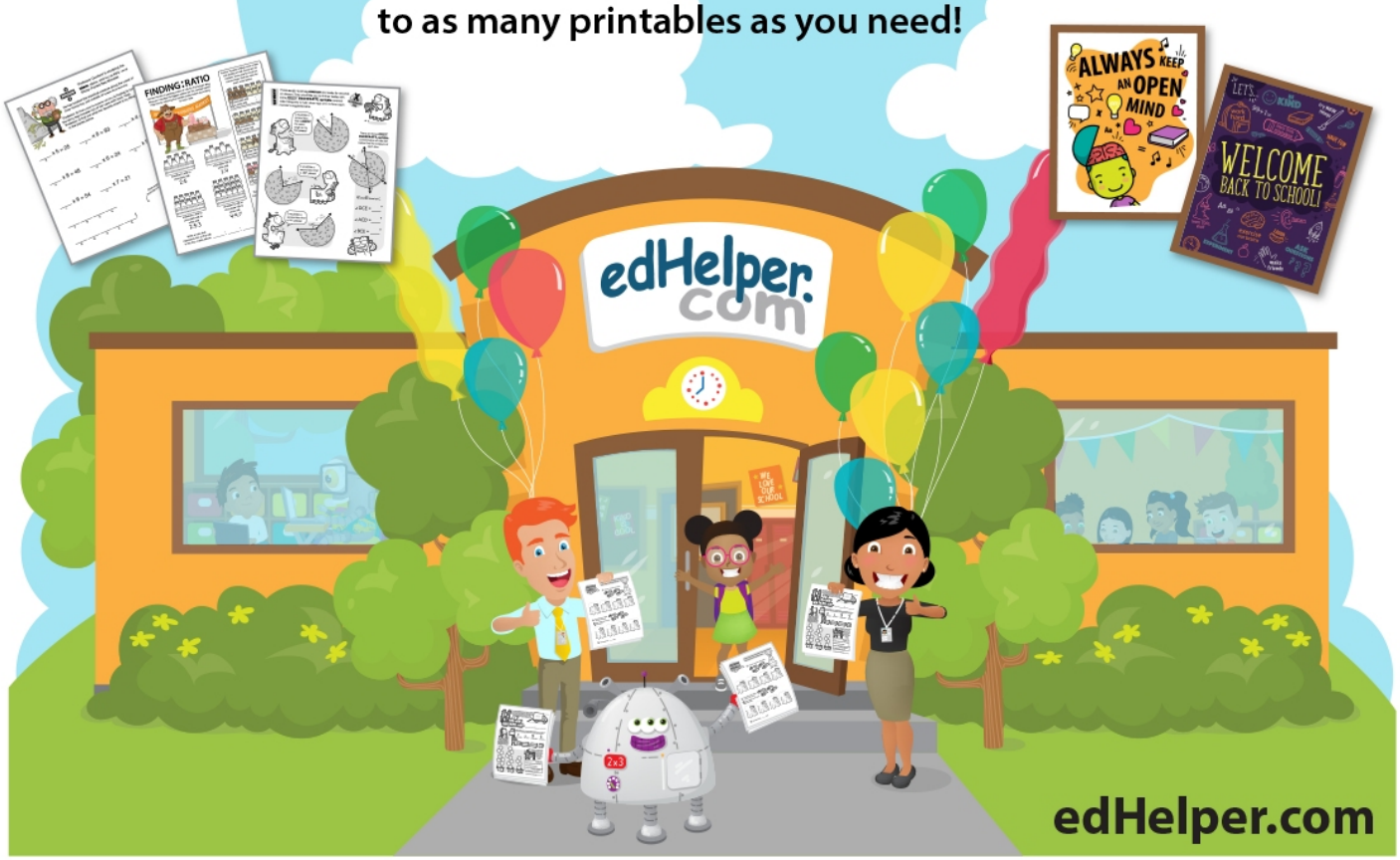


**edHelper.com**

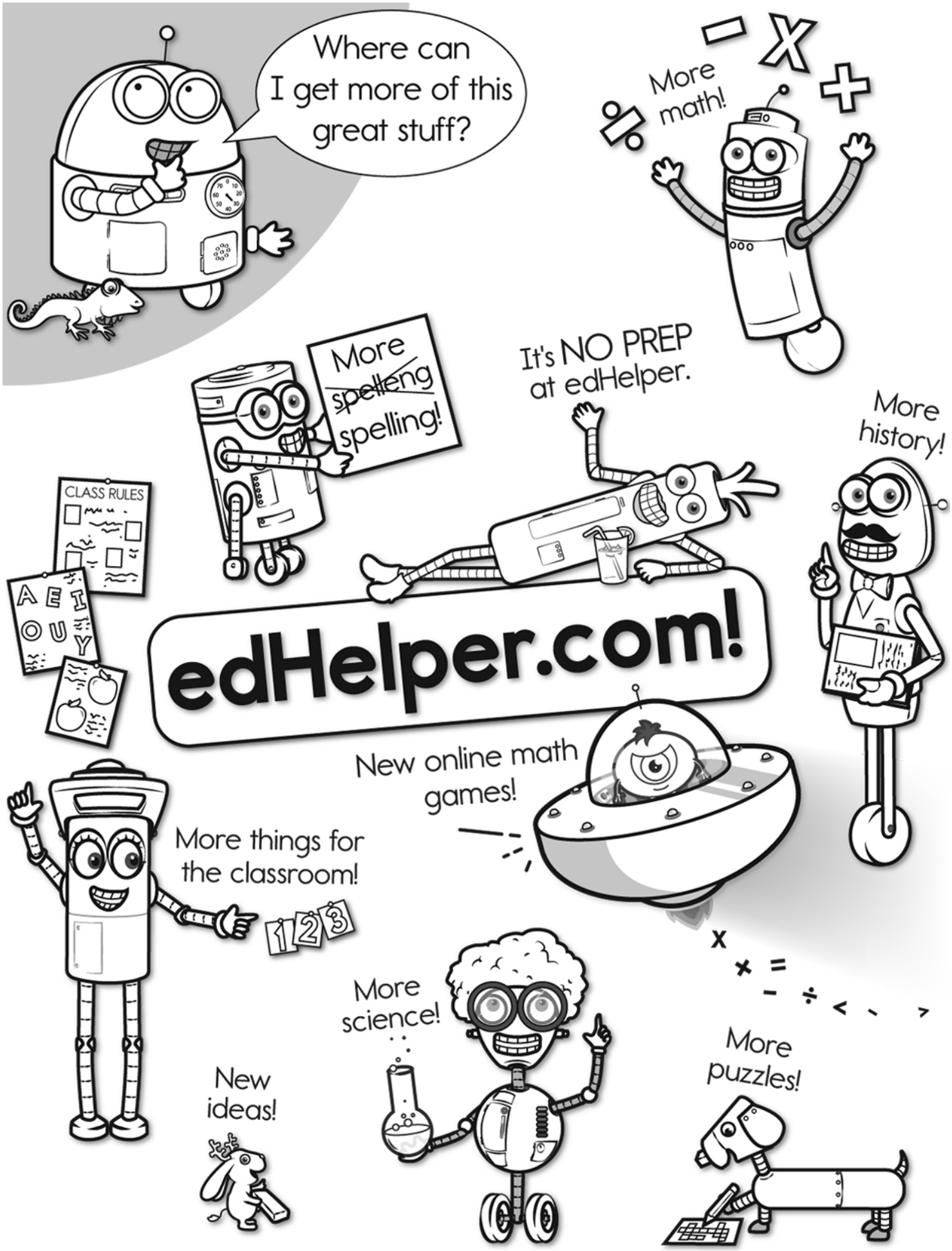
Where can I get more of this great stuff?
More math!
More spelleng spelling!
It's NO PREP at edHelper.
More history!
CLASS RULES
A E I O U Y
edHelper.com!
New online math games!
More things for the classroom!
1 2 3
More science!
More puzzles!
New ideas!

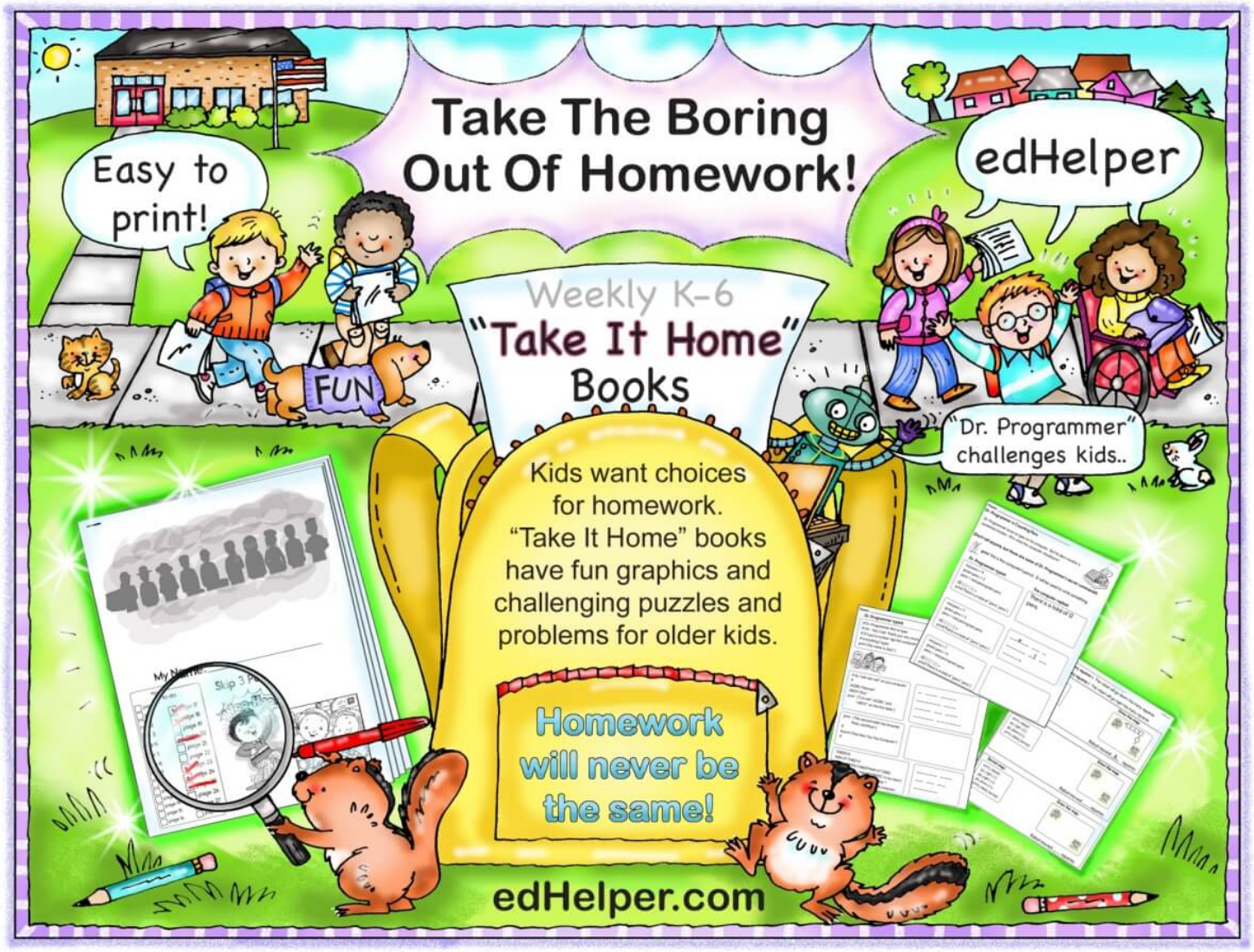
Take The Boring Out Of Homework!
Easy to print!
edHelper
Weekly K-6
"Take It Home" Books
FUN
"Dr. Programmer" challenges kids..
Kids want choices for homework. "Take It Home" books have fun graphics and challenging puzzles and problems for older kids.
Homework will never be the same!
edHelper.com