Name: _____

Anne and her father walked two miles. April and her father walked four miles. Emma and her father walked four miles. Rosa and her father walked five miles. How many miles did the girls walk in all?

Robert and his parents went to Yellowstone National Park. They drove from their house in Maine. On Monday they drove 268 miles. On Tuesday they drove 323 miles. How many miles did they drive on Monday and Tuesday?

Jason wrote his weight in word form as seventy-nine and sixty-one hundredths pounds. Write Jason's weight in expanded form and in standard form.

Write this number:
5 tens, 3 ones, 9 hundreds

If you know
73 + 28 = 101
Then what is 73 + 27?

F, H, G, I, H, J, I, K,
_____, L

Rose made eight posters about J.R.R. Tolkien's books. Each poster was 3.3 ft long and 2 ft wide. The posters were put in a row with the long sides touching. What was the perimeter of the rectangle made by the eight posters?

Jack bought 10 sea monkeys for $12.50. To the nearest dollar, how much did his purchase cost?

Jessica made 16 egg salad sandwiches. Each sandwich weighed four ounces. How many pounds of sandwiches did Jessica make?

9 + ☐ = 13 21 + ☐ = 33 13 + ☐ = 29 22 + ☐ = 39

Name: _____

I do not like green eggs and ham. I like blue eggs and bacon. I have ten blue hens that lay blue eggs. Monday my hens laid nine blue eggs. Tuesday they laid seven blue eggs. Wednesday they laid eight blue eggs. Thursday they laid only five blue eggs. Friday they laid eleven blue eggs. How many blue eggs did they lay in all from Monday to Friday?

Robert loved puzzles. He had twenty puzzles of his own. He got two new puzzles for his birthday. One puzzle was a picture of a dog. It had sixty-nine pieces. The other puzzle was a picture of a bright red car. It has one hundred thirty-nine pieces. How many more pieces did the car puzzle have than the dog puzzle?

D, I, N, _____, X

41, 59, _____, 95, 113, 131, 149, 167

6 + 5 - 2 + 5 - 6

Justin is saving money to buy a book. The book is about elephants. He has 3 dollar bills, 7 dimes, and 36 pennies. How much money has he saved?

Pete the Penguin waddled 3.5 feet from his nest. How many inches did he travel?

Mrs. Wilson makes baby quilts for the Cozy Cuddles Club. The club donates the quilts to the shelter. Last year she made 5 quilts each month. How many quilts did she make in the whole year?

3 more than 763

double 500

$$\begin{array}{r} 447 \\ -\ 48 \\ \hline \end{array}$$

Name: _____

There was a juggling class at the park last summer. There were 23 people in the class when it started. Only 17 people were in the class at the end. How many people dropped out of the class?

Sarah put daffodils and daisies in a vase. She put seven more daffodils than daisies in the vase. There are twenty-five flowers in all. How many daisies are in the vase?

The mailman spent 5.6 hours delivering mail today. Write that number in expanded form.

double 30

6 less than 746

Write this number:
5 thousands, 3 hundreds, 8 ones, 4 tens

On the first day of summer Jack picked apples. He put 10 apples in each basket. He filled 8 baskets. How many apples did Jack pick?

Robert bought 28 fritters. Fritters come in packages of 4. How many packs of fritters did he buy?

Kevin had $101.19 in his savings account. His neighbor gave him $7.50 for his birthday. He put it in his account. How much is in his account now?

$$\begin{array}{r} 77 \\ +\ \ 8 \\ \hline \end{array}$$

5 - 3 + 6 - 5

What number multiplied by two is ten?

word root **struct** can mean **build** **destruction, infrastructure, structure**

Name: _____

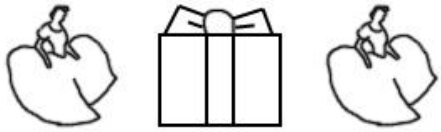

Draw 3 pictures in the correct order. Use each of the clues so you will know what to draw.

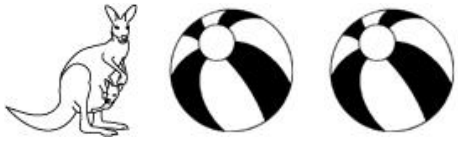

Draw 1 of these 3 pictures.
The picture IS in the correct spot.

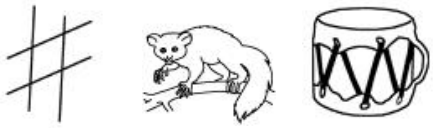

Draw 1 of these 3 pictures.
The picture IS in the correct spot.

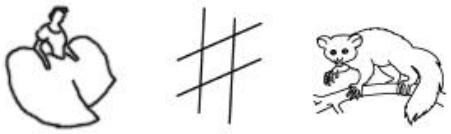

Draw 1 of these 3 pictures.
The picture IS in the correct spot.

Draw 1 of these 3 pictures.
The picture IS in the correct spot.

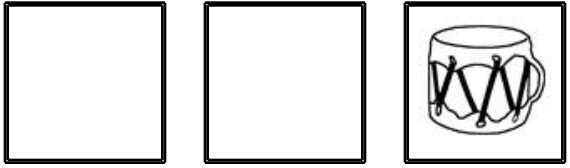

Draw the 3 pictures in the correct order:

Write this number:
3 tens, 2 hundreds

How many hours are there from 7 a.m. to 9 p.m.?

$$\begin{array}{r} 47 \\ -\ 9 \\ \hline \end{array}$$

6 + 3 - 1

11, 13, 15, 17, 19, 21, 23,

_____, 27

$$\begin{array}{r} 259 \\ +\ 27 \\ \hline \end{array}$$

$$\begin{array}{r} 479 \\ +\ 75 \\ \hline \end{array}$$

If you know
88 + 24 = 112
Then what is 88 + 23?

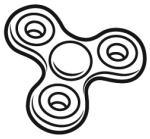

Write this number:
6 thousands, 4 hundreds, 3 ones

Name: _____

edHelper

Get a fidget spinner! Spin it.

I needed to spin _____ time(s) to finish.

13, _____, 17, 19, 21, 23, 25, 27, 29

6 - 4 + 4

Write this number:
7 tens, 4 ones, 8 thousands, 5 hundreds

R, N, Q, L, P, J, O, H, N, F, _____, D

$$\begin{array}{r} 48 \\ -\ \ 8 \\ \hline \end{array}$$

6 more than 656

190, _____, 210, 220, 230, 240, 250

4 + 1 - 3 + 1

$$\begin{array}{r} 259 \\ -\ \ 45 \\ \hline \end{array}$$

$$\begin{array}{r} 79 \\ +\ \ 7 \\ \hline \end{array}$$

double 300

double 30

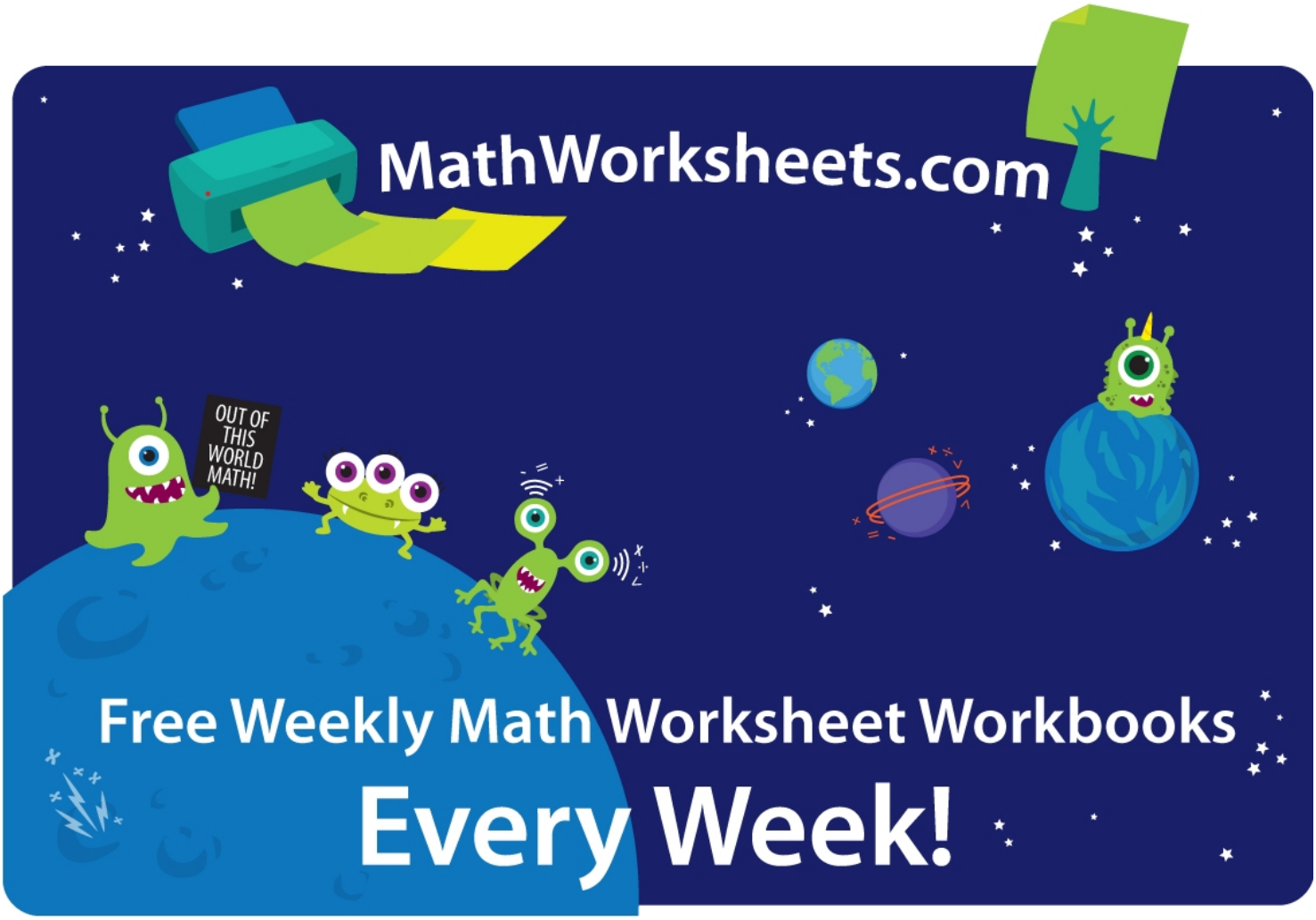
MathWorksheets.com
OUT OF THIS WORLD MATH!
Free Weekly Math Worksheet Workbooks
Every Week!

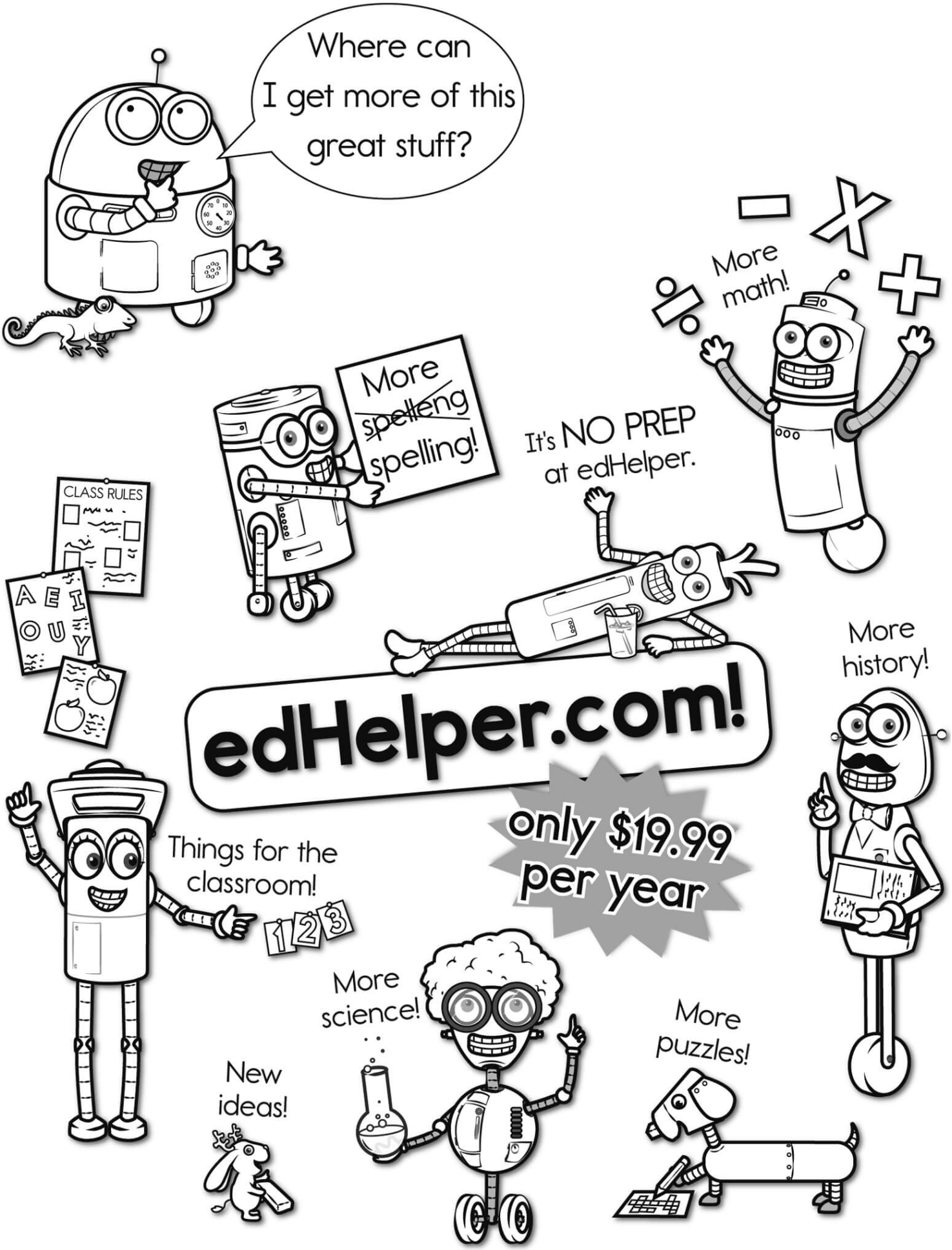
Where can I get more of this great stuff?
More math!
More spelling!
It's NO PREP at edHelper.
CLASS RULES
A E I O U Y
edHelper.com!
only $19.99 per year
More history!
Things for the classroom!
1 2 3
More science!
More puzzles!
New ideas!

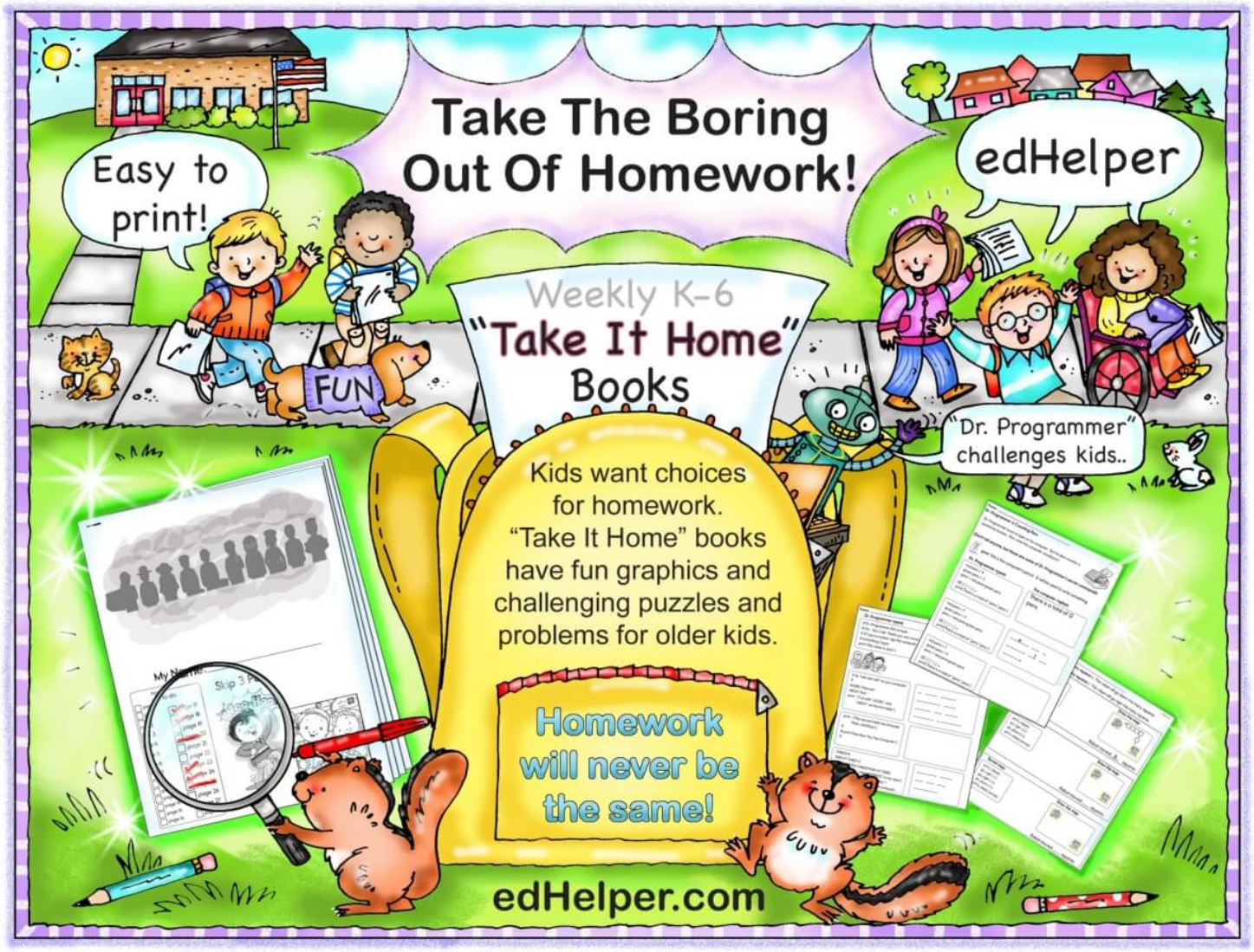
Take The Boring Out Of Homework!
Easy to print!
edHelper
Weekly K-6
"Take It Home" Books
FUN
"Dr. Programmer" challenges kids..
Kids want choices for homework. "Take It Home" books have fun graphics and challenging puzzles and problems for older kids.
Homework will never be the same!
edHelper.com