Name: _____

Holly needed new mittens. She went to the store. She looked at red mittens. She looked at blue mittens. She looked at green mittens. She didn't like any of the mittens. After looking and looking she found some white mittens. She liked the white mittens. The white mittens cost $4. She gave the clerk $5. How much money did she get back?

Adam was glad it was Hug a GI Day. Many of the people in his family were GIs. He was going to hug every one of them! His father and grandfather were GIs. His five uncles were GIs. His three older brothers were GIs and both of his aunts were GIs, too. How many GIs were in Adam's family?

59, ___, ___, 62, ___,

___, 65

A, I, B, J, C, K,

_____, L, E, M

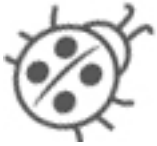

How many dots on the bug?

Hannah's grandfather owns a sheep ranch in Australia. On his ranch he has 471 white sheep and only 126 black sheep. How many sheep does he have in all?

Wendy made 15 cookies. She gave 8 cookies to her best friend. How many cookies are left?

Max ate 14 lemon drops. Then he ate 11 more. How many lemon drops did he eat in all?

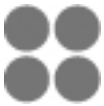

How many?

46, ___, ___, 49, ___,

___, 52, ___, 54, 55,

___, 57

6, 8, 10, 12, _____, 16,

18, 20

Name: _____

Hunter had fifty-three rocks in his collection. He gave Gavin eleven rocks. He gave Nathan eight rocks. How many rocks does Hunter have left?

Amanda has 22 noodles on her plate. Does she have about 20 noodles or about 30 noodles?

Miss Young made 51 ice cream cones. Of that number, 32 were chocolate. How many cones were not chocolate?

Write the numbers.

eight ___

eighteen___

twenty___

6 - 2 = ___

2 + ___ = 6

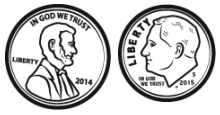

How much is this?

Sarah has a mass of 9 kilograms more than David. Jenna's mass is 2 kilograms less than Sarah's mass. If David's mass is 26 kilograms, what is Jenna's mass?

Erin liked the Hug Holiday. She got five hugs from her mother. She got four hugs from her father. She got three hugs from her sister. She got four hugs from her grandmother. How many hugs did Erin get in all?

Max wrote a story. It was about a polar bear. The bear's name was Philip. Philip liked to fish. He caught seven fish every day. How many fish would Philip the Polar Bear catch in five days?

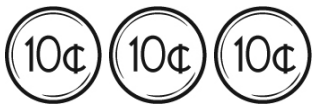

How much is this?

Amy loves reading. She read 3 books this month. She plans to read 7 more. How many books will she read this month?

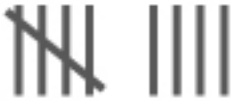

How many?

Name: _____

twenty-four minus nine equals

$$\begin{array}{r} 9 \\ -\ 1 \\ \hline \end{array}$$

9 + 2 = ___

19 + 2 = ___

thirty-six plus six equals

Estimate. Write an EVEN number. About how many pencils can you hold in your hand?

$$\begin{array}{r} 7 \\ +\ 6 \\ \hline \end{array}$$

A two-digit even number has a 3 in the tens place. The sum of the ones and tens digits is 11. What is the number?

Write these numbers in order from smallest to largest.

141, 215, 189, 130, 122

___, ___, ___, ___, ___

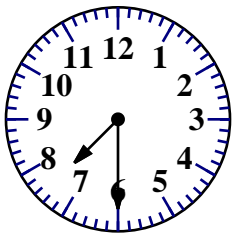

What time is it?

___:___

A, D, G, _____, M, P, S, V, Y

Draw 4 small squares. Then color in some to show $\frac{1}{2}$.

$$\begin{array}{r} 1\ 3 \\ +\ 1\ 0 \\ \hline \end{array}$$

Name: _____

Jack got 15 hugs on the Hug Holiday. His mother gave him 4 hugs. His father gave him 3 hugs. His sister gave him the rest of the hugs. How many hugs did his sister give him?	Jacob has a bag of candy. There are fifteen pieces of candy in the bag. Jacob ate four pieces of candy. How many pieces of candy are left?	Peter ate 18 ounces of chocolate ice cream. Jason ate 28 ounces of ice cream. How many ounces of ice cream did they eat in all?

Write how much to add or subtract.

22 (- 9) 13 (- 9) 4
Start with 22.
Subtract 9. Repeat.

6 ( ) 14 ( ) 22
Start with _____.
Add _____. Repeat.

2 ( ) 5 ( ) 8
Start with _____.
Add _____. Repeat.

19 ( ) 14 ( ) 9
Start with _____.
Subtract _____. Repeat.

1 ( ) 11 ( ) 21
Start with _____.
Add _____. Repeat.

19 ( ) 12 ( ) 5
Start with _____.
Subtract _____. Repeat.

7 ( ) 9 ( ) 11
Start with _____.
Add _____. Repeat.

11 ( ) 7 ( ) 3
Start with _____.
Subtract _____. Repeat.

8 ( ) 14 ( ) 20
Start with _____.

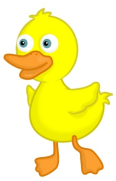

Add _____. Repeat.

6+200+30	35 + 91 = _____	2+400+10

Name: _____

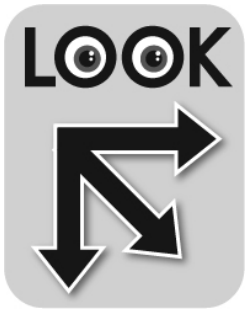

- [x] 3 + 2 = **5**
- [ ] 12 + 9 =
- [ ] 9 + 3 =
- [ ] 2 + 5 =
- [ ] 9 + 8 =
- [ ] 3 + 7 =
- [ ] 6 + 2 =
- [ ] 6 + 10 =
- [ ] 9 + 2 =
- [ ] 8 + 2 =
- [ ] 7 + 6 =

9	7	17	3	6	14	5	6	6	4	6	9	14	6	16	23
4	6	10	10	3	9	3	8	21	20	22	14	7	2	3	17
9	14	3	23	6	20	2	20	29	9	17	7	23	10	4	16
4	4	3	21	4	2	2	14	2	12	4	11	9	9	4	7
9	14	2	2	18	7	3	10	12	4	7	10	2	7	6	11
10	11	4	12	16	11	14	12	2	10	17	3	7	10	12	6
11	15	12	18	3	14	27	6	5	8	9	11	17	9	2	11
14	16	3 + 2 = 5			8	16	5	7	13	7	9	16	9	2	9
9	7	5	16	4	2	6	1	10	16	6	6	12	3	3	16
8	8	7	8	2	10	8	2	9	3	3	28	13	12	11	17
17	9	16	2	5	3	9	8	8	13	6	9	3	23	16	5
18	16	12	6	8	13	12	16	2	5	2	2	9	16	2	18
4	17	22	10	10	21	9	9	14	11	8	2	4	11	8	24
11	17	6	16	6	4	21	18	14	19	13	4	8	4	13	20

Write operation.

Write = sign.

Circle.

- [x] 9 + 7 = **16**
- [ ] 10 + 3 =
- [ ] 12 + 8 =
- [ ] 12 + 10 =
- [ ] 11 + 6 =
- [ ] 7 + 11 =
- [ ] 8 + 6 =
- [ ] 11 + 3 =
- [ ] 12 + 12 =
- [ ] 4 + 4 =
- [ ] 4 + 3 =

17	10	23	7	6	4	12	15	3	22	16	7	11	3	14	8
29	12	3	12	6	21	10	4	25	10	11	20	5	2	24	3
3	7	11	20	8	4	17	2	22	9	11	19	21	12	10	3
16	14	5	22	17	8	11	3	14	26	9	2	14	14	3	7
9	6	7	14	20	27	3	4	22	7	29	8	20	12	13	23
6	11	4	17	11	12	8	1	14	12	8	21	3	7	4	11
8	6	15	3	12	20	8	23	7	8	8	11	6	5	6	8
10	7	11	17	4	13	21	23	17	11	18	20	6	22	20	6
12	10	22	14	24	7	11	8	13	6	18	21	12	17	20	14
12	10	9 + 7 = 16			2	12	12	17	12	10	4	4	8	12	18
4	3	19	7	24	2	8	6	11	12	12	4	17	4	27	8
12	3	18	13	17	13	3	12	4	23	7	24	15	22	13	24
18	25	7	19	8	9	7	8	6	18	13	16	16	7	5	12

Name: _____

6 + 3 = _____

1 + 5 = _____

3 + 8 = _____

9 + 2 = _____

7 + 2 = _____

2 + 6 = _____

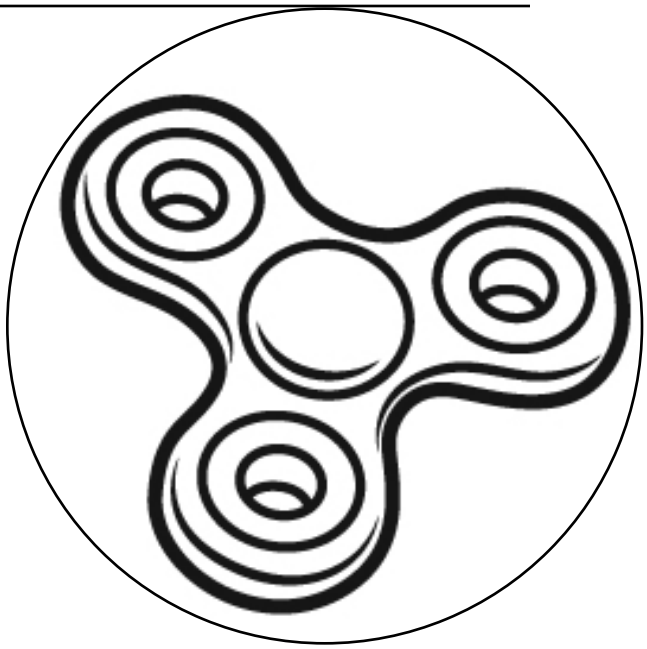

How many times do you need to spin?

I needed to spin _____ time(s) to finish the page.

8 + 9 = _____

4 + 7 = _____

5 + 8 = _____

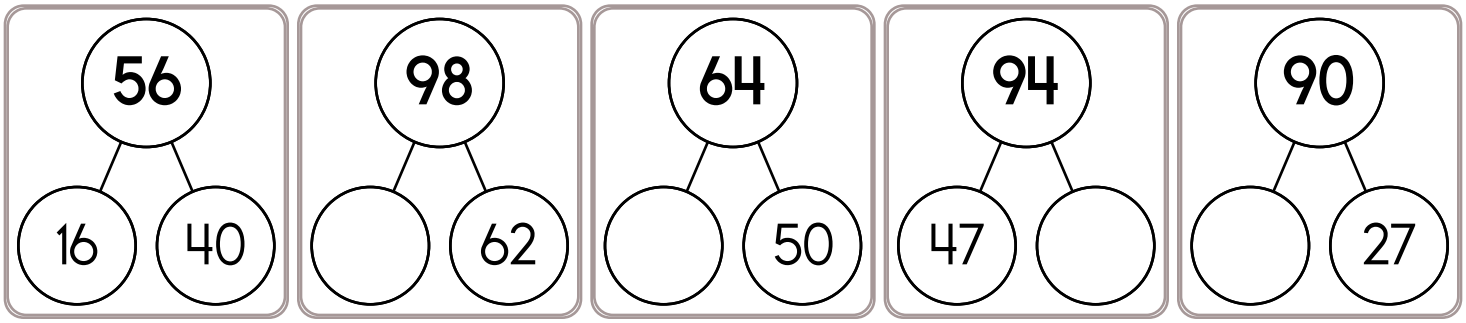

Spin fidget spinner. Quick!

I needed to spin _____ time(s) to finish.

7 + 5 = _____	7 + 4 = _____	9 + 7 = _____	3 + 8 = _____	4 + 9 = _____
7 + 3 = _____	4 + 3 = _____	4 + 7 = _____	8 + 5 = _____	5 + 6 = _____
3 + 7 = _____	4 + 8 = _____	5 + 7 = _____	7 + 4 = _____	7 + 9 = _____
7 + 3 = _____	6 + 5 = _____	6 + 5 = _____	8 + 3 = _____	7 + 5 = _____
7 + 8 = _____	5 + 8 = _____	9 + 4 = _____	3 + 4 = _____	3 + 5 = _____

7 + 3 = _____	7 + 8 = _____	3 + 8 = _____	6 + 3 = _____	3 + 7 = _____
3 + 6 = _____	7 + 4 = _____	5 + 9 = _____	4 + 3 = _____	6 + 6 = _____
6 + 5 = _____	4 + 9 = _____	7 + 5 = _____	9 + 4 = _____	4 + 7 = _____
8 + 3 = _____	9 + 5 = _____	4 + 4 = _____	5 + 8 = _____	6 + 4 = _____
9 + 8 = _____	10 + 4 = _____	5 + 9 = _____	7 + 3 = _____	3 + 8 = _____
8 + 3 = _____	7 + 7 = _____	3 + 3 = _____	4 + 5 = _____	3 + 8 = _____

Name: _____

42 + 23	96 + 56	91 + 73	25 + 37	45 + 52

April hugged 13 people. Emily hugged 33 people. How many more people did Emily hug than April?

Write the missing sign.

12 ___ 8 = 4

43 + 19 = _____

How many triangles can you find?
Color the smallest triangle you can find red.
Color the largest triangle you can find yellow.
(Hint: Look for small and big triangles.)

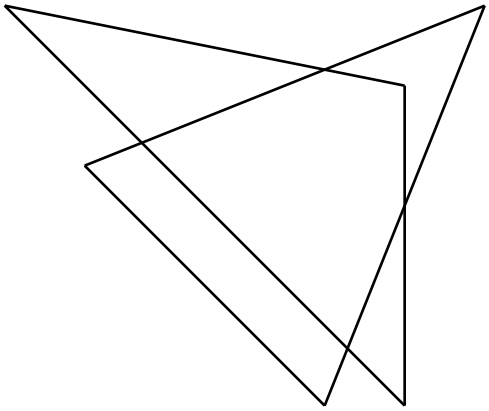

_____ triangles

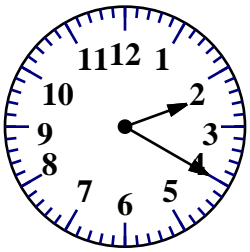

____ : ____

ten more than 561

100 more than 821

ten less than 633

ten more than 483

Circle the number that is less.

763 759

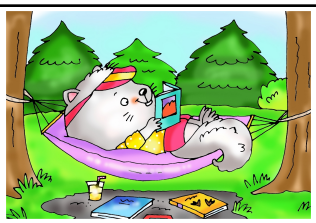

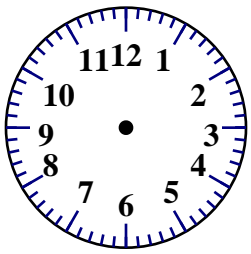

6 : 20

You will grow bigger as you get older. Name something that will get bigger over time.

_____

74
- 52

Write **gl** or **sm** to complete each word.

_____ ass _____ ell

_____ all _____ ile

Name: _____

Fill in the numbers.

39	
49	

	20

46	

74	

78	

40	

59	

	84

	49

55	

Write the final part of each math analogy.

52 tens : 520 :: 52 hundreds : _____

Explain why you think your answer is correct.

23 ____ 25 : 24 :: 56 ____ 58 : _____

Explain why you think your answer is correct.

Make 45.

_____ + 9	_____ + 21	_____ + 35
17 + _____	44 + _____	2 + _____
40 + _____	_____ + 34	13 + _____

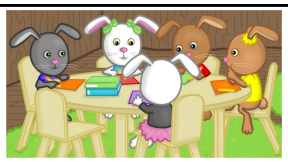

$$\begin{array}{r} 31 \\ +\ 45 \\ \hline \end{array}$$

Name: _____

6 = 1 + 5	◯ = 0 + 0	5 = 2 + ◯	4 = 0 + ◯	9 = ◯ + 3
◯ = 3 + 8	◯ = 5 + 3	◯ = 0 + 3	15 = 8 + ◯	◯ = 7 + 7

$$\begin{array}{r} 22 \\ +\ 10 \\ \hline \end{array}$$

$$\begin{array}{r} 66 \\ -\ 50 \\ \hline \end{array}$$

Ava has 8 squishies. She collects them! She has 4 red ones. The rest are yellow. How many squishies are yellow?

6, 12, 18, 24, _____, 36, 42

61, 76, 91, 106, 121, 136, 151, _____, 181

April started school with 12 pencils in her desk. She counted her pencils. She only has 8. How many pencils has she used?

p, e, e, p, e, e, _____, e, e, p, e, e

E, K, G, L, I, _____, K, N, M, O, O, P, Q, Q

7, _____, _____, _____, _____, _____, 19

What did you count by?

Name: _____

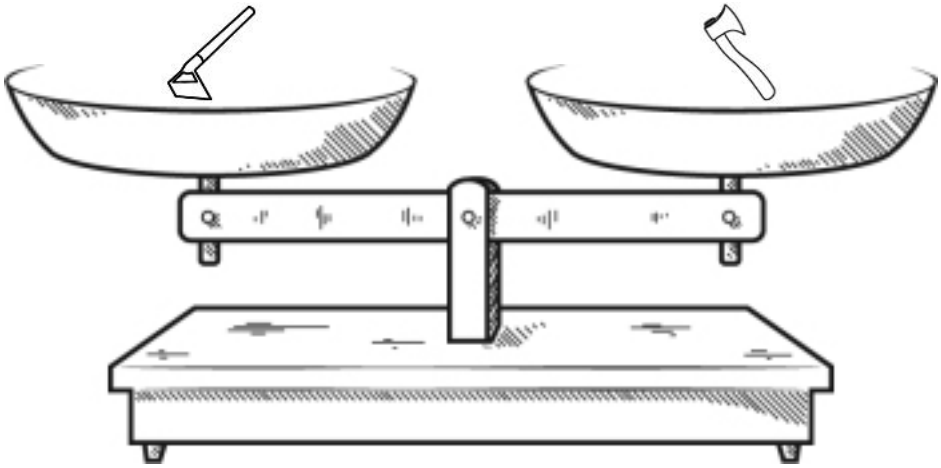

Look at the balance. What does it tell you? Write a sentence to explain.

_____

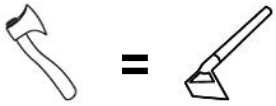

☐ True ☐ False

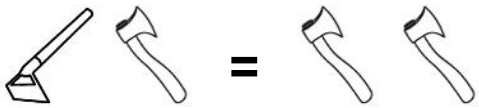

☐ True ☐ False

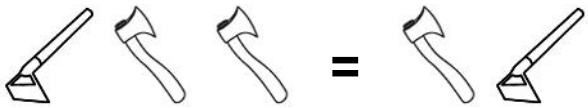

☐ True ☐ False

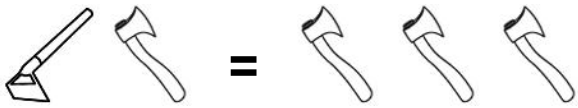

☐ True ☐ False

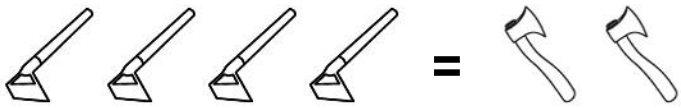

☐ True ☐ False

Did you find that two are true? If not, look again!
You should only mark TRUE if you are absolutely sure it is correct!

seven plus nine equals

$$\begin{array}{r} 32 \\ -\ 14 \\ \hline \end{array}$$

20, 30, _____, 50, 60, 70, 80

Name: _____

Find 2 equations hidden in each box. Good luck!

6 9 - 0 2

0 4 - 3

9 - 1 1

8 - 8

Write 2 equations: _____ _____

1 + 1 3 + 9 9

7 + 2 17 18

9 + 4 14 7 + 8

6 6 + 8 1

Write 2 equations: _____ _____

9 + 7 3 + 1 3

2 + 4 11 7

8 + 4 6 + 1 0 + 5

13 12 1 + 1

Write 2 equations: _____ _____

Name: _____

Get a fidget spinner! Spin it.

I needed to spin _____ time(s) to finish.

twenty-five minus eight equals

Estimate. Write an EVEN number. About how many pencils can you hold in your hand?

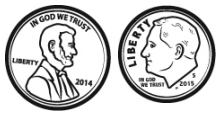

How much is this?

28 = __ tens + __ ones

77 = __ tens + __ ones

45 = __ tens + __ ones

30 = __ tens + __ ones

7 tens + 2 ones = ___

3 tens + 9 ones = ___

5 tens + 7 ones = ___

2 tens + 0 ones = ___

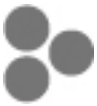

How many?

$$\begin{array}{r} 6 \\ -\ 3 \\ \hline \end{array}$$

28, ___, 30, ___, ___, 33

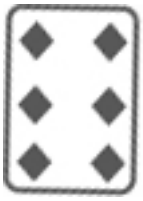

How many?

$$\begin{array}{r} 25 \\ +\ 10 \\ \hline \end{array}$$

$$\begin{array}{r} 53 \\ -\ 1 \\ \hline \end{array}$$

96, _____, _____, _____, _____, _____, 102

Name: _____

547
136
662
881

136 < 547 < 662 < 881

907
927
957
997

_____ > _____ > _____ > _____

111
773
437
158

_____ > _____ > _____ > _____

370
931
735
233

_____ < _____ < _____ < _____

05 : 30

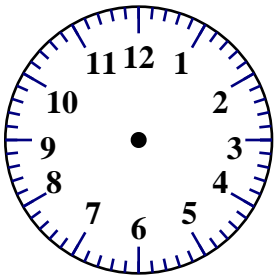

How many weekend days are there in three full weeks?

_____

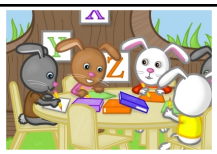

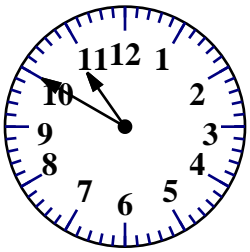

_____ : _____

$$\begin{array}{r} 72 \\ 36 \\ +\ 83 \\ \hline \end{array}$$

Write the words for each contraction.

couldn't

c						o	

wasn't

w					

$$\begin{array}{r} 2 \\ 3 \\ +\ 1 \\ \hline \end{array}$$

$$\begin{array}{r} 75 \\ -\ 35 \\ \hline \end{array}$$

Combine the words to make a compound word.

law + suit = _____

lark + spur = _____

Fifteen is an even number.

true false

word root **nov** can mean **new** **novice, novelty**

Name: _____

Complete the pattern.

20 25 30 35 _____ _____ _____ _____

6 9 12 15 _____ _____ _____ _____

45 54 63 72 _____ _____ _____ _____

18 24 30 36 42 _____ _____ _____

How many tally marks?

~~IIII~~ I

_____

It is your turn. Write X to make your move.

		O
	O	
		X

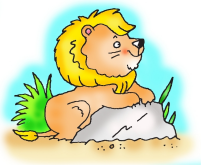

$$\begin{array}{r} 27 \\ +\ 81 \\ \hline \end{array}$$

45 - 31 = _____

ten less than 318

What month comes before November?

_____

8+100+80

When you take three away from me, the answer is five. What number am I?

_____

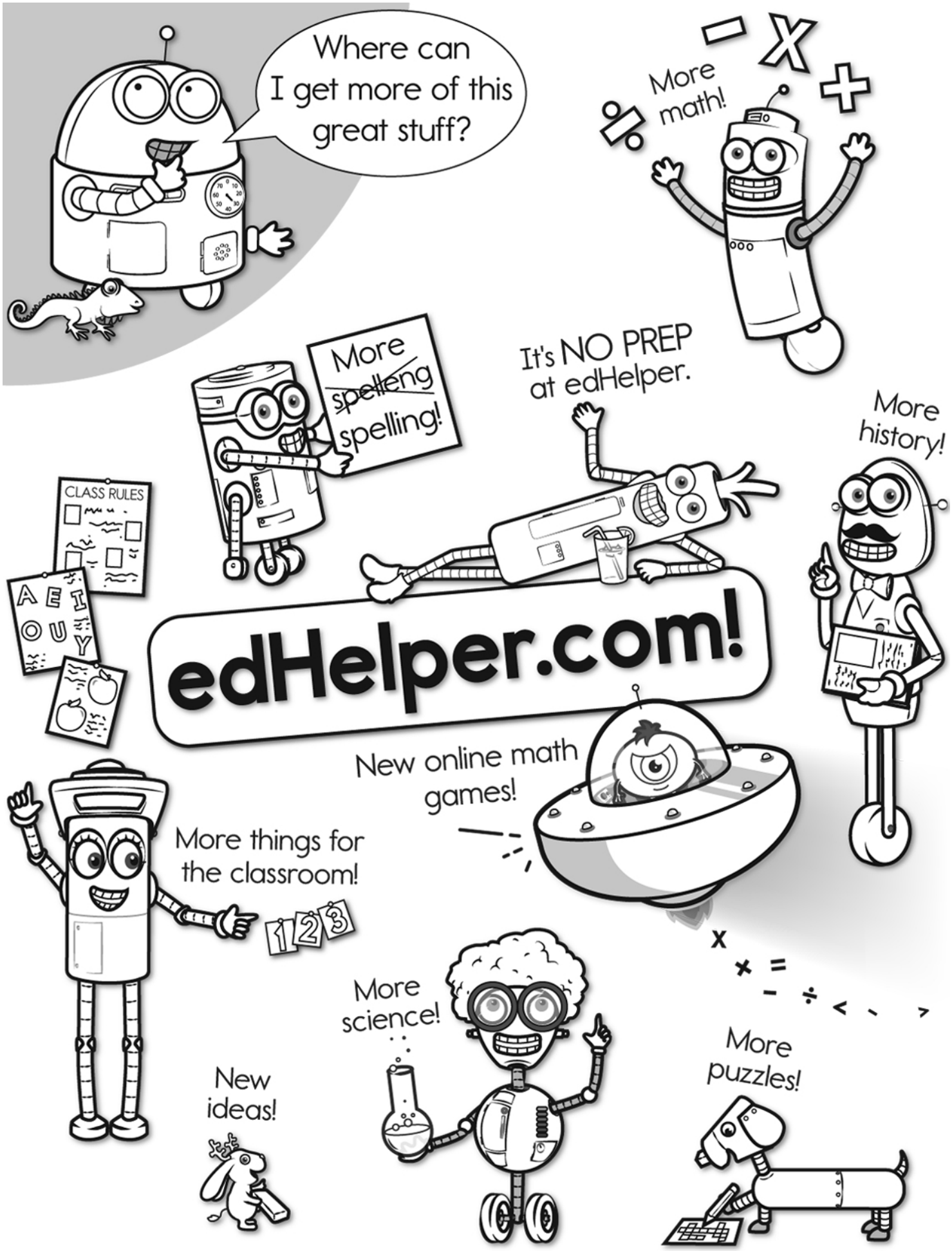

18 + 76 = _____

Where can I get more of this great stuff?
More math!
More spelleng spelling!
It's NO PREP at edHelper.
More history!
CLASS RULES
A E I O U Y
edHelper.com!
New online math games!
More things for the classroom!
1 2 3
More science!
More puzzles!
New ideas!

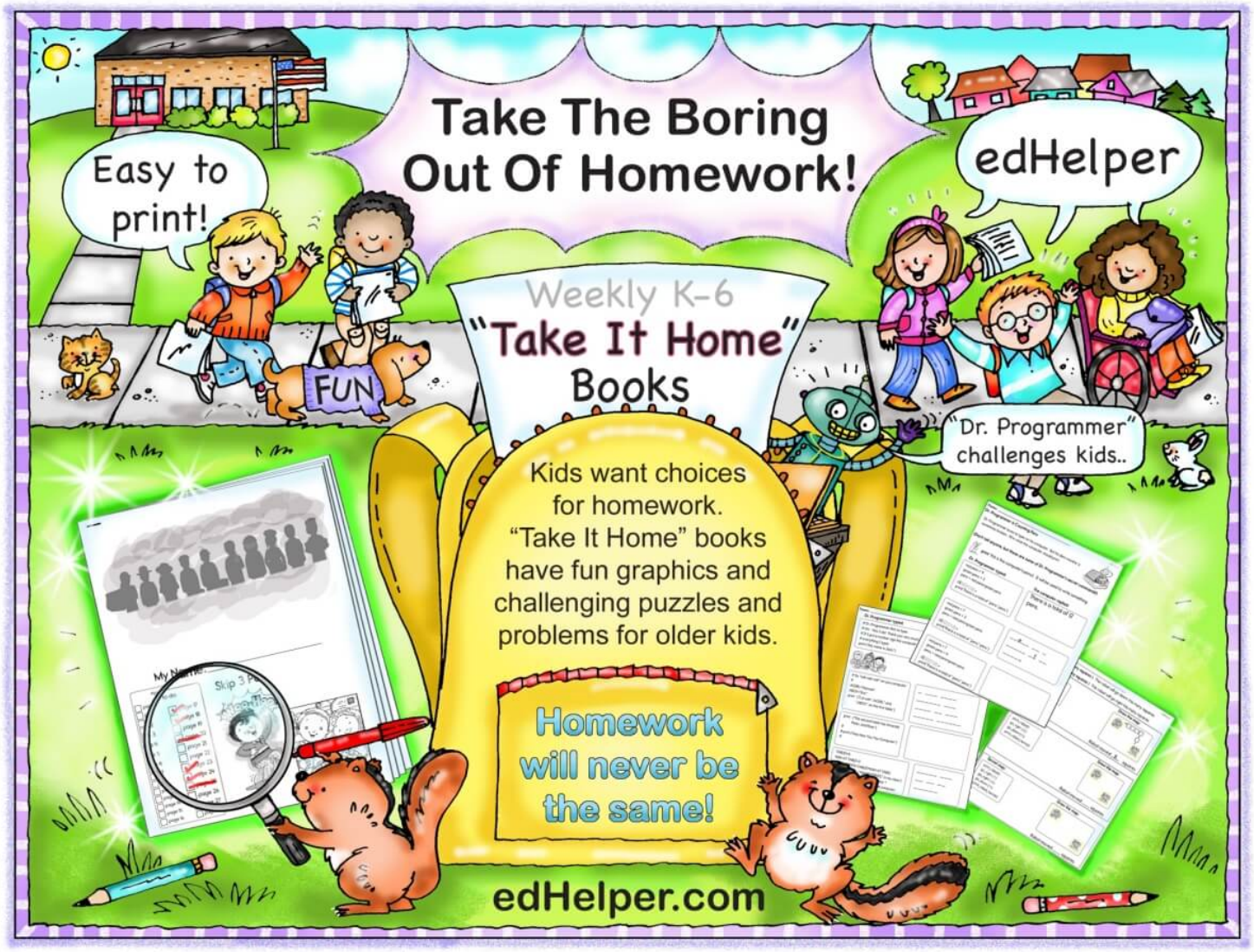
Take The Boring Out Of Homework!
Easy to print!
edHelper
Weekly K-6
"Take It Home" Books
FUN
"Dr. Programmer" challenges kids..
Kids want choices for homework. "Take It Home" books have fun graphics and challenging puzzles and problems for older kids.
Homework will never be the same!
edHelper.com