Name: _____

Cross off the number that does NOT belong.

7, 9, 11, 12, 13, 15, 17, 19, 21, 23

Why does _____ not belong in the pattern?

Cross off the number that does NOT belong.

49, 56, 59, 63, 70, 77, 84, 91, 98, 105

Why does _____ not belong in the pattern?

Name: _____

Fill in the numbers.

22	23	24		
32	33		35	
42				
52	53			

	35	36	37
		46	47
			57

	62	63
		83
	92	

	56	57		
65			68	

		15
		25
	44	
		55

		26
34		
44		
64		

37	

	65	
	75	
	85	86

	49	
		60
	69	70

42	

Name: _____

Alex has many shells. He found them at the beach. He put them in groups of 12. He has 5 groups and 6 shells left over? How many shells does he have?

Robert saw 12 turkeys. Kevin saw 17 turkeys. How many turkeys did they see in all?

There were 13 red shirts at the thrift shop. Ms. Johnson bought 4 of them. How many red shirts were left?

Write a word problem for 6 + 2 = 8.

Circle the number that is more.

863 872

500+80+6

Start each with 43.

Write 1 more _____

Write 1 less _____

Write 10 more _____

Write 10 less _____

Draw 43 tally marks.

Circle two numbers in each group to make 43.

41 7 2 1

13 20 15 23

23 21 28 15

7 + 7 + 1

○ 15 ○ 24 ○ 21

Which number has a 3 in the ones place?

○ 893 ○ 839 ○ 389

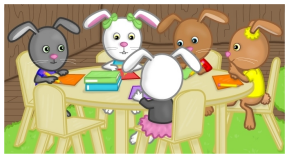

ninety-seven

○ 96 ○ 98 ○ 97

Name: _____

Five girls play soccer. Four more girls join them. How many girls play soccer?	Mrs. Dunne used 34 pieces of pepperoni on her pizza. Mr. Toms used 22 pieces. How many more pieces did Mrs. Dunne use than Mr. Toms?

Write how much to add or subtract.

7 (+ 7) 14 (+ 7) 21 (+ 7) 28 (+ 7) 35 (+ 7) 42 (+ 7) 49 (+ 7) 56

4 ( ) 9 ( ) 14 ( ) 19 ( ) 24 ( ) 29 ( ) 34 ( ) 39

64 ( ) 56 ( ) 48 ( ) 40 ( ) 32 ( ) 24 ( ) 16 ( ) 8

Write the final part of each math analogy.

2 groups of 10 : 5 groups of 4 :: 2 groups of 9 : _____

Explain why you think your answer is correct.

KPKPKPK____ : P :: GCGCGCG____ : _____

Explain why you think your answer is correct.

Write the missing sign.

12 ___ 2 = 14

400+5+40

30 + 37 = _____

Name: _____

Sean has 4 dimes, 1 nickel, and 12 pennies. How much money does he have?

Megan helped her mother pick up pecans. The pecans had fallen off the tree. Megan picked up 27 pecans. Her mother picked up 44 pecans. How many pecans did Megan and her mother pick up in all?

Gina's father had 33 roses. He put 15 roses in a vase. He put ferns in the vase, too. He sold the vase of roses to Mr. Jones. How many roses does he have left?

Write an addition number sentence using the numbers 3, 7, and 4.

_____

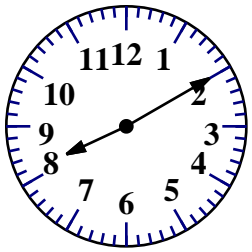

Jack is counting trucks. He counted four blue trucks. He counted six red trucks. He counted two brown trucks. How many trucks did he count in all?

_____ : _____

Circle the words.

listgetsnowsellyellowflocktradelowdropfloptoothrichart

farmerlonglistsnowroomlowthesebooktradeslicksellart

yellowbackpackfrontbroomharmartlinegetdaytrickart

6 3 + 2 4 = _____

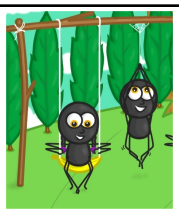

Combine the words to make a compound word.

war + ship = _____

pig + pen = _____

word root **loqu** can mean **speak** **eloquently, loquacious, loquaciousness**

Name: _____

Puzzle:

	4		14
			22
			21
20	17	20	+

Work Area:

	4		14
			22
			21
20	17	20	+

The sum for each column and row is given.

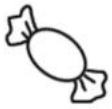 = _____ 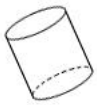 = _____ 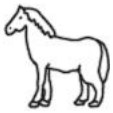 = _____

37, 38, ____, ____, 41,
____, ____, 44, ____,
____, ____, 48

$$\begin{array}{r} 44 \\ +\ \ 5 \\ \hline \end{array}$$

Estimate. Write an EVEN number. About how many pencils can you hold in your hand?

16 = ____ + 10
15 = ____ + 10
14 = ____ + 10

16, ____, 18, 19, ____,
____, ____

A, _____, E, G, I, K,
M, O, Q, S

$$\begin{array}{r} 1 \\ +\ 2 \\ \hline \end{array}$$

Rosa started school with 12 pencils in her desk. She counted her pencils. She only has 6. How many pencils has she used?

six plus seven equals

Name: _____

Draw a slide of the shape by moving the shape 2 dots to the right and 3 dots up.

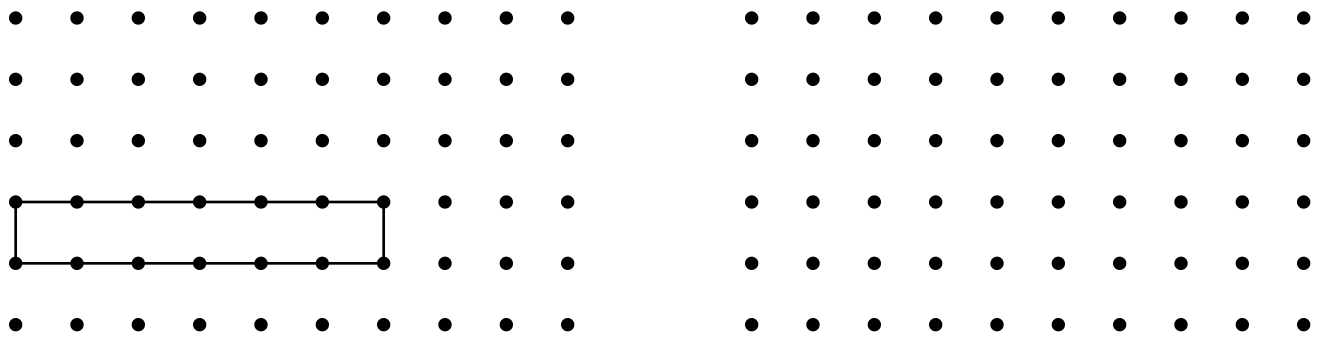

Draw a slide of the shape by moving the shape 3 dots to the right and 2 dots up.

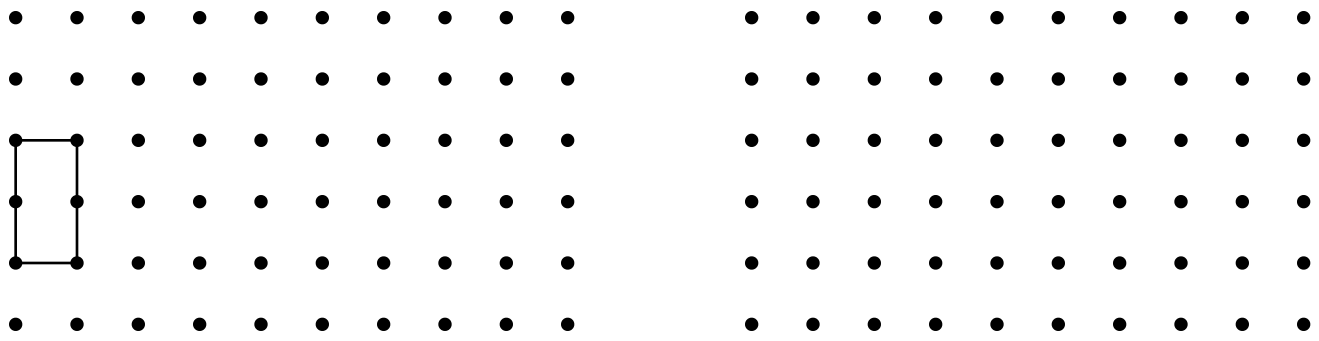

Draw a slide of the shape by moving the shape 1 dot to the left and 1 dot down.

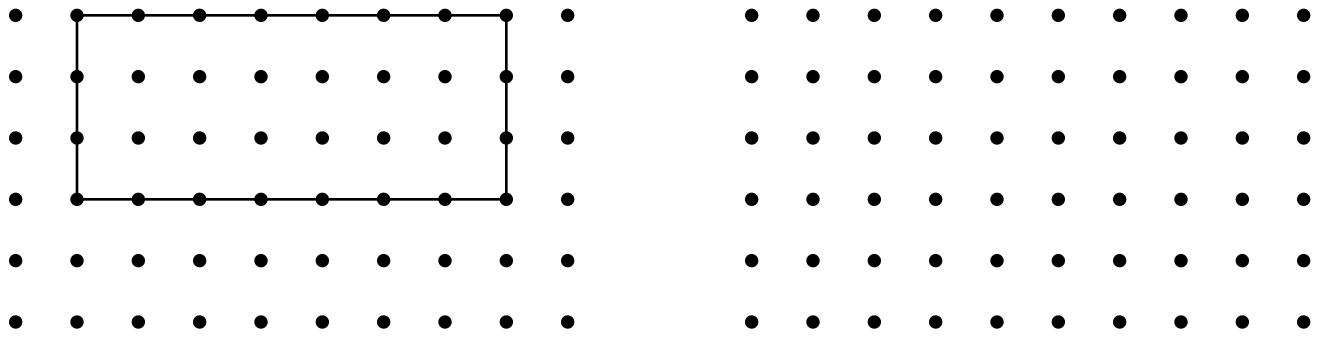

Name: _____

Color in the boxes.

13 or 16 = purple, 7 or 17 = yellow,

11 or 14 = orange, 12 or 9 = pink,

4 = green

What is the hidden number? _____

4 + 9	7 + 4	8 + 1	8 + 6	4 + 9	2 + 2	9 + 7
9 + 8	2 + 5	2 + 5	9 + 8	8 + 1	7 + 4	8 + 1
2 + 2	8 + 6	2 + 2	7 + 4	9 + 8	2 + 2	9 + 7
9 + 3	4 + 9	8 + 1	9 + 7	9 + 8	7 + 4	9 + 3
8 + 6	2 + 5	2 + 5	9 + 8	2 + 2	4 + 9	2 + 2
2 + 2	9 + 7	2 + 2	9 + 7	2 + 5	9 + 3	7 + 4
8 + 1	8 + 6	8 + 1	7 + 4	2 + 5	9 + 7	9 + 7
9 + 8	2 + 5	2 + 5	2 + 5	8 + 1	2 + 2	9 + 3

$$\begin{array}{r} 88 \\ -\ 62 \\ \hline \end{array}$$

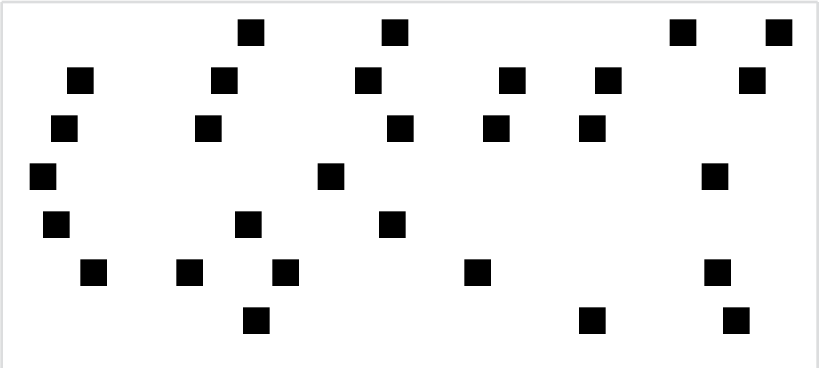

Take a guess and estimate how many squares are below. Then write the actual number.

Estimate: _____ Actual: _____

How close was your guess? _____

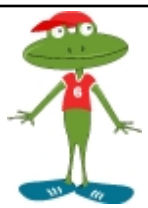

$$\begin{array}{r} 79 \\ -\ 40 \\ \hline \end{array} \qquad \begin{array}{r} 83 \\ +\ 34 \\ \hline \end{array} \qquad \begin{array}{r} 67 \\ -\ 43 \\ \hline \end{array}$$

Name: _____

Count by 3s.

8 , 11 , 14 , ____ , ____ , ____ , ____ , ____ , ____ , ____

Draw ONE continuous line that touches every box ONCE.
Count by 3s. Find the box with the number 8. Move up, down, right, or left.
Keep counting until you reach 74. Do not move into a spot with a ghost.

		23			14	
			71	74	11	8
		29				

How many days are there in two full weeks?

_____

75 - 41 = _____

Sarah needs to make 25 pretzels. She has made 11 pretzels. How many more pretzels does she need to make?

- ○ cami
- ○ kam
- ○ camee
- ○ came

It is your turn. Write X to make your move.

O	X	X
O		O
X	O	

$$\begin{array}{r} 16 \\ +\ 30 \\ \hline \end{array}$$

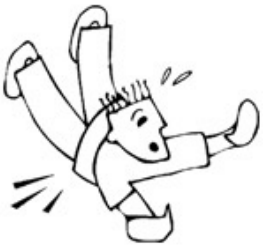

Read the word.
Clap your hand for each syllable.
How many syllables?

fall

1 2 3

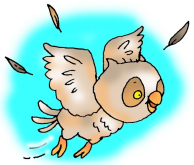

What is the fourth month of the year?

_____

Name: _____

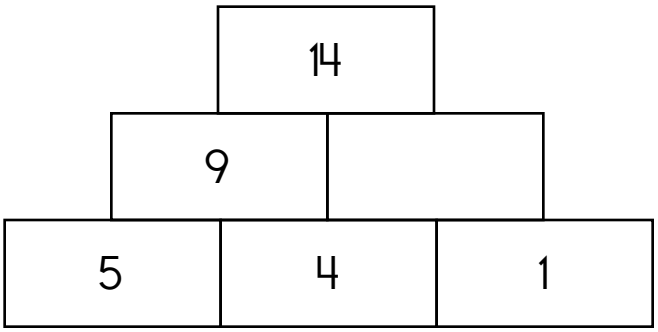

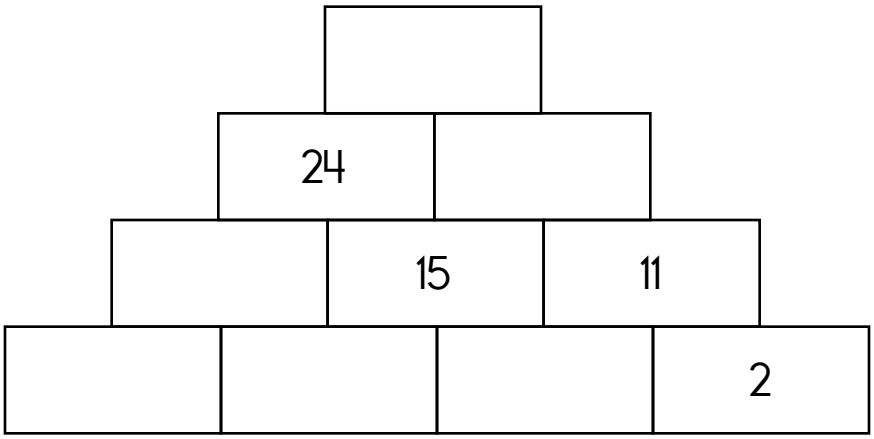

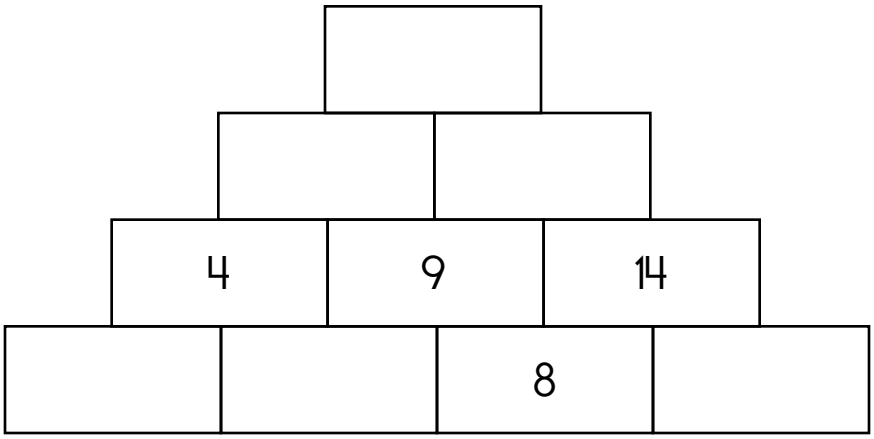

The block above is the sum of the two blocks below. Fill in the missing blocks.

two hundred eighty-three

$$\begin{array}{r} 90 \\ -\ 80 \\ \hline \end{array}$$

Write **gr** or **fr** to complete each word.

_____ee _____ow

_____esh _____ew

$$\begin{array}{r} 99 \\ -\ 66 \\ \hline \end{array}$$

Name: _____

Get a fidget spinner! Spin it.

I needed to spin _____ time(s) to finish.

$$\begin{array}{r} 4 \\ -\ 1 \\ \hline \end{array}$$

Rosa has 6 squishies. She collects them! She has 3 red ones. The rest are yellow. How many squishies are yellow?

11 + 10 = ___

11 + 13 = ___

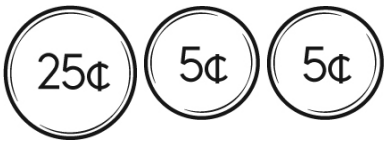

How much is this?

$$\begin{array}{r} 2\ 5 \\ +\ \ \ 4 \\ \hline \end{array}$$

$$\begin{array}{r} 1\ 2 \\ +\ 4\ 6 \\ \hline \end{array}$$

12, _____, _____, _____,

_____, _____, 24

What did you count by?

40, 50, 60, _____, 80,

90, 100, 110, 120, 130

Rosa took an empty half gallon milk carton and filled it with jelly beans. Write a number to estimate how many jelly beans are in the milk carton.

E, J, F, M, G, P,

_____, S, I, V

Write the numbers.

fifty ___

fifty-one___

eighty ___

eighty-four___

Write these numbers in order from largest to smallest.

208, 171, 155, 135, 120

___, ___, ___, ___,

___

Name: _____

Complete the pattern.

16 24 32 40 48 _____ _____ _____

50 60 70 80 90 _____ _____ _____

16 20 24 28 32 _____ _____ _____

9 12 15 18 21 _____ _____ _____

9 18 27 36 45 _____ _____ _____

15 20 25 30 35 _____ _____ _____

Write **gr** or **st** to complete each word.

_____ and _____ amp

_____ ay _____ ape

Circle the odd number.

5 16 8 6

4 12

Jacob carved 15 pumpkins for the party. He gave each one a silly grin. Rose carved 16 pumpkins for the party. How many did they carve in all?

$$\begin{array}{r} 8 \\ 4 \\ +\ 6 \\ \hline \end{array}$$

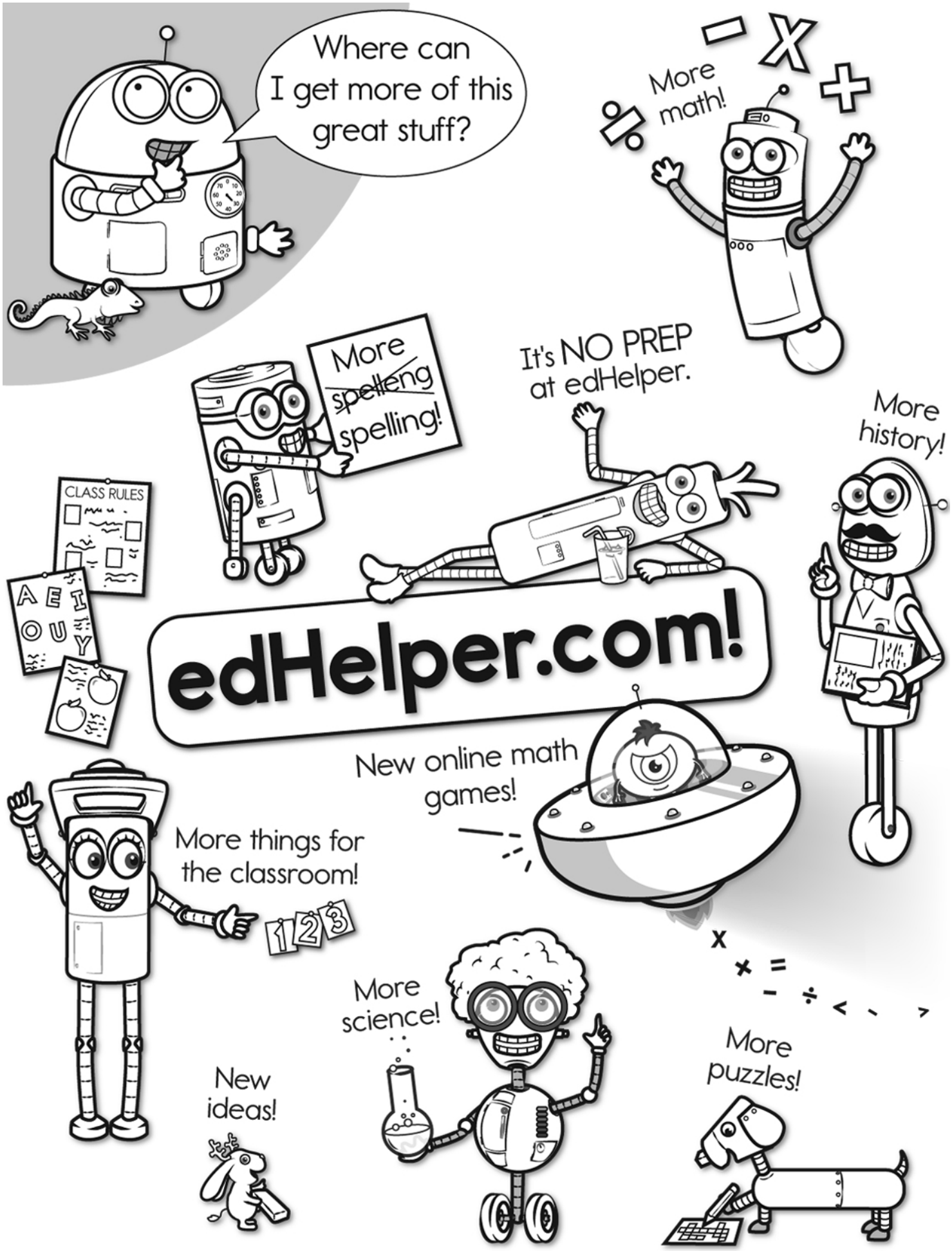
Where can I get more of this great stuff?
More math!
More spelleng spelling!
It's NO PREP at edHelper.
More history!
CLASS RULES
A E I O U Y
edHelper.com!
New online math games!
More things for the classroom!
1 2 3
More science!
More puzzles!
New ideas!

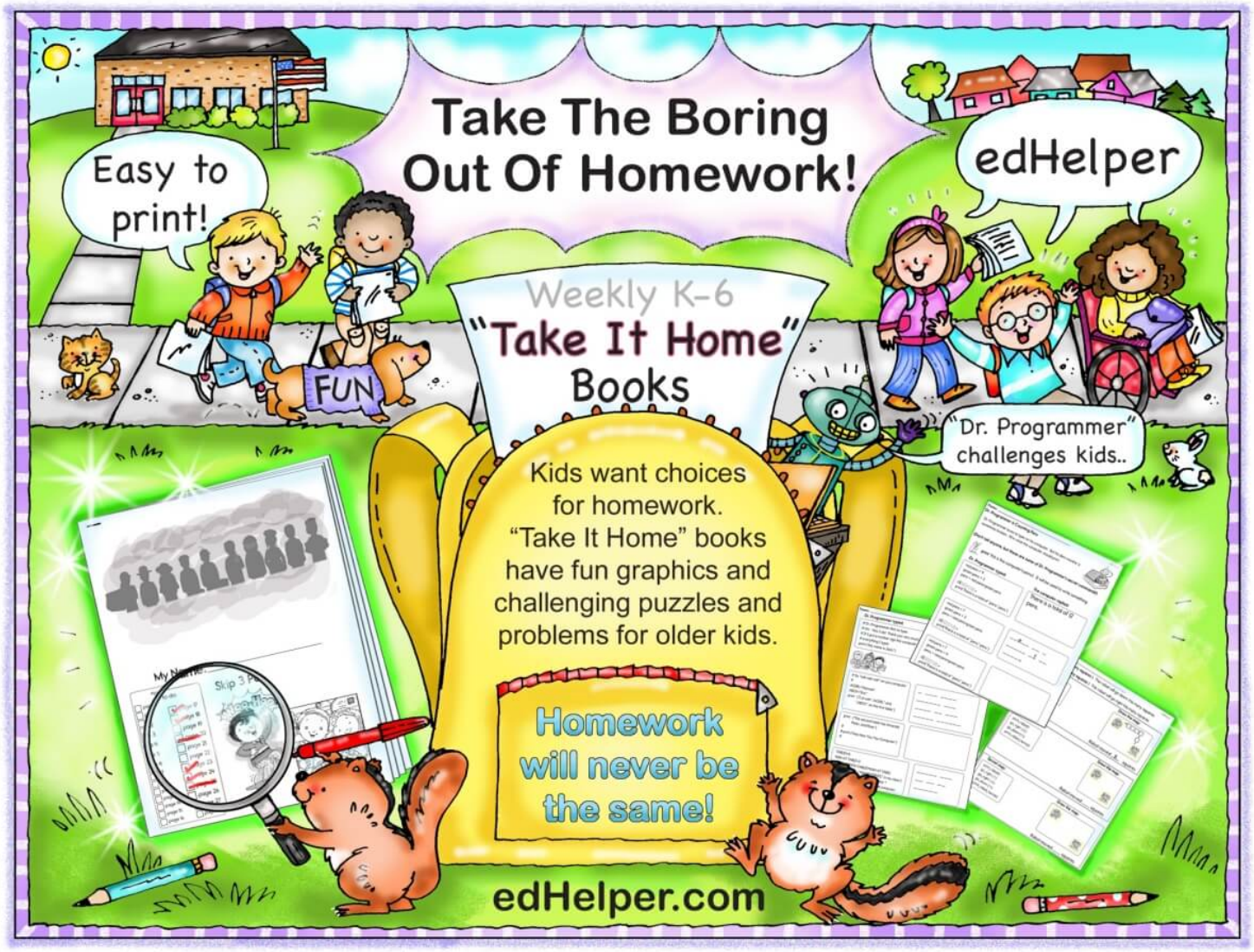
Take The Boring Out Of Homework!
Easy to print!
edHelper
Weekly K-6
"Take It Home" Books
FUN
"Dr. Programmer" challenges kids..
Kids want choices for homework. "Take It Home" books have fun graphics and challenging puzzles and problems for older kids.
Homework will never be the same!
edHelper.com