Name: _____

Complete the pattern.

8 16 24 32 40 48 ◯ □

45 54 63 72 81 90 ◯ □

40 50 60 70 80 90 ◯ □

9 12 15 18 21 24 □ □

Complete the pattern.

4 6 8 10 12 □ ◯ □

5 10 15 20 25 □ □ □

4 5 6 7 8 □ □ □

Name: _____

Complete the pattern.

21 28 35 42 49 _____ _____ _____

8 12 16 20 24 _____ _____ _____

30 36 42 48 54 _____ _____ _____

6 9 12 15 18 _____ _____ _____

Complete the pattern.

16 20 24 28 32 _____ _____ _____

40 48 56 64 72 _____ _____ _____

15 20 25 30 35 _____ _____ _____

Name: _____

Sarah has a $10 bill, 6 quarters, and 5 dimes. She paid $4.58 for her breakfast. How much money does she have left?

Sara has 4 quarters, 3 dimes, and 5 nickels. She spent 81 cents on a game. How much money does she have left?

Hannah wants to go to the juggling show. Tickets cost $1.50. She has 4 quarters and 2 nickels. How much more money does she need?

Jack bought 5 flags. Each flag cost 1 quarter and 7 pennies. How much did he spend in all?

Get your ruler. Draw a line using your ruler that is 3 inches long.

$$\begin{array}{r} 21 \\ +\ 66 \\ \hline \end{array}$$

- ○ nohtuk
- ○ nootebook
- ○ notibook
- ○ notebook

12 + 19 = _____

○ 37 ○ 29 ○ 31

10:00 a.m. to 12:00 p.m.

○ 11 hours ○ 3 hours
○ 7 hours ○ 2 hours

forty-two

○ 42 ○ 49 ○ 45

Name: _____

Get a fidget spinner! Spin it.

I needed to spin _____ time(s) to finish.

32, 40, 48, 56, _____, 72

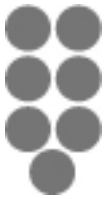

How many?

Write the numbers.

ten ___

eighteen___

twenty-two___

Erin took her empty backpack and filled it with tennis balls. Estimate how many tennis balls you think she was able to fit into her backpack.

There were nineteen kids on the playground. Four of them came inside to read. How many kids are still on the playground?

9, 9, 9, 8, 8, 9, 9, 9, 9, 8,

8, 9, 9, 9, 9, 9, 8, _____,

9, 9, 9, 9, 9, 9, 8, 8, 9, 9

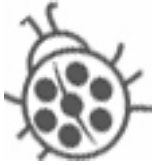

How many dots on the bug?

$$\begin{array}{r} 14 \\ +\ \ 5 \\ \hline \end{array}$$

56, 70, 84, 98, _____, 126,

140, 154, 168

Holly loves reading. She read 3 books this month. She plans to read 9 more. How many books will she read this month?

16 + 2 = ___

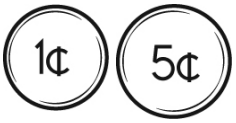

How much is this?

Name: _____

Mary had 29 smiley face stickers. She gave 12 stickers to Jane. How many stickers did she have left?

Jessica cooked 20 hot dogs. Her family ate all but 3 of them. How many hot dogs did they eat?

It takes 2 minutes to cook one pancake. How many minutes does it take to cook 2 pancakes?

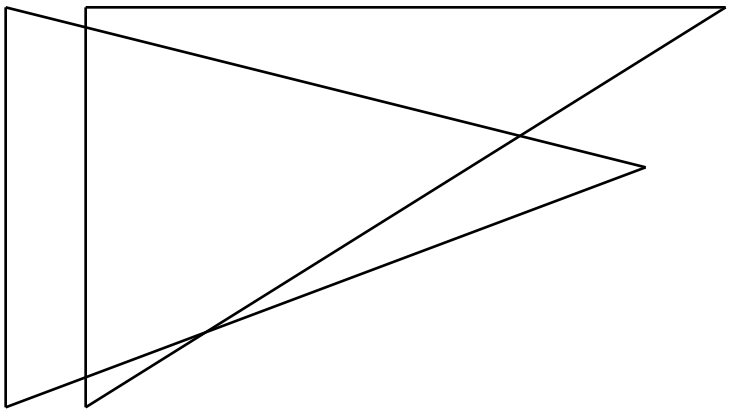

How many triangles can you find?
Color the smallest triangle you can find red.
Color the largest triangle you can find yellow.
(Hint: Look for small and big triangles.)

_____ triangles

$$\begin{array}{r} 21 \\ 11 \\ +\ 76 \\ \hline \end{array} \qquad \begin{array}{r} 49 \\ 69 \\ +\ 73 \\ \hline \end{array} \qquad \begin{array}{r} 57 \\ +\ 63 \\ \hline \end{array}$$

Thirteen is an even number.

yes no

four hundred ninety-four

08:00

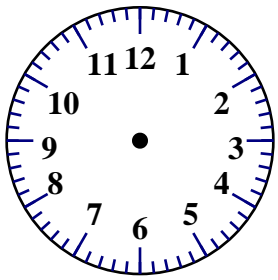

word root **re** can mean **again or back** **irrevocable, remittance, retract**

Name: _____

Complete each analogy with the best word.

ocean	sand	laws	power
green	wind	Sir	Sun
work			

night is to stars as

day is to _____

frog is to lake as

jellyfish is to _____

fire is to smoke as

energy is to _____

capital is to asset as

labor is to _____

board game is to rules as

government is to _____

car is to gasoline as

sailboat is to _____

carrot is to orange as

celery is to _____

ocean is to water as

beach is to _____

woman is to Ma'am as

man is to _____

R O I I R K E A L H O V A E S
L O S S O I I T A A E T L H N
E E P L W S C S A Y R Y A R I
B S S L E N A G R E E N P U G
P L A Y N I Y W K E T I O A H
E Y H R H O N P G Z R R G R T
R P B U L E T T E R S E S M R
L I S A S B E F N O S E I S R
I E A E A B M U S S C N R I Y
E N A E K H U O U R H E O N A
S L T M A C S W N N O K I I A
G R E E L O I A T X O S E G V
W E W A E M C V D S S Y M R S
S D E R A E I E K E E O E H S
N W S N I D A S F E E S N O V
R M K N S Y N W O R K P V R A
L E P T Y A S Y I C S R E N O
E G L Y R R N N A G H I G Y D
D G L E G S F E Y H A N G N S
I S G T S L N I U R I G A B L

CHOOSE • ARMS • NOSE
LEGS • LETTERS • COMEDY
HAY • GREEN • LOSS • PLAY
SIR • MUSICIANS • SUN
WORK • WAVES • SEE
SPRING • EGG • EGGS
NIGHT

Name: _____

0 1 2 3 4 5 6 7 8 9

Write numbers and then solve.

+ _____

1 6
+ 8 0
_____

+ _____

+ _____

+ _____

+ _____

Write numbers and then solve.

+ _____

+ _____

+ _____

+ _____

4
+ 8
_____

thirty-eight plus six equals

16 = ___ + 10

12 = ___ + 10

94, _____, _____, _____,

_____, _____, 100

1 4
+ 5 4
_____

18 = ___ + 10

9 3
- 9 1
_____

Sara started school with 12 pencils in her desk. She counted her pencils. She only has 8. How many pencils has she used?

5
- 1
_____

1 8
+ 1 0
_____

Name: _____

Fill in the numbers.

52		
	63	
		74
		84

28	

	15	16	17	
	25			
		36		
	45			

				48
		56	57	
				68
			87	88

36			39
		48	
		68	

33		
53		
63		
73		

13	14	
	24	
		35

42	

		78
	87	88
		98

	54

Name: _____

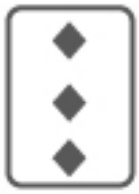

How many?

15, 17, 19, 21, 23, _____, 27, 29, 31

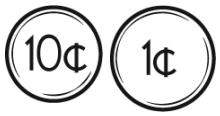

How much is this?

B, F, _____, N, R, V, Z

Emily is reading book 2 of the My Club series. There are 9 books in the series. After she finishes book 2, how many more books will she read to finish the series?

Write the number that is 2 more.

14 ___

98 ___

66 ___

Wendy has 9 squishies. She has 4 red ones. The rest are yellow. How many squishies are yellow?

three plus eight equals

56, 57, _____, _____, 60, _____, _____

48, 57, 66, 75, 84, _____, 102, 111, 120, 129

$$\begin{array}{r} 39 \\ -\ \ 7 \\ \hline \end{array}$$

7 - 5 = ___

5 + ___ = 7

$$\begin{array}{r} 53 \\ +\ \ 6 \\ \hline \end{array}$$

twenty-five minus eight equals

28, 29, _____, _____, _____, _____, _____, _____, _____, 37, 38, 39

Name: _____

It is your turn. Write O to make your move.

	O	X
X		
O		X

$$\begin{array}{r} 84 \\ -\ 63 \\ \hline \end{array} \qquad \begin{array}{r} 36 \\ -\ 34 \\ \hline \end{array} \qquad \begin{array}{r} 73 \\ -\ 20 \\ \hline \end{array}$$

Write the words into the boxes.

told • dirt • dear • swim • rode • slip • push • rush • book • stay
snap • dine

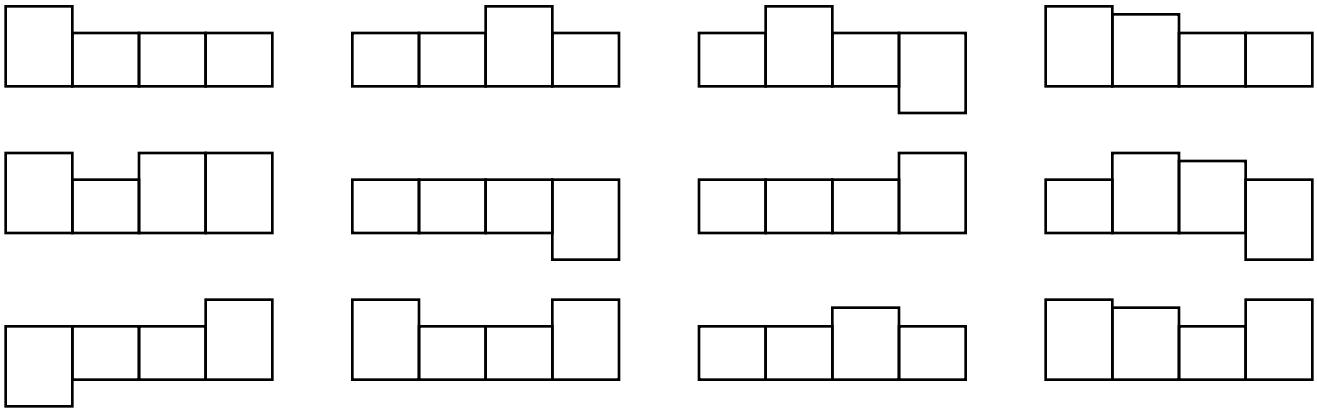

Fill in the blanks using numbers from the fact family.

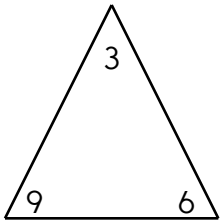

☐ + ☐ = ☐

☐ + ☐ = ☐

☐ - ☐ = ☐

☐ - ☐ = ☐

You are going to a party one week after April 8. A week is 7 days. What is the date of the party?

_____

$$\begin{array}{r} 93 \\ -\ 42 \\ \hline \end{array}$$

$$\begin{array}{r} 78 \\ -\ 43 \\ \hline \end{array}$$

Name: _____

83 - 38 = _____

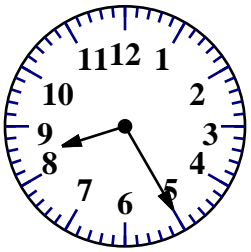

```
  44
- 14
```

____ : ____

Leilani put 15 slices of pineapple in a bowl. She ate four slices. Her sister ate three slices. How many slices of pineapple were left?

900+6+40

```
  77
- 42
```

617

I am in the hundreds place.

What number am I? _____

I am one number more than the number in the tens place.

What number am I? _____

28 + 78 = _____

Write the missing sign.

8 ___ 4 = 12

n	a	u	s	o	d	u	m	t	e
u	o	f	g	q	v	y	o	o	c
t	y	a	j	g	c	q	t	o	i
a	g	g	h	b	t	n	s	i	g
i	a	g	n	i	e	b	e	u	n
s	q	c	e	b	i	p	b	i	a
n	u	o	y	g	e	c	c	x	s
t	n	o	o	p	s	b	s	o	v

Look for these words BACKWARDS in the word search:

ice spoon best
sang being you

You will grow bigger as you get older. Name something that will get bigger over time.

_____

When you take 2 away from me, the answer is 6. What number am I?

_____

```
  92
+ 55
```

```
  16
+ 22
```

```
  23
+ 55
```

word root **intro** can mean **into** **introvert, introduce**

Name: _____

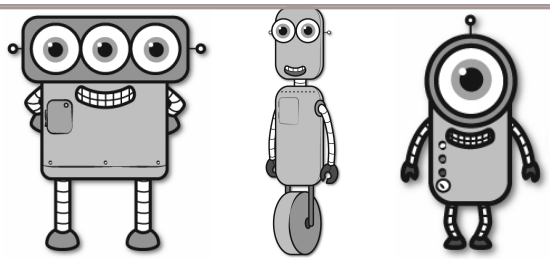

Peter Anne Eric

11 • 5 • 21

Facts

Peter is five years old.

Anne is six years older than Peter.

Eric is sixteen years older than Peter.

How old is Peter? _____

How old is Anne? _____

How old is Eric? _____

55, 60, _____, 70, 75, 80,

85, 90

16 + ___ = 20

___ + 17 = 21

$$\begin{array}{r} 47 \\ -\ \ 1 \\ \hline \end{array}$$

85, 102, 119, _____, 153,

170, 187, 204, 221, 238

7, _____, _____, _____,

_____, _____, 25

What did you count by?

V, Q, 9, 1, V, Q, 9, 1, V,

_____, 9, 1, V, Q, 9, 1, V

Name: _____

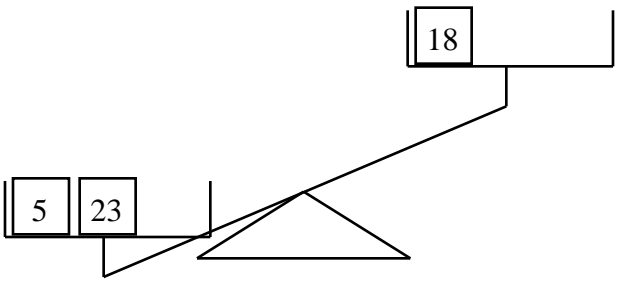

5 + 23 > 18

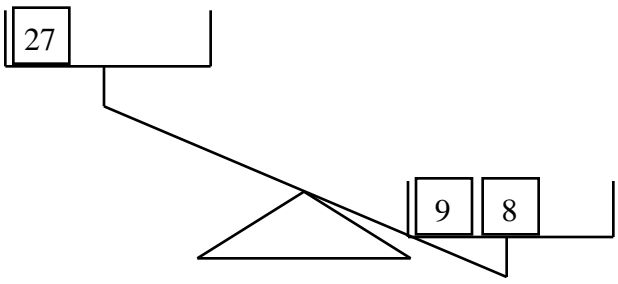

___ > ___ ___ ___

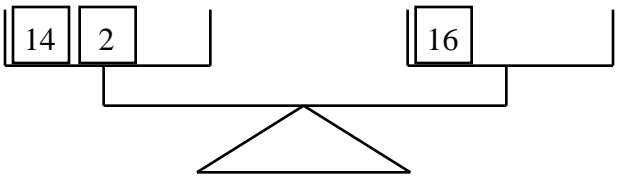

___ ___ ___ = ___

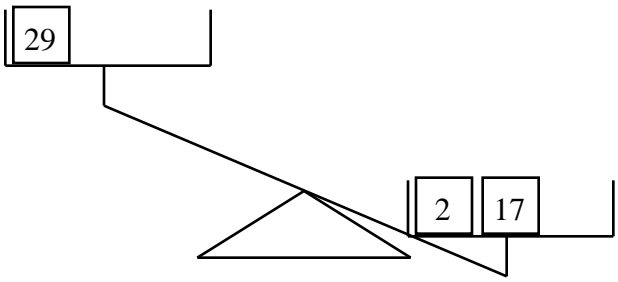

___ > ___ ___ ___

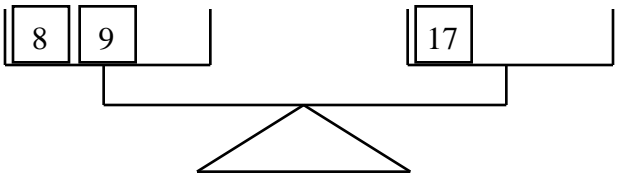

___ ___ ___ ___ ___

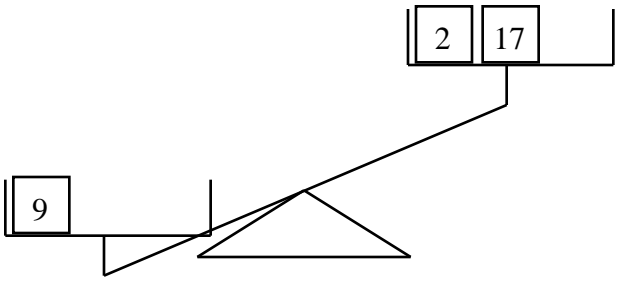

___ ___ ___ ___ ___

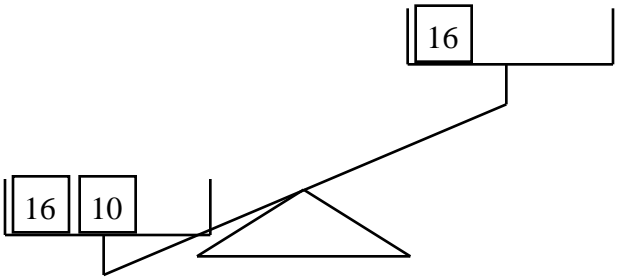

___ ___ ___ ___ ___

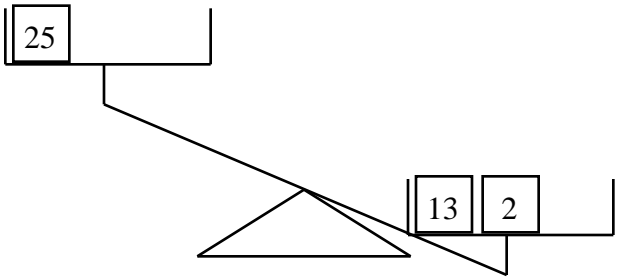

___ ___ ___ ___ ___

Name: _____

Anne's sister is a toddler. Anne baby-sits for 1 hour and 20 minutes each day. If she starts at 4:20 p.m., what time is she finished?

Alex is making hot chocolate for his friends. He has mugs that hold 1 pint each. He is making 3.5 gallons of hot chocolate. How many mugs can he fill?

Connor and his father made coleslaw. They used five and one-fourth cups of cabbage, one cup of carrots, and a third of a cup of onions. How many cups of coleslaw did they make?

Name: _____

Complete the pattern.

2 4 6 8 10 ___ ___ ___

7 14 21 28 ___ ___ ___ ___

20 30 40 50 ___ ___ ___ ___

24 30 36 42 48 ___ ___ ___

71	79	50	84	32	23
+ 31	+ 51	+ 85	+ 25	+ 62	+ 66

across →

2. 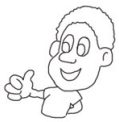 ___e___

4. 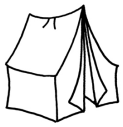 ___en___

down ↓

1. 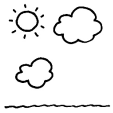 s___ ___

3. 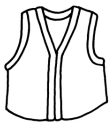 ve___ ___

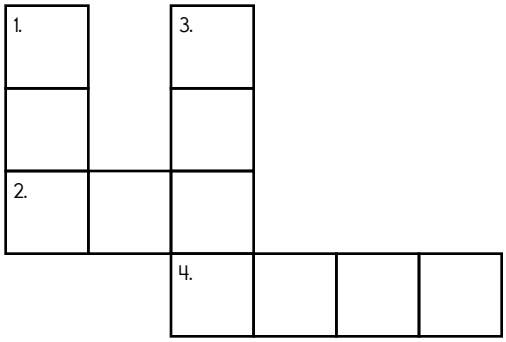

word root **nov** can mean **new** **innovate, novice, renovation**

Subscribe to Get Answer Keys

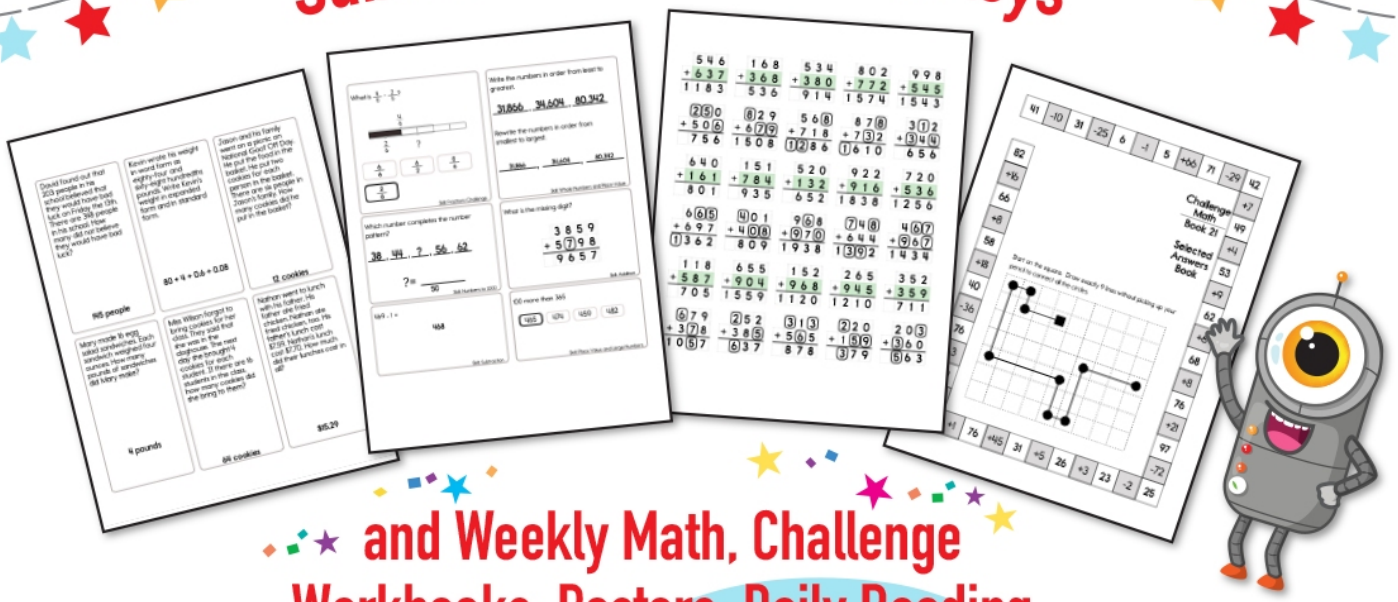

and Weekly Math, Challenge Workbooks, Posters, Daily Reading, and so much more!

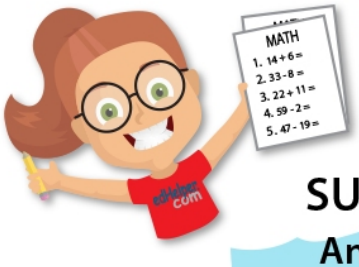

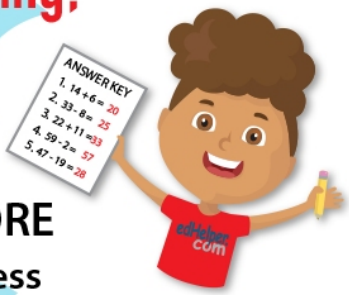

SUBSCRIBE TO RECEIVE EVEN MORE

Answer Keys • Effective Activities • Access to as many printables as you need!

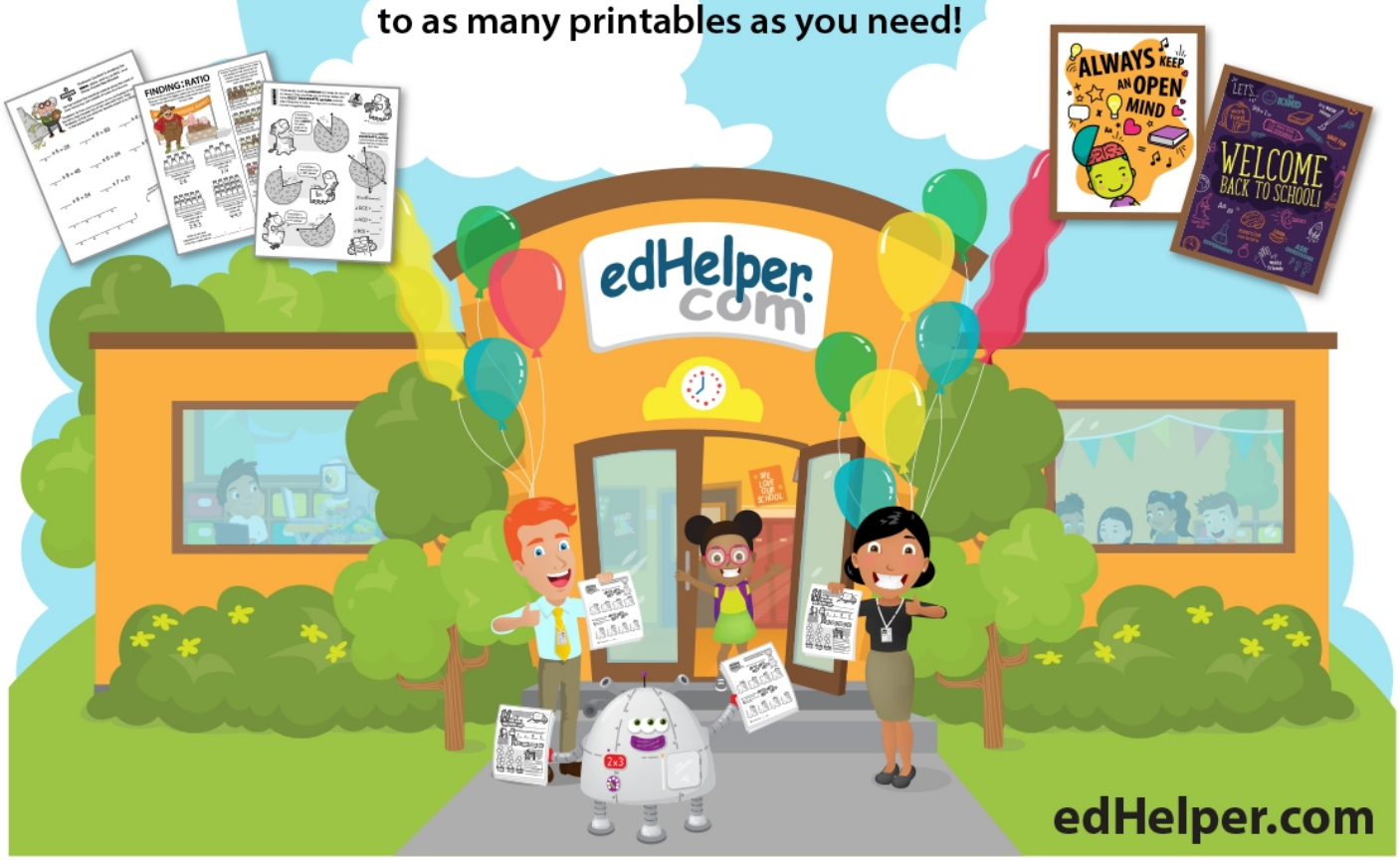

edHelper.com

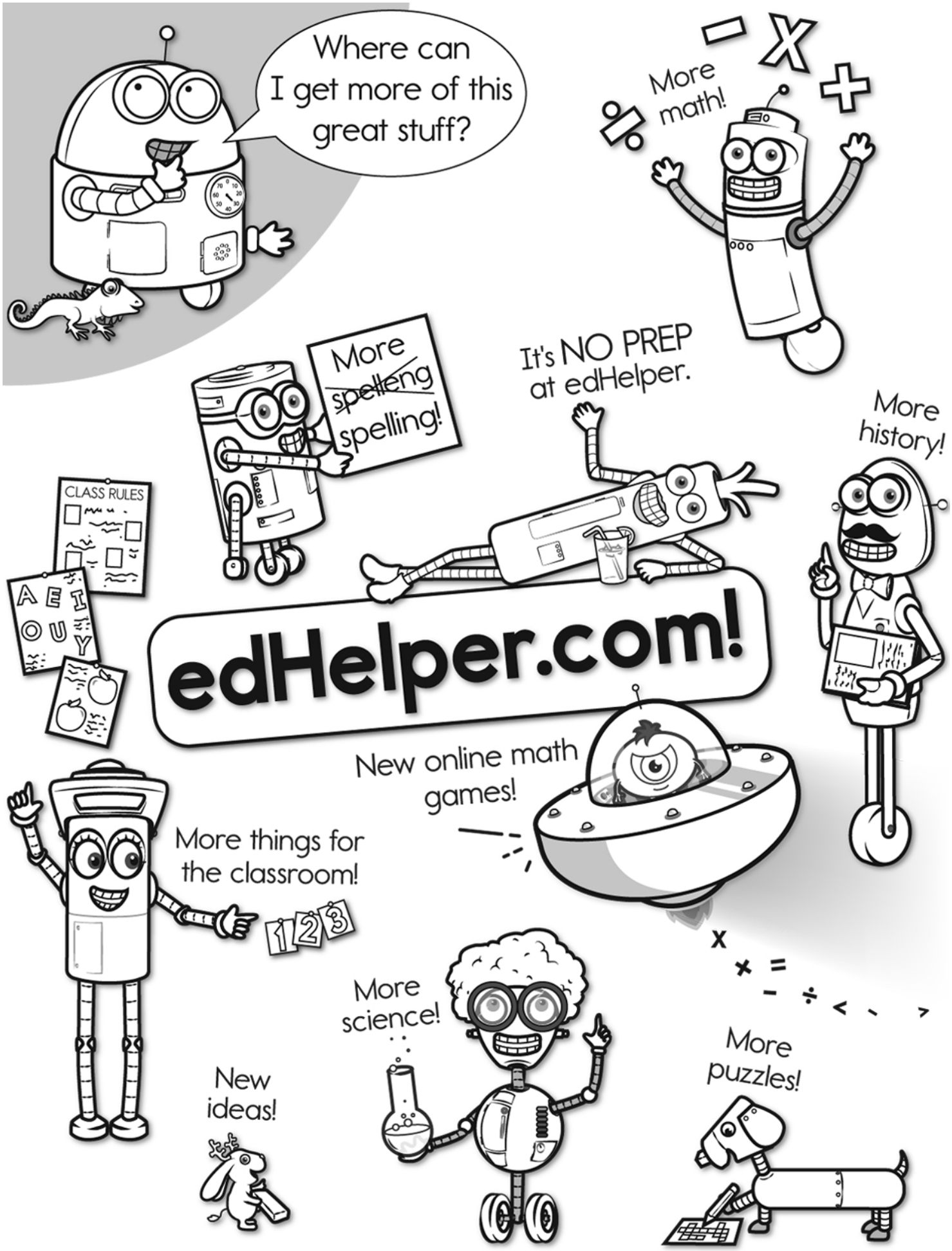
Where can I get more of this great stuff?
More math!
More spelleng spelling!
It's NO PREP at edHelper.
More history!
CLASS RULES
A E I O U Y
edHelper.com!
New online math games!
More things for the classroom!
1 2 3
More science!
More puzzles!
New ideas!

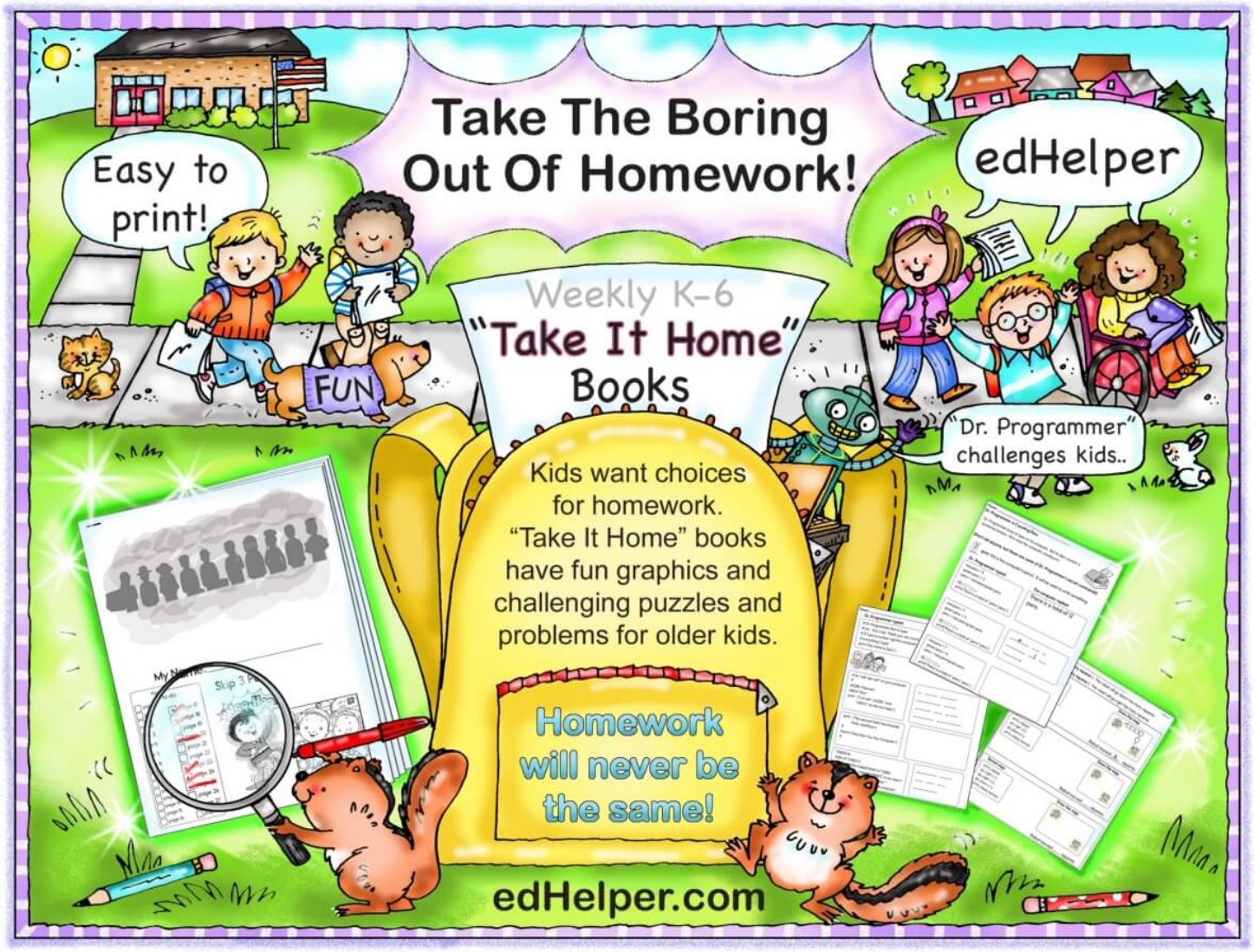
Take The Boring Out Of Homework!
Easy to print!
edHelper
Weekly K-6
"Take It Home" Books
FUN
"Dr. Programmer" challenges kids..
Kids want choices for homework. "Take It Home" books have fun graphics and challenging puzzles and problems for older kids.
Homework will never be the same!
edHelper.com