Name: _____

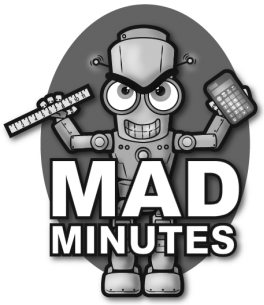

12	9	5	3	5	11
- 9	- 3	- 4	- 3	- 2	- 9
12	12	8	5	6	4
- 7	- 9	- 5	- 2	- 6	- 2

12 - ___ = 10	___ - 5 = 5	4 - ___ = 0
___ - 4 = 1	10 - ___ = 5	___ - 9 = 2
___ - 4 = 7	8 - ___ = 2	10 - ___ = 2
___ - 5 = 2	___ - 6 = 1	4 - ___ = 1

23 = 12 + 11	21 = ___ + 11	14 = 6 + ___	17 = ___ + 10
13 = 9 + ___	12 = ___ + 10	12 = 10 + ___	17 = 7 + ___

Name: _____

953 + 705 =	254 + 764 =	561 + 413 =	449 + 956 =	736 + 846 =
□3□ + 5□6 = 1447	309 + 2□7 = 5□6	□64 + 30□ = 1□72	768 + □2□ = 1□93	26□ + □□6 = 700
298 + 366 =	277 + 170 =	640 + 595 =	537 + 593 =	632 + 887 =
71□ + 618 = □□30	695 + □□□ = 1584	962 + 8□□ = □809	□27 + 66□ = □94	□31 + 5□□ = 955
710 + 137 =	794 + 596 =	299 + 599 =	112 + 519 =	179 + 766 =
137 + □9□ = □29	□4□ + 275 = □20	□3□ + 769 = 1□08	2□4 + □38 = 10□2	□70 + 618 = □□8

Name: _____

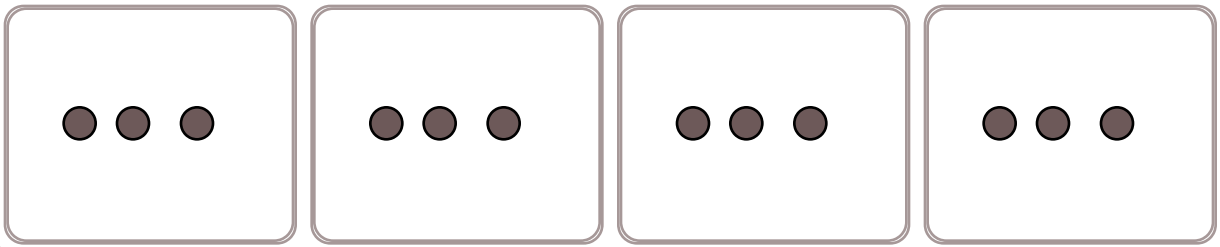

Draw equal groups to represent the equation.

4 x 3 =

= _____

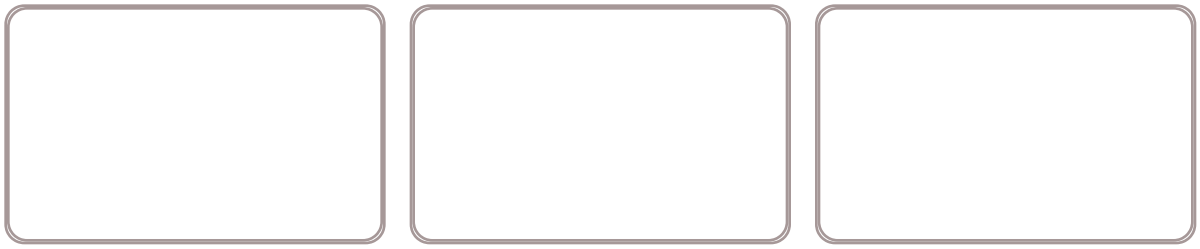

3 x 4 =

= _____

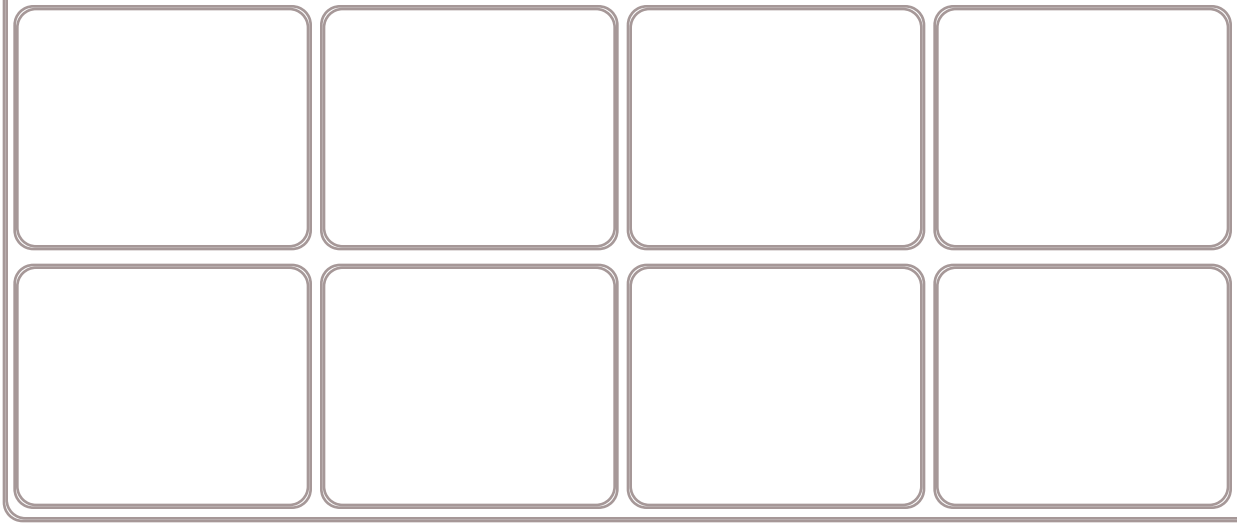

8 x 5 =

= _____

Make your own equation with equal groups.

Name: _____

Only use a pencil to write the numbers on the blank lines. You do not need any scrap paper! Solve it in your head. If you forget a number, then start over. Cool, huh?

Mental Math

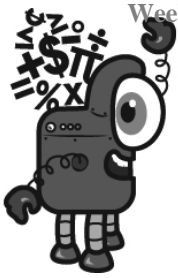

= Do it in your head!

imagine 5 in your head subtract 5 Write the number. ____ A	imagine 3 in your head add 1 add 7 Write the number. ____ ____ B C	imagine 6 in your head add 3 double it Write the number. ____ ____ D E	imagine 4 in your head add 3 subtract 3 add 9 Write the number. ____ ____ F G

What is the sum?

A + B + C + D + E + F + G

____ ____

Wow! Great job! That's the answer, but do you know how to SPELL the number?

____ ____ ____ ____ __e__ ____ __n__

7 before 15 _____	5 after 14 _____	9 after 13 _____
3 before 19 _____	3 after 16 _____	6 after 11 _____
1 before 16 _____	8 after 19 _____	1 after 18 _____
8 before 18 _____	7 after 15 _____	2 after 17 _____

Name: _____

Baba Nina made 25 blini. Her family ate 13 of them. How many blini were left?

Wendy needs to make 19 pretzels. She has made 12 pretzels. How many more pretzels does she need to make?

Anne picked 11 apples. Amanda picked 6 apples. How many apples did they pick in all?

Eric's dog had six puppies. He gave his best friend a puppy. He gave his teacher a puppy. He gave his aunt two puppies. How many puppies did he have left?

$$\begin{array}{r} 54 \\ +\ 84 \\ \hline \end{array}$$

two hundred ninety-three

$$\begin{array}{r} 74 \\ -\ 67 \\ \hline \end{array} \qquad \begin{array}{r} 49 \\ -\ 40 \\ \hline \end{array}$$

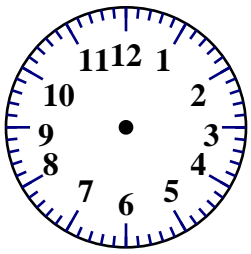

8 : 45

How many weekend days are there in three full weeks?

_____

Name: _____

Complete the pattern.

20 24 28 32 36 40 ☐ ○

18 24 30 36 42 48 ☐ ☐

5 10 15 20 25 30 ○ ☐

2 3 4 5 6 7 ○ ☐

Complete the pattern.

40 50 60 70 80 ☐ ☐ ☐

21 28 35 42 49 ☐ ☐ ☐

18 27 36 45 54 ☐ ☐ ☐

Name: _____

Complete the pattern.

12 15 18 21 24 _____ _____ _____

10 12 14 16 18 _____ _____ _____

8 16 24 32 40 _____ _____ _____

4 5 6 7 8 _____ _____ _____

Complete the pattern.

12 16 20 24 28 _____ _____ _____

50 60 70 80 90 _____ _____ _____

16 24 32 40 48 _____ _____ _____

Name: _____

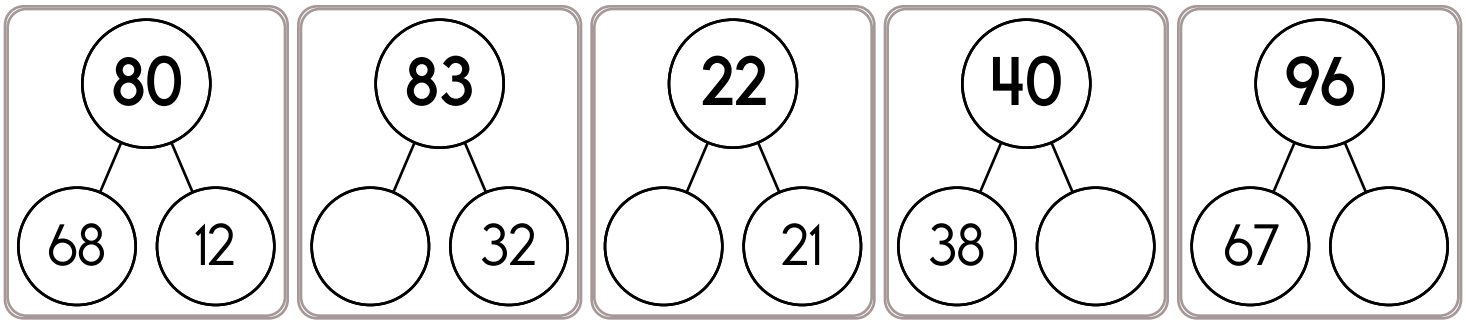

Get a fidget spinner! Spin it. I needed to spin _____ time(s) to finish.

3 + 4 = _____	3 + 7 = _____	4 + 8 = _____	8 + 5 = _____	3 + 6 = _____
8 + 9 = _____	8 + 4 = _____	4 + 3 = _____	9 + 5 = _____	5 + 8 = _____
5 + 8 = _____	3 + 3 = _____	5 + 9 = _____	5 + 7 = _____	8 + 8 = _____
4 + 7 = _____	9 + 3 = _____	8 + 5 = _____	9 + 8 = _____	9 + 5 = _____
7 + 3 = _____	7 + 6 = _____	3 + 8 = _____	6 + 9 = _____	6 + 6 = _____
7 + 4 = _____	6 + 7 = _____	5 + 8 = _____	6 + 8 = _____	7 + 5 = _____
9 + 5 = _____	6 + 4 = _____	6 + 3 = _____	5 + 6 = _____	3 + 7 = _____
8 + 4 = _____	4 + 8 = _____	8 + 6 = _____	3 + 7 = _____	7 + 3 = _____

6 + 9 = _____	4 + 7 = _____	4 + 8 = _____	3 + 9 = _____	9 + 9 = _____
3 + 10 = _____	5 + 9 = _____	2 + 3 = _____	4 + 5 = _____	6 + 4 = _____
7 + 4 = _____	5 + 7 = _____	7 + 4 = _____	3 + 8 = _____	4 + 4 = _____
7 + 5 = _____	8 + 6 = _____	4 + 6 = _____	8 + 4 = _____	4 + 3 = _____
3 + 8 = _____	6 + 3 = _____	4 + 6 = _____	5 + 7 = _____	9 + 3 = _____
7 + 5 = _____	3 + 7 = _____	8 + 9 = _____	7 + 3 = _____	8 + 3 = _____
7 + 6 = _____	7 + 9 = _____	5 + 6 = _____	3 + 6 = _____	6 + 4 = _____

Name: _____

Write how much to add or subtract.

9 (+ 9) 18 (+ 9) 27
Start with 9.
Add 9. Repeat.

3 ( ) 5 ( ) 7
Start with _____.
Add _____. Repeat.

26 ( ) 16 ( ) 6
Start with _____.
Subtract _____. Repeat.

21 ( ) 14 ( ) 7
Start with _____.
Subtract _____. Repeat.

17 ( ) 9 ( ) 1
Start with _____.
Subtract _____. Repeat.

4 ( ) 8 ( ) 12
Start with _____.
Add _____. Repeat.

2 ( ) 5 ( ) 8
Start with _____.
Add _____. Repeat.

15 ( ) 10 ( ) 5
Start with _____.
Subtract _____. Repeat.

8 ( ) 14 ( ) 20
Start with _____.
Add _____. Repeat.

$$\begin{array}{r} 39 \\ -\ 16 \\ \hline \end{array}$$

four hundred forty-eight

100 less than 665

$$\begin{array}{r} 41 \\ +\ 38 \\ \hline \end{array}$$

$$\begin{array}{r} 44 \\ -\ 12 \\ \hline \end{array}$$

$$\begin{array}{r} 97 \\ -\ 23 \\ \hline \end{array}$$

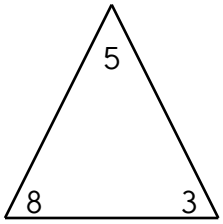

Fill in the blanks using numbers from the fact family.

[ ] + [ ] = [ ]

[ ] + [ ] = [ ]

[ ] - [ ] = [ ]

[ ] - [ ] = [ ]

Name: _____

Count by 4s.

52 _____ _____ _____ _____ _____

_____ _____ _____ _____ 92 _____

ten less than 396

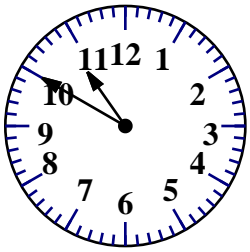

_____ : _____

Color in the boxes.

11 or 8 = black, 3 or 7 = pink,

13 or 5 = blue

What is the hidden number? _____

3 + 4	5 + 6	2 + 1	3 + 4	5 + 6	1 + 7
5 + 6	1 + 7	1 + 7	3 + 4	2 + 1	5 + 6
2 + 3	5 + 8	2 + 3	5 + 8	2 + 3	2 + 3
5 + 8	2 + 1	2 + 1	1 + 7	5 + 6	2 + 3
2 + 3	5 + 6	5 + 6	3 + 4	3 + 4	2 + 3
5 + 8	5 + 8	5 + 8	5 + 8	2 + 3	2 + 3
2 + 1	5 + 6	3 + 4	1 + 7	3 + 4	5 + 8
5 + 6	1 + 7	2 + 1	3 + 4	2 + 1	2 + 3
3 + 4	3 + 4	5 + 6	5 + 6	2 + 1	2 + 3

- ○ beok
- ○ bookk
- ○ bukk
- ○ book

Circle the third letter.

J C R M Z Q X S

$$\begin{array}{r} 10 \\ +\ 36 \\ \hline \end{array}$$

Write an addition number sentence using the numbers 8, 7, and 1.

_____

Fourteen is an even number.

true false

Name: _____

You are a detective. Decode each secret number.

The secret number is:

2			8
a	b	c	d

Check:

2 (a) + ___ (b) = 7

___ (c) + 8 (d) = 12

Use these clues:

9 5 2 7 5 2 4 3 0 8

a. fifth digit from the right
b. second digit from the left
c. seventh digit from the left
d. first digit from the right

The secret number is:

___	___	___	___	___
a	b	c	d	e

Check:

___ (a) + ___ (b) = 9

___ (c) + ___ (d) = 4

Use these clues:

4 4 5 0 1 1 3 9 2

a. seventh digit from the right
b. first digit on the left
c. fourth digit from the right
d. seventh digit from the left
e. second digit from the left

The secret number is:

___	___	___	___	___	___
a	b	c	d	e	f

Check:

___ (a) + ___ (b) = 6

___ (c) + ___ (d) = 3

Use these clues:

8 3 0 5 0 0 1 9

a. seventh digit from the left
b. fifth digit from the right
c. second digit from the left
d. sixth digit from the right
e. first digit from the right
f. sixth digit from the left

Name: _____

Get a fidget spinner! Spin it.

I needed to spin _____ time(s) to finish.

96, _____, _____, _____,

_____, _____, 102

$$\begin{array}{r} 24 \\ +\ 10 \\ \hline \end{array}$$

C, H, M, _____, W

Write the number.

___ one hundred

___ six hundred forty

___ three hundred

eighteen

Estimate. Write an EVEN number. About how many pencils can you hold in your hand?

9, _____, _____, _____,

_____, _____, 21

What did you count by?

$$\begin{array}{r} 16 \\ +\ 10 \\ \hline \end{array}$$

$$\begin{array}{r} 49 \\ -\ 8 \\ \hline \end{array}$$

$$\begin{array}{r} 8 \\ -\ 5 \\ \hline \end{array}$$

7, _____, _____, _____,

_____, _____, 25

What did you count by?

Write the number that is 10 more.

16 ___

50 ___

23 ___

How many of these are odd numbers?

4 36

1 77

95 448

Name: _____

1						
$\frac{1}{2}$	$\frac{1}{2}$					
$\frac{1}{3}$	$\frac{1}{3}$	$\frac{1}{3}$				
$\frac{1}{4}$	$\frac{1}{4}$	$\frac{1}{4}$	$\frac{1}{4}$			
$\frac{1}{6}$	$\frac{1}{6}$	$\frac{1}{6}$	$\frac{1}{6}$	$\frac{1}{6}$	$\frac{1}{6}$	
$\frac{1}{7}$	$\frac{1}{7}$	$\frac{1}{7}$	$\frac{1}{7}$	$\frac{1}{7}$	$\frac{1}{7}$	$\frac{1}{7}$

Compare.

$\frac{1}{3}$ > $\frac{1}{6}$	$\frac{1}{2}$ ◯ $\frac{1}{7}$	$\frac{1}{4}$ ◯ $\frac{1}{7}$	$\frac{1}{2}$ ◯ $\frac{1}{6}$
$\frac{1}{3}$ < $\frac{1}{2}$	$\frac{6}{7}$ ◯ $\frac{5}{6}$	$\frac{5}{7}$ ◯ $\frac{3}{4}$	$\frac{4}{6}$ = $\frac{2}{3}$
$\frac{5}{6}$ ◯ $\frac{1}{4}$	$\frac{5}{7}$ ◯ $\frac{2}{6}$	$\frac{1}{2}$ ◯ $\frac{2}{4}$	$\frac{3}{4}$ ◯ $\frac{4}{6}$
$\frac{2}{3}$ ◯ $\frac{1}{2}$	$\frac{2}{7}$ ◯ $\frac{1}{2}$	$\frac{1}{2}$ ◯ $\frac{3}{6}$	$\frac{2}{4}$ ◯ $\frac{2}{3}$
$\frac{2}{6}$ ◯ $\frac{1}{2}$	$\frac{2}{3}$ ◯ $\frac{1}{4}$	$\frac{1}{2}$ ◯ $\frac{3}{7}$	$\frac{2}{4}$ ◯ $\frac{1}{7}$
$\frac{2}{4}$ ◯ $\frac{3}{6}$	$\frac{2}{7}$ ◯ $\frac{2}{3}$	$\frac{4}{6}$ ◯ $\frac{1}{4}$	$\frac{1}{7}$ ◯ $\frac{3}{4}$

Name: _____

Complete the pattern.

3 6 9 12 15 _____ _____ _____

36 45 54 63 72 _____ _____ _____

7 14 21 28 35 _____ _____ _____

25 30 35 40 45 _____ _____ _____

4 6 8 10 12 _____ _____ _____

10 15 20 25 30 _____ _____ _____

$$\begin{array}{r} 55 \\ -\ 23 \\ \hline \end{array}$$

$$\begin{array}{r} 25 \\ +\ \ 1 \\ \hline \end{array}$$

Amanda loves reading. She read 2 books this month. She plans to read 11 more. How many books will she read this month?

Subscribe to Get Answer Keys

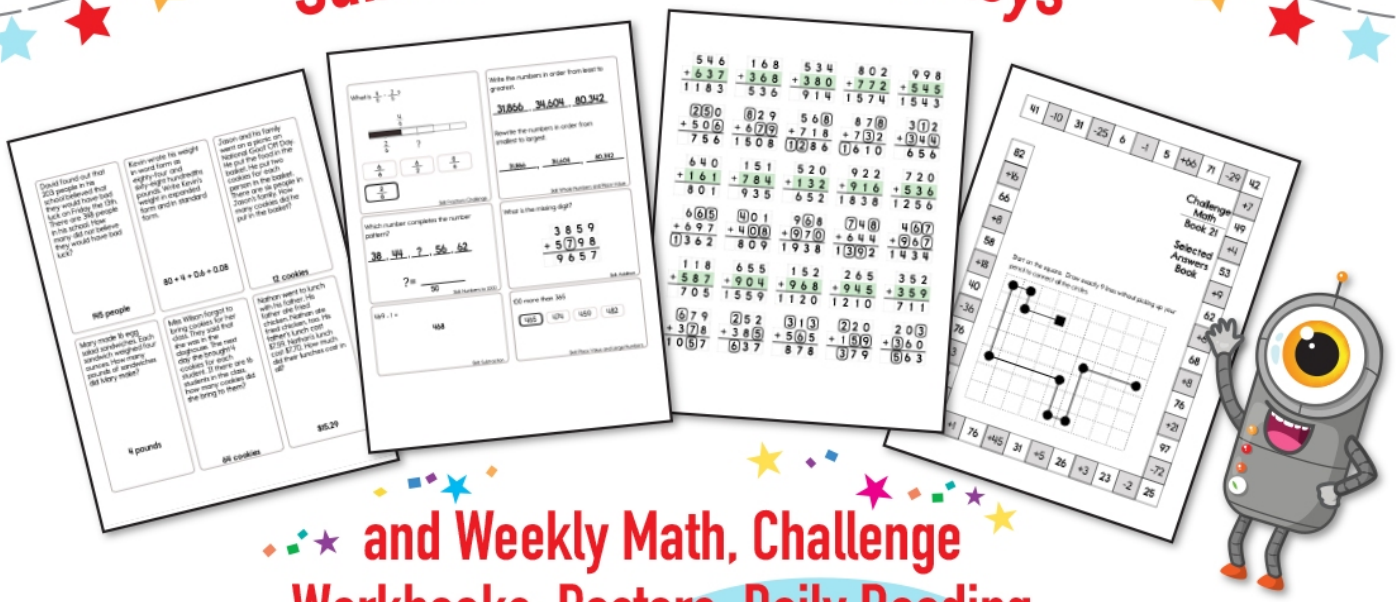

and Weekly Math, Challenge Workbooks, Posters, Daily Reading, and so much more!

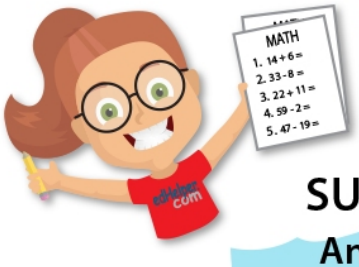

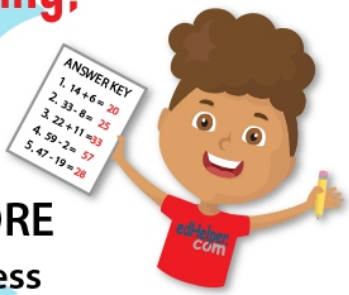

SUBSCRIBE TO RECEIVE EVEN MORE

Answer Keys • Effective Activities • Access to as many printables as you need!

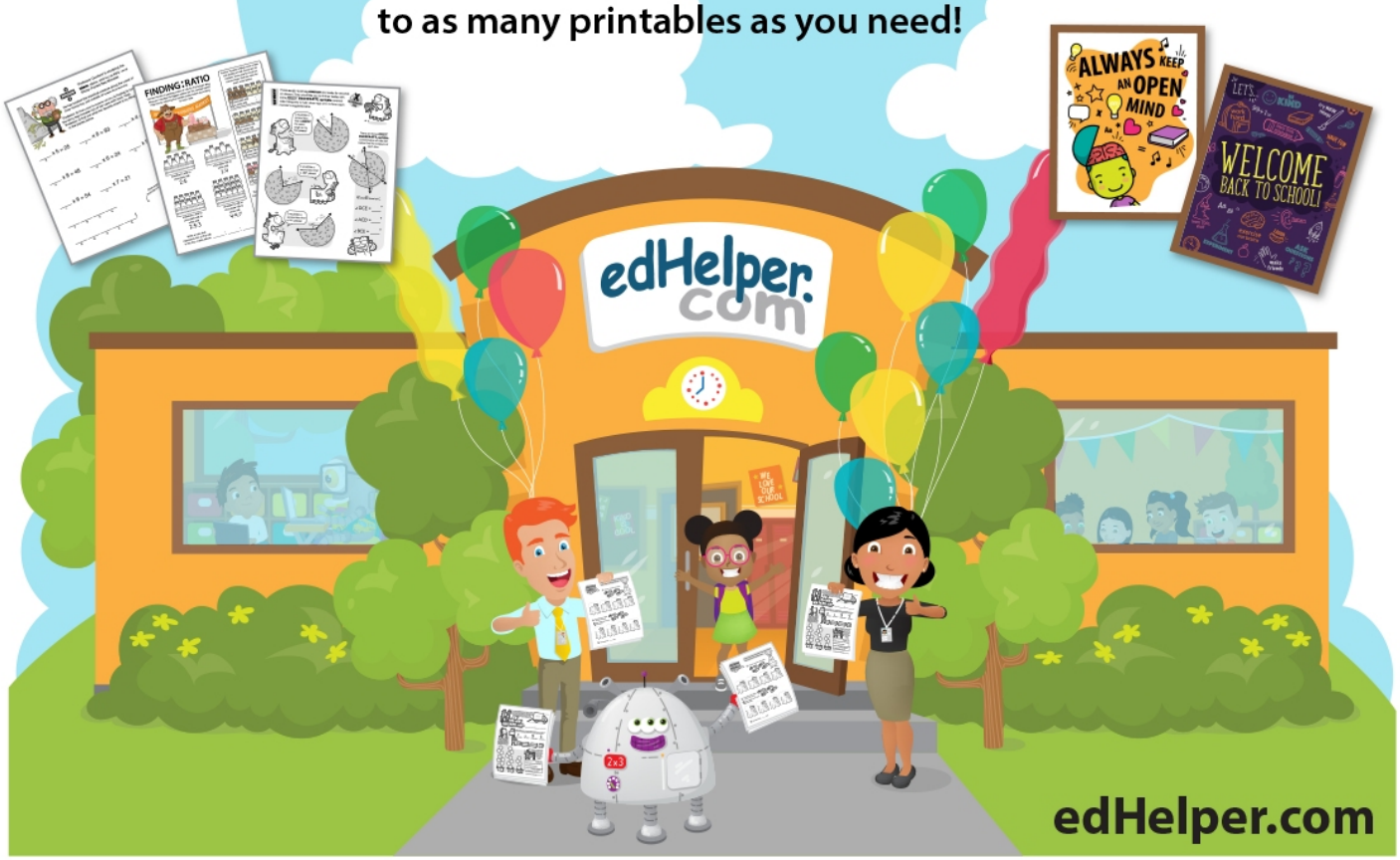

edHelper.com

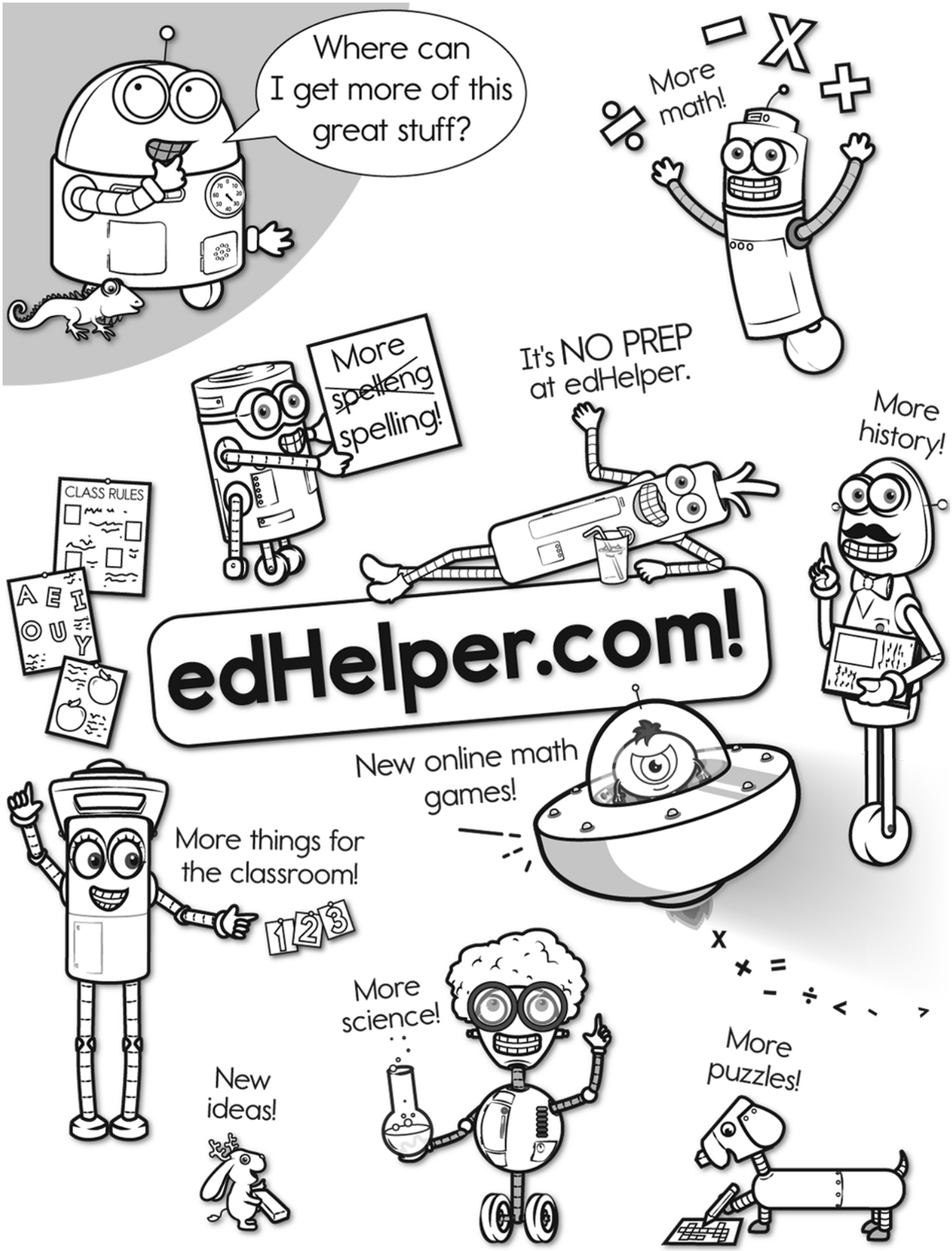
Where can I get more of this great stuff?
More math!
More spelleng spelling!
It's NO PREP at edHelper.
More history!
CLASS RULES
A E I O U Y
edHelper.com!
New online math games!
More things for the classroom!
1 2 3
More science!
More puzzles!
New ideas!

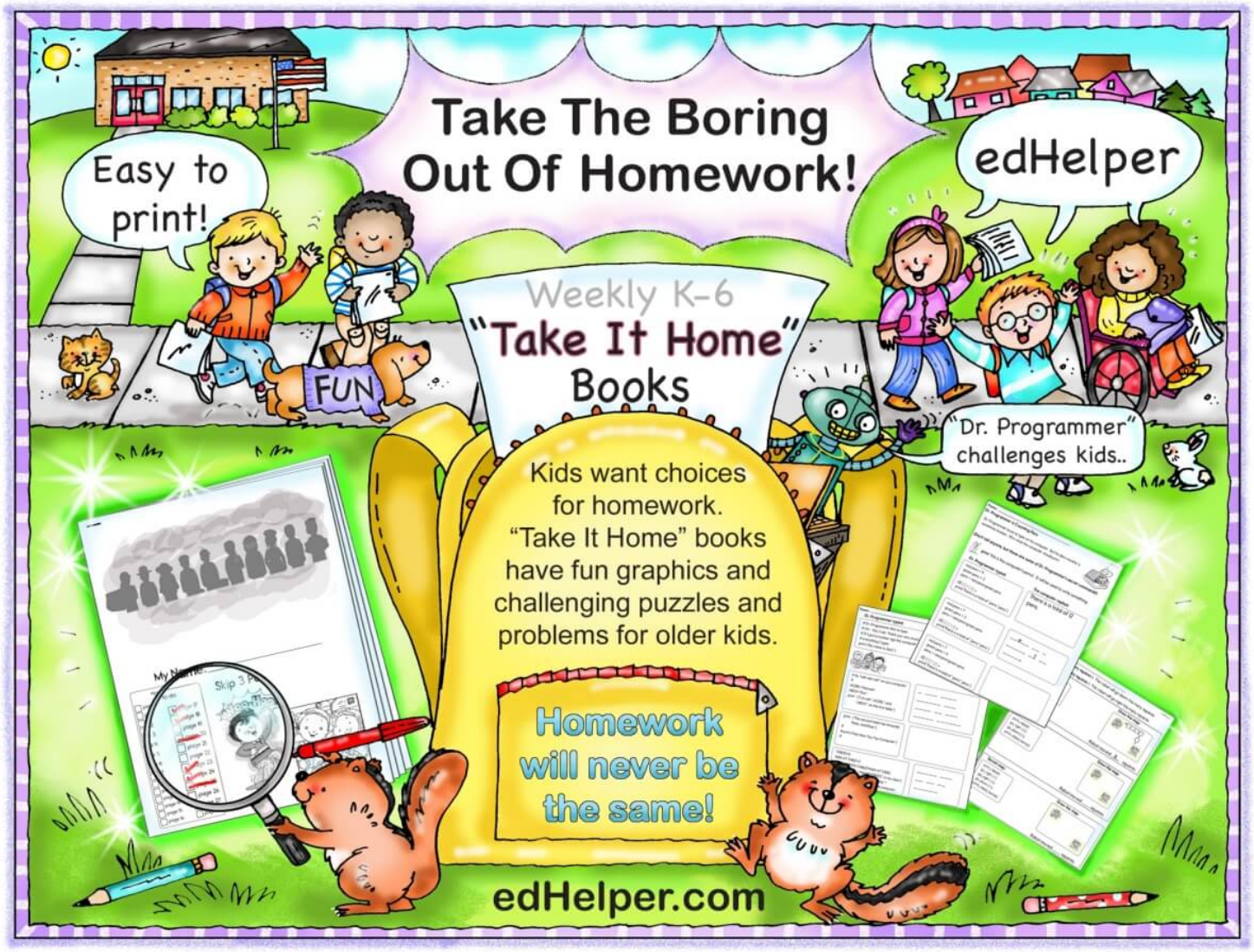
Take The Boring Out Of Homework!
Easy to print!
edHelper
Weekly K-6
"Take It Home" Books
FUN
"Dr. Programmer" challenges kids..
Kids want choices for homework. "Take It Home" books have fun graphics and challenging puzzles and problems for older kids.
Homework will never be the same!
edHelper.com