Name: _____

Make change. You can use $20, $10, $5, $1, 25¢, 10¢, 5¢, or 1¢.

Use the fewest bills and coins to make $52.38.

$20	$20	$10	$1	$1

25¢ 10¢ 1¢ 1¢ 1¢

Use the fewest bills and coins to make $42.22.

		$1	

10¢

Use the fewest bills and coins to make $22.18.

Use the fewest bills and coins to make $25.43.

8:00 a.m. to 8:00 p.m.

○ 2 hours ○ 7 hours

○ 9 hours ○ 12 hours

13 + 11 = _____

○ 17 ○ 24 ○ 8

Which number is even?

○ 77 ○ 76

word root **se** can mean **apart** **secret, sequester**

Name: _____

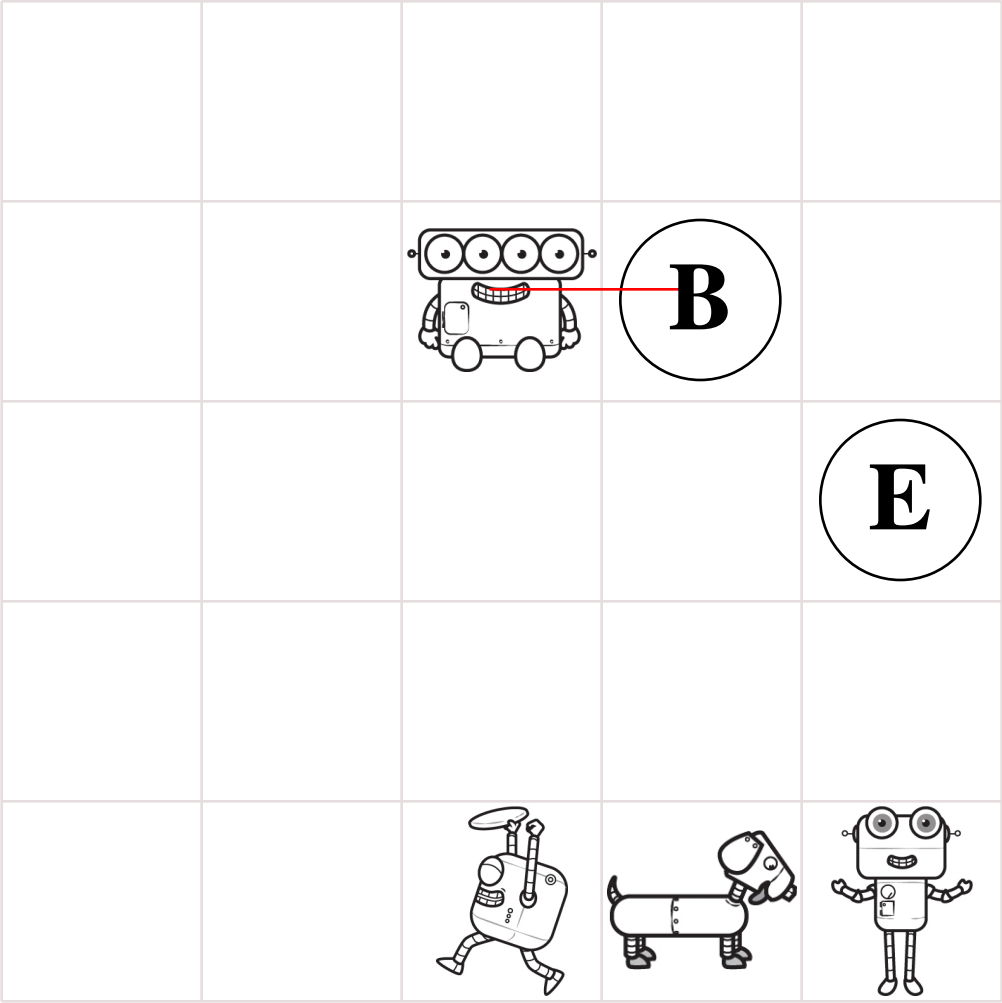

Pick up all of the robots from the game board. Start on the **B** circle. Do not pick up your pencil. Draw a line going left, right, up, or down. **Every line must end on a robot or the E circle. No stopping on an empty box.** Try to collect all the robots and end your last line on the **E** circle. You can go through a robot more than once.

Part of the line has already been drawn for you.

Didn't get them all? That's ok. This was hard. I missed only _____ robot/robots.

Name: _____

5	+6		+5		-3				
						-13			
	+8	10	+9		+1				
-15									
+3		+7		-2		-2		-6	3

Write how much to add or subtract.

5 (+ 6) 11 (+ 6) 17
Start with 5.
Add 6. Repeat.

11 ◯ 9 ◯ 7
Start with _____.
Subtract _____. Repeat.

4 ◯ 7 ◯ 10
Start with _____.
Add _____. Repeat.

16 ◯ 11 ◯ 6
Start with _____.
Subtract _____. Repeat.

11 ◯ 7 ◯ 3
Start with _____.
Subtract _____. Repeat.

10 ◯ 6 ◯ 2
Start with _____.
Subtract _____. Repeat.

Combine the words to make a compound word.

cork + screw = _____

over + lap = _____

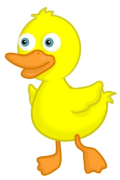

9 3 - 3 = _____

Name: _____

Amy put 16 brownies on a plate in two stacks. She put 13 brownies in the first stack. How many are in the second stack?

Mrs. Smith has 25 plants. It got very hot one day. Some plants died. She had 19 plants left. How many plants died?

The bird ate 14 pieces of corn. Then he ate 4 more pieces. How many pieces did the bird eat in all?

$$\begin{array}{r} 34 \\ +\ 28 \\ \hline \end{array} \qquad \begin{array}{r} 42 \\ +\ 39 \\ \hline \end{array} \qquad \begin{array}{r} 34 \\ +\ 48 \\ \hline \end{array} \qquad \begin{array}{r} 10 \\ +\ 12 \\ \hline \end{array}$$

ten more than 342

Combine the words to make a compound word.

flag + pole = _____

snow + shoe = _____

Rose has three red crayons, two blue crayons, and five green crayons. How many crayons does she have in all?

$$\begin{array}{r} 25 \\ -\ 10 \\ \hline \end{array}$$

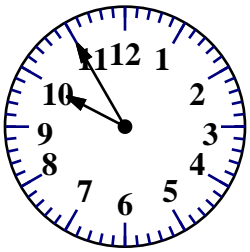

Get your ruler. Draw a line using your ruler that is 3 inches long.

_____ : _____

- ○ fiix
- ○ fix
- ○ fiks
- ○ fihk

six hundred sixty-six

65 - 35 = _____

Circle the words.

snugdeerbeehelptestlikedonenight

word root **dis** can mean **away** **dismiss, distract**

Name: _____

10 = 2 + 8	◯ = 9 + 9	0 = 0 + ◯	7 = ◯ + 6	◯ = 2 + 3
4 = 3 + ◯	5 = ◯ + 0	14 = 7 + ◯	8 = 1 + ◯	◯ = 3 + 5

$$\begin{array}{r} 42 \\ +\ \ 5 \\ \hline \end{array}$$

$$\begin{array}{r} 52 \\ -\ 10 \\ \hline \end{array}$$

twenty-five minus seven equals

Write the number that is 10 more.

19 ____

63 ____

52 ____

Which is more? Circle it. Make a drawing to show why.

$\frac{3}{4}$ or $\frac{1}{4}$

How much is this?

10¢ 1¢ 5¢

Name: _____

- [x] 10 + 4 = **14**
- [ ] 8 + 3 =
- [ ] 12 + 9 =
- [ ] 3 + 10 =
- [ ] 8 + 5 =
- [ ] 3 + 5 =
- [ ] 8 + 4 =
- [ ] 11 + 9 =
- [ ] 3 + 2 =
- [ ] 11 + 4 =
- [ ] 5 + 2 =

11	3	15	11	3	10	5	7	14	7	18	12	9	21	3	2
14	21	4	8	8	11	13	13	20	3	8	9	10	12	13	9
19	13	23	3	8	20	16	3	10	7	12	20	25	13	3	29
4	7	3	19	10	8	2	9	7	7	1	3	5	8	11	3
5	13	5	5	14	5	2	7	16	4	11	13	20	21	14	2
12	8	7	14	2	6	2	7	27	15	4	8	4	2	14	21
2	3	13	11	11	4	7	11	10	5	8	5	13	25	8	3
12	5	10 + 4 = 14			4	21	27	8	4	5	15	5	14	11	10
20	12	4	4	3	6	15	19	2	3	3	20	2	11	9	13
9	5	10	4	6	2	26	7	11	13	11	2	1	5	9	15
15	9	7	2	2	22	5	9	8	10	21	14	29	3	3	20
3	11	26	8	2	4	3	5	9	14	11	6	3	11	25	15
14	8	2	5	20	8	4	12	6	2	23	7	8	19	9	8
24	18	1	13	3	4	11	12	5	11	13	19	7	24	4	10

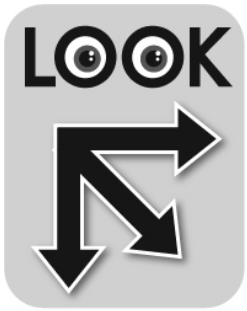

Write operation.

Write = sign.

Circle.

- [x] 5 + 5 = **10**
- [ ] 4 + 10 =
- [ ] 10 + 10 =
- [ ] 5 + 11 =
- [ ] 12 + 5 =
- [ ] 11 + 6 =
- [ ] 2 + 4 =
- [ ] 8 + 4 =
- [ ] 10 + 2 =
- [ ] 10 + 12 =
- [ ] 7 + 10 =

7	16	16	6	26	14	12	4	13	16	16	10	12	5	8	14
4	28	19	11	10	7	10	17	10	2	10	7	15	19	10	7
5	10	2	8	13	12	28	17	17	10	15	13	12	9	11	27
26	2	11	4	10	14	22	23	5	5	6	9	11	12	10	13
11	2	11	22	10	22	6	12	15	2	5	6	17	21	7	4
4	11	6	6	20	9	10	15	4	3	6	22	1	2	24	17
11	12	5	17	17	10	17	17	14	2	1	19	10	12	2	4
15	8	19	10	5	4	17	2	4	6	11	11	17	12	5	4
5	12	15	5	11	5	11	6	4	17	8	23	10	16	22	5
21	18	5 + 5 = 10			11	11	6	10	2	4	4	6	10	9	22
2	7	9	10	9	16	5	10	10	4	4	10	12	5	20	5
21	13	10	17	6	5	14	2	28	12	23	24	5	8	18	19
5	17	7	9	22	9	5	12	12	10	2	13	4	20	22	10

Name: _____

Cross off the number that does NOT belong.

45, 62, 79, 96, 113, 130, 134, 147, 164

Why does _____ not belong in the pattern?

Cross off the number that does NOT belong.

40, 50, 60, 70, 80, 88, 90, 100, 110

Why does _____ not belong in the pattern?

Name: _____

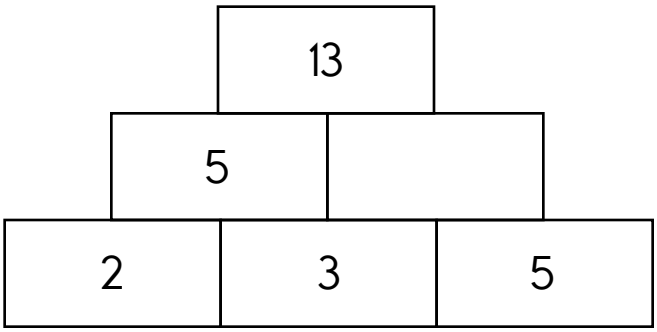

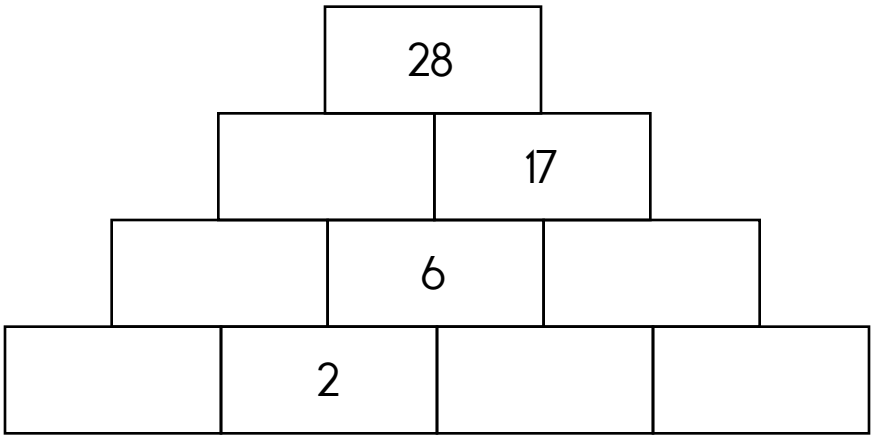

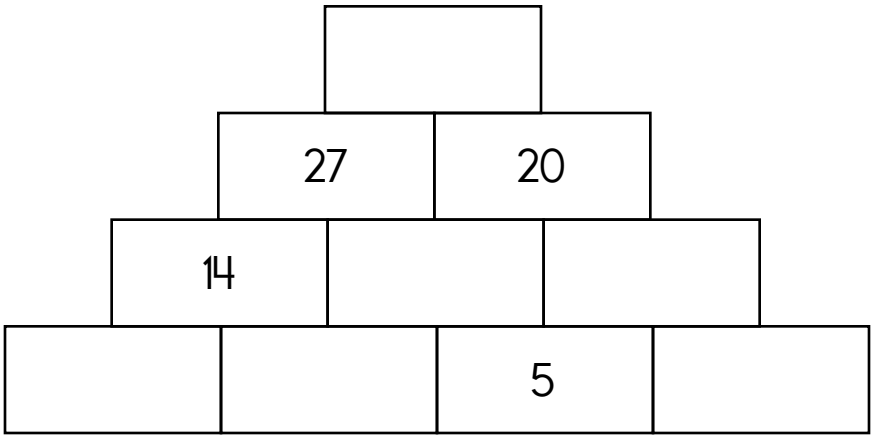

The block above is the sum of the two blocks below. Fill in the missing blocks.

$$\begin{array}{r} 90 \\ +\ 89 \\ \hline \end{array} \qquad \begin{array}{r} 97 \\ +\ 58 \\ \hline \end{array} \qquad \begin{array}{r} 55 \\ +\ 57 \\ \hline \end{array} \qquad \begin{array}{r} 77 \\ +\ 43 \\ \hline \end{array} \qquad \begin{array}{r} 56 \\ +\ 40 \\ \hline \end{array} \qquad \begin{array}{r} 69 \\ +\ 94 \\ \hline \end{array}$$

Name: _____

Only use a pencil to write the numbers on the blank lines. You do not need any scrap paper! Solve it in your head. If you forget a number, then start over. Cool, huh?

Mental Math

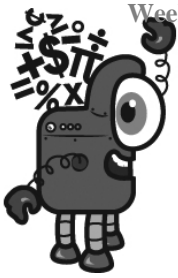

= Do it in your head!

imagine 5 in your head add 4 Write the number. ____ A	imagine 4 in your head add 6 add 5 Write the number. ____ ____ B C	imagine 9 in your head double it add 5 Write the number. ____ ____ D E	imagine 9 in your head subtract 5 add 4 add 3 Write the number. ____ ____ F G

What is the sum?

A + B + C + D + E + F + G

____ ____

Wow! Great job! That's the answer, but do you know how to SPELL the number?

____ ____ ____ ____ ____ ____ **-** ____ **w** ____

4 before 16 _____	6 after 12 _____	1 after 13 _____
8 before 19 _____	5 after 11 _____	4 after 15 _____
7 before 11 _____	8 after 18 _____	3 after 19 _____
9 before 13 _____	2 after 17 _____	9 after 16 _____

Name: _____

Write four words to describe this boy.

1. _____
2. _____
3. _____
4. _____

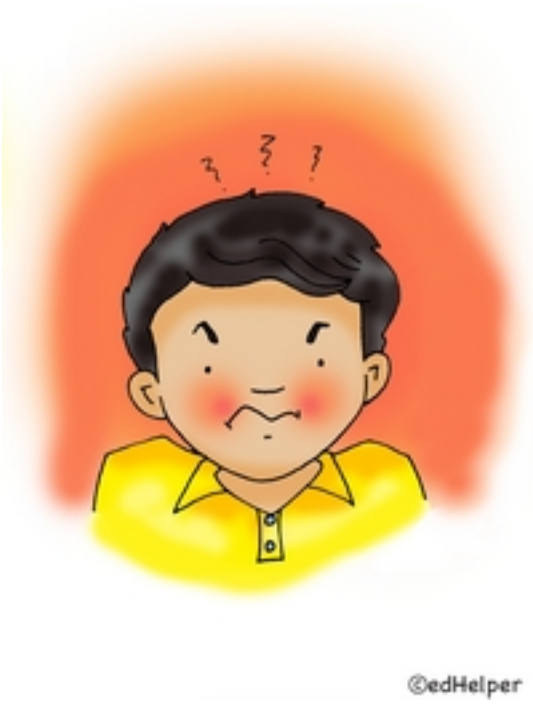

Use one or more of these words also:

confused	young
worried	angry
surprised	

Write a sentence to describe the picture.
Use some of the above words.

_____

_____

_____

Complete each analogy with the best word.

yellow	nose	red	orange
fingers	listen	eyes	white

speak is to mouth as

_____ : ears

carrot : _____ ::
celery : green

$$\begin{array}{r} 65 \\ -\ 10 \\ \hline \end{array}$$

How many tally marks?

~~IIII~~ ~~IIII~~ II

_____

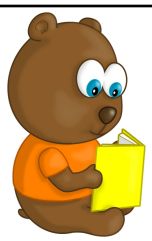

92 + 77 = _____

28 + 77 = _____

Name: _____

o	x	v	l	r	e	v	e	n	e
i	n	e	d	i	o	s	s	p	l
t	e	e	l	p	k	s	e	o	l
j	n	c	w	t	s	h	f	h	e
j	e	p	j	i	y	i	i	s	p
t	o	n	x	e	r	o	w	s	s
t	e	l	t	o	l	u	f	l	l
d	e	j	o	o	t	s	u	j	s

Look for these words BACKWARDS in the word search:

just
not
shop
wife
never
spell

$$\begin{array}{r} 81 \\ +\ 18 \\ \hline \end{array}$$

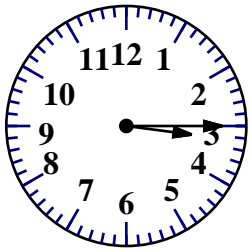

____ : ____

$$\begin{array}{r} 1 \\ 5 \\ +\ 7 \\ \hline \end{array}$$

$$\begin{array}{r} 83 \\ -\ 20 \\ \hline \end{array}$$

$$\begin{array}{r} 97 \\ -\ 55 \\ \hline \end{array}$$

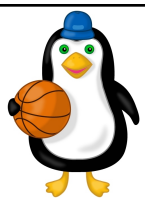

Fill in the blanks using numbers from the fact family.

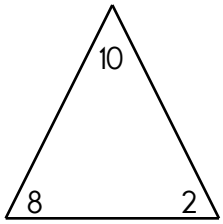

☐ + ☐ = ☐

☐ + ☐ = ☐

☐ - ☐ = ☐

☐ - ☐ = ☐

Which is the meaning of the prefix "bi-," like in bicycle, biweekly, and bicep?

Ⓐ after
Ⓑ not
Ⓒ before
Ⓓ two

ten less than 939

$$\begin{array}{r} 45 \\ -\ 33 \\ \hline \end{array}$$

When you take 3 away from me, the answer is 4. What number am I?

_____

$$\begin{array}{r} 4 \\ 7 \\ +\ 94 \\ \hline \end{array}$$

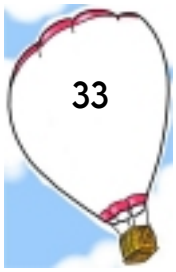

Write this number using words.

word root **rupt** can mean **burst or to break** **corrupt, interrupt, rupture**

Name: _____

Puzzle:

			9
			7
7	7		17
12	13	8	+

Work Area:

			9
			7
7	7		17
12	13	8	+

The sum for each column and row is given.

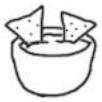 = _____ 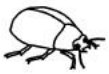 = _____

$$\begin{array}{r} 4 \\ +\ 4 \\ \hline \end{array}$$

forty-nine plus seven equals

$$\begin{array}{r} 80 \\ -\ 12 \\ \hline \end{array}$$

B, _____, H, K, N, Q, T, W, Z

96, _____, _____, _____, _____, _____, 102

$$\begin{array}{r} 13 \\ +\ 5 \\ \hline \end{array}$$

____ - 10 = 4

19 - ____ = 17

Estimate. Write an EVEN number. About how many pencils can you write with at the same time?

19, ____, 21, ____, ____, 24

Name: _____

Skip count by nines.

9	18		

4 x 9 = 9 + 9 + _____ + _____ = _____

Skip count by nines.

9	18	

3 x 9 = 9 + 9 + _____ = _____

9 + 9 + 9 + 9 + 9 + 9 + 9 = _____ x 9

9 + 9 + 9 + 9 + 9 = _____ x 9

9 + 9 + 9 + 9 + 9 + 9 + 9 + 9 + 9 = _____ x 9

9 + 9 + 9 = _____ x 9

13 + 13 + 13 + 13 = _____ x 13

10 + 10 + 10 + 10 + 10 + 10 = _____ x 10

23 + 23 + 23 + 23 + 23 + 23 + 23 + 23 = _____ x 23

12 + 12 = _____ x 12

100 + 100 + 100 = _____ x 100

Name: _____

9 9 x 1	18 9 x ___	27 9 x ___	36 9 x ___	45 9 x ___
54 9 x ___	63 9 x ___	72 9 x ___	81 9 x ___	90 9 x ___

9 + 9 = 2 x 9

9 + 9 = 18 2 x 9 = 18

9 + 9 + 9 = ____ x 9

9 + 9 + 9 = ____ 3 x 9 = ____

9 + 9 + 9 + 9 = ____ x 9

9 + 9 + 9 + 9 = ____ 4 x 9 = ____

9 + 9 + 9 + 9 + 9 = ____ x 9

9 + 9 + 9 + 9 + 9 = ____ 5 x 9 = ____

9 + 9 + 9 + 9 + 9 + 9 = ____ x 9

9 + 9 + 9 + 9 + 9 + 9 = ____ 6 x 9 = ____

9 + 9 + 9 + 9 + 9 + 9 + 9 = ____ x 9

9 + 9 + 9 + 9 + 9 + 9 + 9 = ____ 7 x 9 = ____

Name: _____

Complete the pattern.

5 6 7 8 _____ _____ _____ _____

28 35 42 49 _____ _____ _____ _____

18 24 30 36 _____ _____ _____ _____

5 10 15 20 _____ _____ _____ _____

6 9 12 15 18 _____ _____ _____

$$\begin{array}{r} 24 \\ +\ 20 \\ \hline \end{array}$$

Count by 3s.

42 _____ _____ _____ _____ _____

60 _____ _____ _____ _____ _____

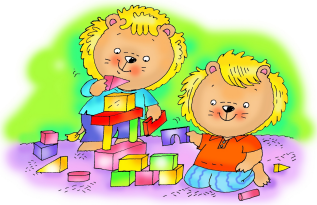

Count by fours.

_____ _____ 28 _____ 36 _____

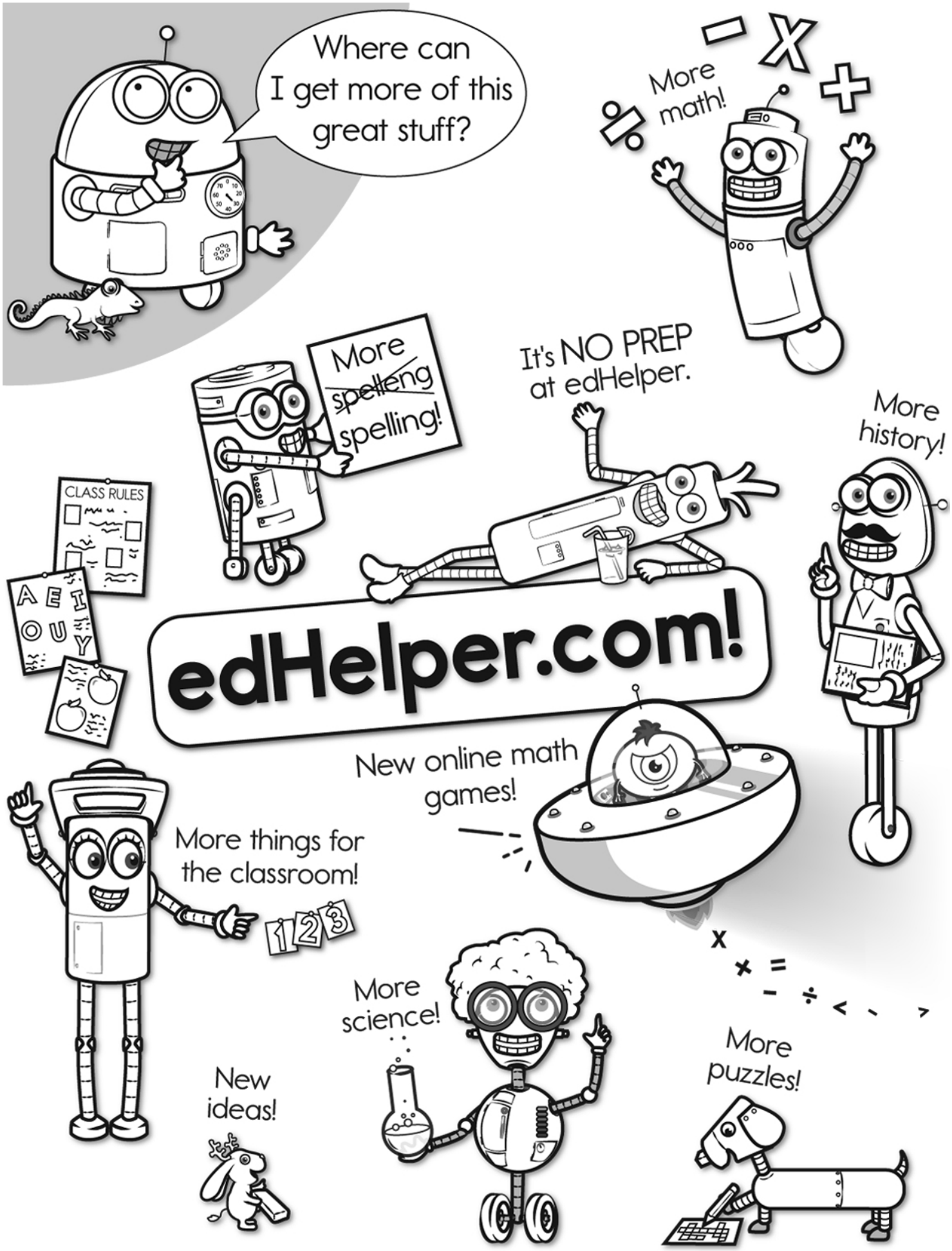

Write the missing sign.

11 ___ 7 = 18

Where can I get more of this great stuff?
More math!
More spelleng spelling!
It's NO PREP at edHelper.
More history!
CLASS RULES
A E I O U Y
edHelper.com!
New online math games!
More things for the classroom!
1 2 3
More science!
More puzzles!
New ideas!

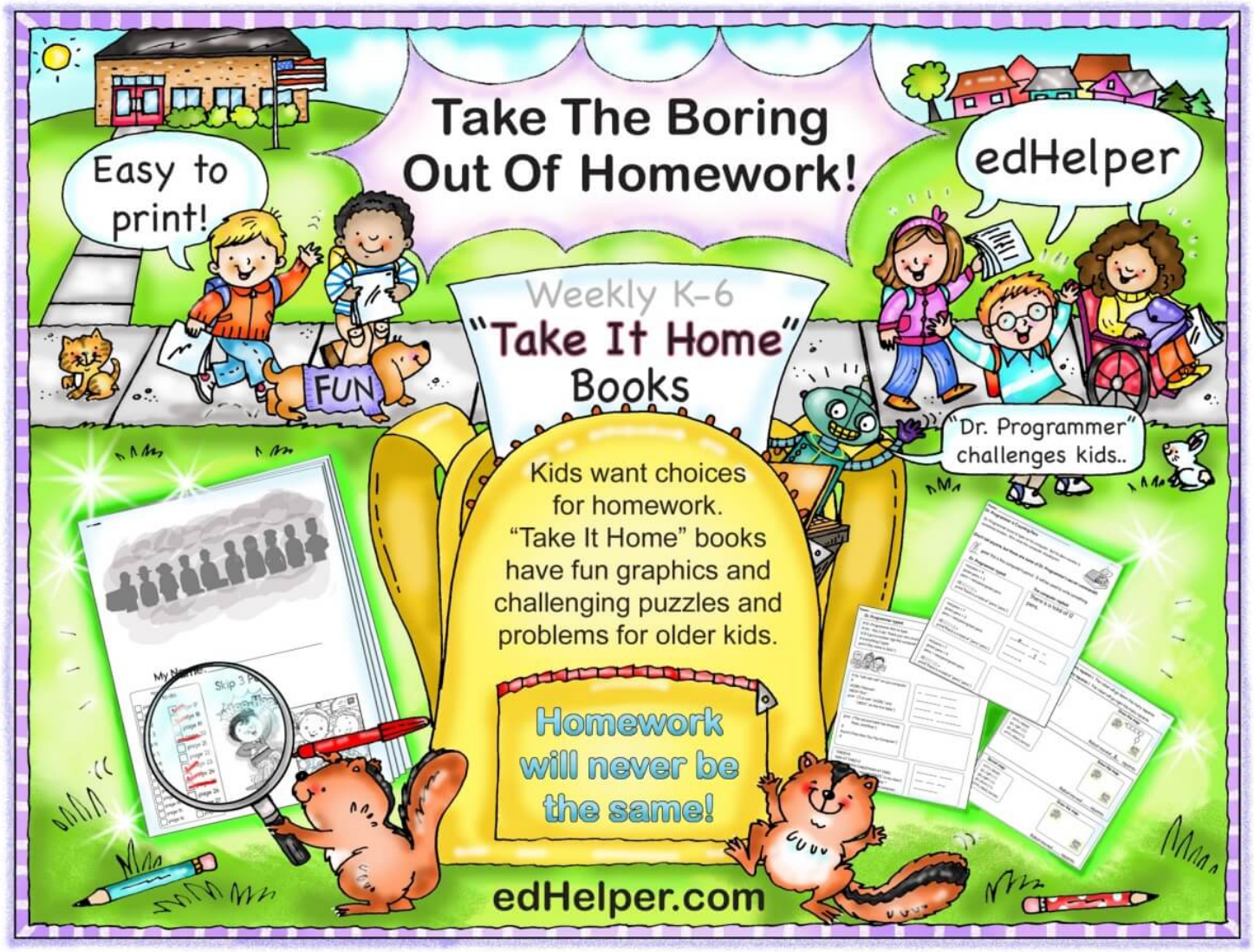
Take The Boring Out Of Homework!
Easy to print!
edHelper
Weekly K-6
"Take It Home" Books
FUN
"Dr. Programmer" challenges kids..
Kids want choices for homework. "Take It Home" books have fun graphics and challenging puzzles and problems for older kids.
Homework will never be the same!
edHelper.com