Name: _____

Sarah asked Justin how many cows he saw. He said there were fewer than 19. There were more than 17. How many cows did Justin see?	Last year Amy hit 5 home runs. Hannah hit 13 home runs. How many more home runs did Hannah hit than Amy?	Jacob cut out 23 paper snowflakes. He put 14 on his window. How many did he have left?

Color in the boxes.

14 or 13 = orange, 3 or 18 = yellow,

7 or 10 = blue, 6 or 16 = purple

What is the hidden number? _____

9 + 9	3 + 3	8 + 5	2 + 1	9 + 7	6 + 8	3 + 3
6 + 4	1 + 6	6 + 4	1 + 6	6 + 4	1 + 6	9 + 9
6 + 4	6 + 8	9 + 7	9 + 9	6 + 8	2 + 1	8 + 5
1 + 6	9 + 9	6 + 8	2 + 1	9 + 7	9 + 7	2 + 1
6 + 4	6 + 4	1 + 6	1 + 6	1 + 6	6 + 4	6 + 8
6 + 4	3 + 3	8 + 5	2 + 1	9 + 7	1 + 6	3 + 3
6 + 4	9 + 9	9 + 7	8 + 5	6 + 8	1 + 6	2 + 1
6 + 4	1 + 6	6 + 4	1 + 6	6 + 4	1 + 6	8 + 5

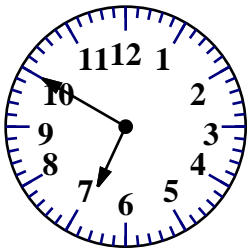

____ : ____

$$\begin{array}{r} 67 \\ 73 \\ +\ 11 \\ \hline \end{array}$$

$$\begin{array}{r} 88 \\ -\ 41 \\ \hline \end{array}$$

$$\begin{array}{r} 66 \\ -\ 16 \\ \hline \end{array}$$

$$\begin{array}{r} 77 \\ -\ 21 \\ \hline \end{array}$$

Circle the third letter.

W G Y X T Q S F

100 less than 394

word root **brev** can mean **short** **abbreviate, brevity**

Name: _____

Hannah went fishing. She caught 2 big fish. She caught an old shoe. She caught 2 little fish. She caught 3 more big fish. How many fish did she catch in all?

Jason saw 1 movie about Superman. Nathan saw 2 movies more than Jason. How many movies did Nathan see?

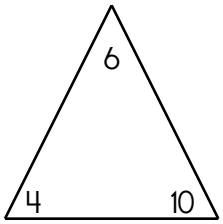

Fill in the blanks using numbers from the fact family.

☐ + ☐ = ☐

☐ + ☐ = ☐

☐ - ☐ = ☐

☐ - ☐ = ☐

Get your ruler. Draw a line using your ruler that is 4 centimeters long.

- ○ cicken
- ○ chicken
- ○ chickin
- ○ chihkun

76 - 23 = _____

64 + 65 = _____

88
- 24

6+900+60

Write the words for each contraction.

where's w ☐ ☐ r ☐ ☐ ☐

why's w ☐ ☐ ☐ ☐ ☐

15
+ 51

ten more than 411

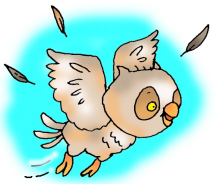

What day comes after Tuesday?

_____

If October 6 is on a Saturday, then what day of the week will October 11 fall on?

_____

Name: _____

Puzzle:

7		8
7		16
14	10	+

Work Area:

7		8
7		16
14	10	+

The sum for each column and row is given.

= _____ = _____

8
- 6

6 + 1 = ____

16 + 1 = ____

14 = ____ + 10

17 = ____ + 10

18 = ____ + 10

Write the number that is 7 more.

18 ____

46 ____

33 ____

4, 8, 4, 8, 4, 8, 4, 8, 4, 8, 4, _____, 4

How much is this?

10¢ 5¢

How much is this?

18, ____, 20, ____, ____, ____, 24, 25, 26, ____, ____

2 7
- 3

Name: _____

Jenna found 12 pennies in her room. She gave $\frac{1}{2}$ of them to her sister. How many pennies did she give her sister?

Hunter has many shells. He found them at the beach. He put them in groups of 10. He has 4 groups and 5 shells left over? How many shells does he have?

Thing One decided to make a birthday cake for Thing Two. He used three pounds of Mother's sugar! How many pounds of sugar would he need for five cakes?

It took Erin 11 minutes to drink her soda. It took Eric 5 minutes. How many minutes more did it take Erin?

500+30+5

$$\begin{array}{r} 6 \\ 5 \\ +\ 5 \\ \hline \end{array}$$

44 + 5 = _____

55 - 5 = _____

$$\begin{array}{r} 94 \\ -\ 21 \\ \hline \end{array}$$

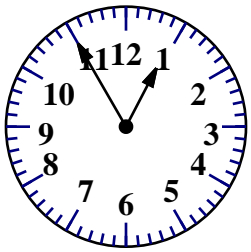

_____ : _____

$$\begin{array}{r} 42 \\ +\ 14 \\ \hline \end{array}$$

Write the missing sign.

7 ___ 2 = 5

Nineteen is an even number.

yes no

two hundred sixty-six

Name: _____

+	5		7	5	
4	4 + 5	4 + ___	4 + 7	4 + 5	13 4 + ___
9	9 + 5	12 9 + ___	9 + 7	9 + 5	9 + ___
	8 ___ + 5	___ + ___	___ + 7	___ + 5	___ + ___
	___ + 5	9 ___ + ___	13 ___ + 7	___ + 5	___ + ___
	___ + 5	___ + ___	___ + 7	12 ___ + 5	___ + ___

Fill in the numbers.

	77	

			47	48	
		56	57		59
		66			

	58	59
	78	79

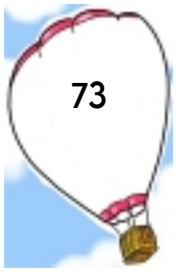

Write this number using words.

70 + 92 = _____

Name: _____

Mr. Grumpy had 28 strawberries. He ate 11 strawberries. How many strawberries were left?	Mr. Thompson baked 36 biscuits. He sold 18 biscuits. How many were left?	Mr. Hall poured 192 cups of orange juice. Then he poured 28 more cups of juice. How many cups of juice did he pour in all?

Complete the pattern.

21	28	35	42	49	56	_____ _____
4	8	12	16	20	24	_____ _____
40	48	56	64	72	80	_____ _____
20	25	30	35	40	45	_____ _____

48 - 7 = _____

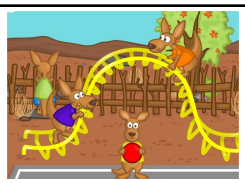

How many weekend days are there in three full weeks?

_____

Name: _____

229
274
519
978

_978_ > _519_ > _274_ > _229_

899
399
785
182

_____ > _____ > _____ > _____

676
852
167
219

_____ > _____ > _____ > _____

542
532
582
562

_____ < _____ < _____ < _____

$$\begin{array}{r} 64 \\ +\ 15 \\ \hline \end{array}$$

It is your turn. Write X to make your move.

	X	O
O		
O	X	

31 + 2 = _____

52 + 4 = _____

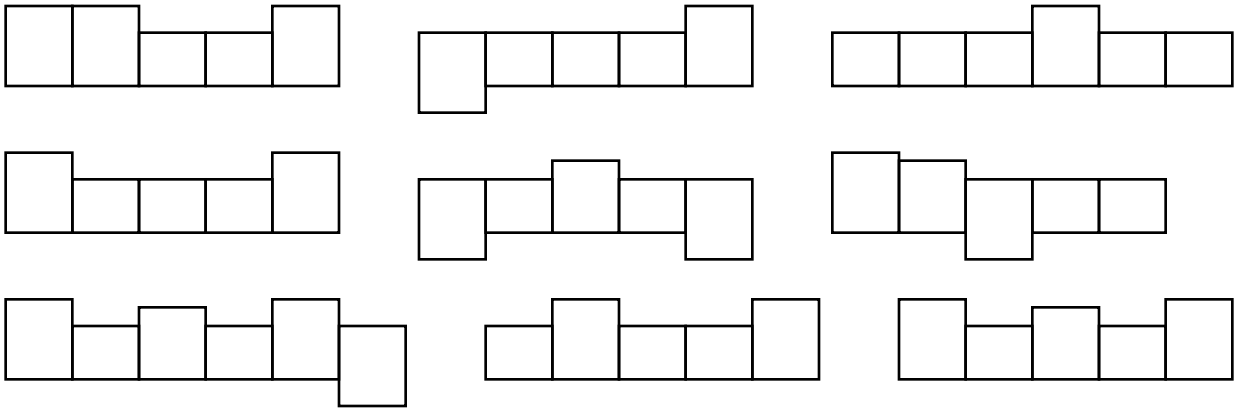

Write the words into the boxes.

reader • grand • frisky • thumb • found • tiger • brick • start going

word root **mob** can mean **move** **mobilize, immobile**

Name: _____

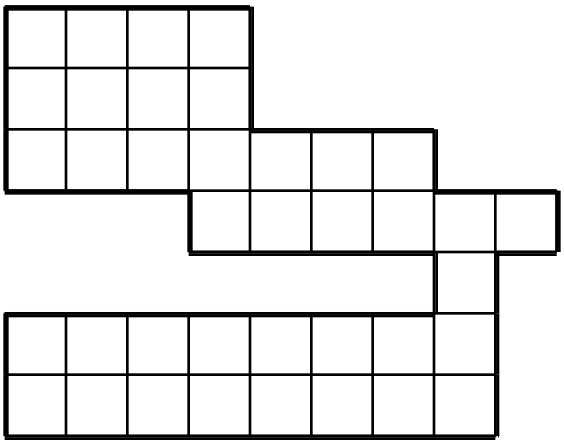

Perimeter =

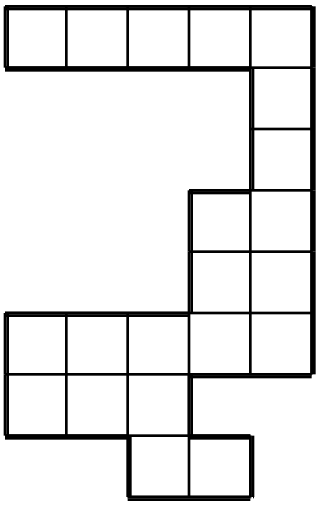

Perimeter =

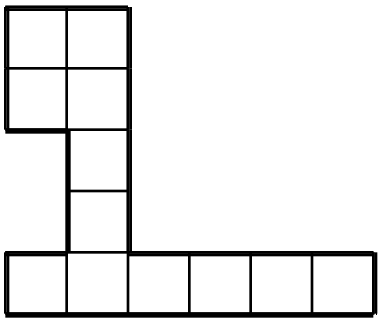

Perimeter =

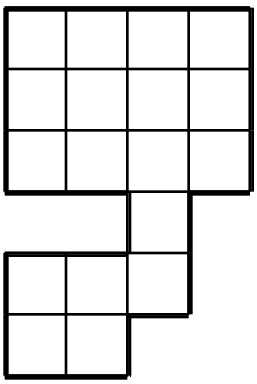

Perimeter =

Name: _____

i	w	w	p	w	e	s	s	v	d
w	o	s	e	s	o	o	p	x	c
d	s	p	e	e	d	g	e	e	o
e	o	s	m	i	e	n	t	e	u
c	w	d	j	t	u	s	p	g	p
i	e	v	o	t	s	i	o	e	e
w	p	e	n	i	m	s	t	j	d
t	w	e	n	s	h	e	s	n	m

Look for these words BACKWARDS in the word search:

stove twice new
deep mine stop

$$\begin{array}{r} 10 \\ 13 \\ +\ 23 \\ \hline \end{array}$$

$$\begin{array}{r} 86 \\ -\ 85 \\ \hline \end{array}$$

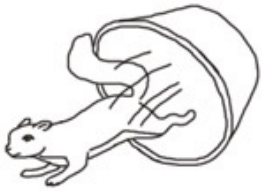

Read the word.
Clap your hand for each syllable.
How many syllables?

out

1 2 3

58 - 8 = _____

Write the final part of each math analogy.

63, 65, 67, 69, ____ : 71 :: 25, 27, 29, 31, ____ :

Explain why you think your answer is correct.

PFFPFFPFFPFF : PFF :: DDCDDCDDCDDC :

Explain why you think your answer is correct.

08 : 30

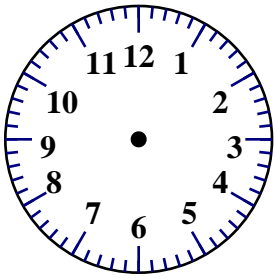

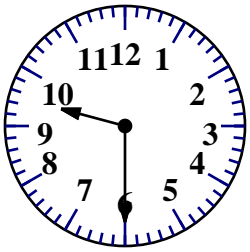

Mrs. Johnson bought 21 plain donuts. She bought 17 frosted donuts. How many donuts did she buy in all?

_____ : _____

Name: _____

	add the ending ing	add ing	double final consonant add ing	drop e add ing	oddball
1. alarm	alarming	☒	☐	☐	☐
2. draw		☐	☐	☐	☐
3. slam		☐	☐	☐	☐
4. tube		☐	☐	☐	☐
5. teach		☐	☐	☐	☐
6. slide		☐	☐	☐	☐
7. baby		☐	☐	☐	☐
8. bat		☐	☐	☐	☐
9. coat		☐	☐	☐	☐

Justin made four snowballs for his fort. Gavin made nine snowballs. How many snowballs did they make in all?

What is the largest two-digit number you can make with the numbers 1, 6, and 8?

_____

$$\begin{array}{r} 96 \\ -\ 10 \\ \hline \end{array}$$

You will grow bigger as you get older. Name something that will get bigger over time.

_____

The number 52 is an even number. Write an even number less than 11.

_____

8+80+400

Name: _____

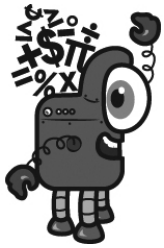

Mental Math — #1 —

❖ Start with the sum of 2 and 4. 6

❖ Add 2 tens. _____

7 0 2 6 2 2 8 2 6 3 (Circle your answer to double check you are correct.)

❖ Increase that number by 5. _____

7 1 2 7 3 1 4 0 8 3

❖ Subtract 5. _____

2 6 5 3 7 8 8 6 3 5

❖ Add 3 tens. _____

6 0 3 5 6 9 5 6 9 6

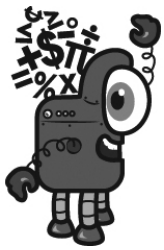

Mental Math — #2 —

♦ Start with the number 4. _____

3 0 4 7 7 0 9 4 2 4 (Circle your answer to double check you are correct.)

♦ Add 3 tens. _____

5 3 4 4 8 8 2 5 9 9

♦ Divide that number in half. _____

6 6 2 8 3 1 7 9 7 0

♦ Add 4 tens. _____

2 3 1 3 9 2 5 7 4 1

♦ Subtract 2 tens. _____

8 2 5 1 9 3 3 7 1 8

Name: _____

- [x] 3 + 7 = **10**
- [ ] 2 + 3 =
- [ ] 10 + 2 =
- [ ] 2 + 8 =
- [ ] 2 + 7 =
- [ ] 6 + 6 =
- [ ] 3 + 3 =
- [ ] 4 + 5 =
- [ ] 9 + 3 =
- [ ] 11 + 9 =
- [ ] 12 + 9 =

3	5	26	21	6	2	11	2	20	12	2	14	22	5	6	12
7	3	12	11	9	20	6	8	8	9	9	7	8	10	2	3
12	6	20	12	4	3	19	8	4	10	1	21	2	20	7	7
1	13	7	2	8	5	11	10	12	1	1	9	12	23	9	12
10	5	25	4	6	6	9	12	28	6	23	6	7	26	10	3
10	10	8	11	6	20	11	6	28	1	9	6	8	2	16	4
23	2	10	9	12	7	10	8	3	6	3	3	6	2	5	20
6	12	3 + 7 =	10	6	13	14	7	4	8	3	3	0	6	2	
11	2	9	9	10	8	13	5	4	3	7	10	6	6	11	3
2	9	3	3	3	12	5	20	3	10	6	2	14	10	7	5
14	9	12	15	11	8	8	9	5	10	9	2	6	4	11	12
3	2	13	9	13	17	9	7	2	10	12	8	10	3	11	11
4	5	6	9	21	27	3	12	21	6	11	21	29	26	9	9
29	10	12	9	10	8	6	12	17	3	4	10	6	8	6	21

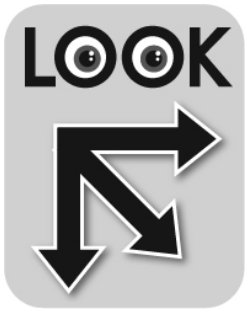

Write operation.

Write = sign.

Circle.

- [x] 8 + 4 = **12**
- [ ] 4 + 10 =
- [ ] 12 + 9 =
- [ ] 12 + 8 =
- [ ] 2 + 8 =
- [ ] 9 + 9 =
- [ ] 8 + 10 =
- [ ] 2 + 12 =
- [ ] 6 + 8 =
- [ ] 5 + 2 =
- [ ] 5 + 12 =

9	8	6	14	15	7	2	12	4	10	16	18	2	6	22	19
12	4	12	26	13	3	2	2	2	8	4	13	10	8	12	10
8	22	13	14	4	17	9	1	12	15	6	2	12	14	4	8
17	12	9	22	5	5	2	7	10	10	7	13	2	12	21	12
8	4	9	9	2	9	2	12	9	2	12	1	5	9	9	8
10	18	0	13	18	7	18	3	10	2	4	18	8	22	8	21
2	17	12	3	21	16	22	1	14	13	7	8	10	18	13	5
14	6	8	21	8	16	4	10	6	2	14	5	6	6	2	12
12	5	20	14	13	7	10	8	2	8	8	4	8	12	8	17
20	7	8 + 4 =	12	3	14	14	6	10	13	6	13	12	5	14	
29	10	4	18	14	8	20	10	14	12	11	9	26	21	7	17
13	22	13	8	13	10	8	10	18	17	21	20	12	3	10	28
6	15	8	20	12	10	10	10	17	20	21	5	14	9	12	20

Name: _____

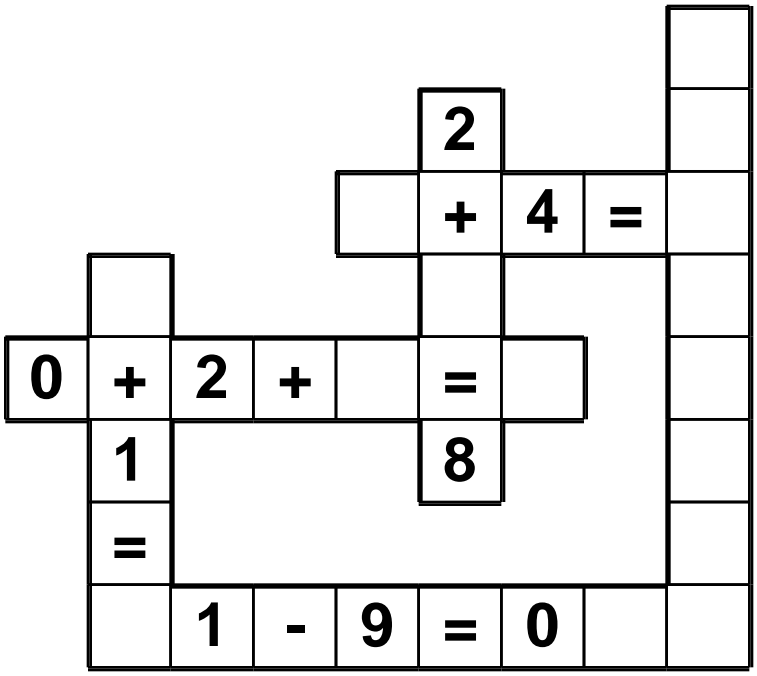

5 • + • 0 • 4 • 0 • 6 • = • 4 • 6 • 1 • 1 • - • 1 • + • 2

Use the pieces above to help you fill in the runaway math puzzle.

___ - 10 = 8

15 - ___ = 13

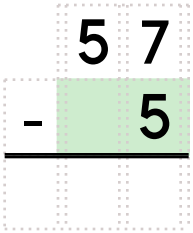

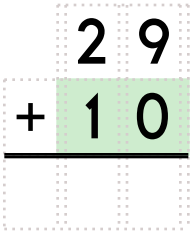

Estimate. Write an EVEN number. About how many pencils can you hold with two hands?

98, _____, _____, _____,

_____, _____, 104

forty-six plus eight equals

Name: _____

Complete the pattern.

2 3 4 5 6 _____ _____ _____

10 12 14 16 18 _____ _____ _____

6 9 12 15 18 _____ _____ _____

30 40 50 60 70 _____ _____ _____

24 30 36 42 48 _____ _____ _____

9 18 27 36 45 _____ _____ _____

Combine the words to make a compound word.

blue + berry = _____

air + line = _____

Circle the number that is more.

584 577

Circle the words.

liftcouldpathrunningcheeksnugwillspeakgradeyellowfill

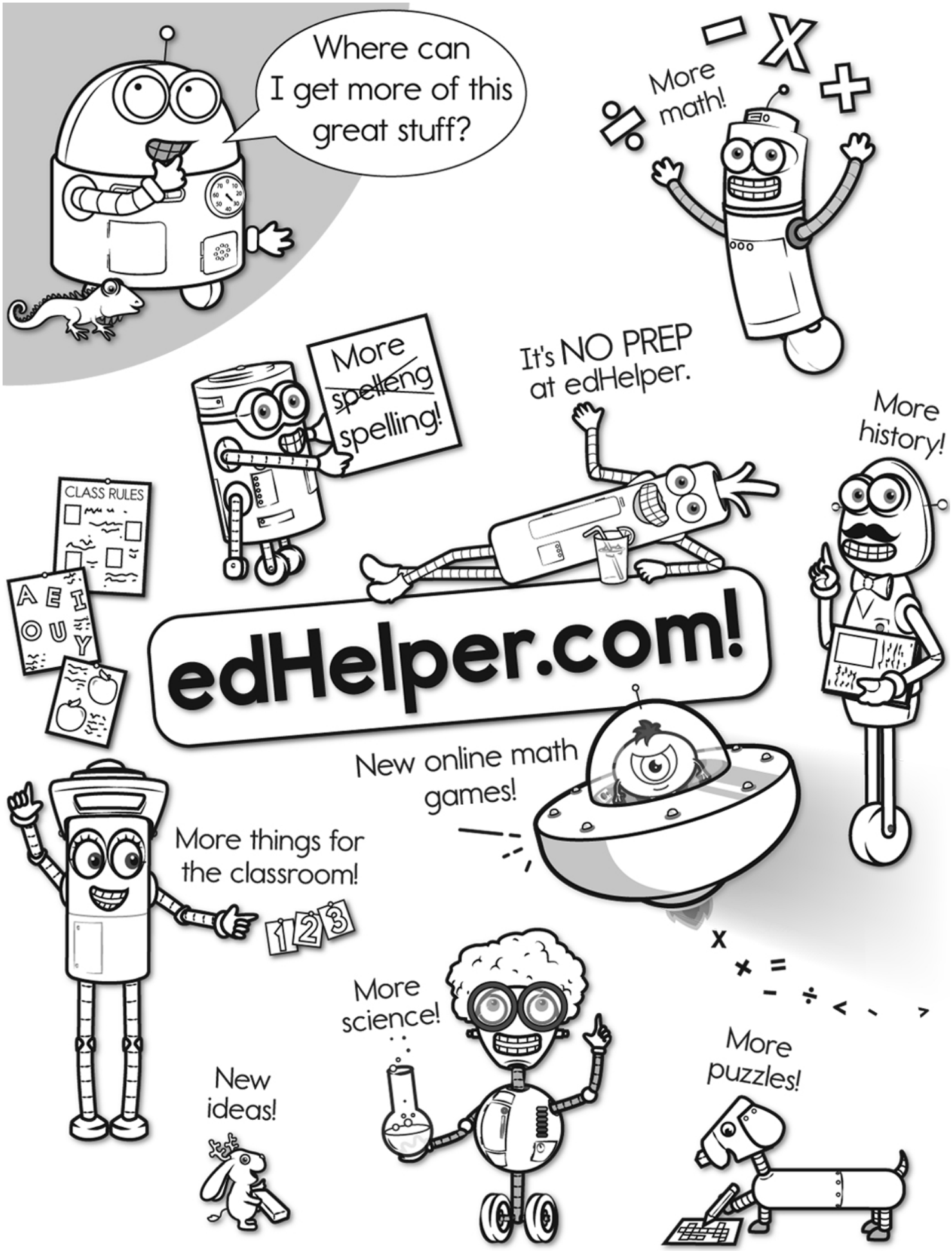
Where can I get more of this great stuff?
More math!
More spelleng spelling!
It's NO PREP at edHelper.
More history!
CLASS RULES
A E I O U Y
edHelper.com!
New online math games!
More things for the classroom!
1 2 3
More science!
More puzzles!
New ideas!

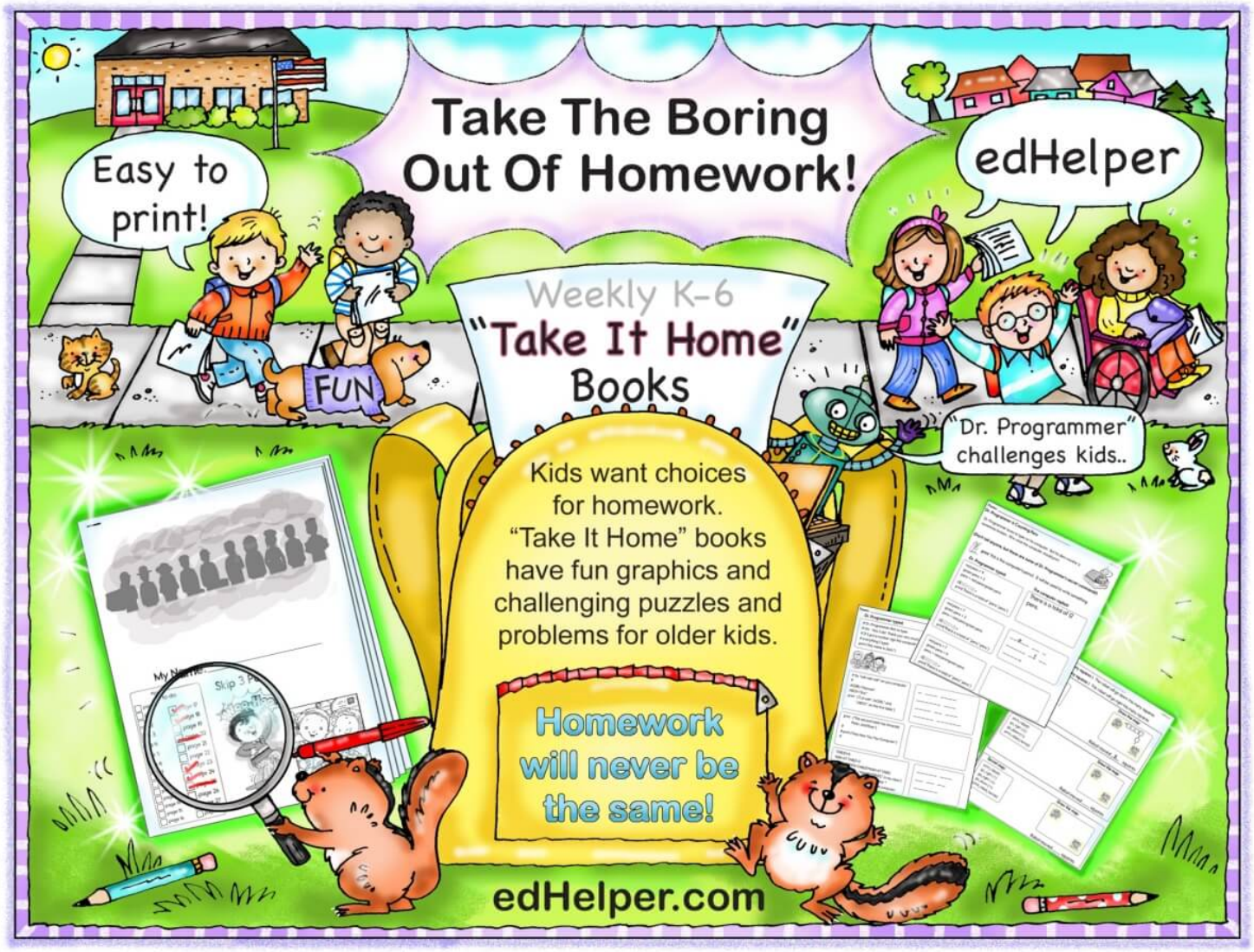
Take The Boring Out Of Homework!
Easy to print!
edHelper
Weekly K-6
"Take It Home" Books
FUN
"Dr. Programmer" challenges kids..
Kids want choices for homework. "Take It Home" books have fun graphics and challenging puzzles and problems for older kids.
Homework will never be the same!
edHelper.com