Name: _____

Make change. You can use $20, $10, $5, $1, 25¢, 10¢, 5¢, or 1¢.

Use the fewest bills and coins to make $51.42.

$20	$20	$10	$1

25¢ 10¢ 5¢ 1¢ 1¢

Use the fewest bills and coins to make $45.22.

		$5

1¢

Use the fewest bills and coins to make $27.57.

Use the fewest bills and coins to make $35.36.

3 tens and 9 ones

○ 9 ○ 39 ○ 903

Which number has a 7 in the ones place?

○ 768 ○ 867 ○ 678

11 + _____ = 15

○ 7 ○ 9 ○ 4

word root **com** can mean **together** **combo, complete**

Name: _____

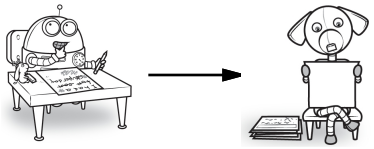

Help Robot find Rover. Color the boxes that have a sum of 9 or 12 to make a path.

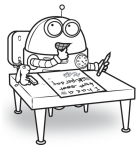	1 + 2 =	9 + 4 =	4 + 2 =	6 + 8 =	7 + 4 =	2 + 8 =	4 + 3 =
6 + 3 =	1 + 8 =	4 + 8 =	5 + 4 =	4 + 8 =	4 + 8 =	2 + 7 =	3 + 6 =
8 + 9 =	1 + 8 =	2 + 7 =	9 + 3 =	5 + 7 =	1 + 8 =	7 + 5 =	6 + 3 =
6 + 3 =	7 + 5 =	9 + 4 =	4 + 2 =	6 + 7 =	4 + 2 =	5 + 6 =	1 + 2 =
5 + 7 =	1 + 3 =	3 + 8 =	7 + 5 =	4 + 4 =	4 + 8 =	4 + 7 =	1 + 5 =
8 + 1 =	6 + 3 =	4 + 5 =	3 + 6 =	6 + 6 =	6 + 4 =	6 + 1 =	1 + 1 =
5 + 4 =	2 + 2 =	4 + 6 =	4 + 6 =	7 + 5 =	1 + 8 =	3 + 9 =	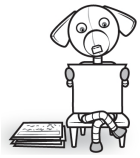

Name: _____

Justin bought a little pink teddy bear for his sister. He will give it to her on Teddy Bear Day. He used all the money in his bank to pay for it. There were two quarters, five dimes, three nickels, and forty-three pennies in his bank. How much money did he spend for the pink teddy bear?

Gavin is a volunteer. He works in the school library. Every week he works for 3 hours. He cleans off the tables and puts books on the cart. Yesterday he put 75 books on the cart. Today he put 69 books on the cart. How many books did he put on the cart in all?

The students in Mr. Rodriguez's class drew jack-o-lanterns to decorate their room. Some of the students drew more than one jack-o-lantern. When they were finished, there were forty-one jack-o-lantern pictures. The students decided to put eleven of the pictures on the wall outside their classroom door. How many pictures were left to decorate their room?

There are four hundred twenty students at Justin's school. They could choose to go to a magic show, or they could choose to go to a basketball game. Two hundred fifteen of the students are going to the magic show. How many are going to the basketball game?

51	28	13	34	64	12
+ 69	+ 38	+ 42	+ 13	+ 61	+ 79

Name: _____

Get a fidget spinner! Spin it.

I needed to spin _____ time(s) to finish.

36, ___, ___, ___, 40, 41, ___

Which number should replace the first blank?

What is ten less than 57?

What is ten more than 67?

In four years Jessica will be in the seventh grade. What grade is she currently in?

6 tens + 0 ones

Fill in the blank with >, <, or =.

15 > 7

6 __ 15

18 __ 14

14 __ 14

7 __ 3

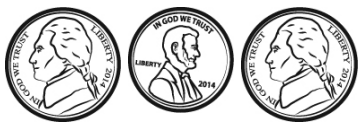

How much is this?

four plus nine equals

$$\begin{array}{r} 26 \\ +\ 10 \\ \hline \end{array}$$

Megan started school with 10 pencils in her desk. She counted her pencils. She only has 4. How many pencils has she used?

A, _____, K, P, U, Z

$$\begin{array}{r} 5 \\ +\ 1 \\ \hline \end{array}$$

Name: _____

Spin again.

I needed to spin _____ time(s) to finish.

Circle the third number.

B, 1, 7, 3, D, F, Z, R, 6, 7,
A, 8, 6, 1, X, A, F, 4, R

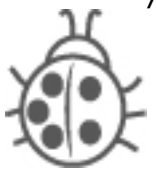

How many dots on the bug?

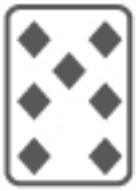

How many?

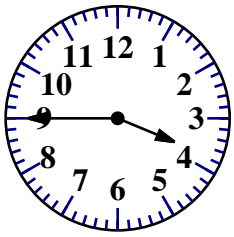

What time is it?

___:___

Write the number that is 1 more.

12 ___

37 ___

28 ___

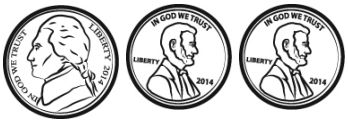

Jason needs fifteen cents. How much more money does he need?

$$\begin{array}{r} 51 \\ +\ 5 \\ \hline \end{array}$$

47, _____, 49, _____, _____,

_____, _____, 54, 55, 56,

_____

Sarah loves reading. She read 3 books this month. She plans to read 9 more. How many books will she read this month?

$$\begin{array}{r} 19 \\ -\ 8 \\ \hline \end{array}$$

thirty-eight plus nine equals

Ava has 8 squishies. She has 4 red ones. The rest are yellow. How many squishies are yellow?

Name: _____

Mary made 88 muffins. Write that number in expanded form.

Kayla saw 12 birds in the tree. Eight flew away. How many birds were left in the tree?

Jason baked 9 cookies. He needs 18 in all. How many more cookies does he need?

$$\begin{array}{r} 15 \\ +\ 44 \\ \hline \end{array}$$

Estimate how long it took you to get to school today. Circle one.

less than 7 minutes

more than 7 minutes

$$\begin{array}{r} 5 \\ 9 \\ +\ 5 \\ \hline \end{array}$$

twenty-three

Sarah's grandfather gave her a rock. He had found the rock when he was eight years old. Sarah's grandfather is sixty-four years old now. How long has it been since he found the rock?

$$\begin{array}{r} 41 \\ -\ 20 \\ \hline \end{array}$$

Name: _____

7 9 1	1 3 6	3 2 9	1 7 5

_136_ < _175_ < _329_ < _791_

2 1 8	9 5 3	1 2 1	9 5 4

_____ < _____ < _____ < _____

3 1 7	2 4 4	5 5 6	8 1 1

_____ > _____ > _____ > _____

5 7 3	9 0 6	1 6 0	7 5 9

_____ > _____ > _____ > _____

- ○ klean
- ○ claen
- ○ cean
- ○ clean

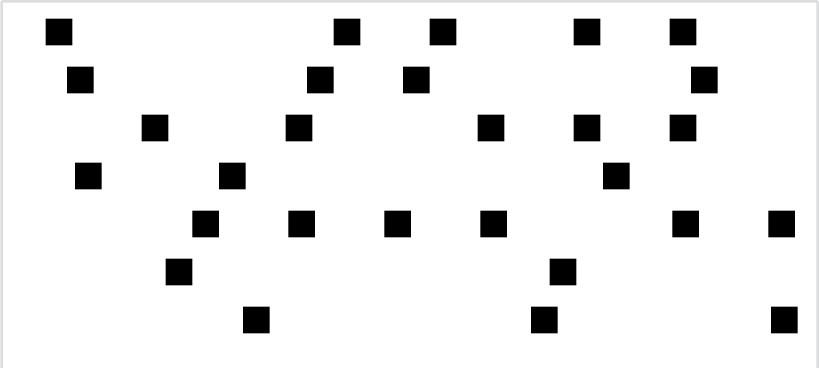

Take a guess and estimate how many squares are below. Then write the actual number.

Estimate: _____ Actual: _____

How close was your guess? _____

thirty-one

ten less than 259

400+20+6

Write the missing sign.

9 ___ 8 = 17

Circle the number that is more.

694 616

$$\begin{array}{r} 30 \\ +\ 21 \\ \hline \end{array}$$

Name: _____

Write the numbers.

eight ___

eighteen___

twenty-four___

17 = ___ + 10

13 = ___ + 10

$$\begin{array}{r} 23 \\ +\ 5 \\ \hline \end{array}$$

12, 14, _____, 18, 20, 22, 24, 26

15 = ___ + 10

112, 128, _____, 160, 176, 192

40, 45, 50, 55, _____, 65, 70, 75, 80

What time is it?

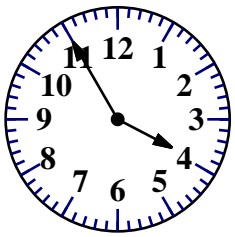

___:___

A two-digit even number has a 4 in the tens place. The sum of the ones and tens digits is 10. What is the number?

How many of these are odd numbers?

4 98

1 85

26 362

Estimate. Write an EVEN number. About how many pencils can you hold in your hand?

twenty-four minus nine equals

___ - 10 = 4

16 - ___ = 12

13 + 10 = ___

15 + 2 = ___

$$\begin{array}{r} 17 \\ +\ 10 \\ \hline \end{array}$$

Name: _____

Count by 2s.

_____

Draw ONE continuous line that touches every box ONCE.
Count by 2s. Find the box with the number 2. Move up, down, right, or left.
Keep counting until you reach 26. Do not move into a spot with a ghost.

		6	4	2
12				24
				26

$$\begin{array}{r} 73 \\ +\ 14 \\ \hline \end{array}$$

It is your turn. Write O to make your move.

	X	
X		O
	X	O

57 - 3 = _____

Dee has 6 games. Mike has 8 games. How many games do they have in all?

100 less than 811

$$\begin{array}{r} 91 \\ -\ 90 \\ \hline \end{array}$$

$$\begin{array}{r} 9 \\ 9 \\ +\ 1 \\ \hline \end{array}$$

16 - 1 = _____

836

I am in the ones place.

What number am I? _____

I am the number 8.

What place am I? _____

$$\begin{array}{r} 2 \\ 4 \\ +\ 5 \\ \hline \end{array}$$

Name: _____

Count by 5s.

45 _____ 55 _____ _____ _____

forty-six

$$\begin{array}{r} 57 \\ -\ 13 \\ \hline \end{array}$$

Mrs. Dunne used 32 pieces of pepperoni on her pizza. Mr. Toms used 26 pieces. How many more pieces did Mrs. Dunne use than Mr. Toms?

Which is the meaning of the prefix "dis-" in disinterested, discontent, and disabiity?

(A) over (B) against

(C) three (D) away

$$\begin{array}{r} 24 \\ +\ 71 \\ \hline \end{array}$$

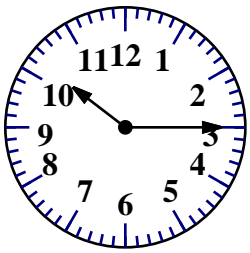

_____ : _____

$$\begin{array}{r} 28 \\ +\ 71 \\ \hline \end{array}$$

The number 40 is an even number. Write an even number less than 21.

_____

thirty-nine

100 less than 461

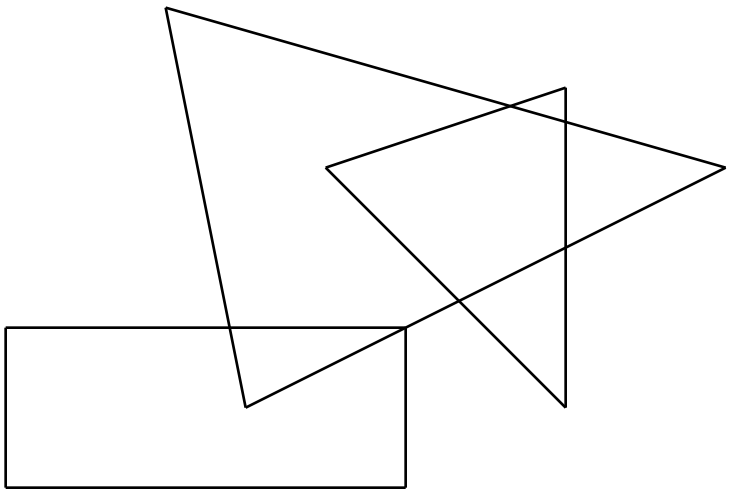

How many triangles can you find?
Color the smallest triangle you can find red.
Color the largest triangle you can find yellow.
(Hint: Look for small and big triangles.)

_____ triangles

Name: _____

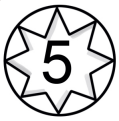
5

5¢

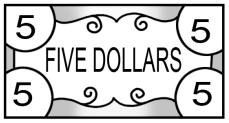
5
5
FIVE DOLLARS
5
5

$5

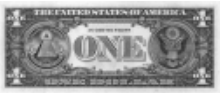

$ _____

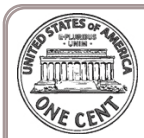
UNITED STATES OF AMERICA
ONE CENT

¢ _____

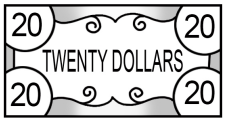
20
20
TWENTY DOLLARS
20
20

$ _____

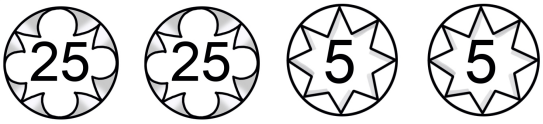
25
25
5
5

¢ _____

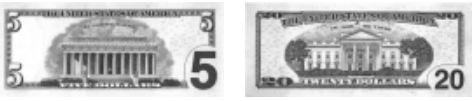
5
20

$ _____

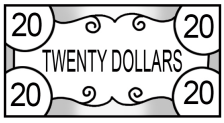
20
20
TWENTY DOLLARS
20
20

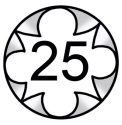
25

$20.25

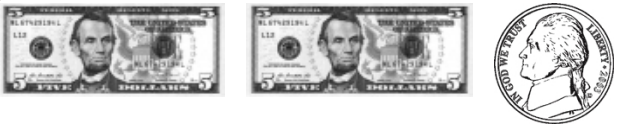

$ _____

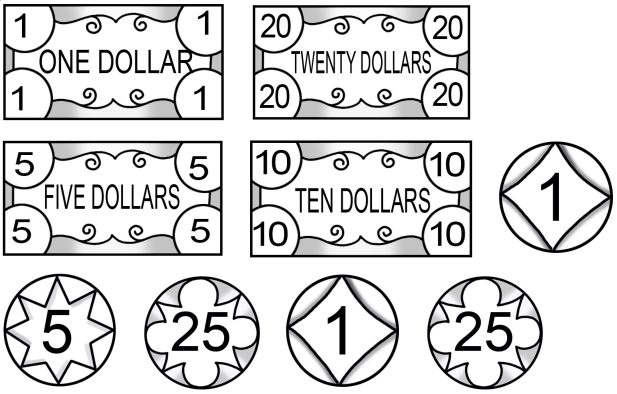
1
1
ONE DOLLAR
1
1
20
20
TWENTY DOLLARS
20
20
5
5
FIVE DOLLARS
5
5
10
10
TEN DOLLARS
10
10
1
5
25
1
25

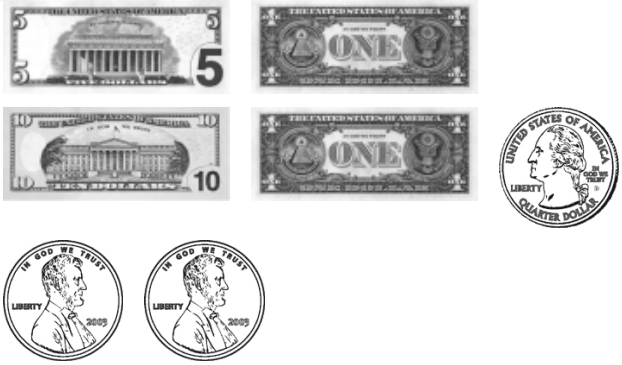

$ _____

5
10

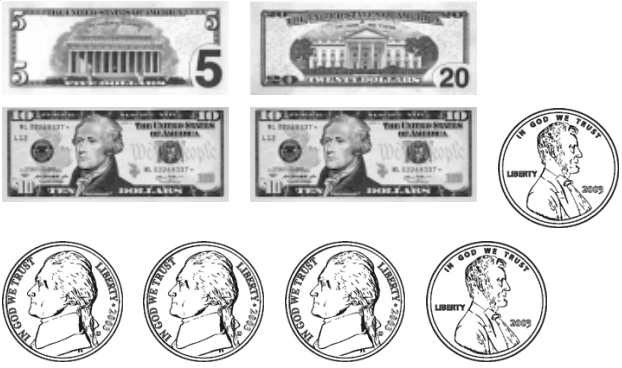

$ _____

5
20

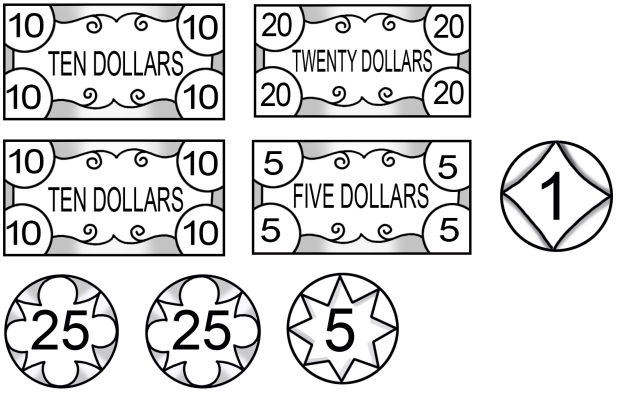

$ _____

10
10
TEN DOLLARS
10
10
20
20
TWENTY DOLLARS
20
20
10
10
TEN DOLLARS
10
10
5
5
FIVE DOLLARS
5
5
1
25
25
5

$ _____

Name: _____

Can you guess the word?

No duplicate letters can be used.

E	X	I	S	T

The letter E is in the word and is in the correct spot.

T	H	U	M	B

The letter H is in the word, but H is not in that spot.

A B C D E F G H I J K L

A list of letters will be given that have not been used. Good luck!

Hint: There are no duplicate letters in the answer.

S	K	A	T	E
S	M	O	K	E

B C D F G H I J L N P Q R U V W X Y Z

Let's check if you guessed correctly. Look across or down to find the correct answer.

A C O O O I K P E K S M O K E M S O O
Y S S W B K O X D S U O O A O P S O O
E P T J S E E K O O Q E A P H U P E S
S M O E O A W S O E S P H E K A F E A
S S M S E S T K O K E P K K K C E M S
P M W G S U A O O K M P E K I Z S P T
O T U K J F C O E K P S O P O X A K S
K X S S K E U N S R O M E S T E J M S
E K B P S O O E M K A K O K F K S T E
K P S P O T P H M P T D S K A T E P R

Hint: There are no duplicate letters in the answer.

S	H	O	R	T
T	R	U	C	K
T	I	R	E	D

A B F G J L M N P Q V W X Y Z

Let's check if you guessed correctly. Look diagonally to find the correct answer. (DIAGONAL!)

R T L E R I I K D C C C S G T J I R D
S T I R J R G S D T E R I N E R Z E R
T G R R R K T E R D I R E W T P X X T
G U R U E R D I U O I W G K R G T T X
D R K R C D K G G Q U T I O A E K I C
T G U P I K R T E E G R R E A C X R R
R X W H E I T D E R R I T E V T U W T
R U A V W B E R R R R D C J E I E R I

Hint: There are no duplicate letters in the answer.

A	W	F	U	L
V	I	T	A	L

B C D E G H J K M N O P Q R S X Y Z

Let's check if you guessed correctly. Look diagonally to find the correct answer. (DIAGONAL!)

R F L Y L L T L M L C L I J I I A L I
D I L U V I W I L I Q Z R T I J L W F
O K J L I L V L V Y R F V V Z V N A R
R W L T I L M F W I W I V R I V J I M
R L I U V A T V G R V Z V I P T W I I
R I V I F A W L L U V X S A L L A I I
R R V A W I A F A B T T C I L G V L L
J F I V T F V T U F W Z I A S I A I V
E V L A W I I I W L U G K V T L M W L
V U I I L U W I N V V A V W J N R L L

Name: _____

Cross off the letter or number that does NOT belong.

M, 0, r, M, r, 0, r, M, 0, r, M, 0, r, M

Why does _____ not belong in the pattern?

Cross off the number that does NOT belong.

55, 60, 65, 70, 75, 78, 80, 85, 90, 95

Why does _____ not belong in the pattern?

Name: _____

Get a fidget spinner! Spin it.

I needed to spin _____ time(s) to finish.

$$\begin{array}{r} 1 \\ +\ 3 \\ \hline \end{array}$$

$$\begin{array}{r} 43 \\ +\ 5 \\ \hline \end{array}$$

$$\begin{array}{r} 7 \\ -\ 4 \\ \hline \end{array}$$

What comes before and after?

___, 76, ___

___, 101, ___

___, 127, ___

Maria collects Frigid Dolls. She has 17 of them in the fridge. For her birthday she got 4 more. How many does she have now?

Find three ways to make 13.

___ + ___ = 13

___ + ___ = 13

___ + ___ = 13

There were thirteen kids on the playground. Five of them came inside to read. How many kids are still on the playground?

Erin took her empty backpack and filled it with tennis balls. Estimate how many tennis balls you think she was able to fit into her backpack.

Write the numbers.

twenty ___

twenty-three___

seventy ___

seventy-seven___

59, _____, 75, 83, 91, 99, 107, 115

96, _____, _____, _____, _____, _____, 102

Holly started school with 10 pencils in her desk. She counted her pencils. She only has 4. How many pencils has she used?

Name: _____

Complete the pattern.

8 10 12 14 16 _____ _____ _____

45 54 63 72 _____ _____ _____ _____

4 8 12 16 _____ _____ _____ _____

14 21 28 35 _____ _____ _____ _____

15 20 25 30 _____ _____ _____ _____

24 30 36 42 48 _____ _____ _____

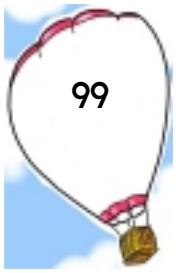

Write this number using words.

Circle the even number.

6 9 11 15

3 7

Subscribe to Get Answer Keys

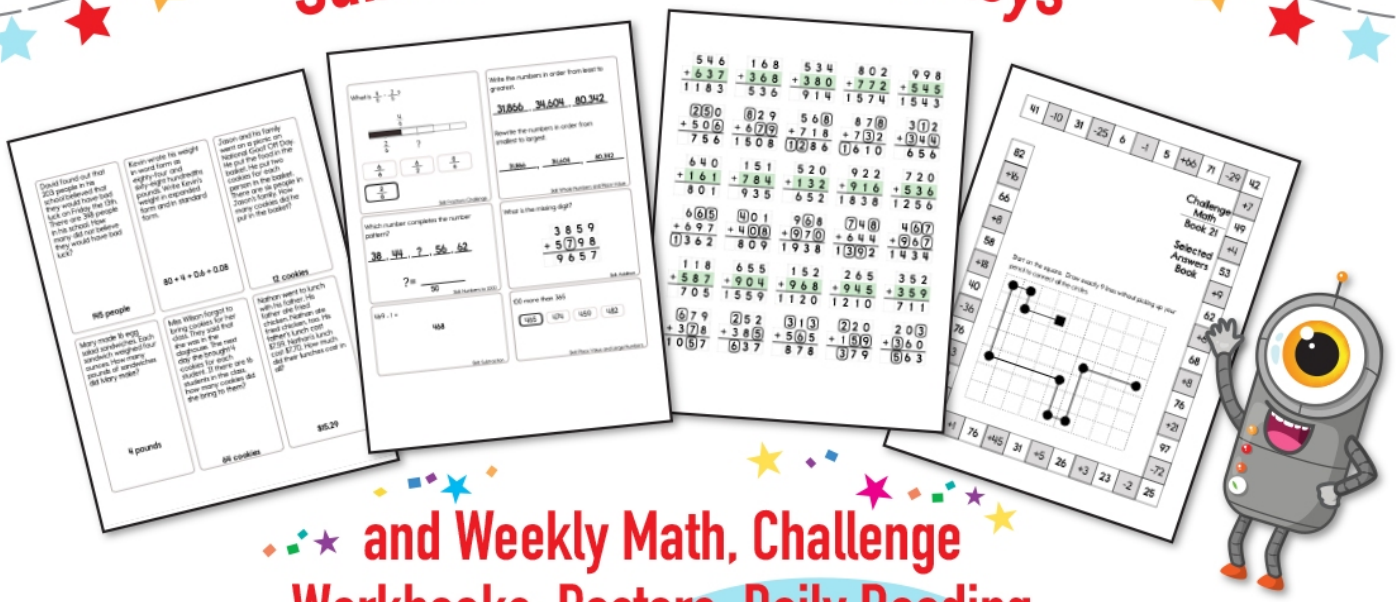

and Weekly Math, Challenge Workbooks, Posters, Daily Reading, and so much more!

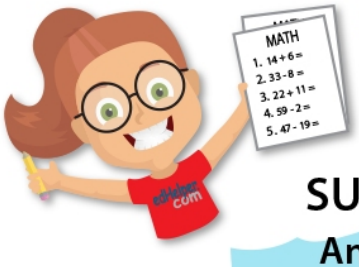

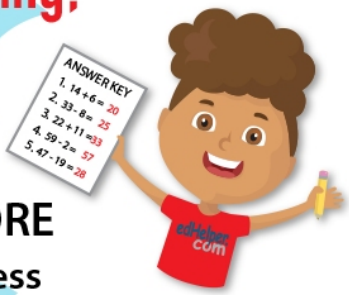

SUBSCRIBE TO RECEIVE EVEN MORE

Answer Keys • Effective Activities • Access to as many printables as you need!

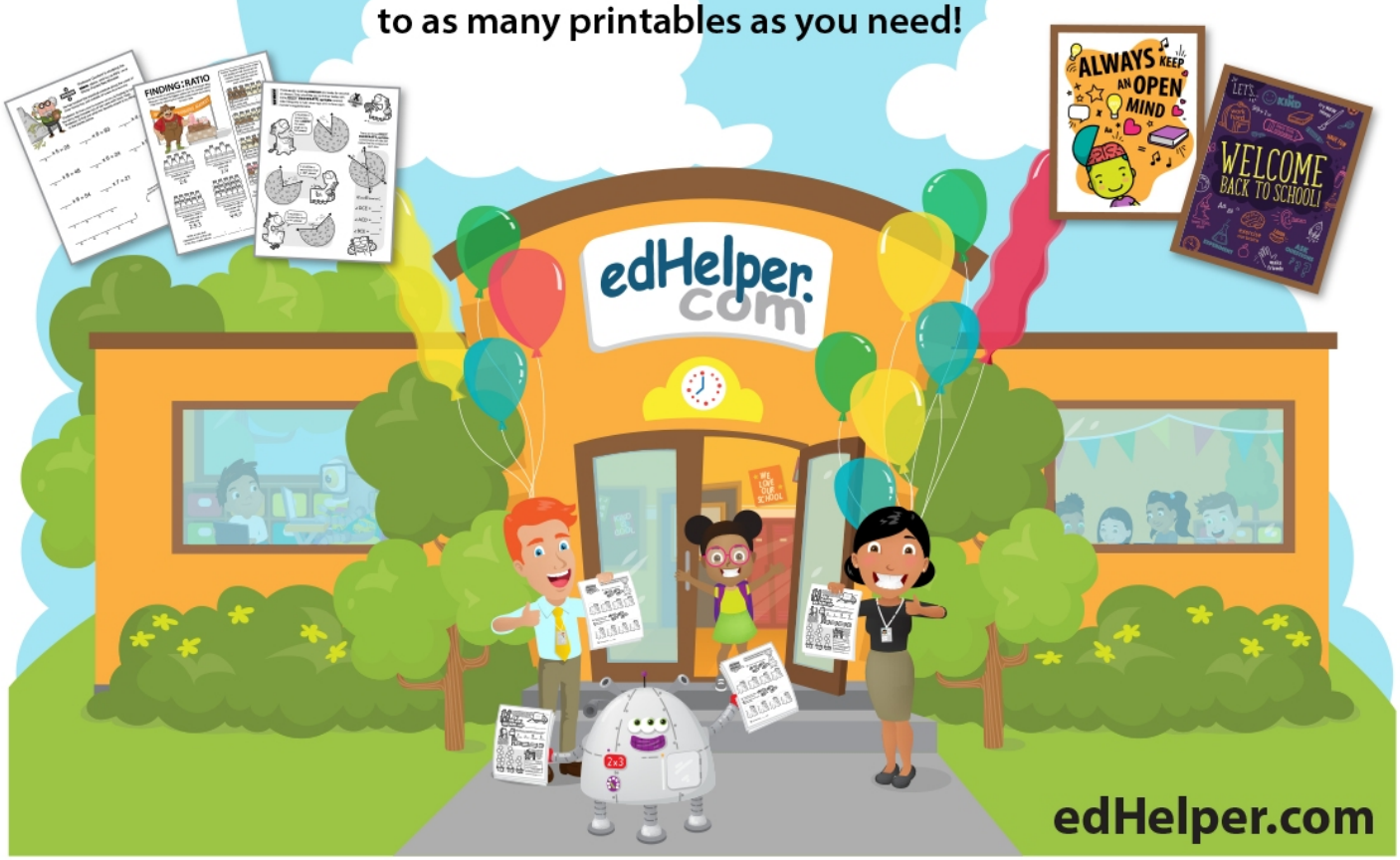

edHelper.com

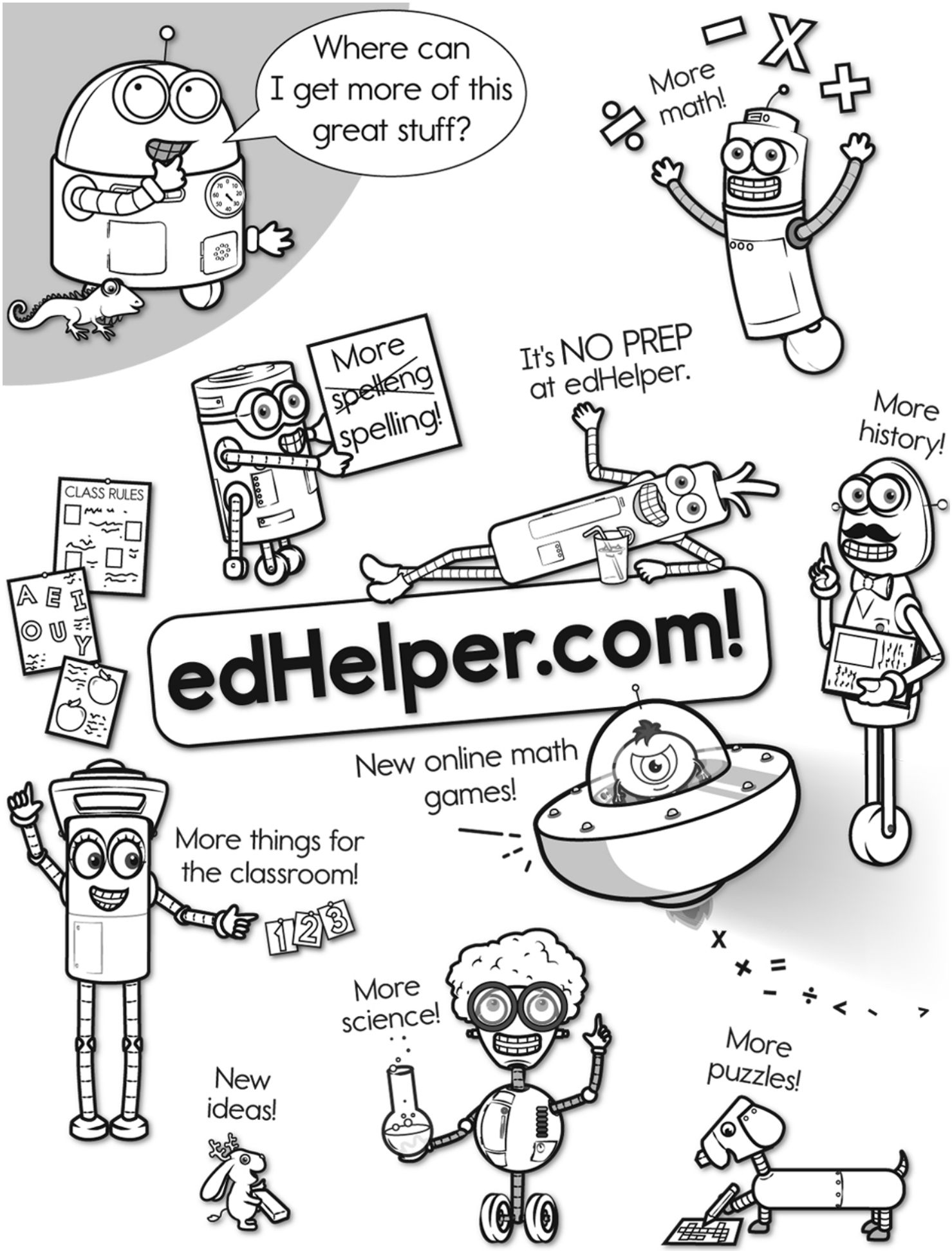
Where can I get more of this great stuff?
More math!
More spelleng spelling!
It's NO PREP at edHelper.
More history!
CLASS RULES
A E I O U Y
edHelper.com!
New online math games!
More things for the classroom!
1 2 3
More science!
More puzzles!
New ideas!

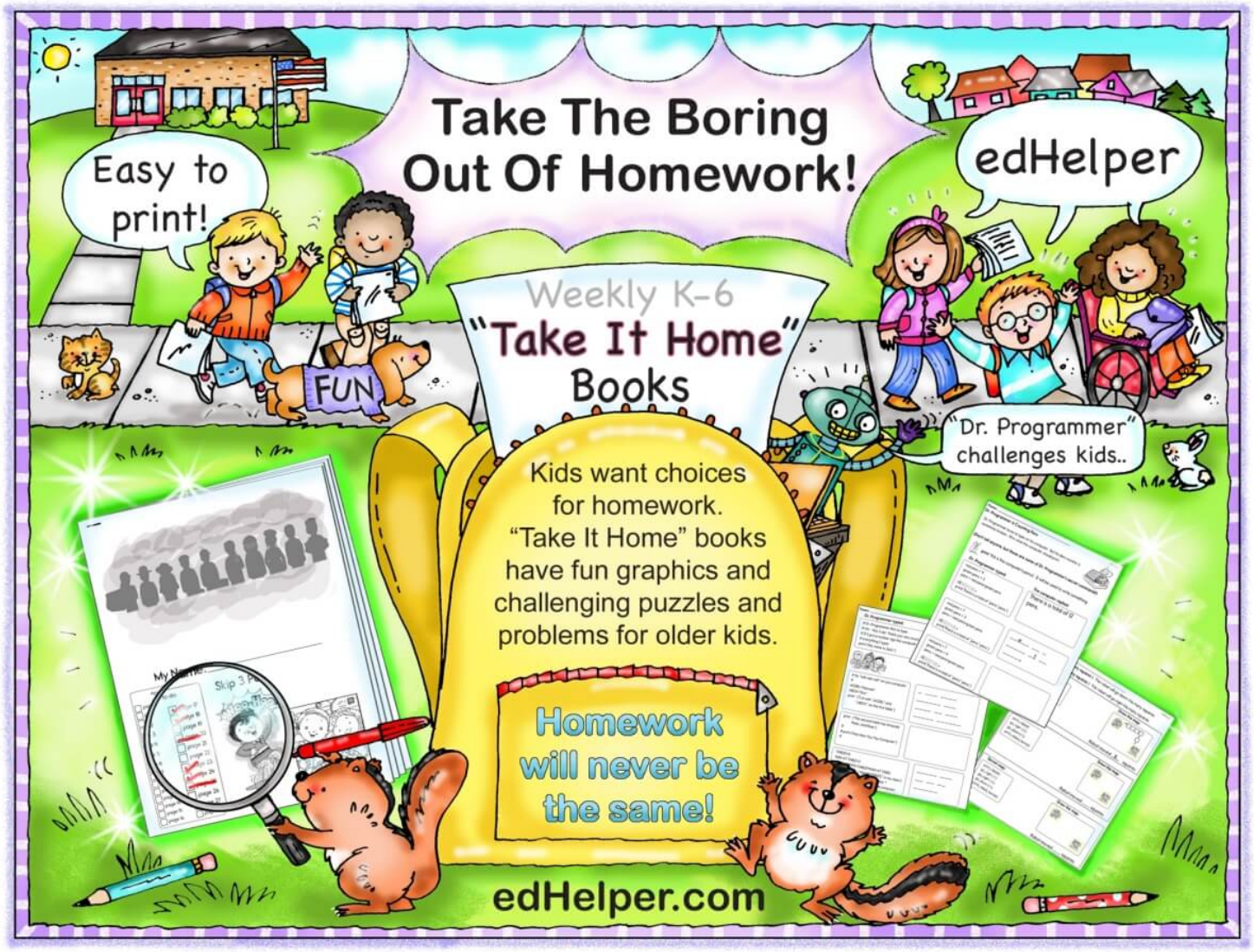
Take The Boring Out Of Homework!
Easy to print!
edHelper
Weekly K-6
"Take It Home" Books
FUN
"Dr. Programmer" challenges kids..
Kids want choices for homework. "Take It Home" books have fun graphics and challenging puzzles and problems for older kids.
Homework will never be the same!
edHelper.com