Name: _____

Complete each pattern, using the same rule. Write what the rule is.

E, Q, E, Q, ___, Q, E, Q, E, Q, E, Q

O, K, O, K, O, ___, ___, K, O, ___

Complete each pattern, using the same rule. Write what the rule is.

L, Q, K, O, J, M, I, K, H, I, G, ___, ___, E

Q, K, P, I, O, G, N, ___, ___, C

M, P, L, N, K, L, ___, ___, I, H

Name: _____

Make change. You can use $20, $10, $5, $1, 25¢, 10¢, 5¢, or 1¢.

Use the fewest bills and coins to make $36.34.

$20	$10	$5	$1

25¢ 5¢ 1¢ 1¢ 1¢ 1¢

Use the fewest bills and coins to make $42.22.

$20			

10¢

Use the fewest bills and coins to make $23.12.

Use the fewest bills and coins to make $12.27.

5 tens and 4 ones	3 pennies 2 quarters	Which number is even?
○ 54 ○ 405 ○ 4	○ 53¢ ○ 82¢ ○ 77¢	○ 56 ○ 55

Name: _____

Adding and Subtracting 9

1 + 9 = _____	9 + 9 = _____	7 + 9 = _____	14 - 9 = _____
9 + 11 = _____	21 - 9 = _____	11 + 9 = _____	9 + 4 = _____
4 + 9 = _____	9 + 9 = _____	8 + 9 = _____	9 + 10 = _____
1 + 9 = _____	20 - 11 = _____	14 - 9 = _____	13 - 4 = _____
9 + 2 = _____	17 - 8 = _____	2 + 9 = _____	15 - 9 = _____

7 + 9	16 - 9	5 + 9	14 - 9	6 + 9	15 - 9	4 + 9
13 - 4	2 + 9	11 - 9	3 + 9	12 - 3	12 + 9	21 - 9
8 + 9	17 - 8	9 + 9	18 - 9	1 + 9	10 - 1	10 + 9
19 - 9	11 + 9	20 - 11	19 - 9	15 - 9	11 + 9	10 - 1
14 - 9	13 - 4	9 + 2	20 - 11	14 - 9	9 + 4	21 - 9

10 - 1 = _____	10 - 1 = _____	9 + 1 = _____	1 + 9 = _____
9 + 2 = _____	11 - 9 = _____	5 + 9 = _____	16 - 9 = _____
9 + 12 = _____	19 - 9 = _____	16 - 9 = _____	14 - 9 = _____

Name: _____

Adding and Subtracting 9

4 + 9 = _____	9 - 1 = _____	14 - 9 = _____	11 + 9 = _____
9 - 7 = _____	9 + 2 = _____	8 + 9 = _____	15 - 9 = _____
2 + 9 = _____	10 - 9 = _____	15 - 9 = _____	9 - 7 = _____
9 - 2 = _____	16 - 9 = _____	9 - 6 = _____	9 + 10 = _____
9 - 8 = _____	9 - 2 = _____	20 - 11 = _____	18 - 9 = _____
6 + 9 = _____	9 + 11 = _____	13 - 4 = _____	9 + 7 = _____
12 - 3 = _____	14 - 9 = _____	10 - 1 = _____	21 - 9 = _____
17 - 8 = _____	9 - 6 = _____	9 + 6 = _____	8 + 9 = _____
19 - 9 = _____	9 + 6 = _____	9 + 2 = _____	10 - 9 = _____

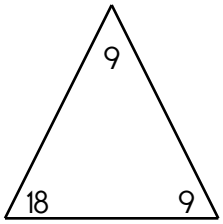

Fill in the blanks using numbers from the fact family.

☐ + ☐ = ☐

☐ + ☐ = ☐

☐ - ☐ = ☐

☐ - ☐ = ☐

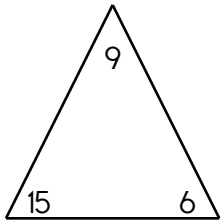

Fill in the blanks using numbers from the fact family.

☐ + ☐ = ☐

☐ + ☐ = ☐

☐ - ☐ = ☐

☐ - ☐ = ☐

Name: _____

David wants to buy a sea monkey. He has 6 dimes and 12 pennies. How much money does he have?	Mr. Brown poured 169 cups of orange juice. Then he poured 37 more cups of juice. How many cups of juice did he pour in all?	On Monday Miss Thompson served 88 cups of yogurt. On Tuesday she served 74 cups of yogurt. How many more cups did she serve on Monday than she did on Tuesday?

Write four words to describe this card.

1. _____
2. _____
3. _____
4. _____

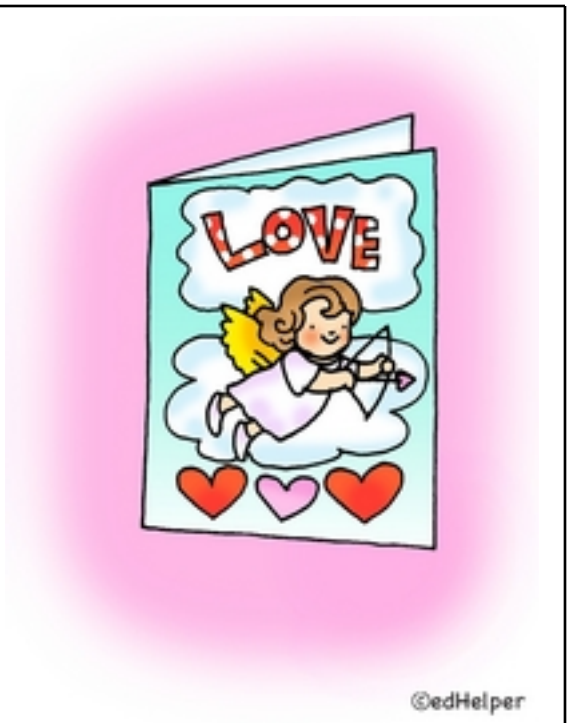

Count by 1.

10 _____ _____ _____ _____ 15

13 is 3 more than _____ .

eleven

$$\begin{array}{r} 32 \\ +\ 47 \\ \hline \end{array} \qquad \begin{array}{r} 40 \\ +\ 22 \\ \hline \end{array}$$

Name: _____

15	+5		-4				+8		-11
				-7		+6			
									+6
				+1		-9			
									+6
+3		+1		+2		-4			
									-8
-8						+7		-8	
+9		-5		-3	9	+2		+7	11

Combine the words to make a compound word.

under + water = _____

sales + woman = _____

6 8 - 8 = _____

Name: _____

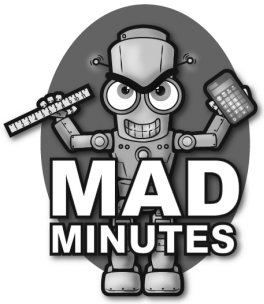

5 - __ = 3	__ - 8 = 1	__ - 4 = 1
8 - __ = 6	__ - 4 = 8	10 - __ = 7
__ - 7 = 1	10 - __ = 6	__ - 2 = 10
3 - __ = 1	__ - 4 = 5	12 - __ = 10

8 + 5 3	14 + __ 8	22 + 11 __	15 + 5 __
8 + __ 6	8 + __ 3	8 + __ 3	8 + 5 __

7 + 6	10 - 10	9 + 8	3 - 2	4 + 12	7 + 8
12 + 11	12 + 5	7 + 12	2 + 7	10 - 6	12 - 10

Name: _____

82 + 55	96 + 85	53 + 99	87 + 24	86 + 95	74 + 32
□1 + 7□ = 84	8□ + □8 = 15	6□ + □0 = 83	□5 + 56 = 7□	12 + □□ = 27	□5 + 6□ = 13
82 + 52	59 + 12	48 + 91	62 + 53	28 + 22	77 + 36
96 + 6□ = □5	8□ + □0 = 13	□□ + 64 = 10	32 + □8 = 1□	7□ + □8 = 15	□□ + 61 = 10
12 + 95	73 + 37	92 + 62	89 + 43	84 + 75	17 + 46
□8 + 5□ = 13	45 + □3 = 6□	□0 + 6□ = 94	□4 + 20 = 8□	5□ + 43 = □8	46 + □□ = 97

Name: _____

Find 2 equations hidden in each box. Good luck!

1 + 5

13

3 + 6

6 - 1

5

9

Write 2 equations: _____ _____

7

2 + 1

5 + 5

4 + 2

2 + 2

10

6 + 6

4

Write 2 equations: _____ _____

8 + 6

7

9 - 2

8 + 9

17

2

Write 2 equations: _____ _____

Name: _____

Find 2 equations hidden in each box. Good luck!

7 + 5 14 2

9 - 6 3

9 - 1 6 1 + 1

Write 2 equations: _____ _____

3 18 8 - 2

6

9 5

9 + 9 3 + 4

Write 2 equations: _____ _____

4 + 6 17 4 + 2

10

14

8 + 9

Write 2 equations: _____ _____

Name: _____

Subtract 1 or 10.

	67

	84

	45

	57

	20

	67

	87

	22

	99

	95

	71

Circle the two numbers that make 16.

12	14	2	
15	3	9	1
10	8	5	6
12	7	4	13	15

12	11	5	
3	9	13	2
15	8	3	8
5	7	6	9	3

$$\begin{array}{r} 2 \\ 3 \\ +\ 2 \\ \hline \end{array} \qquad \begin{array}{r} 2 \\ 5 \\ +\ 1 \\ \hline \end{array}$$

$$\begin{array}{r} 53 \\ +\ 15 \\ \hline \end{array}$$

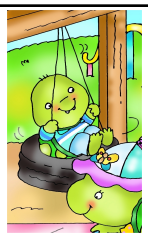

Write the missing sign.

10 ___ 4 = 14

100 more than 847

91 + 3 = _____

$$\begin{array}{r} 77 \\ -\ 71 \\ \hline \end{array}$$

49 - 5 = _____

Write **sn** or **ch** to complete each word.

_____at _____ild

_____in _____ake

$$\begin{array}{r} 26 \\ -\ 20 \\ \hline \end{array}$$

Name: _____

Color in the boxes.

16 or 9 = yellow, 18 or 13 = green,

15 or 3 = red

What is the hidden number? _____

9 + 4	9 + 7	7 + 2	9 + 7	7 + 2	7 + 2	9 + 6
9 + 7	2 + 1	9 + 6	9 + 4	9 + 6	9 + 9	9 + 7
7 + 2	9 + 4	9 + 4	9 + 4	9 + 6	9 + 9	9 + 7
2 + 1	7 + 2	9 + 7	9 + 7	7 + 2	7 + 2	9 + 6
9 + 7	9 + 4	2 + 1	9 + 9	9 + 6	9 + 6	7 + 2
7 + 2	9 + 9	2 + 1	9 + 9	9 + 4	2 + 1	9 + 7
2 + 1	9 + 7	9 + 7	7 + 2	7 + 2	9 + 7	9 + 9

seventeen

If May 10 is on a Wednesday, then what day of the week will May 14 fall on?

_____

Circle the words.

dumpdustuponshiplooksailboatfirst

dollarspokeduststoredumpsailboat

dumpalarmtailminussailboatshippat

Write the final part of the math analogy.

greater than : > :: less than : _____

Explain why you think your answer is correct.

Circle the odd number.

10 1 2 20

4 12

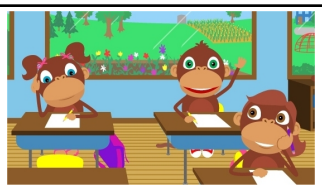

Name: _____

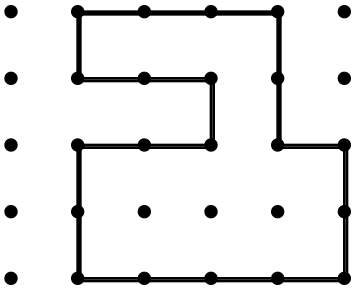

Perimeter =

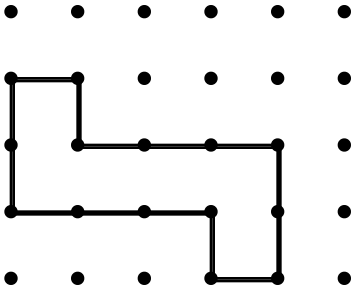

Perimeter =

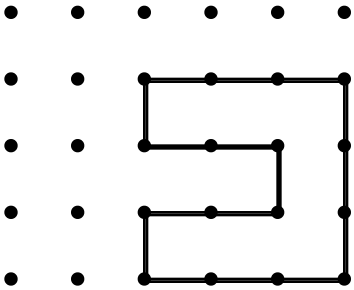

Perimeter =

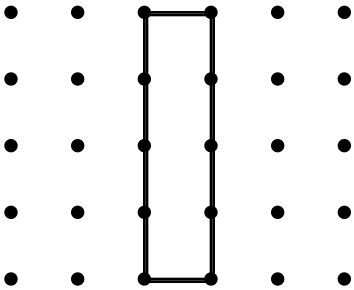

Perimeter =

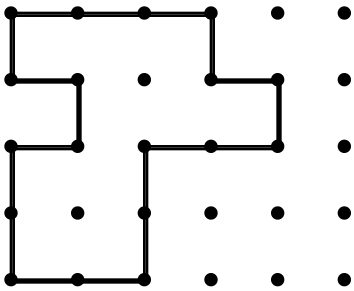

Perimeter =

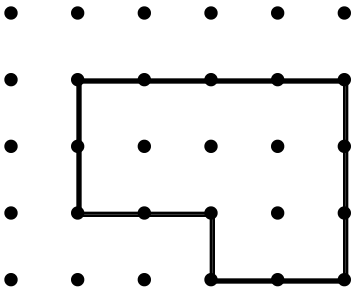

Perimeter =

Name: _____

Only use a pencil to write the numbers on the blank lines. You do not need any scrap paper! Solve it in your head. If you forget a number, then start over. Cool, huh?

Mental Math

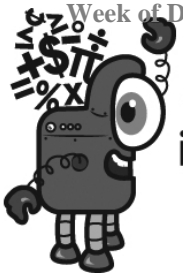

= Do it in your head!

imagine 8 in your head subtract 4 Write the number. ____ A	imagine 2 in your head add 5 double it Write the number. ____ ____ B C	imagine 8 in your head double it subtract 2 Write the number. ____ ____ D E	imagine 9 in your head subtract 2 double it add 8 Write the number. ____ ____ F G

What is the sum?

A + B + C + D + E + F + G

____ ____

Wow! Great job! That's the answer, but do you know how to SPELL the number?

____ ____ ____ ____ __t__ ____ ____ __n__

9 after 11 _____	3 before 16 _____	1 before 19 _____
1 after 16 _____	6 before 14 _____	5 before 17 _____
7 after 19 _____	8 before 11 _____	9 before 13 _____
4 after 12 _____	2 before 18 _____	4 before 12 _____

Name: _____

Complete the pattern.

8 16 24 32 40 48 ____ ____

2 3 4 5 6 7 ____ ____

12 16 20 24 28 32 ____ ____

10 12 14 16 18 20 ____ ____

36 45 54 63 72 81 ____ ____

14 21 28 35 42 49 ____ ____

8	4	2	9	7	7	5	4	5
+ 2	- 3	+ 5	- 4	- 7	+ 9	- 4	+ 7	+ 9

word root **duct** can mean **leader** **conduct, conductor**

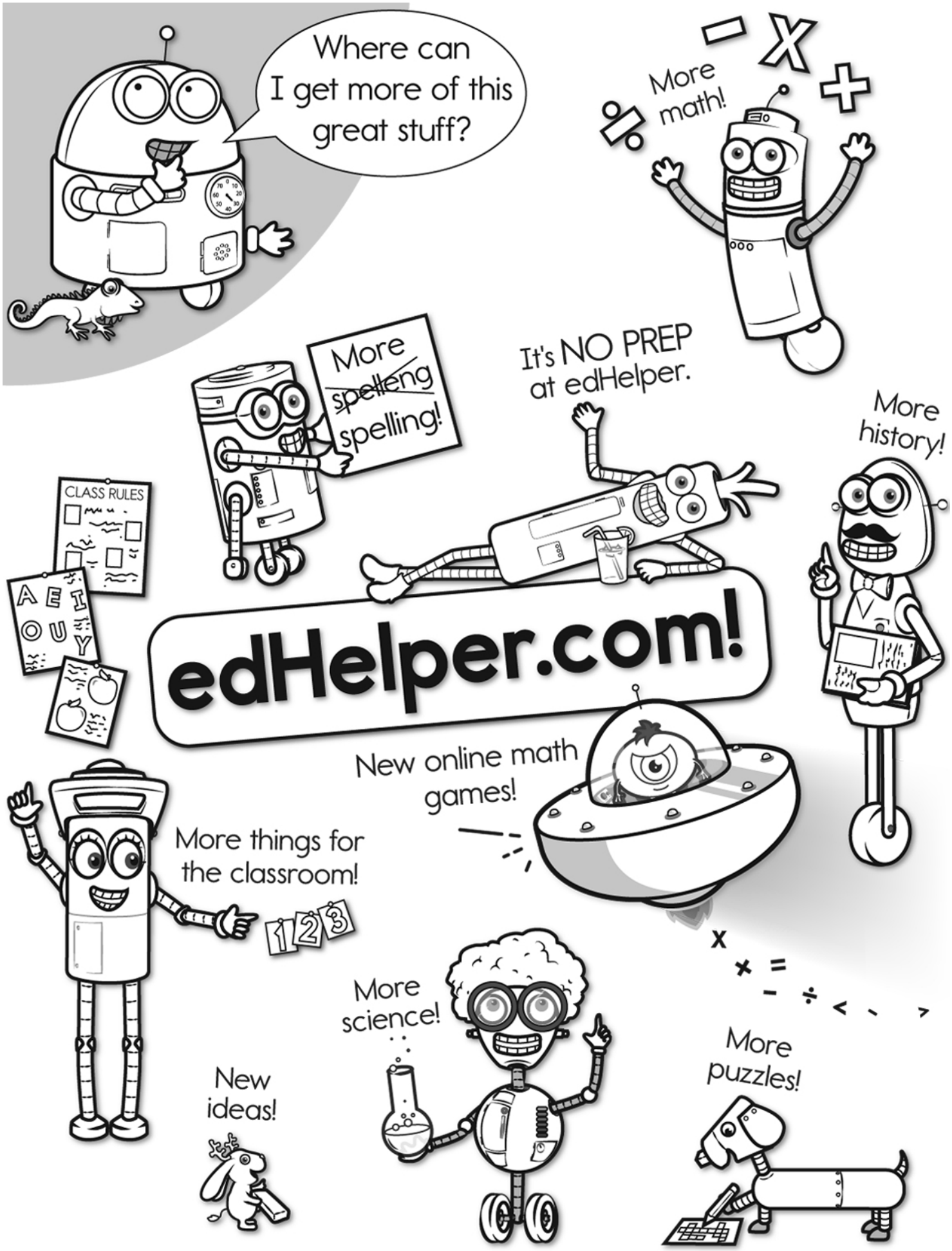
Where can I get more of this great stuff?
More math!
More spelleng spelling!
It's NO PREP at edHelper.
More history!
CLASS RULES
A E I O U Y
edHelper.com!
New online math games!
More things for the classroom!
1 2 3
More science!
More puzzles!
New ideas!

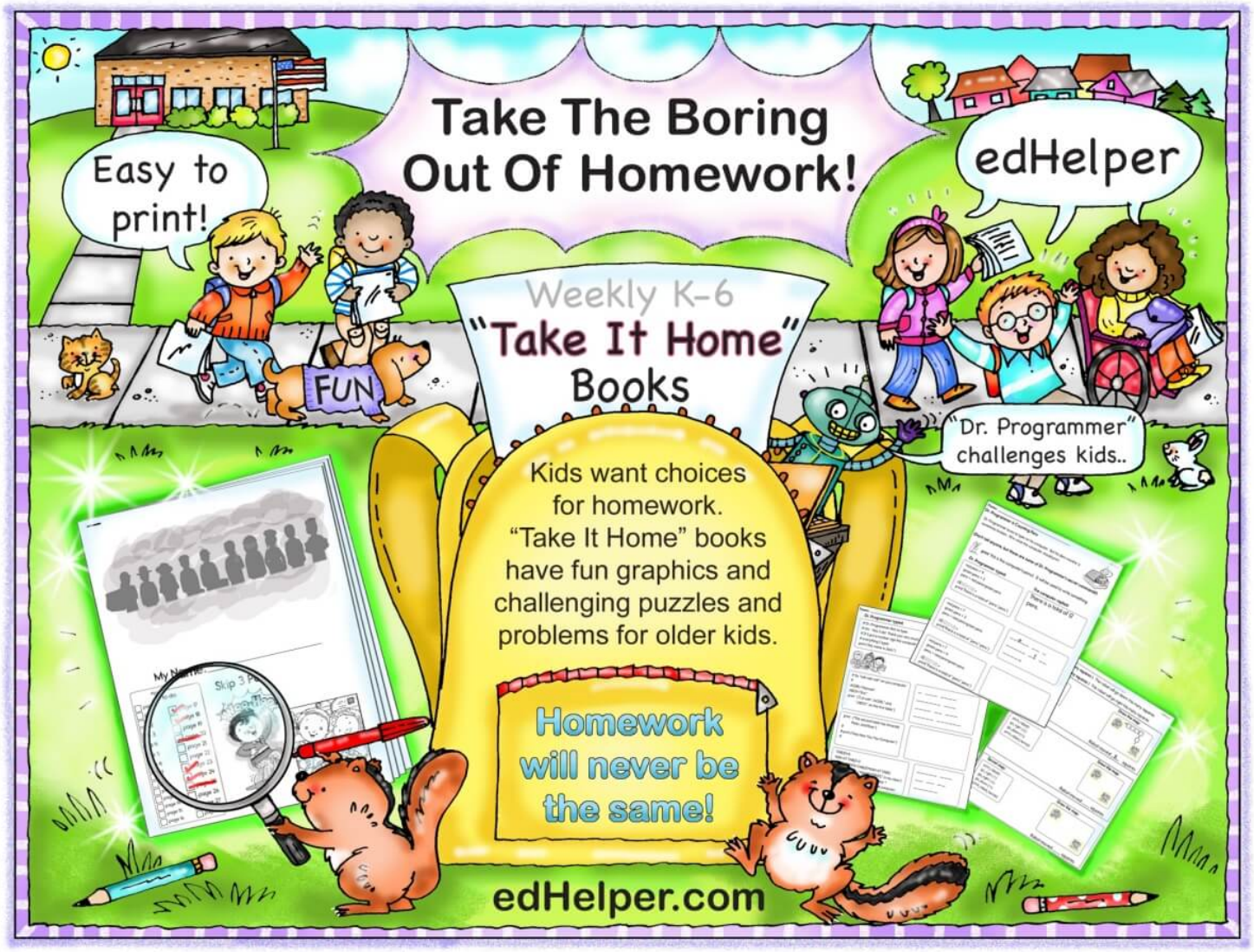
Take The Boring Out Of Homework!
Easy to print!
edHelper
Weekly K-6
"Take It Home" Books
FUN
"Dr. Programmer" challenges kids..
Kids want choices for homework. "Take It Home" books have fun graphics and challenging puzzles and problems for older kids.
Homework will never be the same!
edHelper.com