Name: _____

- [x] 8 + 10 = **18**
- [ ] 8 + 3 =
- [ ] 12 + 4 =
- [ ] 9 + 8 =
- [ ] 4 + 6 =
- [ ] 2 + 5 =
- [ ] 9 + 5 =
- [ ] 7 + 4 =
- [ ] 10 + 7 =
- [ ] 7 + 3 =
- [ ] 12 + 8 =

8	11	9	5	15	4	6	11	4	10	18	16	11	9	8	11
10	3	25	11	9	9	6	18	12	7	7	18	8	8	13	8
21	3	12	17	12	7	4	10	8	12	4	4	26	9	7	3
12	18	5	2	5	9	14	4	9	11	5	5	12	7	3	10
7	5	1	15	5	10	9	4	19	2	10	20	15	12	10	9
4	8	16	7	8	7	17	13	17	12	9	4	4	21	1	7
18	12	17	16	9	16	21	12	14	23	5	8	20	13	8	4
5	4	8 + 10 = 18			2	24	8	11	6	14	3	1	3	4	11
18	16	10	19	12	9	8	17	8	2	16	13	5	4	10	4
12	11	19	10	23	8	13	10	3	11	7	16	18	14	19	5
7	18	11	6	7	12	24	8	11	22	11	10	7	17	11	4
28	4	11	12	12	8	4	7	19	12	8	10	7	24	23	9
10	8	13	10	8	8	3	4	9	21	18	17	7	16	18	9
8	1	20	17	15	10	20	24	7	17	10	8	9	6	12	12

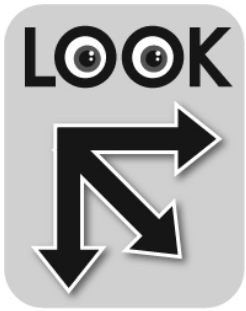

Write operation.

Write = sign.

Circle.

- [x] 3 + 4 = **7**
- [ ] 2 + 6 =
- [ ] 3 + 5 =
- [ ] 3 + 7 =
- [ ] 9 + 9 =
- [ ] 10 + 10 =
- [ ] 3 + 9 =
- [ ] 9 + 7 =
- [ ] 11 + 2 =
- [ ] 7 + 4 =
- [ ] 8 + 5 =

9	8	14	10	8	3	7	3	11	10	9	10	8	3	9	6
7	6	11	8	8	10	3	8	12	9	9	19	29	9	2	12
23	2	12	12	14	18	12	16	13	19	17	7	3	12	18	7
4	6	9	17	9	7	3	8	6	12	1	4	7	7	3	6
3	8	10	23	1	2	10	14	23	3	7	11	10	6	6	10
9	2	9	10	20	13	10	14	8	5	9	28	14	11	5	9
8	12	19	11	7	17	0	2	4	8	9	13	7	2	2	14
8	28	6	14	2	11	9	11	19	20	18	3	7	14	9	13
11	9	3	4	3	2	3	4	12	11	13	8	9	9	0	2
9	7	3 + 4 = 7			10	12	7	10	14	13	5	9	2	9	7
13	16	4	5	7	13	17	16	7	25	10	13	3	5	7	11
19	8	12	16	16	4	4	17	2	6	9	10	2	10	3	18
14	6	11	5	28	3	5	6	11	18	3	9	20	14	10	8

Name: _____

A	B	C	D	E	F	G	H	I
•	•	•	•	•	•	•	•	•

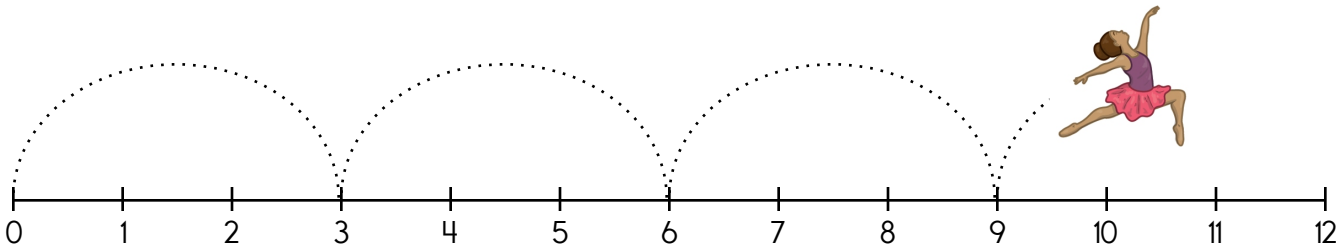

Look at the pattern. The dancer will next go to number _____.

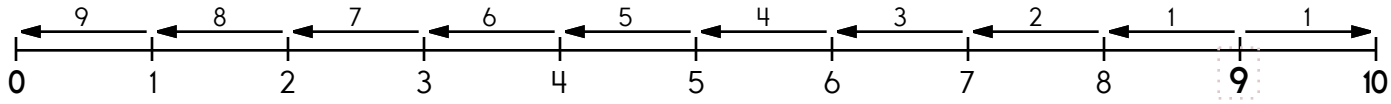

9 is ___9___ spots away from 0. 9 - _____ = 0

9 is ___1___ spot away from 10. 9 + _____ = 10

Is 9 closer to 0 or 10? 9 is closer to _____

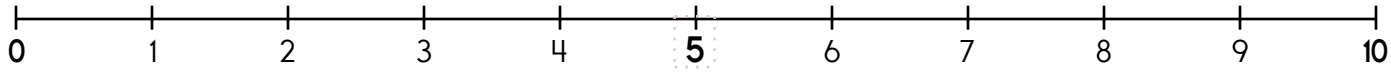

5 is _____ spots away from 0. 5 - _____ = 0

5 is _____ spots away from 10. 5 + _____ = 10

Is 5 closer to 0 or 10? 5 is closer to _____

word root **voc** can mean **voice** **vocal, vocalist**

Name: _____

Write the letters in order.

a b c d e f g h i j k l m n o p q r s t u v w x y z

e i o

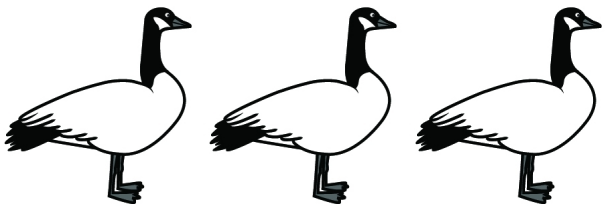

o d e

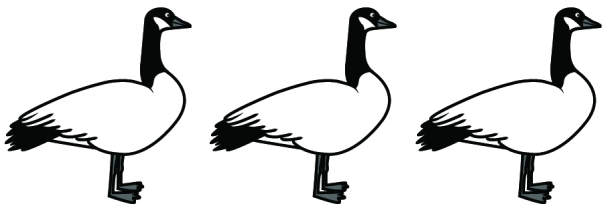

Trace and write.

live live live

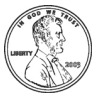

= 1 ¢

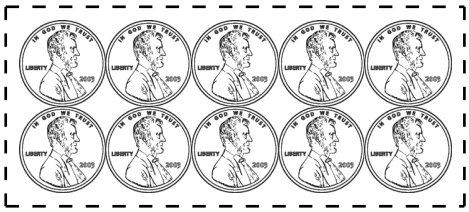

How much?

_____ ¢

two	six	eight

The tree has white flowers.

The tree has white flowers.

Which shows a way to take apart 7?

- ⬭ 7 - 1 = 6
- ⬭ 9 - 7 = 2
- ⬭ 9 - 9 = 0

Which is a doubles fact?

- ⬭ 6 + 2 = 8
- ⬭ 2 + 2 = 4
- ⬭ 8 + 4 = 12

8 - 3 = _____

⬭ 1 ⬭ 9 ⬭ 11

⬭ 14 ⬭ 5 ⬭ 10

Name: _____

Here is an example of shade box addition:

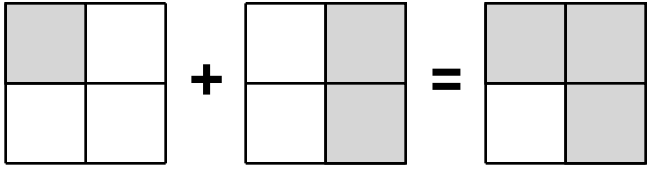

Complete this shade box addition.

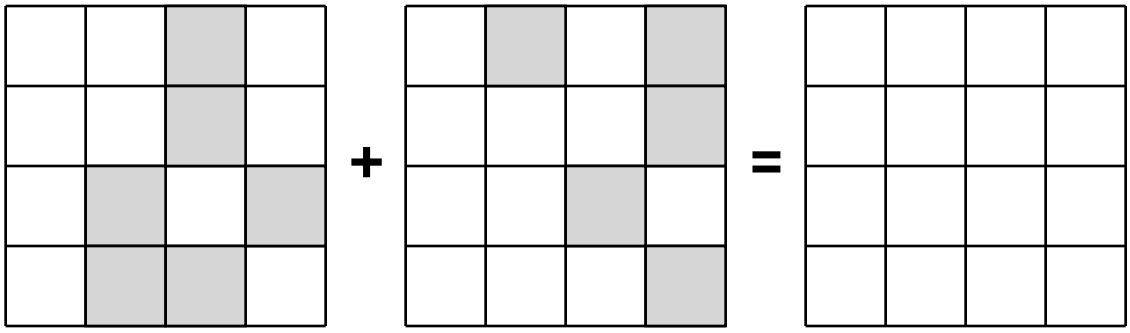

6 + 5 = _____

three

7 - 3

five

Daniel has 9 friends. Chris has 10 friends. Which boy has an odd number of friends?

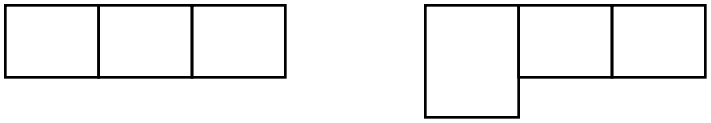

Write the words into the boxes.

yes

are

What is the sum of 1 and 3?

○ 4 ○ 10 ○ 15

nineteen

○ 19 ○ 11 ○ 5

9 - 7 = _____

○ 2 ○ 2 ○ 16

USED R P S K S L S E U S E D D M N E S I D Z

MORNING M O R N I G N N P N O Q M O R N I N G N

BEG B E G M G I T N F J A E E G R P B E E G

SHINE A E S E Z H S N Q S H I N E G L I S O N

LINE D I L L I N E R L I N G Z L O I N E B I

word root **enni** can mean **year** **perennial, centennial**

Name: _____

Jack drew animal cartoons. He drew six rabbits, four deer, three bears, and six horses. How many rabbits, horses, and deer did he draw?	Jessica asked Adam how many cows he saw. He said there were fewer than 23. There were more than 21. How many cows did Adam see?	Nathan bought 3 balloons. The writing on the balloons said, "I need a hug." Each balloon cost $0.26. How much did the balloons cost in all?

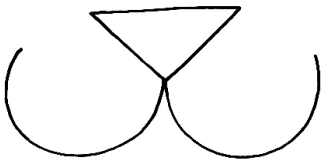

Add to these lines to draw a silly picture.
Turn your paper around if you need to.

Write a sentence to describe your picture:

_____

_____

y	e	y	s	v	q
a	e	g	r	i	q
p	l	i	v	e	y
g	e	e	l	i	v

live

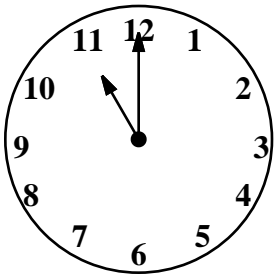

____ : 00

7 + 6 = ☐

Make 7.

2 + 5	3 + ____	____ + 6
____ + 1	____ + 4	5 + ____

3 + 5

word root **cor** can mean **together or with** **corrupt, corruption**

Name: _____

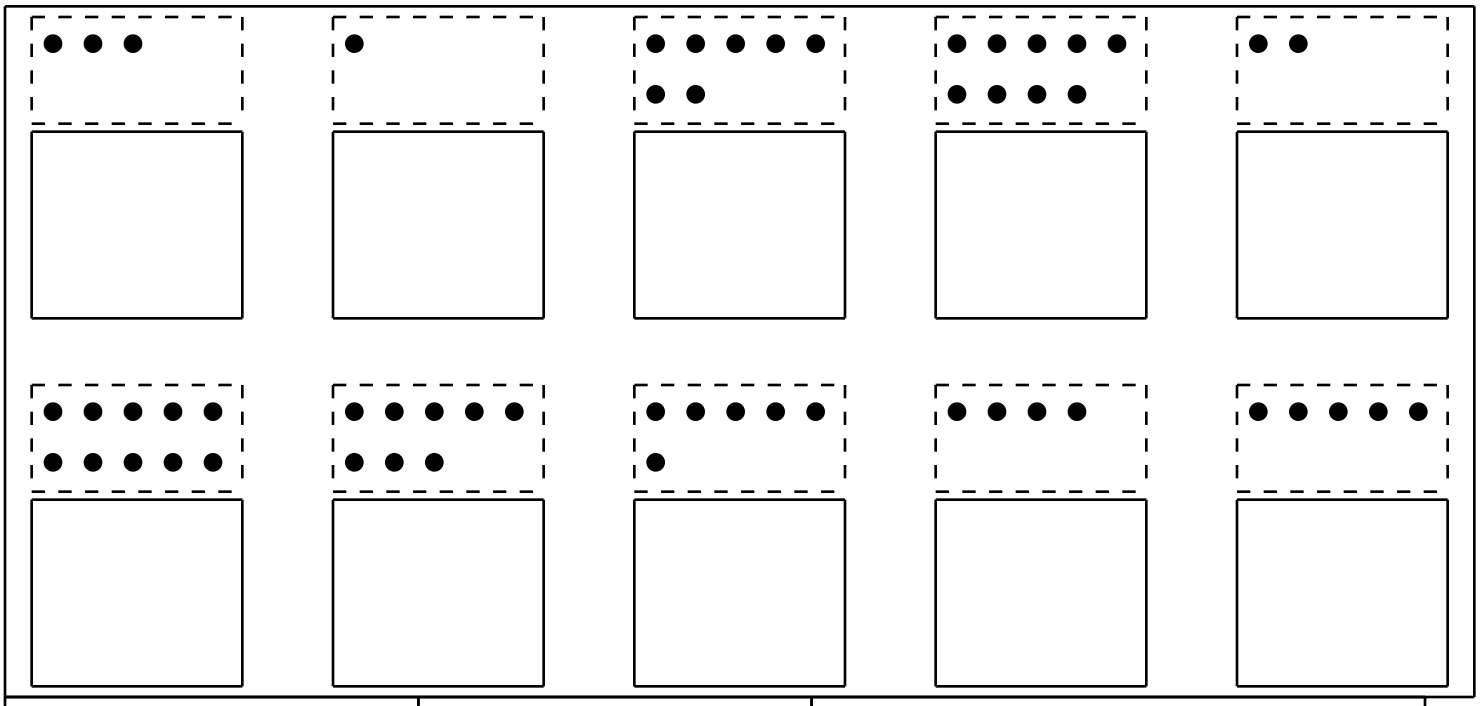

Draw 9 candles.

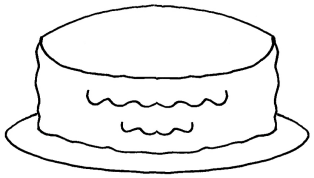

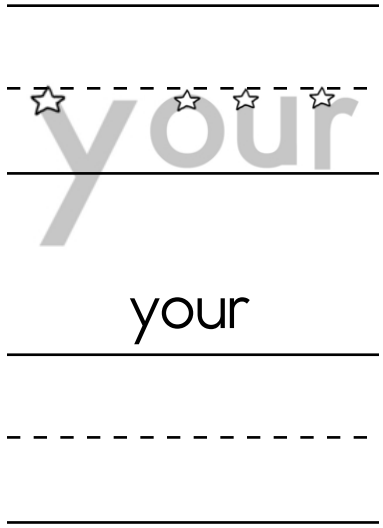

How many?

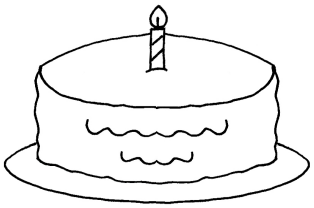

_____

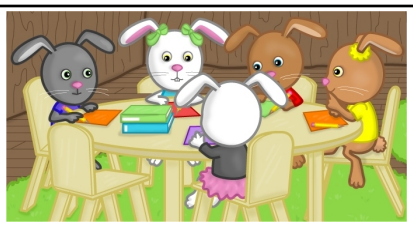

Color the pictures that begin with the letter **B**.

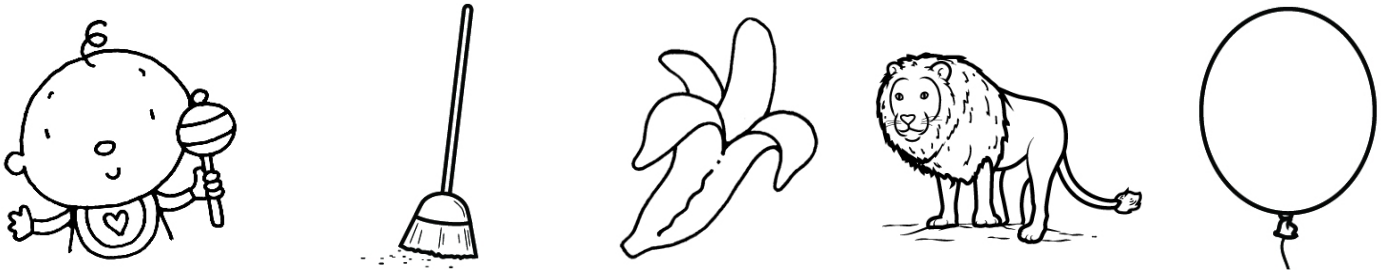

Name: _____

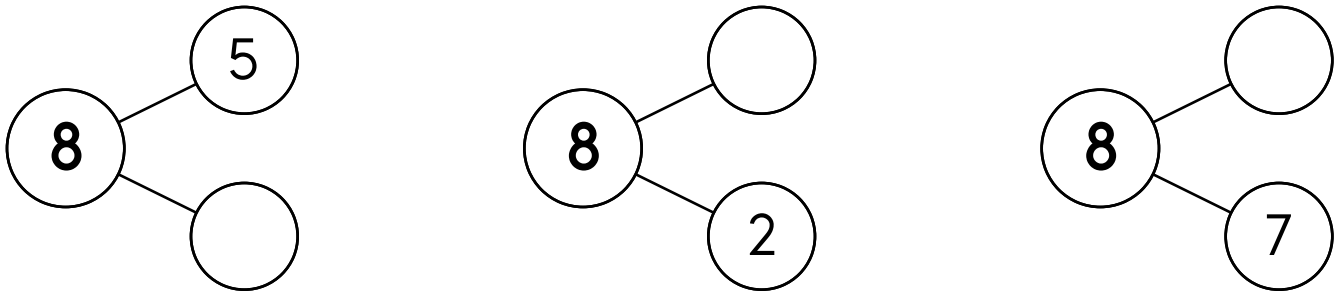

What numbers make 8?

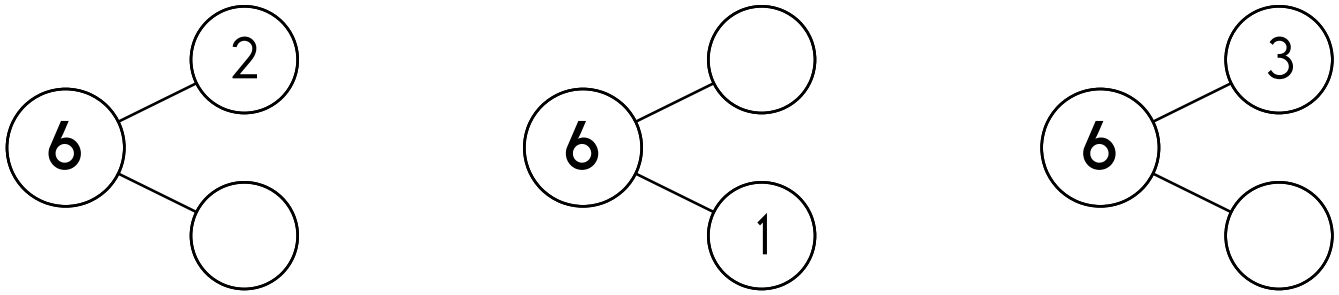

What numbers make 6?

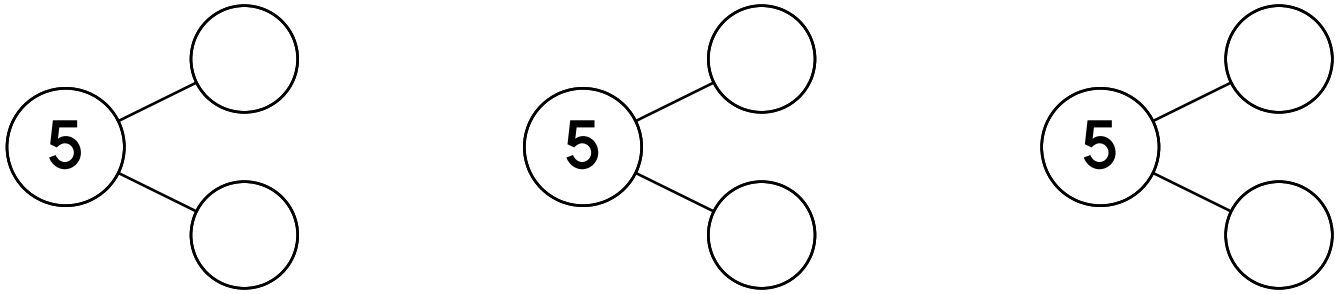

What numbers make 5?

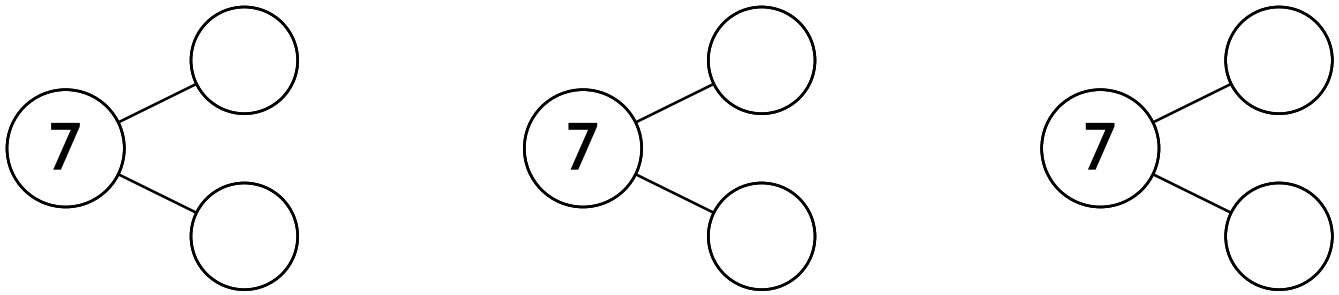

What numbers make 7?

Name: _____

Cross off the letter that does NOT belong.

E, J, N, O, T, Y

Why does _____ not belong in the pattern?

Cross off the letter or number that does NOT belong.

B, I, 4, B, I, 4, B, I, 4, B, I, 4, 4, B, I

Why does _____ not belong in the pattern?

Name: _____

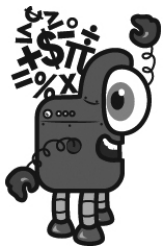

Mental Math — #1 —

- Start with the number 6. 6

- Add 2 tens. _____
  3 6 2 6 4 8 2 7 7 9 (Circle your answer to double check you are correct.)

- Subtract 5. _____
  7 5 3 1 1 2 1 9 6 9

- Divide by 7. _____
  4 1 7 0 8 8 1 8 3 6

- Add 3 tens. _____
  7 8 2 5 3 3 3 3 6 8

- Divide by 3. _____
  1 4 4 2 1 1 7 8 9 3

- Add a dozen. _____
  2 3 1 8 3 2 4 5 6 6

Name: _____

Complete the pattern.

3 6 9 12 15 18 21 ___

4 8 12 16 20 24 28 ___

2 4 6 8 10 12 14 ___

5 10 15 20 25 30 35 ___

Complete the pattern.

1 2 3 4 5 6 ___ ___

8 10 12 14 16 18 ___ ___

5 6 7 8 9 10 ___ ___

Name: _____

Complete the pattern.

12 16 20 24 28 ☐ ☐ ☐

10 15 20 25 30 ☐ ○ ☐

6 9 12 15 18 ☐ ☐ ☐

15 18 21 24 27 ☐ ☐ ☐

Complete the pattern.

4 5 6 7 8 ___ ___ ___

6 8 10 12 14 ___ ___ ___

20 24 28 32 36 ___ ___ ___

Name: _____

upon • know • foxes • chop • shop • wait • low • shape • no
cold

word has the sound of o like in snow	word has the sound of o like in fox	does not fit

Look under the mat for the key.

Look under the mat for the key.

What is the difference for 3 - 3?

○ 1 ○ 4 ○ 2 ○ 0

3 - 3 = _____

○ 11 ○ 9 ○ 0

4 is more than

○ 3 ○ 4 ○ 5

GOES	G	O	E	K	R	E	S	G	O	E	S	N	H	F	E	D	E	G	S	J	Z	G
SAME	E	S	X	T	H	A	K	S	A	M	E	S	Y	S	A	M	E	E	S	U	E	C
BEST	T	B	E	B	E	S	T	C	B	E	D	W	B	E	S	T	L	U	S	E	R	B
SEVEN	R	K	O	E	F	T	S	E	V	E	N	S	E	V	A	N	D	A	M	G	L	Y
CHIP	A	C	R	I	C	C	H	I	P	H	U	H	E	I	P	X	Y	H	P	W	D	Z
CART	O	R	F	T	Y	T	S	D	C	A	F	R	T	A	N	B	A	C	C	A	R	T

Name: _____

Justin put 6 sodas on a tray. Maria took 2 sodas off the tray. How many sodas were left on the tray?

8 tens and 1 one

○ 18 ○ 81 ○ 801

Write the missing sign.

8 ___ 6 = 2

Count by 5s.

7 12 ____

zero | one

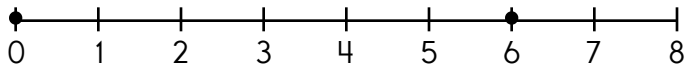

0 + _____ = 6

Hints:

5 + 0 = 5
1 + 4 = 5

Add to Make 5

2	3	2	3	1
3	5	2	2	3
2	0	3	4	1
2	3	2	3	1
1	2	2	1	4

Find at least four different ways to make 5.

96

I am in the ones place.

What number am I? _____

I am in the tens place.

What number am I? _____

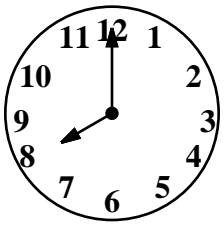

____ : 00

14 - 6

seven

four

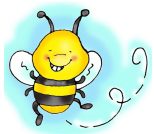

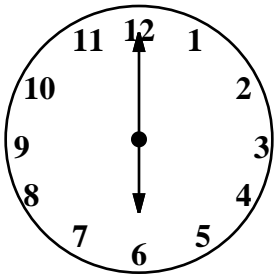

_____ : 00

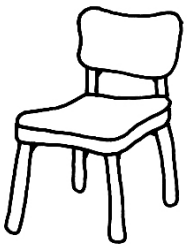

Read the word.
Clap your hand for each syllable.
How many syllables?

chair

1 2 3

Name: _____

Draw a slide of the shape by moving the shape 3 dots to the right and 2 dots down.

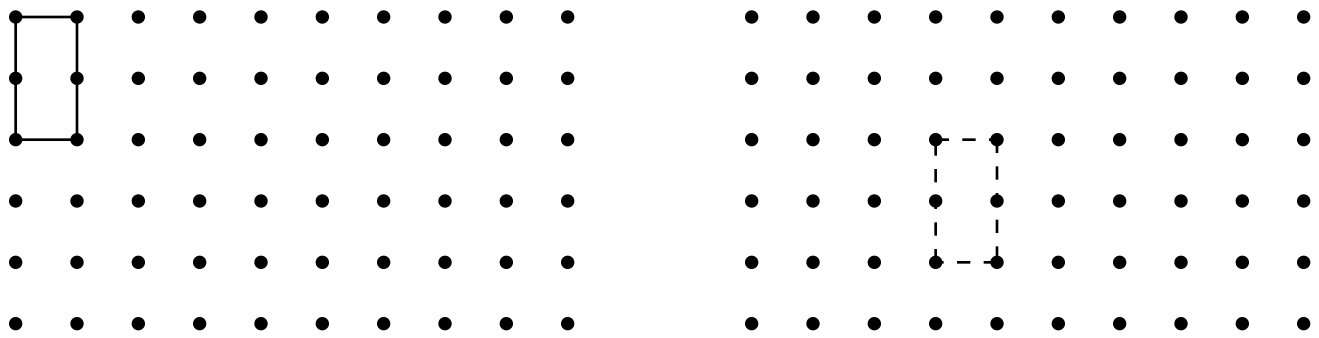

Draw a slide of the shape by moving the shape 2 dots to the right and 1 dot down.

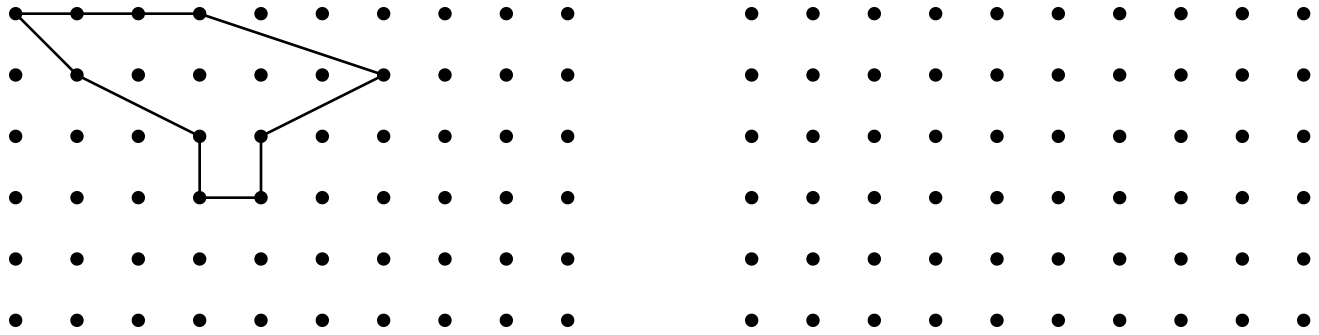

Draw a slide of the shape by moving the shape 3 dots to the right and 3 dots up.

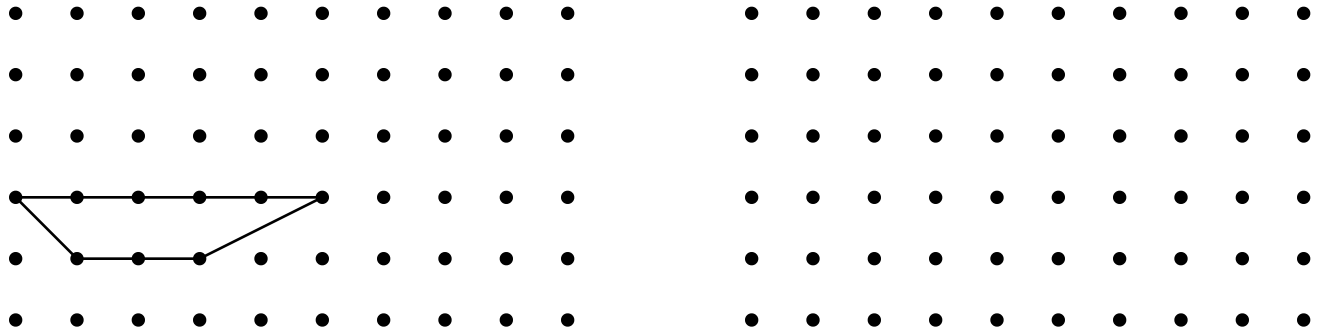

Name: _____

Mental Math

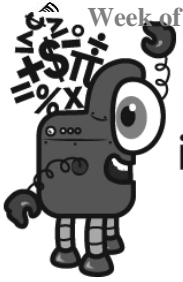

= Do it in your head!

Only use a pencil to write the numbers on the blank lines. You do not need any scrap paper! Solve it in your head. If you forget a number, then start over. Cool, huh?

imagine 3 in your head add 6 Write the number. ____ A	imagine 9 in your head add 4 add 5 Write the number. ____ ____ B C	imagine 6 in your head double it add 9 Write the number. ____ ____ D E	imagine 7 in your head subtract 3 add 8 Write the number. ____ ____ F G

What is the sum?

A + B + C + D + E + F + G

____ ____

Wow! Great job! That's the answer, but do you know how to SPELL the number?

____ ____ ____ ____ ____ ____ **-** ____ ____ **u** **r**

9 after 15 _____	3 before 14 _____	5 after 17 _____
1 after 16 _____	4 before 18 _____	8 after 11 _____
4 after 14 _____	6 before 19 _____	3 after 12 _____
2 after 18 _____	9 before 17 _____	7 after 13 _____

Name: _____

Complete the pattern.

20 25 30 35 40 45 50 ____

8 12 16 20 24 28 32 ____

9 12 15 18 21 24 27 ____

5 6 7 8 9 10 11 ____

Write <, >, or =.

19 ◯ 10	63 ◯ 61	20 ◯ 78
99 ◯ 53	73 ◯ 29	23 ◯ 95
58 ◯ 56	77 ◯ 77	32 ◯ 44

What is the sum of 1 + 1 + 2?

◯ 5 ◯ 4 ◯ 12 ◯ 11

3 tens and 9 ones

◯ 39 ◯ 1 ◯ 3

What is the difference for 6 - 6?

◯ 5 ◯ 2 ◯ 4 ◯ 0

4 + 6 = ☐ 9 + 7 = ☐

nine

9 + 7 = ☐ 5 + 7 = ☐ 9 + 3 = ☐ 4 + 8 = ☐ 5 + 8 = ☐

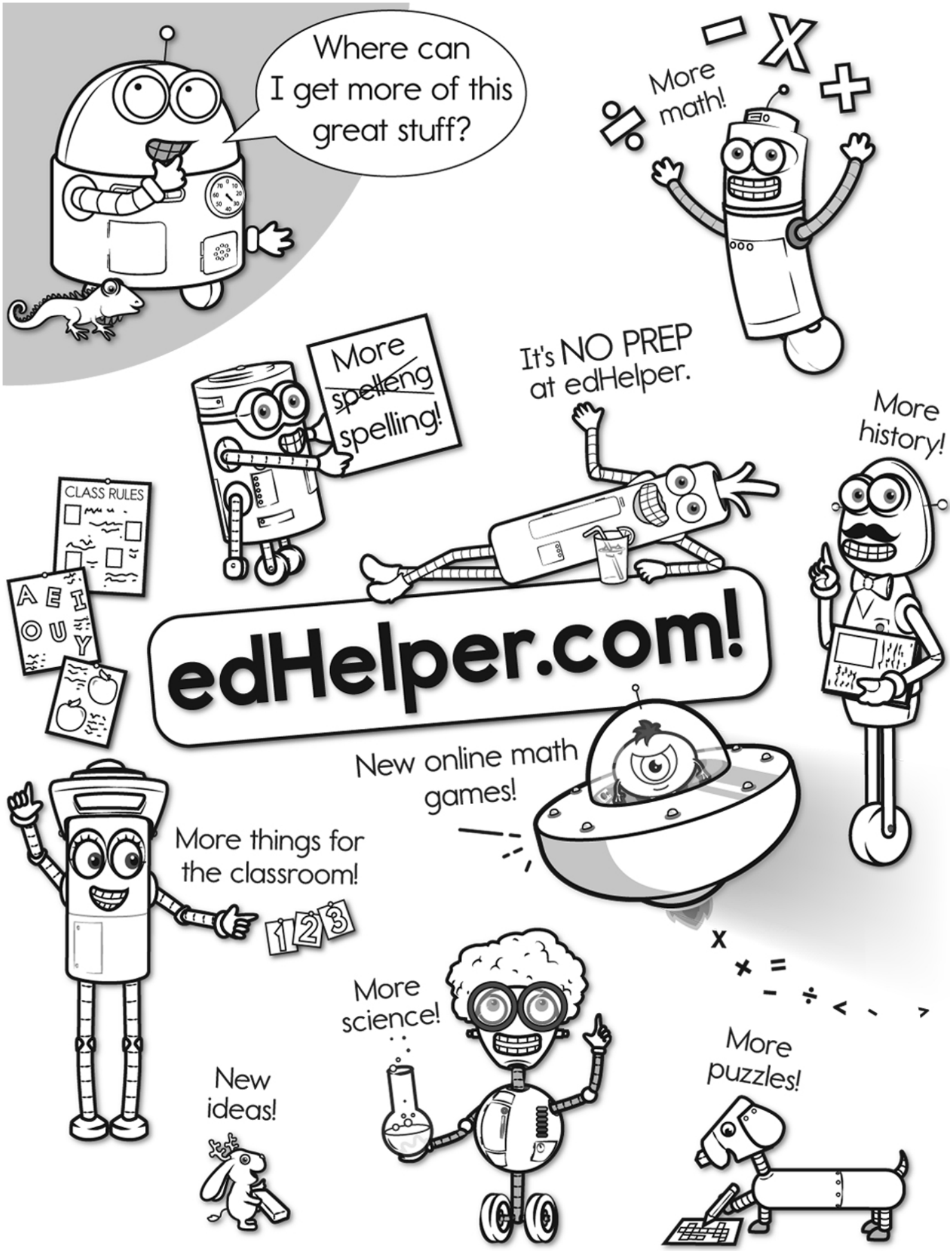
Where can I get more of this great stuff?
More math!
More spelleng spelling!
It's NO PREP at edHelper.
More history!
CLASS RULES
A E I O U Y
edHelper.com!
New online math games!
More things for the classroom!
1 2 3
More science!
More puzzles!
New ideas!

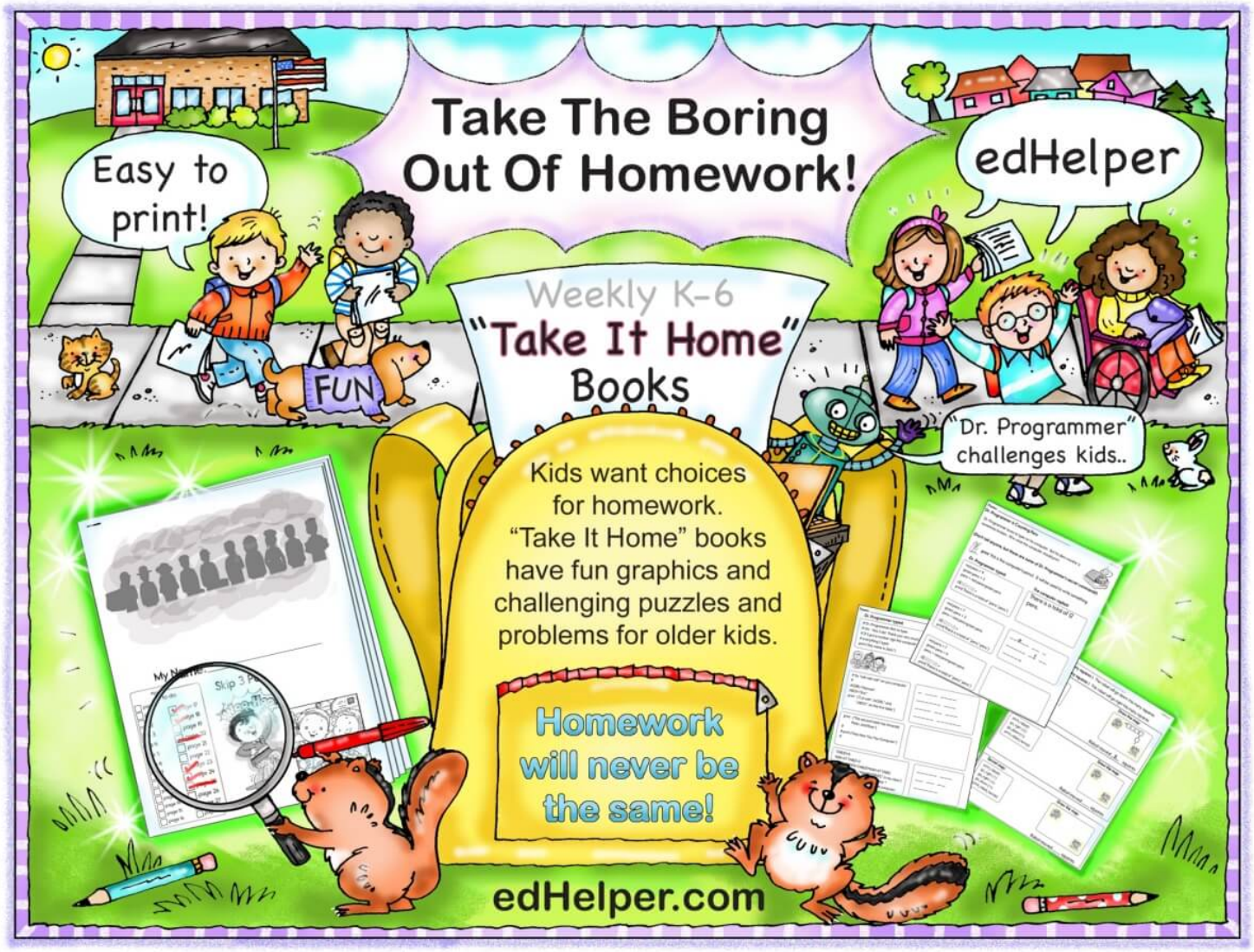
Take The Boring Out Of Homework!
Easy to print!
edHelper
Weekly K-6
"Take It Home" Books
FUN
"Dr. Programmer" challenges kids..
Kids want choices for homework. "Take It Home" books have fun graphics and challenging puzzles and problems for older kids.
Homework will never be the same!
edHelper.com