Name: _____

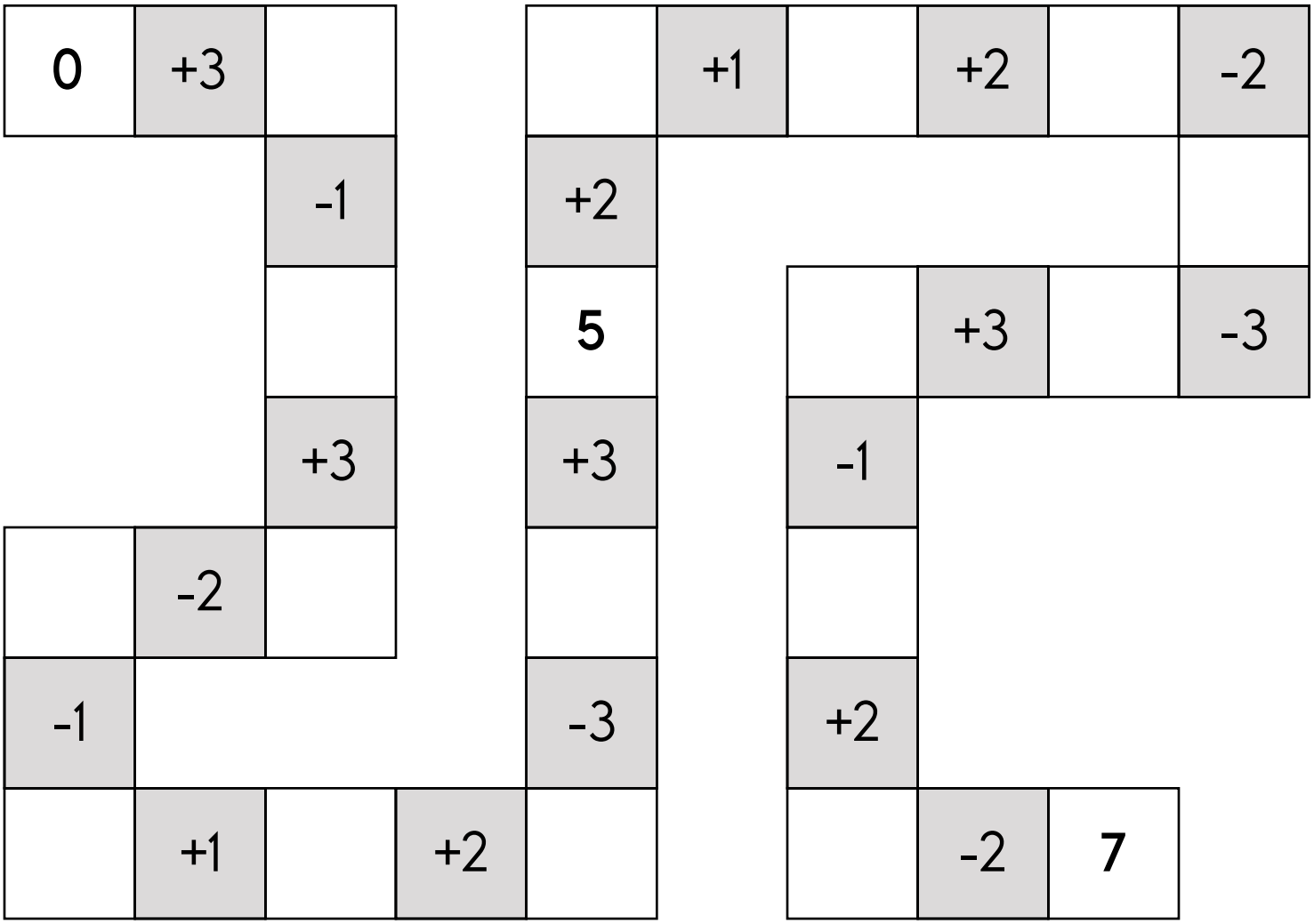

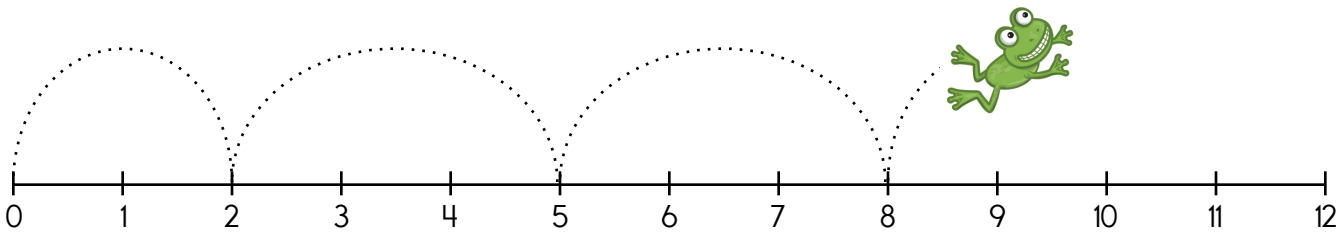

Look at the pattern. The frog will next go to number _____.

He will drink the cold milk.

He will drink the cold milk.

Name: _____

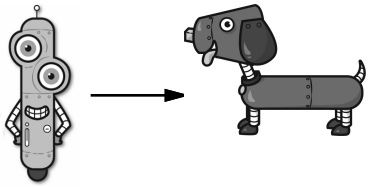

Help Robot find Rover. Color the boxes that have a difference of 6 or 4 to make a path.

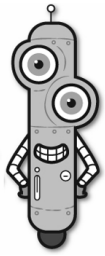	9 - 3	12 - 6	12 - 6	11 - 5	13 - 11
12 - 3	13 - 9	9 - 2	14 - 9	15 - 11	15 - 4
13 - 8	8 - 4	12 - 6	11 - 5	10 - 4	8 - 4
14 - 6	7 - 3	8 - 4	14 - 8	12 - 6	10 - 6
10 - 8	9 - 8	11 - 10	13 - 1	10 - 5	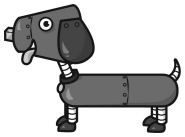

Name: _____

Mrs. Hernandez put twelve pecans on her cake. Then she put ten more pecans on the cake. How many pecans were on the cake?

Erin saw a red bug. Nathan saw nine white bugs. How many more bugs did Nathan see?

Hannah is left-handed. She wrote her name 3 times with her right hand. She wrote her name 7 times with her left hand. How many times did she write her name?

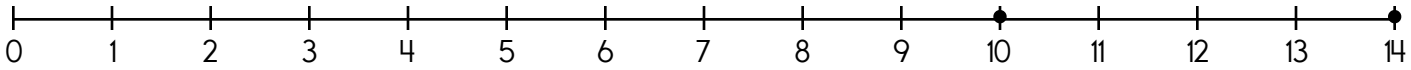

Buster Bear ate two cups of honey. His mother ate six cups of honey. His father ate eight cups of honey. How many cups of honey did they eat in all?

10 + _____ = 14

Which shows a way to make 7?

○ 3 + 2 ○ 2 + 9

○ 8 + 4 ○ 3 + 4

9 - 4 = _____

○ 6 ○ 12 ○ 5 ○ 13

○ 9 ○ 3

5 - 4 = _____

○ 1 ○ 4 ○ 1

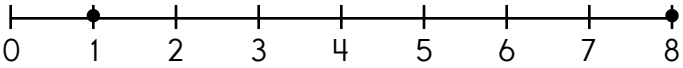

8 - _____ = 1

eight

Write the missing sign.

9 ___ 1 = 8

Name: _____

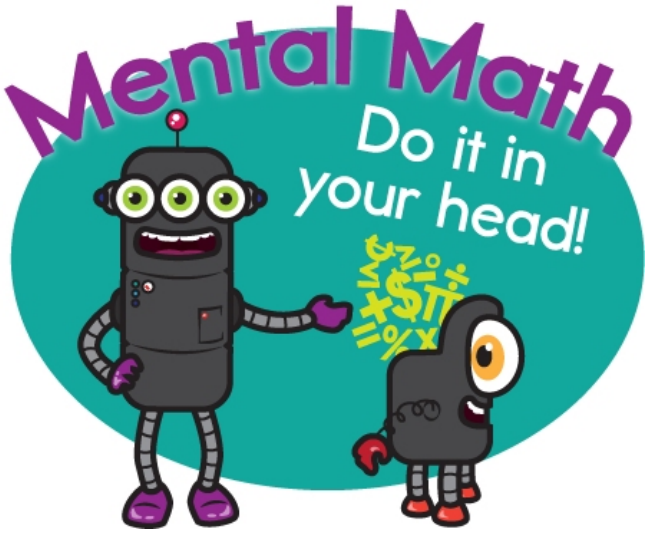

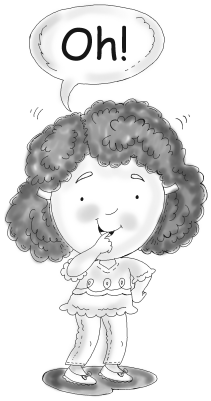

	+1	-1	+2	-2
86				
75				
40				
62				
54				
27				
38				
83				
29				
61				

Name: _____

Peter put five marbles into a bag. Connor put four marbles into the same bag. How many marbles are in the bag?

5 + 4 = ____

There are _____ marbles in the bag.

At the park Jack saw four blue birds. He also saw three red birds. How many birds did he see in all?

4 + 3 = ____

He saw _____ birds at the park.

There are eight birds sitting on the fence. Then two birds flew away. How many birds are sitting on the fence now?

8 - 2 = ____

There are _____ birds sitting on the fence.

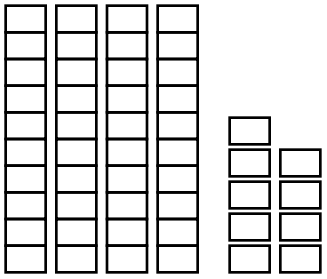

____ tens ____ ones

Number = _____

Jack has four teddy bears. His sister, Wendy, has five teddy bears. How many teddy bears do they have in all?

They have _____ teddy bears.

- ○ cme
- ○ kuhm
- ○ comi
- ○ come

w	b	j	y	s	l
b	a	e	i	c	y
l	b	l	a	c	k
y	y	j	y	e	s

Word Bank

black yes

Write < or > in each circle.

28 ◯ 64 64 ◯ 60 39 ◯ 34

Write how much to add.

2 (+ 2) 4 (+ 2) 6

Start with 2.

Add 2. Repeat.

3 ◯ 4 ◯ 5

Start with _____.

Add _____. Repeat.

4 ◯ 7 ◯ 10

Start with _____.

Add _____. Repeat.

What is the difference for 8 - 1?

○ 8 ○ 12 ○ 5 ○ 7

six

○ 6 ○ 12 ○ 3

9 tens and 8 ones

○ 9 ○ 89 ○ 98

Name: _____

There are five cages. There are three puppies in each cage. How many puppies are there in all?

Ava counted 39 parents at the picnic. Emma counted 9 more than Ava. How many parents did Emma count?

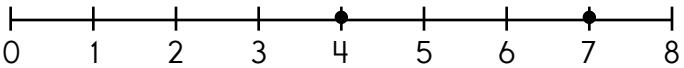

Ava has 2 coins. They equal 50¢. What coins does Ava have?

4 + _____ = 7

Write the missing letter to spell **ask**.

a_k as_ _sk

l	c	h	h	y	c
e	t	b	c	s	o
u	e	i	j	e	h
b	l	u	e	n	h

blue

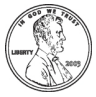

= 1 ¢

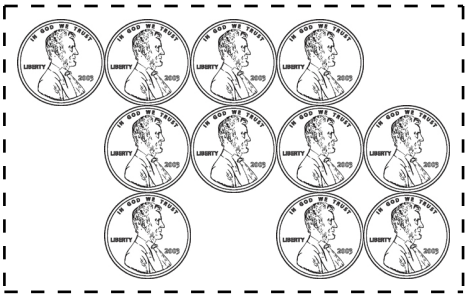

How much?

_____ ¢

8 - 4 = _____

○ 4 ○ 3 ○ 13

○ 9 ○ 8 ○ 10

What is the sum of 6 and 0?

○ 6 ○ 6 ○ 14

5 is more than

○ 6 ○ 4 ○ 5

GO T N Z O A G O H G O O Y G E J W O X O L F

CROWN R H N J K W C R O N N C R O W N W R F O N

Name: _____

i	t	e	n	i	u	i	v	a	i	l	g
g	m	a	d	e	i	q	f	h	s	t	n
i	a	a	n	y	h	o	i	h	n	u	e
l	e	q	s	i	n	g	v	u	o	v	w
w	i	s	h	w	k	g	e	v	w	s	o
u	l	n	l	l	a	u	g	h	a	l	l

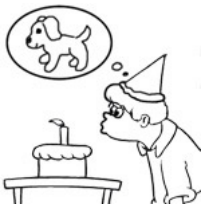

wish →

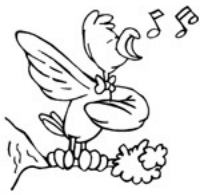

sing →

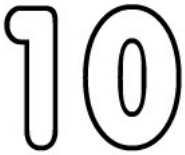

ten →

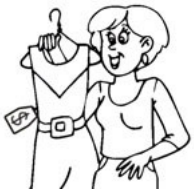

new ↓

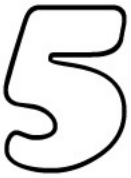

five ↓

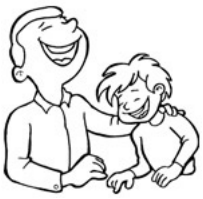

laugh →

made any now

found

found

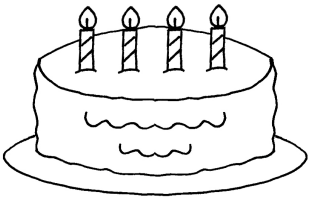

How many?

_____

Name: _____

Baba Nina made 25 blini. Her family ate 19 of them. How many blini were left?	Max went to the beach. He found 2 quarters, 1 nickel, 3 dimes, and 6 pennies. How much money did he find in all?	There were 5 pins on the sewing table. Hunter put 4 more pins on the table. How many pins are on the table now?

○ cutt ○ kut ○ cut ○ kuh	11 - 9 _____	○ cald ○ coold ○ kohd ○ cold	What day comes after Wednesday? _____

1 - 0 = _____ ○ 1 ○ 9 ○ 13	nine ○ 5 ○ 9 ○ 3	7 is more than ○ 7 ○ 8 ○ 6

Circle the two numbers that make 8.

4 5 4	5 4 3
4 3 6 2	5 2 7 1

e	g	a	s	n	k
a	w	a	n	t	n
i	i	u	d	e	n
l	p	i	q	s	f

want

Write the missing letter to spell **been**.

b_en be_n bee_

Name: _____

2 + 2 0	◯ + 0 7	◯ + 3 5	◯ + 7 0	◯ + 8 3
◯ + 1 7	◯ + 1 2	◯ + 3 4	◯ + 5 6	◯ + 3 8

39, ____, 41, ____, ____, 44

Which number should replace the third blank?

Circle all the ways to make 10.

3 + 7 2 + 8 3 + 5
9 + 1 4 + 4 5 + 5
6 + 4 7 + 1 6 + 6

$$\begin{array}{r} 6 \\ +\ 9 \\ \hline \end{array}$$

7, 9, 11, _____, _____, 17, _____

Count by 2s. Which number should replace the second blank?

Write the number that is 2 more.

13 ___

85 ___

33 ___

Q, _____, O, Q, Q, O, Q, Q, O, Q, Q, O

Circle all the ways to make 8.

4 + 4 1 + 5 3 + 5
7 + 3 2 + 6 1 + 7
5 + 5 5 + 4 2 + 8

6, _____, 10, 12, 14, 16, 18

8 + 1 = ___

9 + 1 = ___

Name: _____

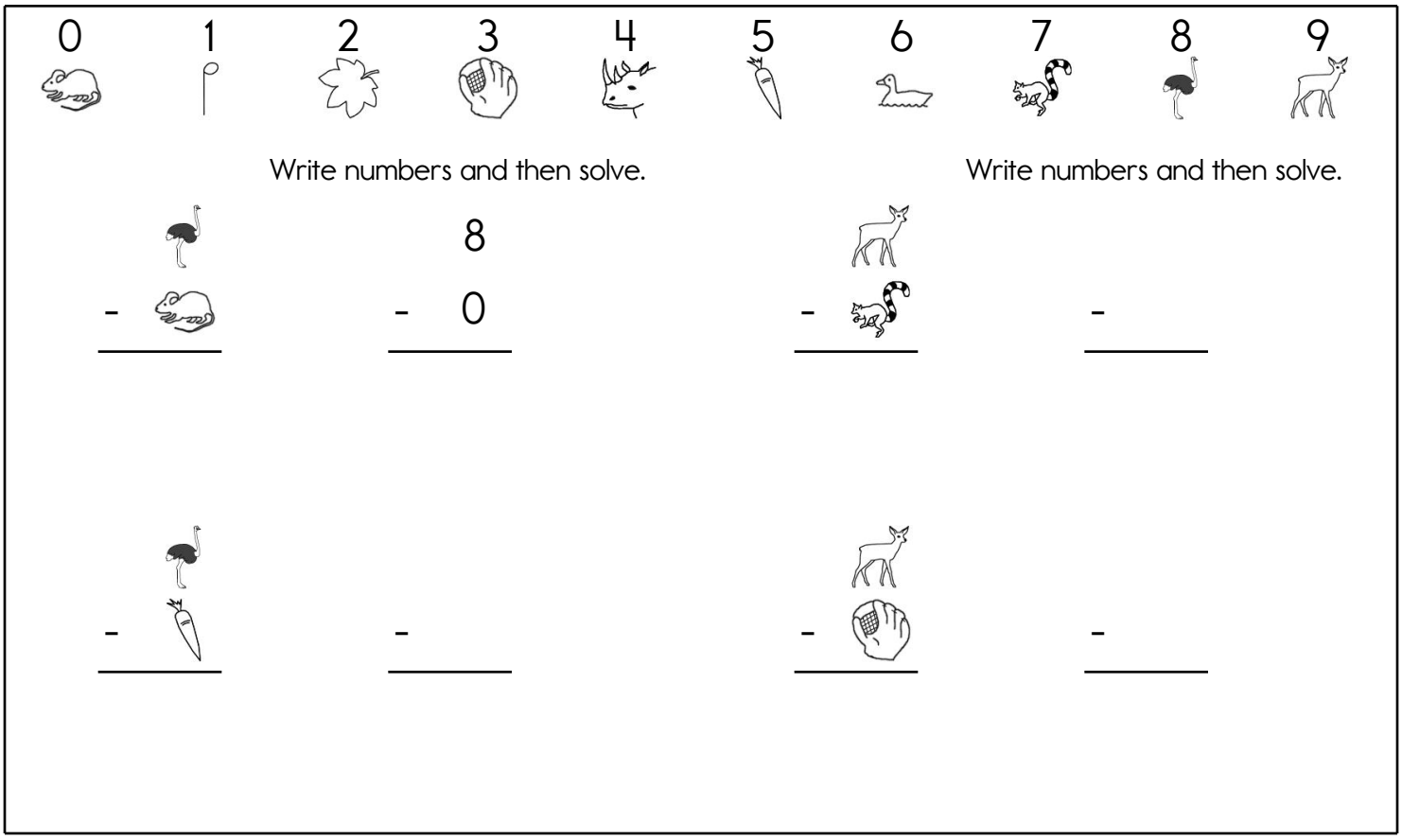

Circle the fifth number.

4, B, 7, A, 8, X, D, Z, F, 1, 2, 3, 2, R, D, 4, Z, 5

What is ten less than 62?

Circle the third letter.

4, D, A, F, 6, 2, R, 1, Z, 8, X, 1, B, 6, F, 2, D, 7

4 tens + 0 ones

1 ten + 0 ones

Circle the odd numbers.

4 21 63

8 55 76

22 547 389

Name: _____

across →

2. 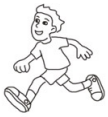 ___a___

4. 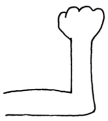 ___rm

down ↓

1. 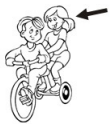 he___

3. 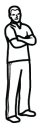 m___ ___

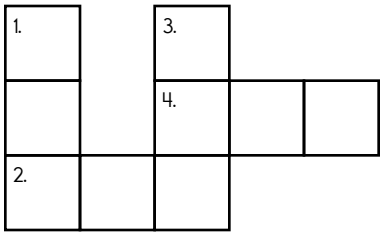

Color in the month your class will celebrate the 100th day of school.

January	February	March	April
May	June	July	August
September	October	November	December

When it is cold, I like to _____ .

Draw it:

9 - 7

8 + 5

FOOT	T	U	O	O	F	M	O	N	I	B	F	O	O	T	J	F	E	F	O	O	R	O
SEND	O	D	S	E	N	D	S	E	N	D	E	D	N	Y	D	A	D	F	Q	U	V	N
DOLL	N	D	U	L	Z	O	J	P	X	E	V	L	R	M	S	D	O	L	L	B	Q	L
WEEK	P	K	K	T	U	E	E	S	W	U	E	K	M	E	W	E	E	K	K	E	K	W
THING	U	W	I	G	G	G	T	H	I	G	N	H	N	T	H	I	N	G	O	R	G	C
KEEP	D	R	I	Y	E	P	U	K	A	E	P	E	K	E	E	P	J	Q	K	P	P	H

Name: _____

Write a word that has the same vowel sound. Draw a picture of your word.

ā	ă
cake	cat
_____	_____
_____	_____

Jenna raked eight piles of leaves. The wind blew away six piles. How many piles does she have left?

____ - ____ = ____

She has _____ piles left.

Circle the word for the picture.

mitten trophy letter

bell pull car

8 is more than

○ 7 ○ 9 ○ 8

8 tens and 3 ones

○ 8 ○ 83 ○ 1

3 is more than

○ 4 ○ 2 ○ 3

Write the missing letter to spell **its**.

i_s it_ _ts

0 1 2 3 4 5 6 7 8

2 + _____ = 3

7 + 1

Name: _____

2	5	8	9	3	4	5	9	4
+ 3	+ 7	+ 6	+ 3	+ 3	+ 8	+ 1	+ 6	+ 7
3	5	1	6	2	5	8	9	2
+ 6	+ 8	+ 9	+ 1	+ 2	+ 2	+ 9	+ 6	+ 9

Write the words into the boxes.

left • mop • wing • very • bad • brown • any • fit • fox

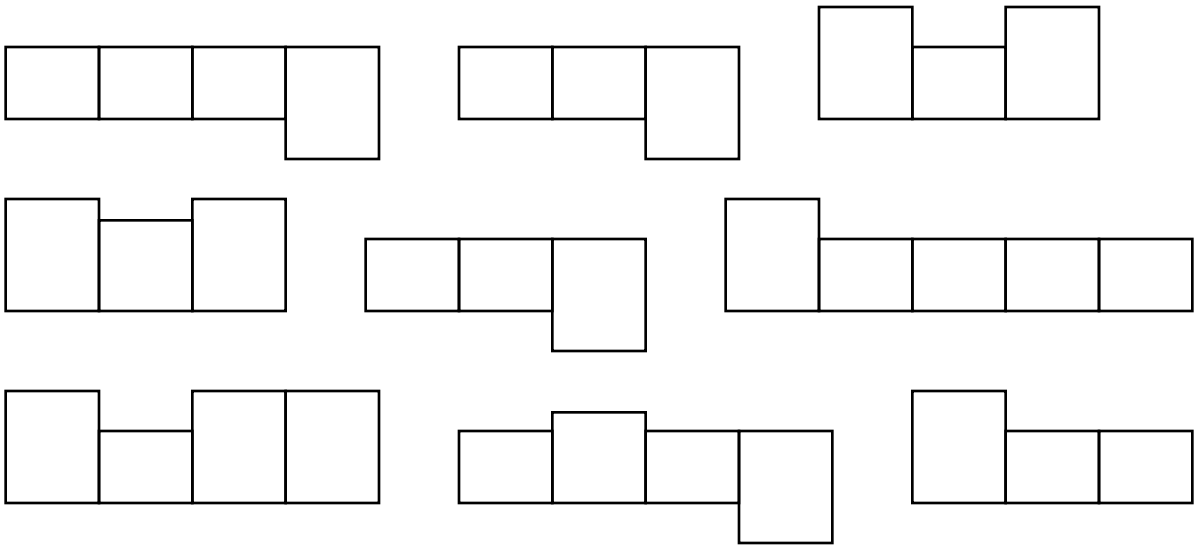

What is the sum of 2 and 0?

○ 2 ○ 2 ○ 7

twelve

○ 1 ○ 7 ○ 12

12 - 5 = _____

○ 19 ○ 7 ○ 11

Name: _____

Complete the pattern.

4 8 12 16 20 24 28 ____

5 10 15 20 25 30 35 ____

3 6 9 12 15 18 21 ____

1 2 3 4 5 6 7 ____

Complete the pattern.

3 2 3 2 3 2 3 2 ____ ____

Subtract 1 or 10.

	48

	47

	29

	28

	45

4 is more than

○ 4 ○ 3 ○ 5

word root **il** can mean **not** **illiterate, illegible**

Subscribe to Get Answer Keys

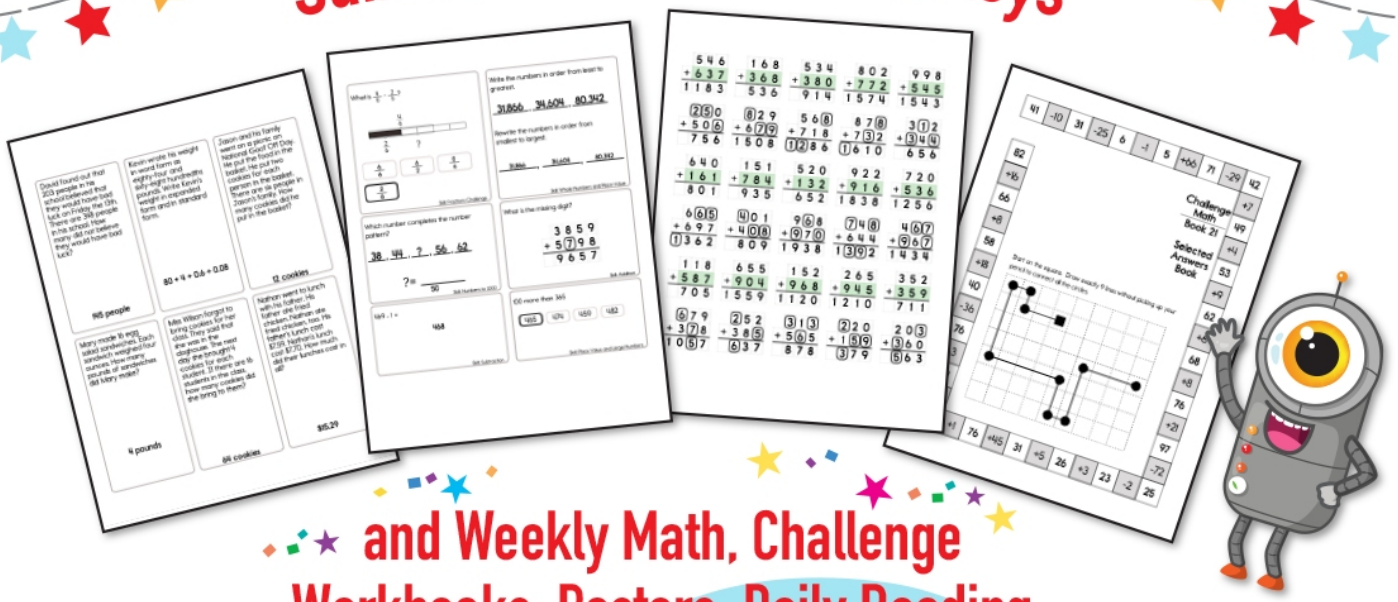

and Weekly Math, Challenge Workbooks, Posters, Daily Reading, and so much more!

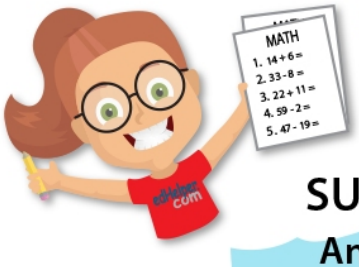

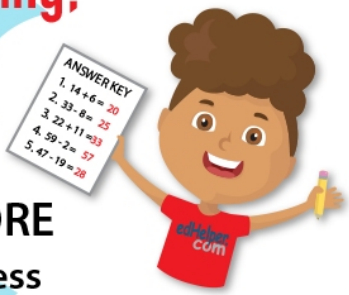

SUBSCRIBE TO RECEIVE EVEN MORE

Answer Keys • Effective Activities • Access to as many printables as you need!

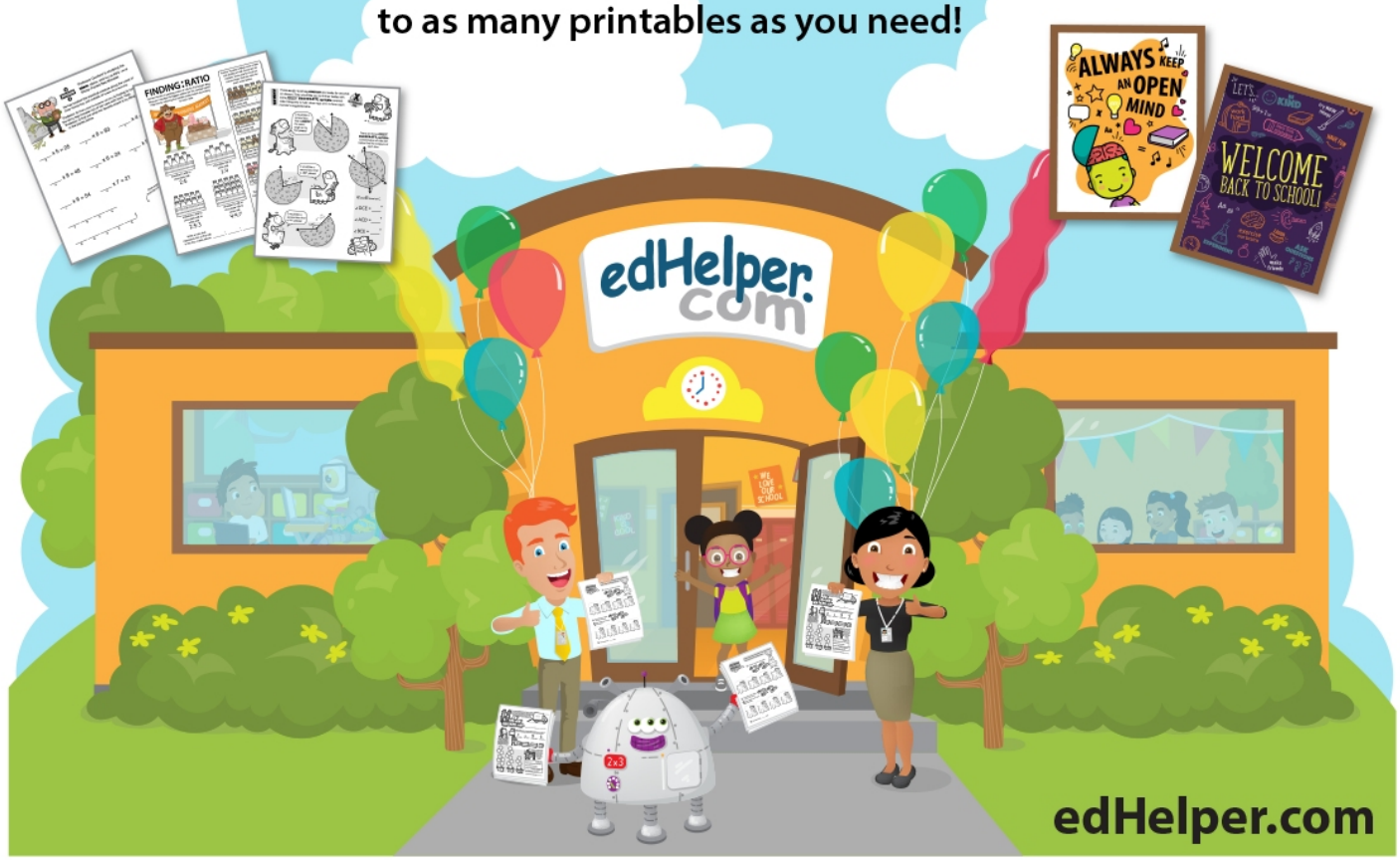

edHelper.com

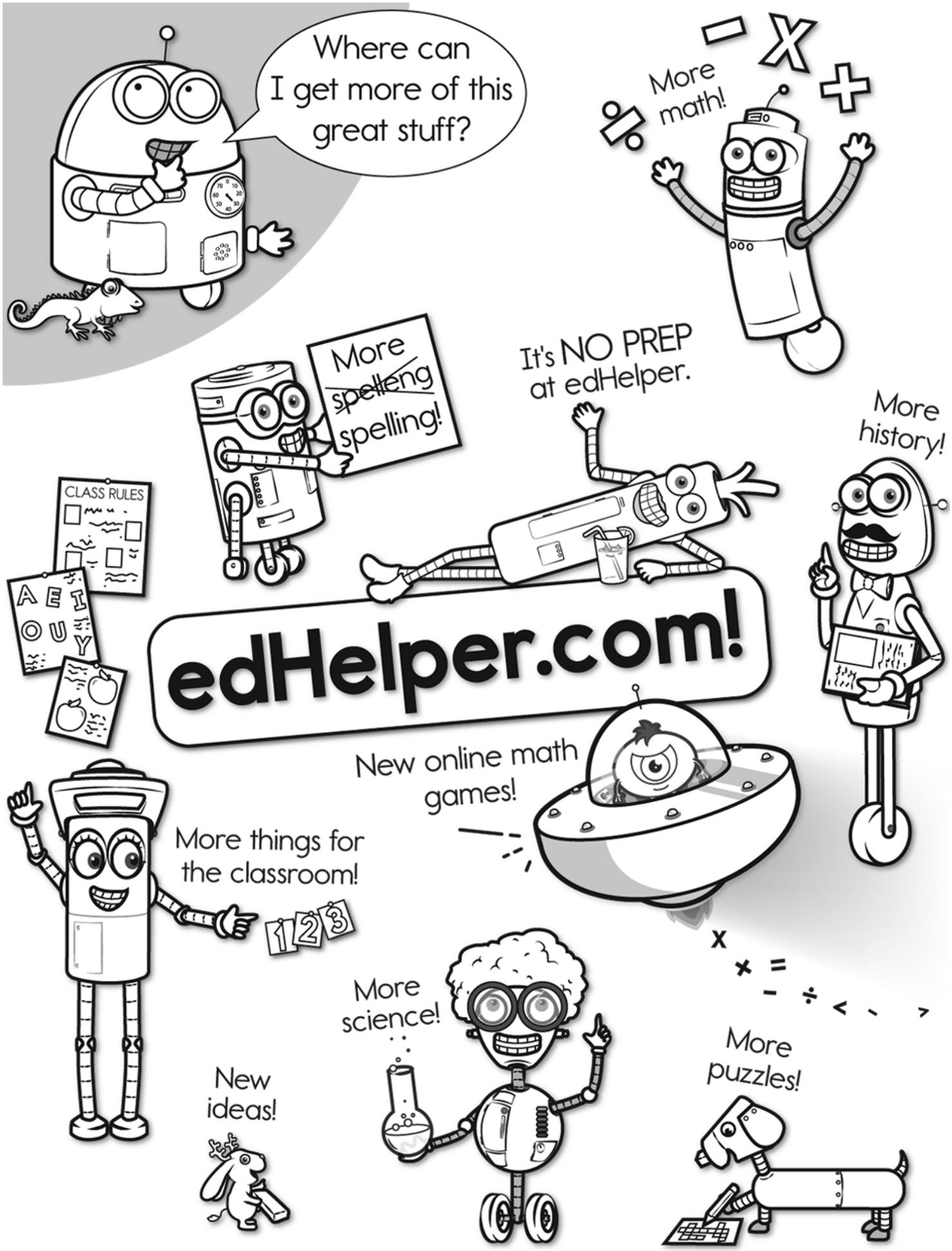
Where can I get more of this great stuff?
More math!
More spelleng spelling!
It's NO PREP at edHelper.
More history!
CLASS RULES
A E I O U Y
edHelper.com!
New online math games!
More things for the classroom!
1 2 3
More science!
More puzzles!
New ideas!

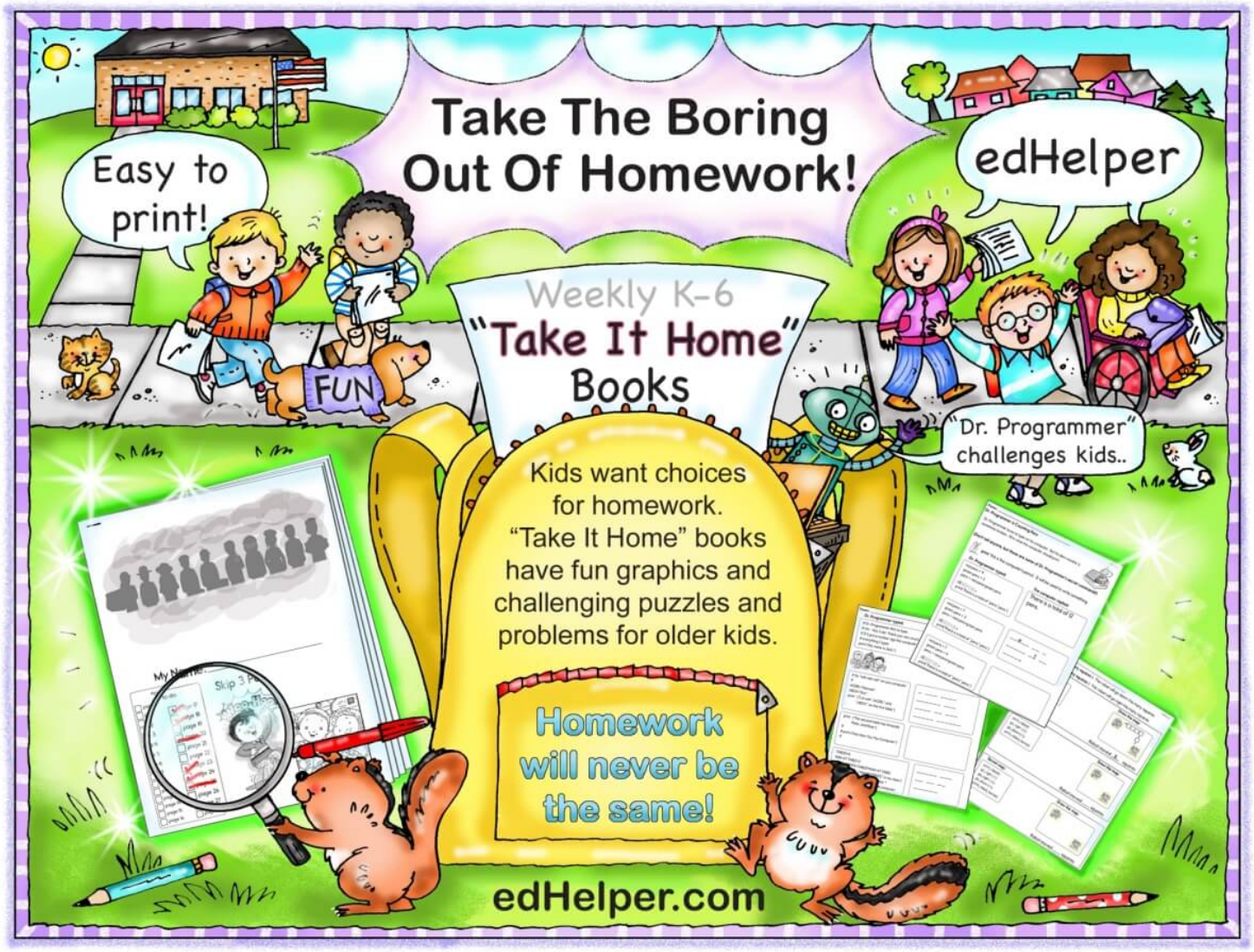
Take The Boring Out Of Homework!
Easy to print!
edHelper
Weekly K-6
"Take It Home" Books
FUN
"Dr. Programmer" challenges kids..
Kids want choices for homework. "Take It Home" books have fun graphics and challenging puzzles and problems for older kids.
Homework will never be the same!
edHelper.com