Name: _____

Puzzle:

		10
	1	5
9	6	+

Work Area:

		10
	1	5
9	6	+

The sum for each column and row is given.

= _____ = _____

How much is this?

12, 14, 16, 18, _____, 22

What is ten less than 82?

26, 27, ____, 29, ____,

____, ____

Which number should replace the first blank?

Circle the third number.

8, 1, B, A, D, 9, Z, F, X, 6, 2, 3, 1, R, D, B, 2, 2

Circle all the ways to make 11.

7 + 4 6 + 4 1 + 10
2 + 9 7 + 6 8 + 3
5 + 5 5 + 6 5 + 7

Circle the odd numbers.

3 25 34

7 41 79

26 912 498

What time is it?

___:___

Write these numbers in order from smallest to largest.

10, 1, 6

Name: _____

Mental Math

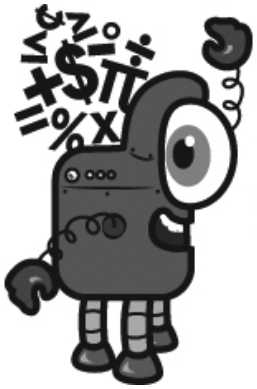

= Do it in your head!

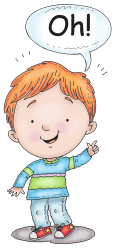

	+1	-1	+2	-2
86				
29				
72				
37				
64				
53				
41				
80				
58				
25				
45				
78				

Name: _____

Only use a pencil to write the numbers on the blank lines. You do not need any scrap paper! Solve it in your head. If you forget a number, then start over. Cool, huh?

Mental Math

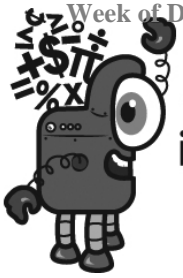

= Do it in your head!

imagine 6 in your head add 2 Write the number. _____ A	imagine 6 in your head add 7 add 9 Write the number. _____ _____ B C	imagine 9 in your head add 6 add 9 Write the number. _____ _____ D E	imagine 7 in your head subtract 5 add 4 Write the number. _____ F

What is the sum?

A + B + C + D + E + F

_____ _____

Wow! Great job! That's the answer, but do you know how to SPELL the number?

_____ _____ _____ _____ **t** _____ **-** _____ _____ **u** _____

2 after 17 _____	8 before 17 _____	5 before 12 _____
7 after 16 _____	6 before 19 _____	4 before 14 _____
9 after 11 _____	2 before 15 _____	9 before 18 _____
4 after 12 _____	7 before 16 _____	3 before 11 _____

Name: _____

Jenna hugged 20 people. Holly hugged 32 people. How many more people did Holly hug than Jenna?	There were 7 clowns in the circus. There were 6 happy clowns. The rest were sad. How many clowns were sad?	Peter hit the ball 15 times. Connor hit the ball 13 times. How many times did they hit the ball in all?

Count by 5s.

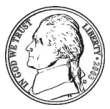

= 5 ¢

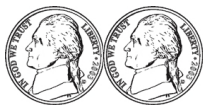

How much?

_____ ¢

two	seven

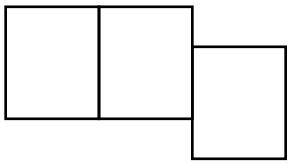

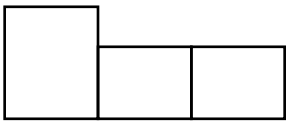

Write the words into the boxes.

two
fly

Write the missing letter to spell **hot**.

ho_ h_t _ot

11 - 3 = _____

○ 14 ○ 9 ○ 4

○ 13 ○ 10 ○ 8

5 + 1 = _____

○ 10 ○ 6 ○ 51

7 is more than

○ 7 ○ 8 ○ 6

CHIN S T H L H G Q C H I N D N J C H I N B Y I

LOOK J T O V Y R H C U X O I L O K O W L O O K

FISH I G R T S H Y S F I S H E H L H P F E S H

Name: _____

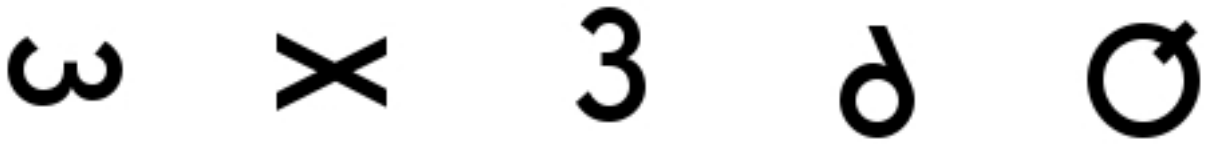

Circle the number(s).

Trace and write.

been been been

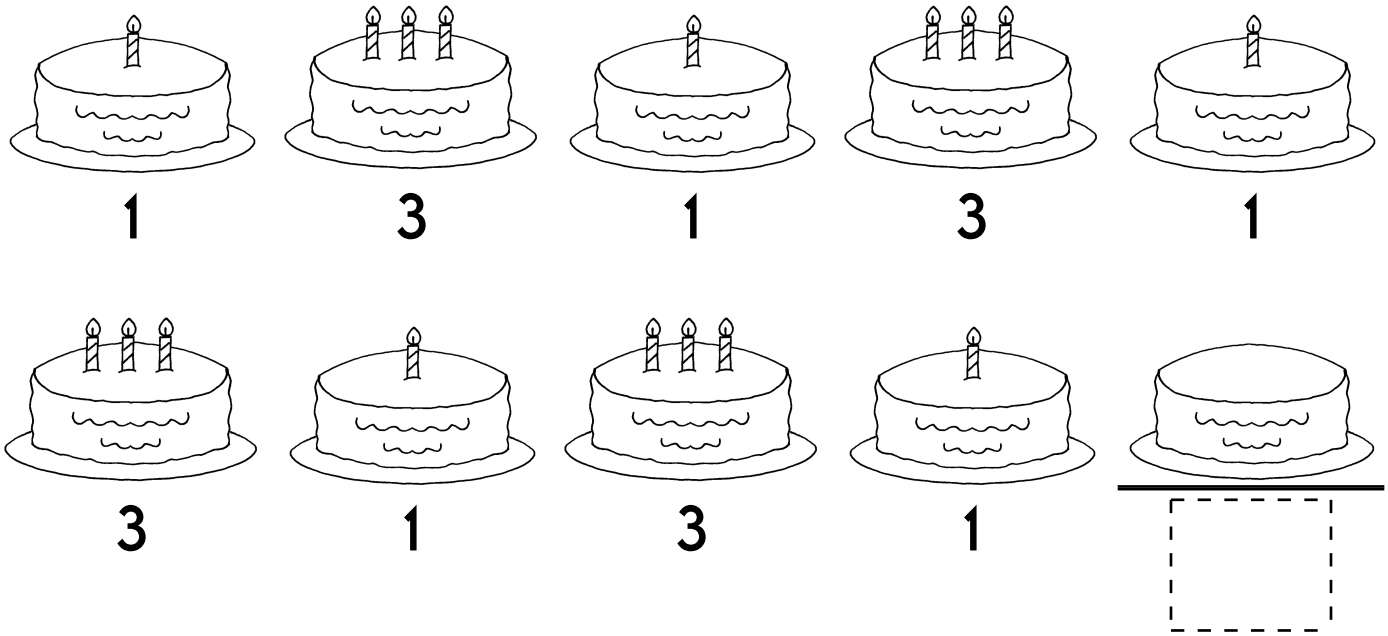

Look at the cake pattern. Draw the missing candles on the cake.

Fill in the missing numbers.

1	2	3	4	5	6	7	8	9	10
11	12		14		16		18	19	20

Name: _____

9 = 0 + 9	◯ = 1 + 0	◯ = 5 + 6	◯ = 9 + 0	◯ = 7 + 4
◯ = 7 + 5	◯ = 9 + 9	◯ = 7 + 4	◯ = 6 + 5	◯ = 0 + 2

19, ____, ____, 22, 23,

____, ____

Which number should replace the first blank?

What is ten more than 62?

Circle all the ways to make 10.

2 + 6	5 + 5	9 + 1
9 + 2	7 + 3	4 + 6
2 + 8	2 + 7	4 + 5

Write the number that is 1 more.

19 ___

97 ___

30 ___

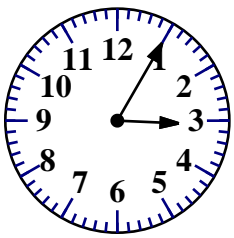

What time is it?

___:___

Write the number that is 2 more.

14 ___

32 ___

91 ___

D, H, L, P, _____, X

Circle the fourth letter.

1, A, 2, 9, D, R, 7, Z, F, 2, 5, X, B, B, D, 2, 5, 4

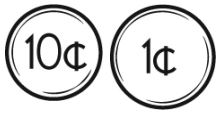

How much is this?

Name: _____

Get a fidget spinner! Spin it.

I needed to spin _____ time(s) to finish.

44 - ____ = 34

$$\begin{array}{r} 4 \\ +\ 5 \\ \hline \end{array}$$

C, G, K, _____, S, W

Pam is reading book 3 of the My Club series. There are 9 books in the series. After she finishes book 3, how many more books will she read to finish the series?

Draw a rectangle that is about 3 cm long on each side. Do not use a ruler. Just guess!

Write these numbers in order from largest to smallest.

7, 9, 14

___, ___, ___

37 + 248 = 285
Using the commutative property of addition, what do you think 248 + 37 is?

$$\begin{array}{r} 8 \\ -\ 4 \\ \hline \end{array}$$

7 + 2 = ___

8 + 2 = ___

37, ____, 39, ____, ____, 42

Which number should replace the first blank?

$$\begin{array}{r} 7 \\ -\ 5 \\ \hline \end{array}$$

Circle all the ways to make 13.

4 + 11	5 + 8	2 + 11
2 + 10	7 + 6	10 + 3
11 + 3	4 + 9	1 + 12

Name: _____

1	2	3	4	5	6	7	8	9	10
11	12	13	14	15	16	17	18	19	20

11 + 2 = _____

11 + 2 = _____

Draw ○

1	2	3	4	5	6	7	8	9	10
11	12	13	14	15	16	17	18	19	20

5 + 7 = _____

5 + 7 = _____

Draw □ and ○

1	2	3	4	5	6	7	8	9	10
11	12	13	14	15	16	17	18	19	20

2 + 9 = _____

2 + 9 = _____

Draw □ and ○

1	2	3	4	5	6	7	8	9	10
11	12	13	14	15	16	17	18	19	20

1 + 15 = _____

1 + 15 = _____

Draw □ and ○

1	2	3	4	5	6	7	8	9	10
11	12	13	14	15	16	17	18	19	20

13 + 3 = _____

13 + 3 = _____

Draw □ and ○

1	2	3	4	5	6	7	8	9	10
11	12	13	14	15	16	17	18	19	20

16 + 1 = _____

16 + 1 = _____

Name: _____

1	2	3	4	5	6	7	8	9	10
11	12	13	14	15	16	17	18	19	20

8 + 6 = _____

8 + 6 = _____

Draw ○

1	2	3	4	5	6	7	8	9	10
11	12	13	14	15	16	17	18	19	20

7 + ○ = 12

7 + ___ = 12

Draw □ and ○

1	2	3	4	5	6	7	8	9	10
11	12	13	14	15	16	17	18	19	20

9 + ○ = 18

9 + ___ = 18

Draw □ and ○

1	2	3	4	5	6	7	8	9	10
11	12	13	14	15	16	17	18	19	20

3 + ○ = 16

3 + ___ = 16

Draw □ and ○

1	2	3	4	5	6	7	8	9	10
11	12	13	14	15	16	17	18	19	20

14 + ○ = 20

14 + ___ = 20

Draw □ and ○

1	2	3	4	5	6	7	8	9	10
11	12	13	14	15	16	17	18	19	20

4 + ○ = 7

4 + ___ = 7

Name: _____

five

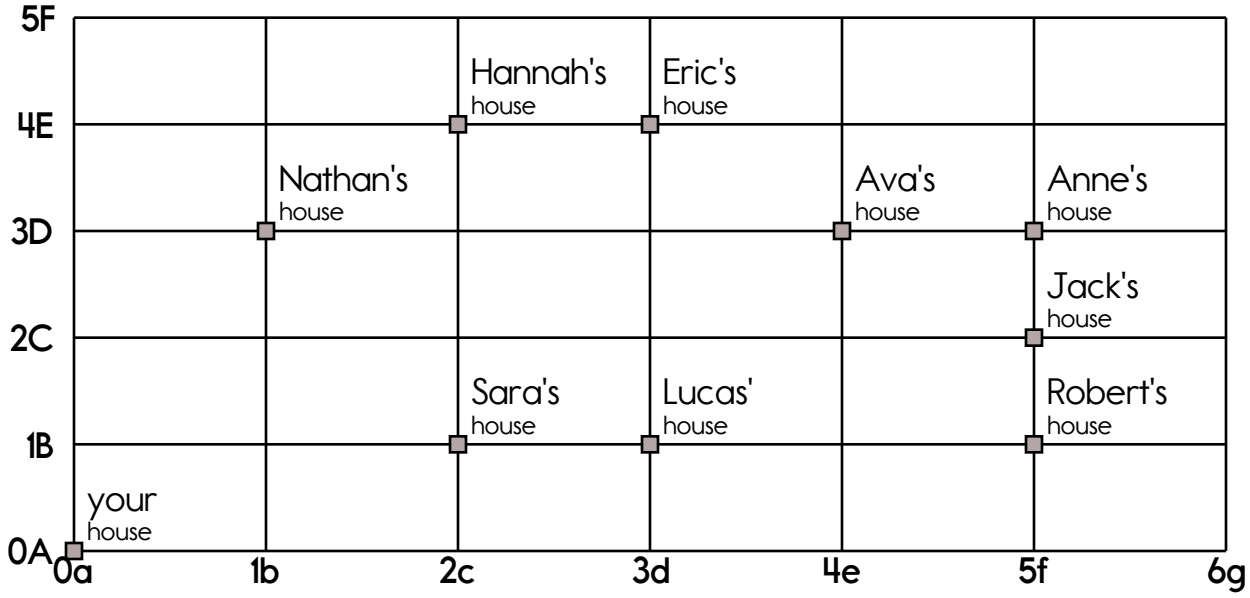

How will you get from your house to Nathan's house?

Go up _____ . Go right _____ .

Start at 0a, 2C. Go right 5. Go down 1. You knock at the door. Who answers?

_____

Start at your house. Go right 5. Go up 2. You knock at the door. Who answers?

_____

twelve

○ 12 ○ 6 ○ 8

five

○ 8 ○ 5 ○ 3

7 - 7 = _____

○ 0 ○ 14 ○ 11

three

Write the correct symbol.

>	<	=
greater than	less than	equal to

85 ◯ 86	23 ◯ 28	17 ◯ 10
27 ◯ 72	94 ◯ 49	53 ◯ 5

t	t	e	l	c
o	h	h	e	e
h	e	r	m	w
j	h	e	l	p

Word Bank

her help

Name: _____

across →

2. 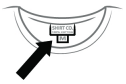 ___a___

3. 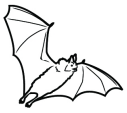 ___at

down ↓

1. 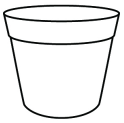 po___

3. 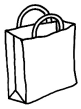 ___a___

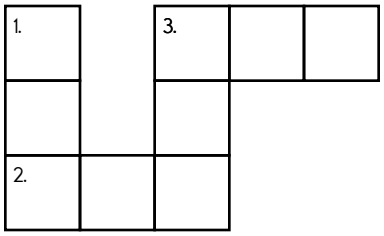

Write the words into the boxes.

snug • low • ant • hot • dine • mad • chin • far • swing

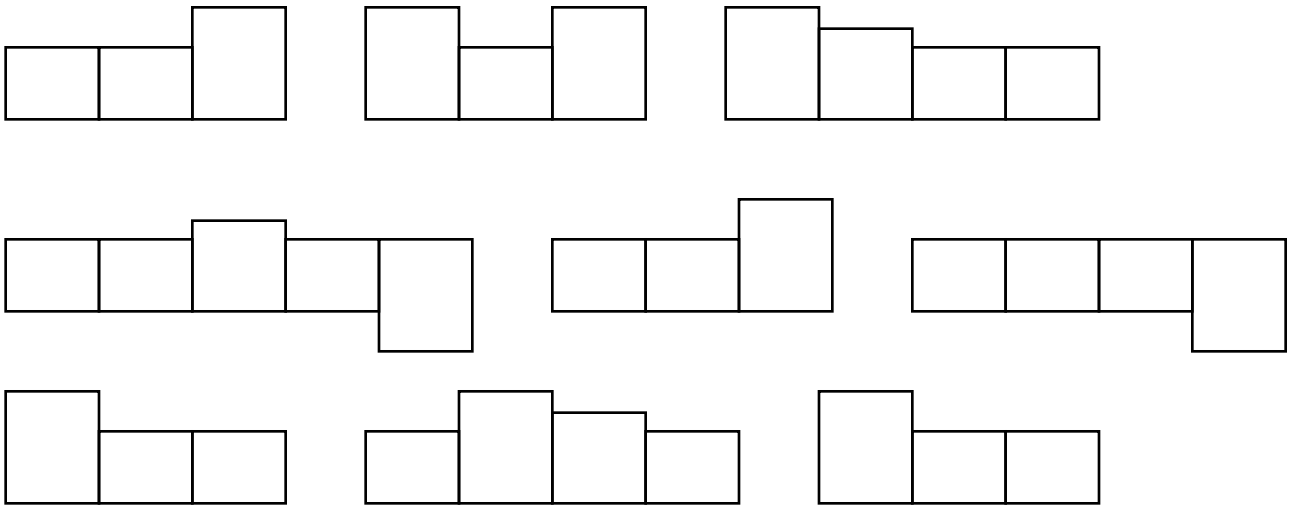

Which shows a way to take apart 9?

○ 9 - 4 = 5

○ 9 + 9 = 18

○ 11 - 11 = 0

Which has the same sum as 8 + 9?

○ 8 + 8 - 1 ○ 8 + 8 + 1

○ 8 + 8 + 2

8 is more than

○ 8 ○ 9 ○ 7

Write the missing sign.

8 ___ 4 = 12

o	o	o	a	o
e	o	n	e	t
z	d	d	b	n
u	i	g	e	g

one

Circle the two numbers that make 8.

5 2 3

7 1 3

7 3 6 2

4 7 4 2

4 + 6

Name: _____

8	4	6	1	7	7	1	1	6
+ 2	+ 8	+ 4	+ 9	+ 3	+ 7	+ 1	+ 8	+ 3
1	9	1	7	7	3	8	4	9
+ 6	+ 3	+ 2	+ 2	+ 4	+ 5	+ 2	+ 1	+ 9

e	f	p	a	m	k	t	n	o	q	t	i
g	p	a	v	a	t	a	h	n	i	h	o
g	o	f	k	n	f	f	n	p	f	o	t
n	n	a	f	y	n	o	i	o	t	e	g
m	a	w	f	e	f	u	g	b	m	g	j
f	f	n	g	q	a	a	e	f	b	r	n

Look for these words BACKWARDS in the word search:

fan fog map
get

Subtract.

6 - 4 = ☐

3 - 2 = ☐

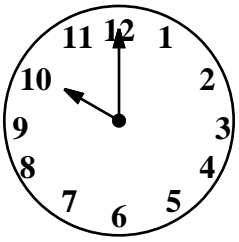

____ : 00

Circle the word for the picture.

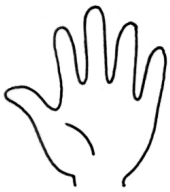

flower kite hand

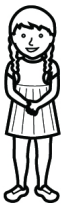

girl cone balls

Amy had four gifts. She got three more gifts. How many gifts did she get in all?

She got _____ gifts.

word root **rupt** can mean **burst or to break** **corrupt, corruption, rupture**

Name: _____

Complete the pattern.

2	4	6	8	10	12	14	____
5	10	15	20	25	30	35	____
1	2	3	4	5	6	7	____
3	6	9	12	15	18	21	____

Write a word that has the same vowel sound. Draw a picture of your word.

ĭ 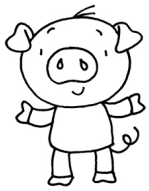 pig	ī 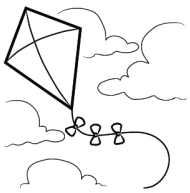 kite
_____	_____

Subscribe to Get Answer Keys

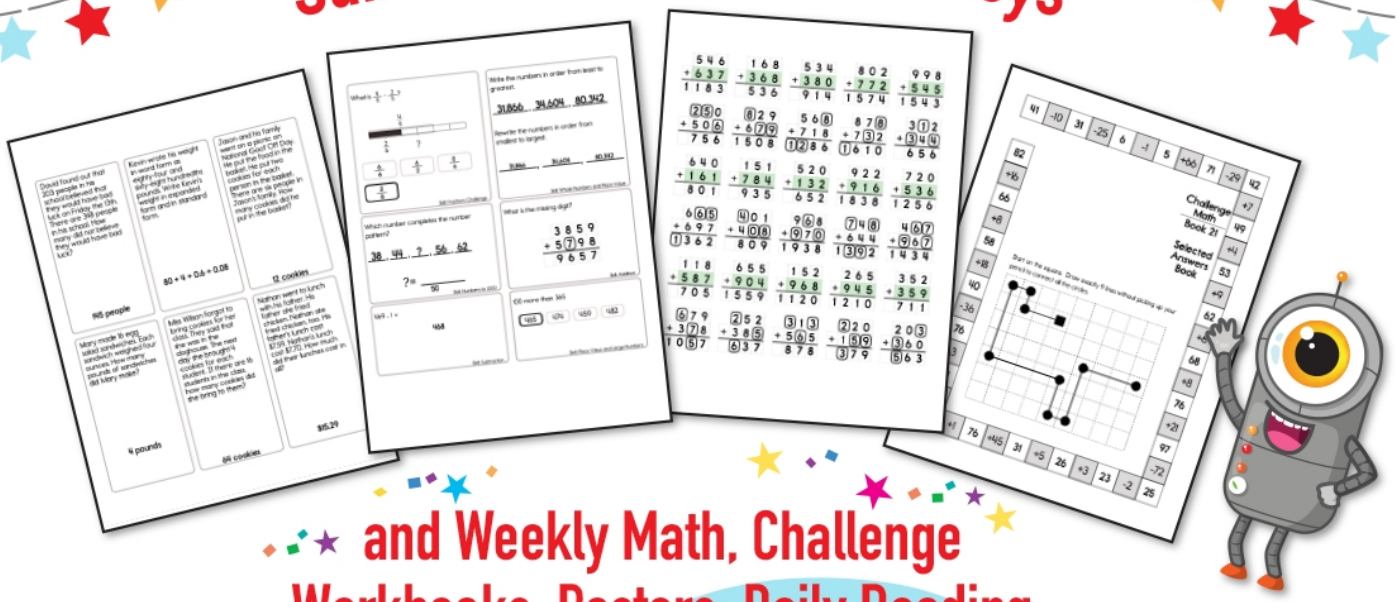

and Weekly Math, Challenge Workbooks, Posters, Daily Reading, and so much more!

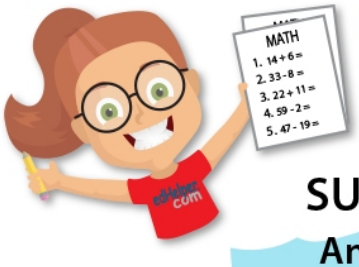

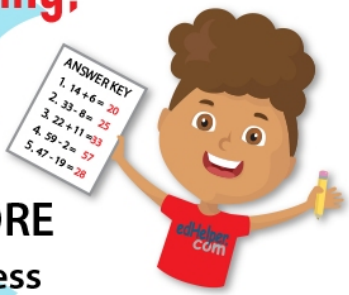

SUBSCRIBE TO RECEIVE EVEN MORE

Answer Keys • Effective Activities • Access to as many printables as you need!

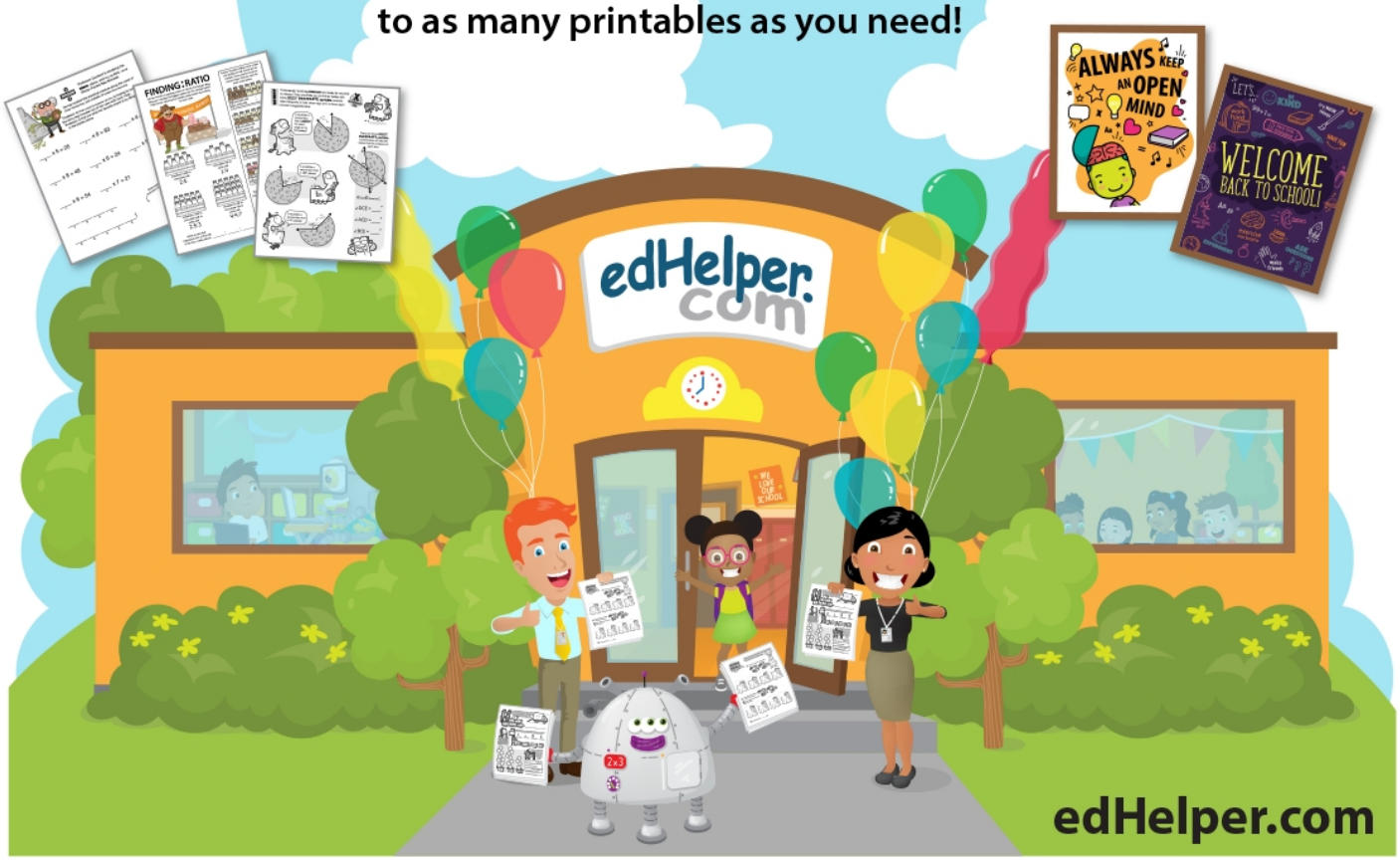

edHelper.com

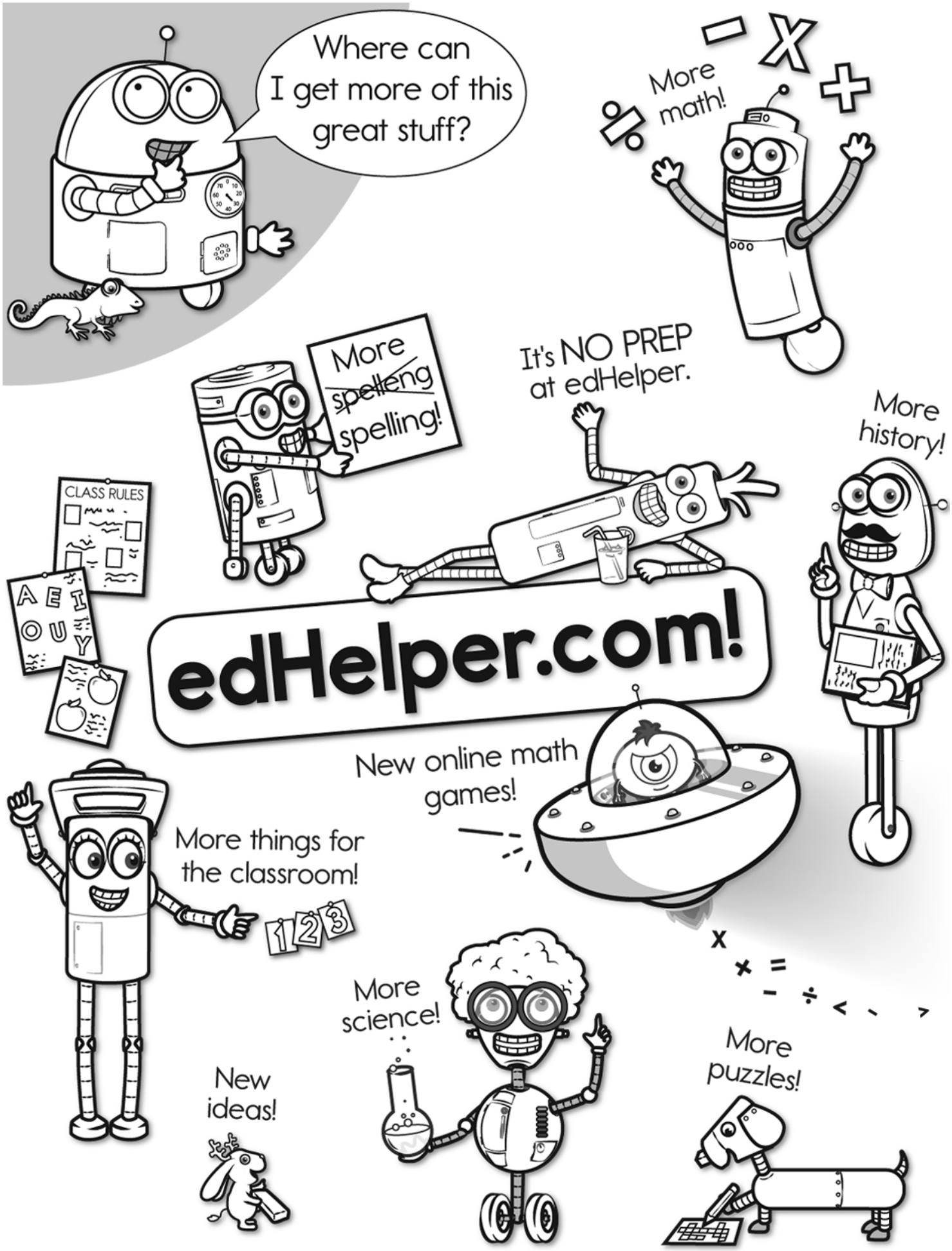
Where can I get more of this great stuff?
More math!
More spelleng spelling!
It's NO PREP at edHelper.
More history!
CLASS RULES
A E I O U Y
edHelper.com!
New online math games!
More things for the classroom!
1 2 3
More science!
More puzzles!
New ideas!

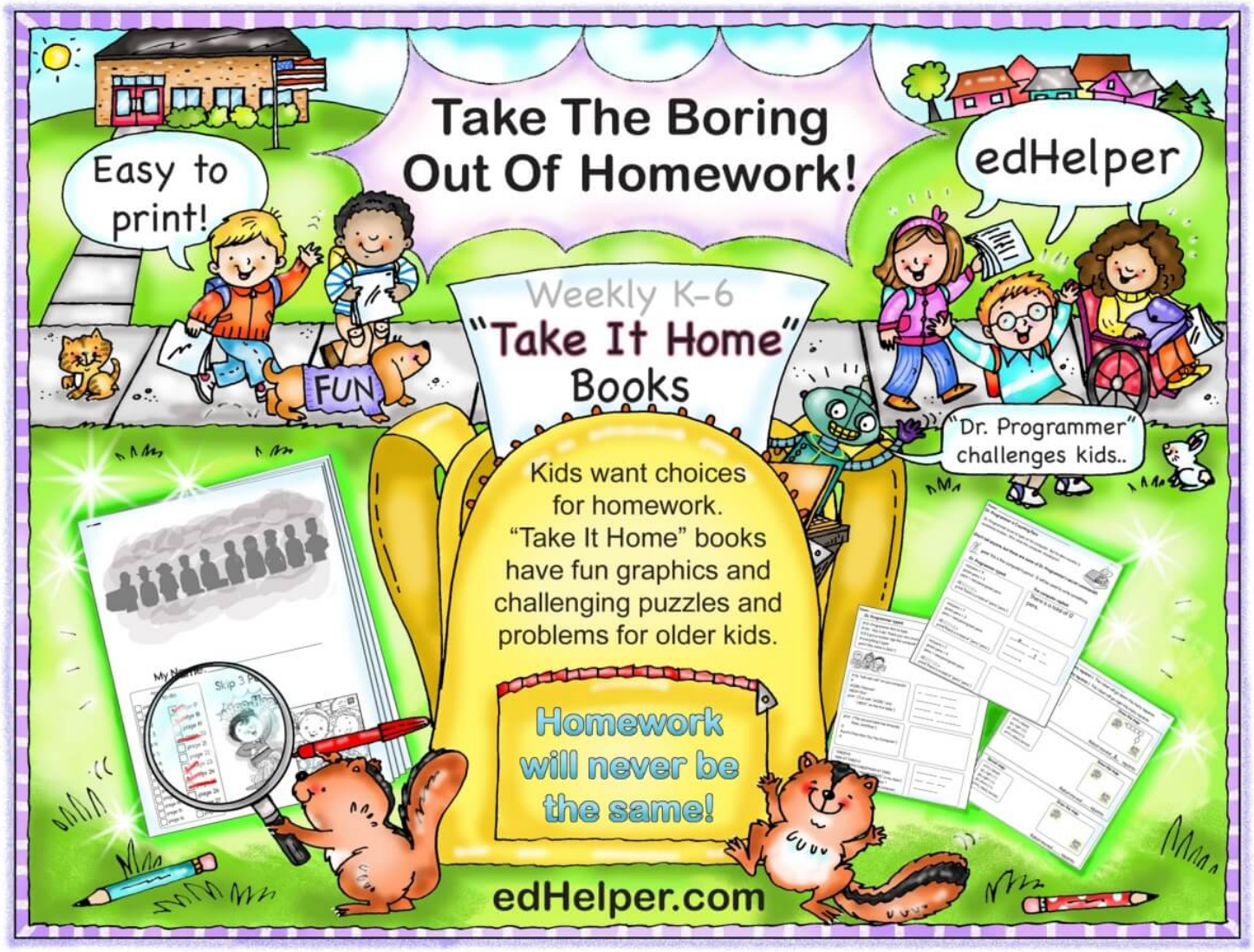
Take The Boring Out Of Homework!
Easy to print!
edHelper
Weekly K-6
"Take It Home" Books
FUN
"Dr. Programmer" challenges kids..
Kids want choices for homework. "Take It Home" books have fun graphics and challenging puzzles and problems for older kids.
Homework will never be the same!
edHelper.com