Name: _____

Draw the missing emojis. Explain the rule.

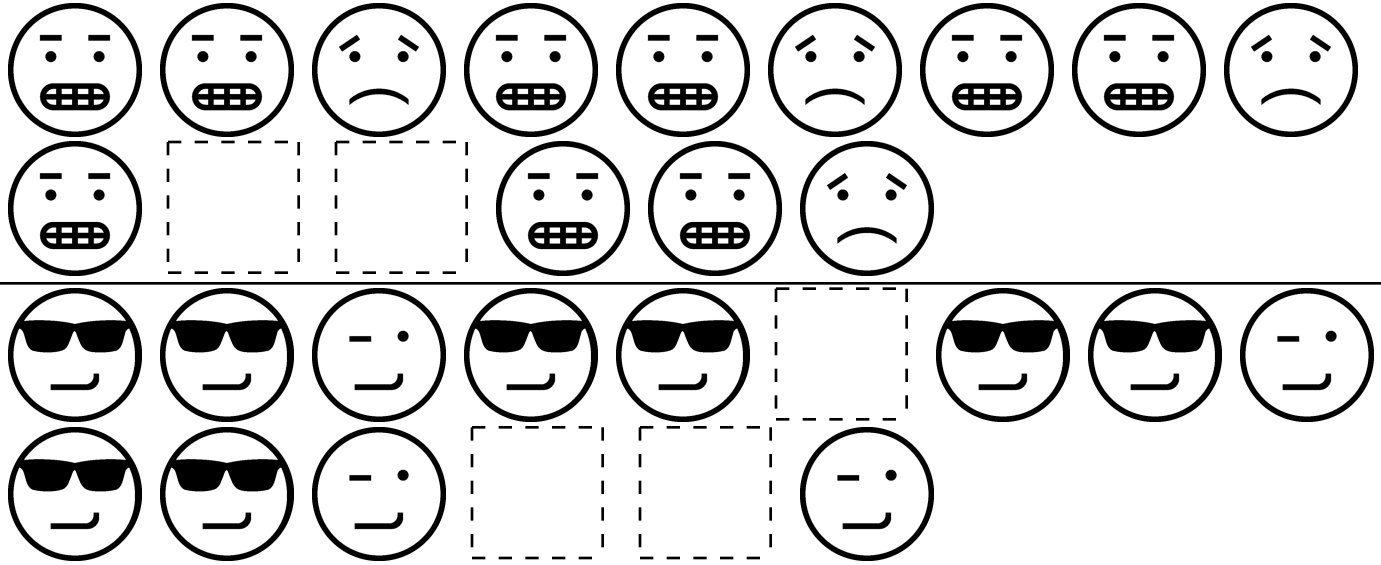

Draw the missing emojis. Explain the rule.

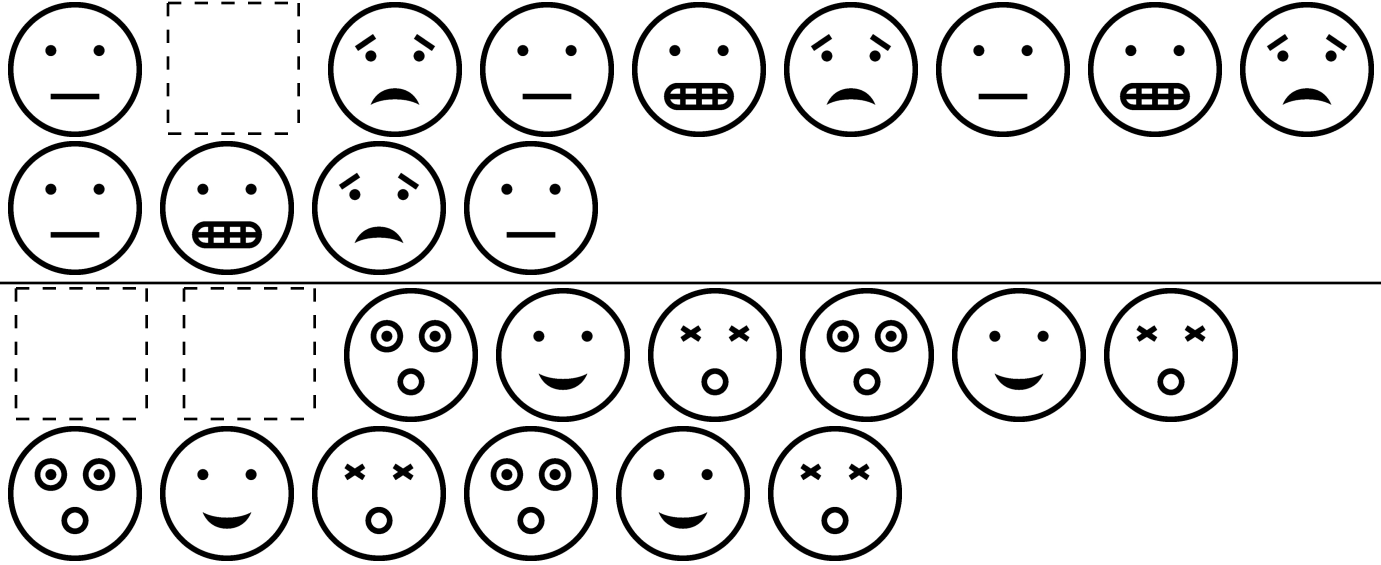

Name: _____

Add 1 or 10.

42	35	13	22	36

23	43	15	44	12

31	29	28	49

32	11	37	24	47

Name: _____

Fill in the numbers.

32	33	34	35	36	37
		44		46	47
			55	56	57

42			
	53		
		64	65

53	54	55		
		65		
	74			

	66	67
85		
95		

23				27
53	54			

26	27		
		58	
			69

Name: _____

Kayla picked some flowers for her mother. She picked 7 yellow flowers. She picked 4 red flowers. She picked 6 blue flowers. She picked 7 pink flowers. How many flowers did she pick in all?

Wendy picked 12 apples. Amy picked 5 apples. How many apples did they pick in all?

Mary has more than 7 apples. She has fewer than 9 apples. How many apples does she have?

Gavin saw 1 movie about Superman. Hunter saw 2 movies more than Gavin. How many movies did Hunter see?

Complete the patterns.

1 5 1 5 1 5 1 5 ____ ____ ____ ____

g J g J g J g J ____ ____ ____ ____

6 3 7 6 3 7 6 3 ____ ____ ____ ____

Name: _____

Complete the pattern.

3 6 9 12 15 18 21 ___

5 10 15 20 25 30 35 ___

2 4 6 8 10 12 14 ___

1 2 3 4 5 6 7 ___

Complete the pattern.

4 8 12 16 20 24 ___ ___

6 8 10 12 14 16 ___ ___

2 3 4 5 6 7 ___ ___

Name: _____

Complete the pattern.

20 24 28 32 36 ___ ___ ___

12 15 18 21 24 ___ ___ ___

15 20 25 30 35 ___ ___ ___

8 10 12 14 16 ___ ___ ___

Complete the pattern.

2 3 4 5 6 ___ ___ ___

20 24 28 32 36 ___ ___ ___

9 12 15 18 21 ___ ___ ___

Name: _____

Gina's father had 30 roses. He put 15 roses in a vase. He put ferns in the vase, too. He sold the vase of roses to Mr. Jones. How many roses does he have left?	Jack walked 3 blocks to the store. He bought some socks. He walked 4 blocks to his grandmother's house. He walked 3 blocks home. How far did he walk in all?	Anna picked 8 pink flowers. Then she picked 13 blue flowers. How many flowers did she pick in all?

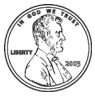

= 1 ¢

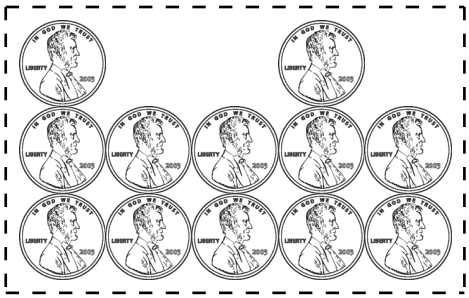

How much?

_____ ¢

nine

5 + 8

Make 6.

3 + 3

_____ + 1

4 + _____

_____ + 2

5 + _____

9 + 4

8 tens and 6 ones

○ 86 ○ 68 ○ 806

Write the missing sign.

7 ___ 2 = 9

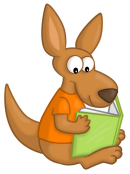

LOOK	Z	O	O	K	L	O	O	K	L	O	K	E	H	L	C	O	P	L	X	K	U
GOING	J	G	L	I	D	I	G	O	I	N	G	E	S	O	C	G	O	I	N	T	Q
FOG	O	B	O	G	R	F	O	G	H	W	O	F	O	G	G	F	Z	K	V	O	S
EIGHT	E	E	I	G	H	T	G	E	G	Z	I	E	H	T	Q	I	R	T	N	E	H
MUST	F	J	M	U	S	T	S	M	M	S	U	T	L	A	U	Z	U	X	M	O	S

word root **cred** can mean **believe** **credit, creed**

Name: _____

How many?

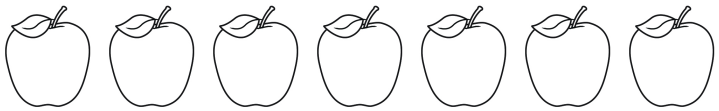

_____

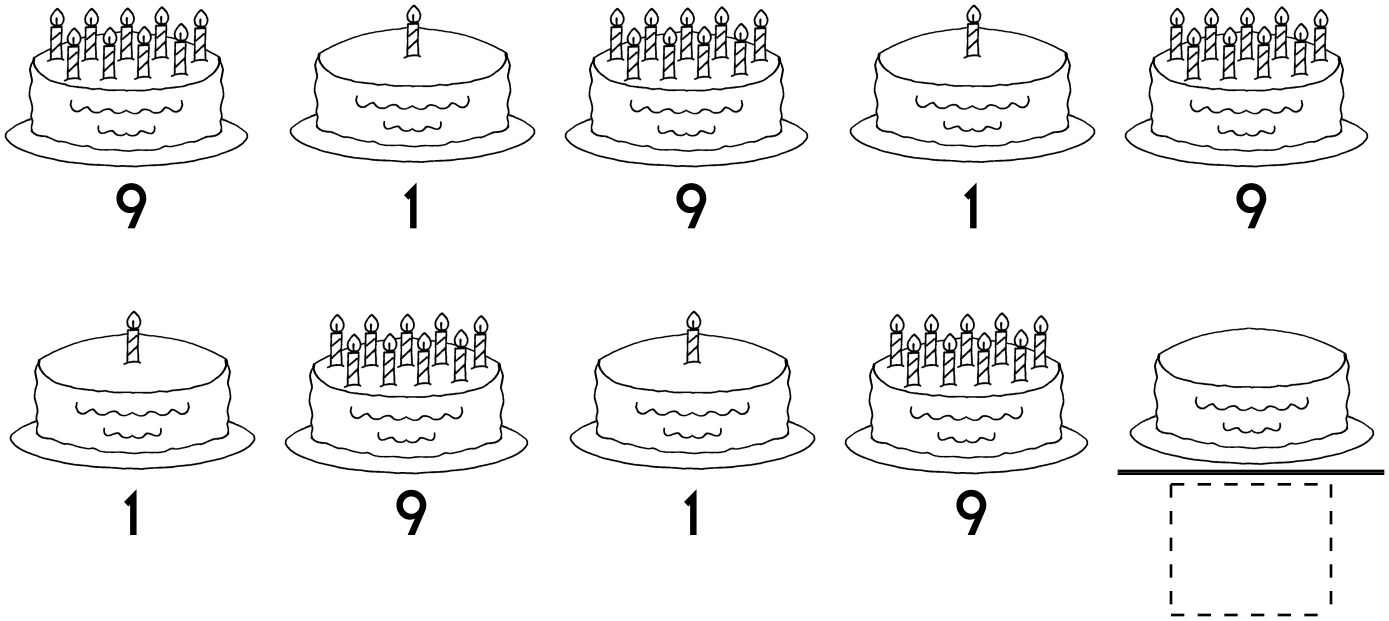

Look at the cake pattern. Draw the missing candles on the cake.

Color in the three months that follow June.

January	February	March	April
May	June	July	August
September	October	November	December

Write the missing number.

1, 2, ____, 4, 5, 6, 7

Trace and write.

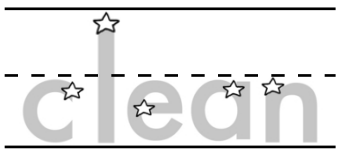

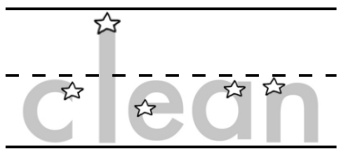

Name: _____

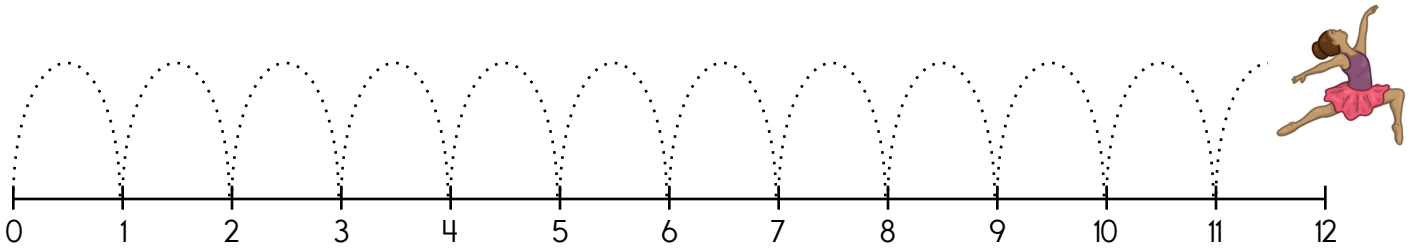

Look at the pattern. The dancer will next go to number _____.

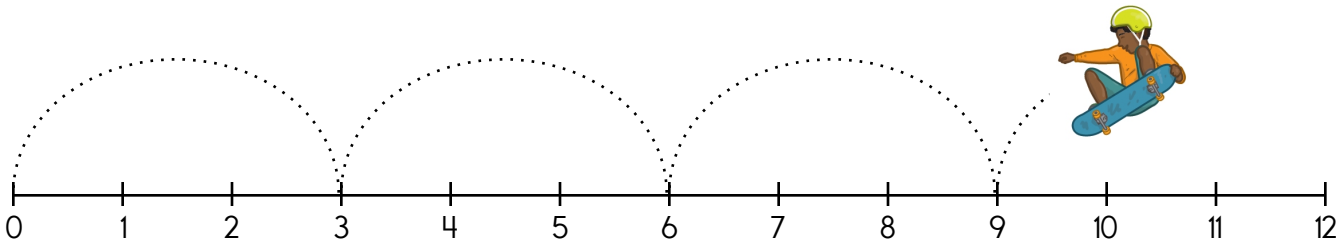

Look at the pattern. The skateboarder will next go to number _____.

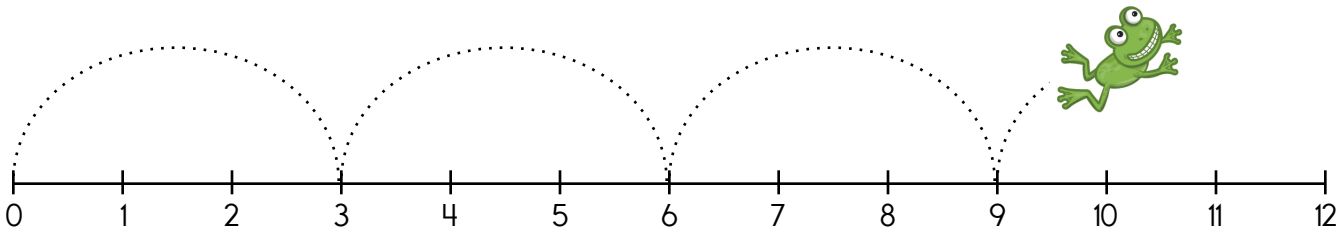

Look at the pattern. The frog will next go to number _____.

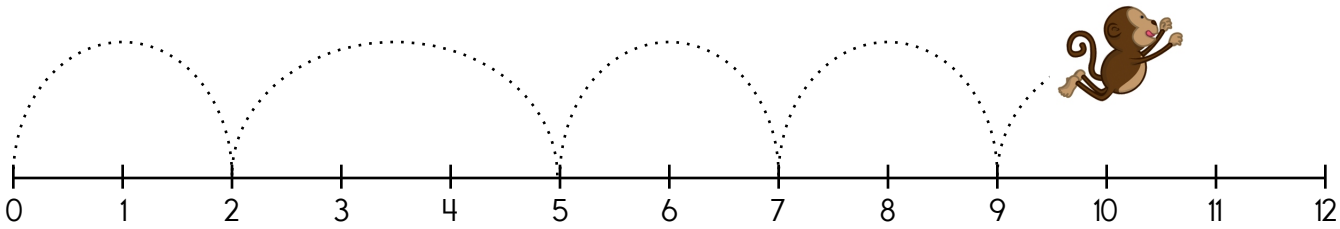

Look at the pattern. The monkey will next go to number _____.

There are 6 yellow shirts and 9 red shirts. How many shirts are there?

○ 3 ○ 15 ○ 1

five

8 - 5

seven

3 + 4

7 + 4

Name: _____

Draw a line from A to B with the given length. You can go horizontal or vertical.
Do not cross lines. You can go to a dot only once.

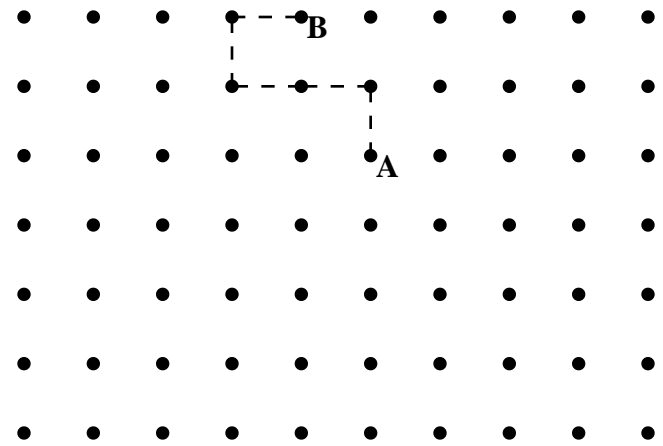

Length = 5

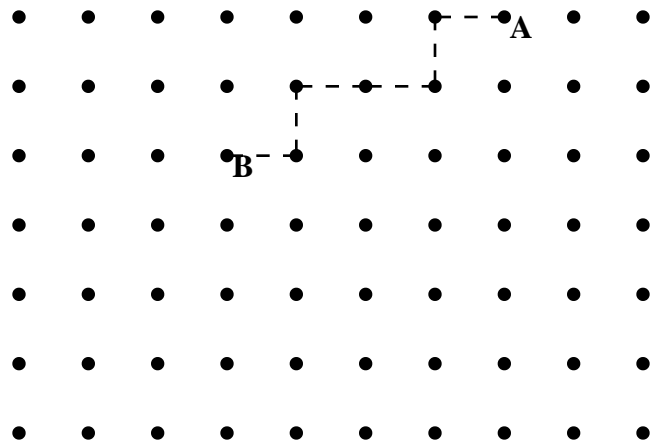

Length = 6

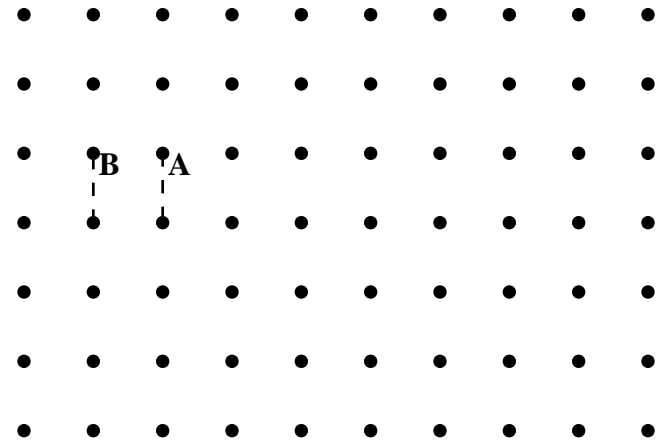

Length = 3

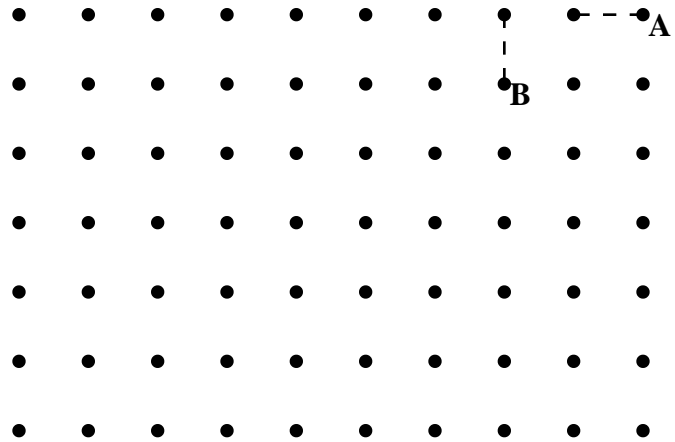

Length = 3

Name: _____

Write < or > in each circle.

71 ◯ 72	92 ◯ 98	91 ◯ 66
99 ◯ 27	90 ◯ 78	12 ◯ 83
34 ◯ 38	17 ◯ 14	18 ◯ 19

Write how much to add.

2 (+ 2) 4 (+ 2) 6
Start with 2.
Add 2. Repeat.

4 ◯ 5 ◯ 6
Start with _____.
Add _____. Repeat.

3 ◯ 6 ◯ 9
Start with _____.
Add _____. Repeat.

1 ◯ 4 ◯ 7
Start with _____.
Add _____. Repeat.

5 ◯ 7 ◯ 9
Start with _____.
Add _____. Repeat.

3 ◯ 4 ◯ 5
Start with _____.
Add _____. Repeat.

4 ◯ 7 ◯ 10
Start with _____.
Add _____. Repeat.

5 ◯ 7 ◯ 9
Start with _____.
Add _____. Repeat.

1 ◯ 2 ◯ 3
Start with _____.
Add _____. Repeat.

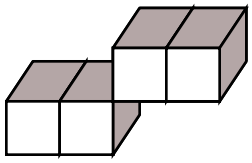

How many blocks?

_____

r	j	w	y	z
n	r	m	s	m
e	v	u	r	u
r	a	h	e	r

her

zero

11 - 8

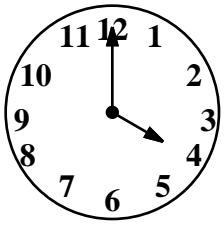

____ : 00

eight
◯ 7 ◯ 3 ◯ 8

2 - 1 = _____
◯ 1 ◯ 8 ◯ 12

4 tens and 7 ones
◯ 74 ◯ 806 ◯ 47

Name: _____

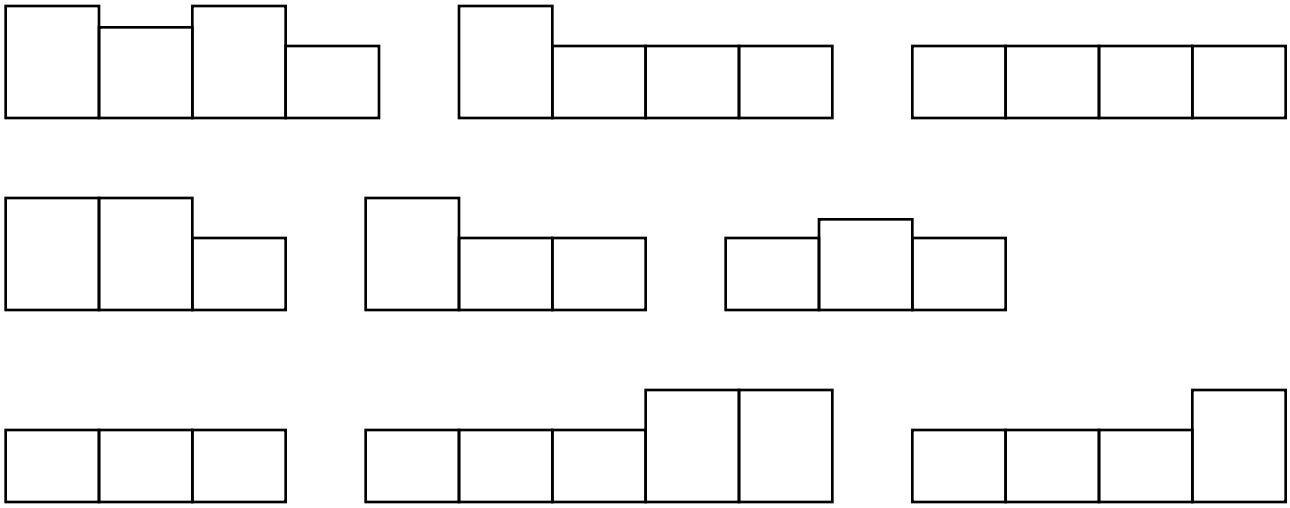

Write the words into the boxes.

here • case • could • was • mix • box • much • bike • the

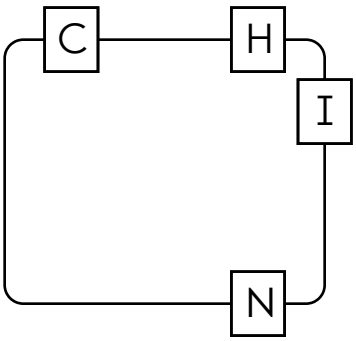

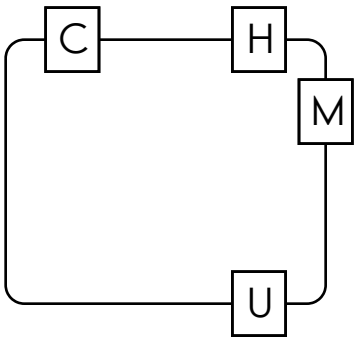

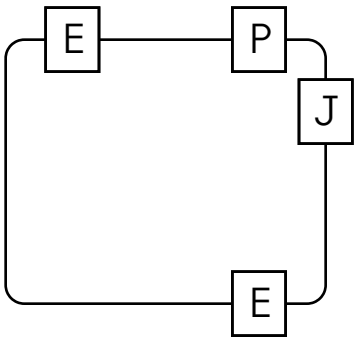

Write the hidden word. Start at one letter and then move either left or right. Continue in same direction.

_____ _____ _____

14 - 6 = _____	8 is more than	nine
○ 8 ○ 6 ○ 11	○ 8 ○ 9 ○ 7	○ 9 ○ 1 ○ 8

MOON M O O N O O O M O N N H M G O M S J U N M O

EAT E A E E B E E T T Y E A T T T L H W N T E T

THIS T T H I S C B H L P T H I T H S I H S N G T

ASK S E S K G A A S K X S A A U A D B Z C I N L

GONE E N I X S G G O E N G N H R O V K G O N E M

Name: _____

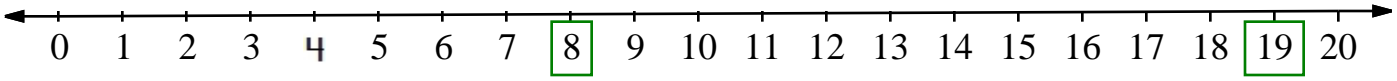

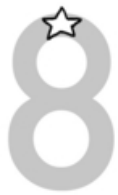

8

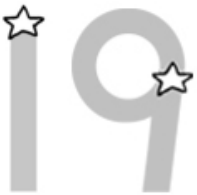

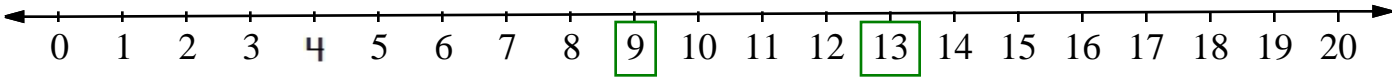

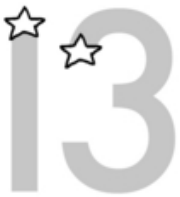

is **more** / **less** than **19**

13

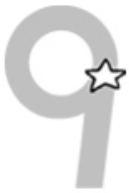

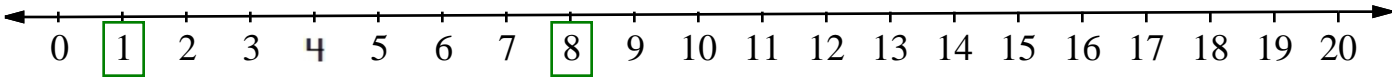

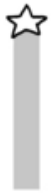

is **more** / **less** than **9**

1

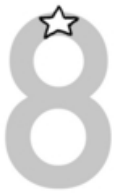

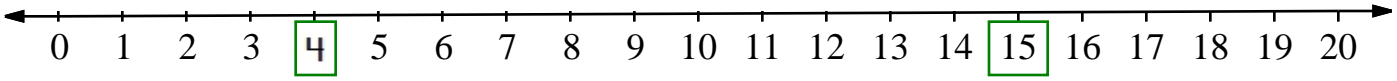

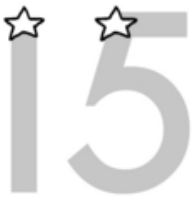

is **more** / **less** than **8**

15

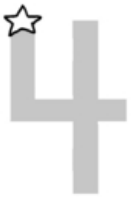

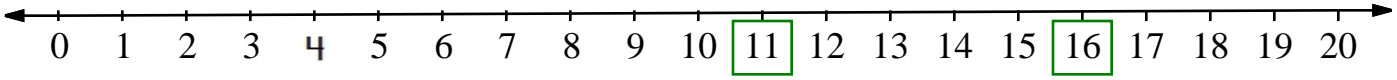

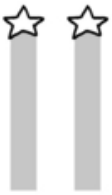

is **more** / **less** than **4**

11

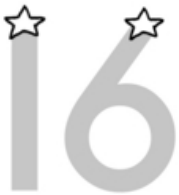

is **more** / **less** than **16**

Name: _____

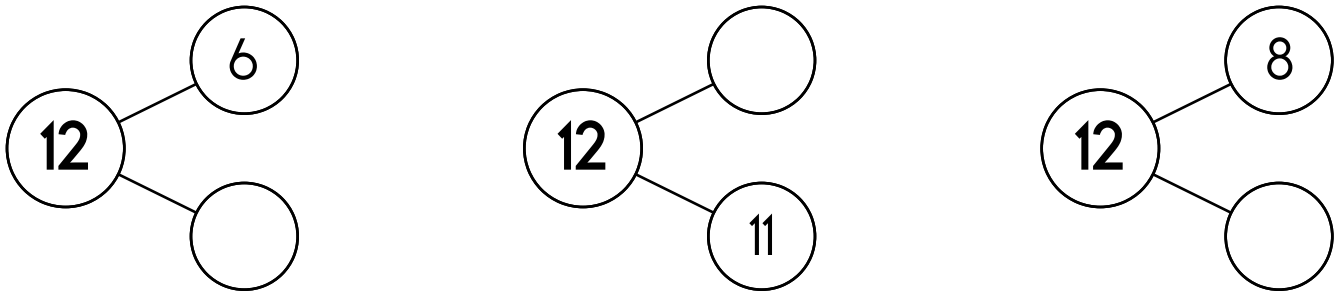

What numbers make 12?

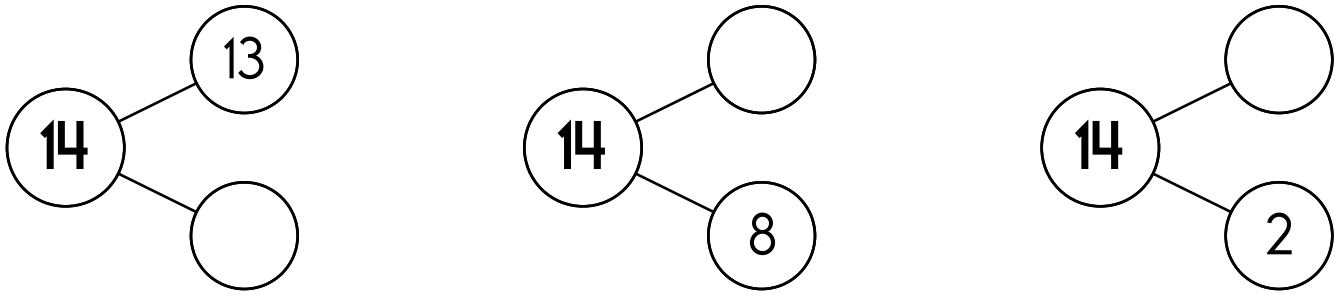

What numbers make 14?

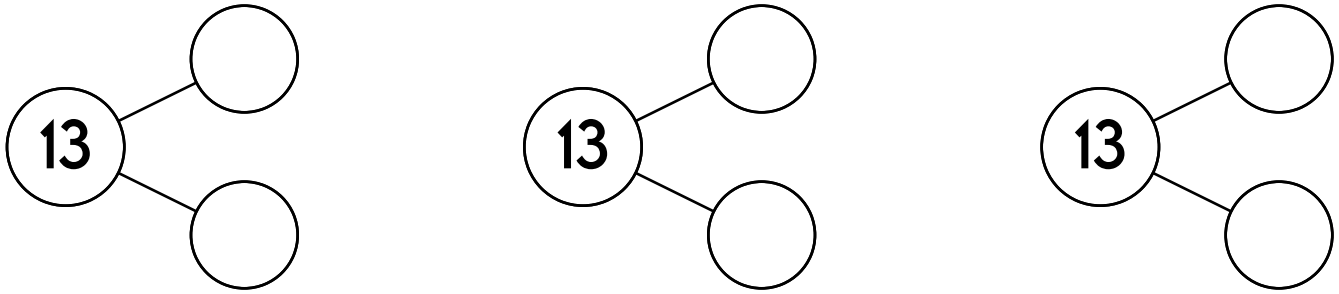

What numbers make 13?

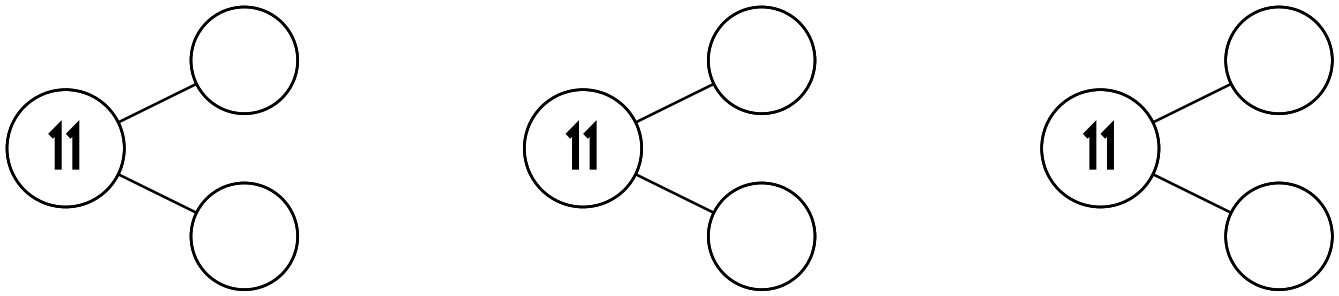

What numbers make 11?

Name: _____

Draw a slide of the shape by moving the shape 1 dot to the right and 2 dots up.

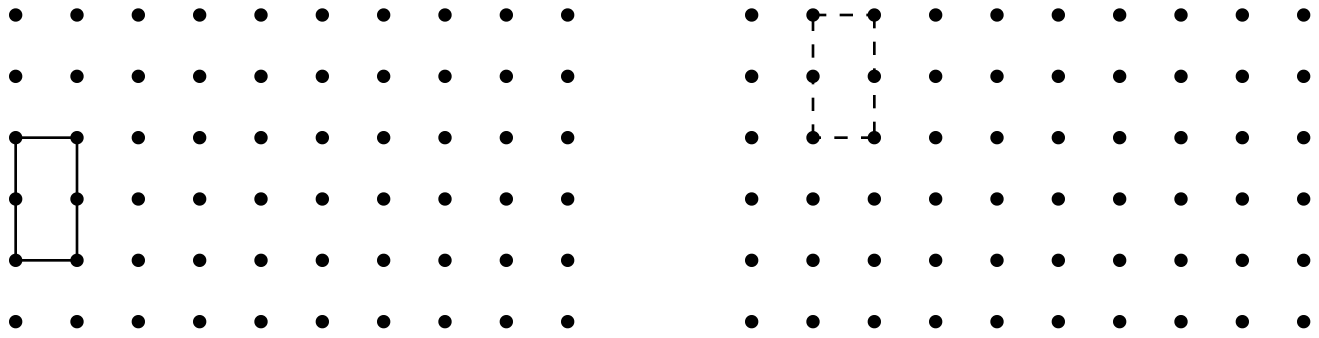

Draw a slide of the shape by moving the shape 3 dots to the right and 3 dots down.

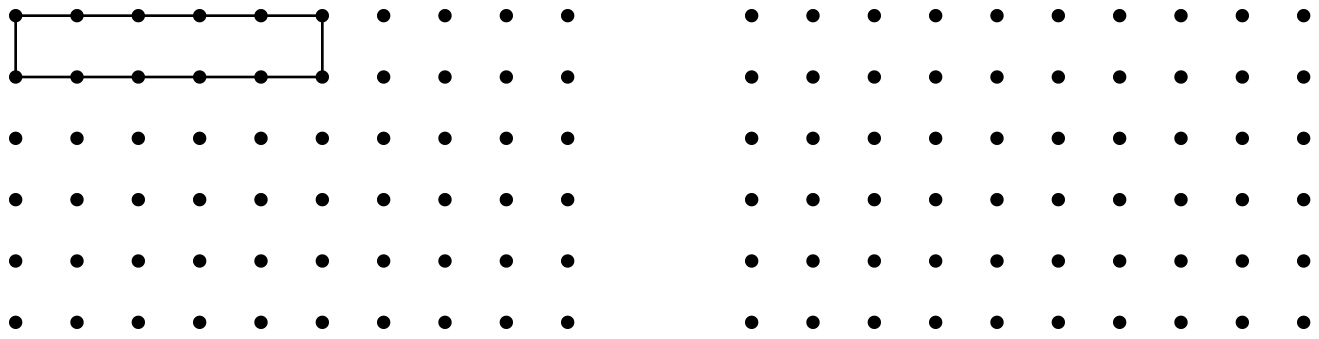

Draw a slide of the shape by moving the shape 3 dots to the right and 3 dots down.

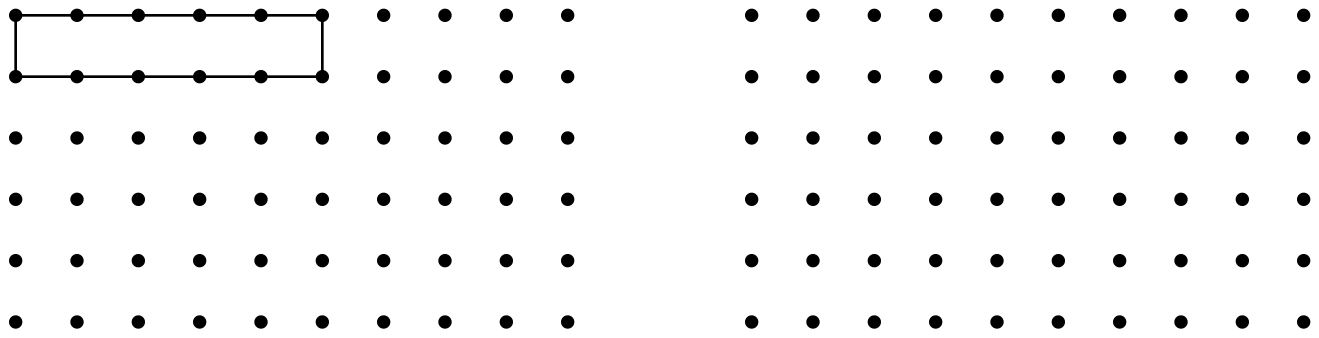

Name: _____

Complete the pattern.

20	25	30	35	40	45	50	_____
4	6	8	10	12	14	16	_____
5	6	7	8	9	10	11	_____
20	24	28	32	36	40	44	_____
20	25	30	35	40	45	50	_____
9	12	15	18	21	24	27	_____

Jenna read 12 books. Ava read 3 fewer books. How many books did Ava read?

What is the difference for 5 - 3?

○ 3 ○ 1 ○ 7 ○ 2

7 + 5

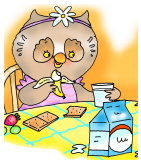

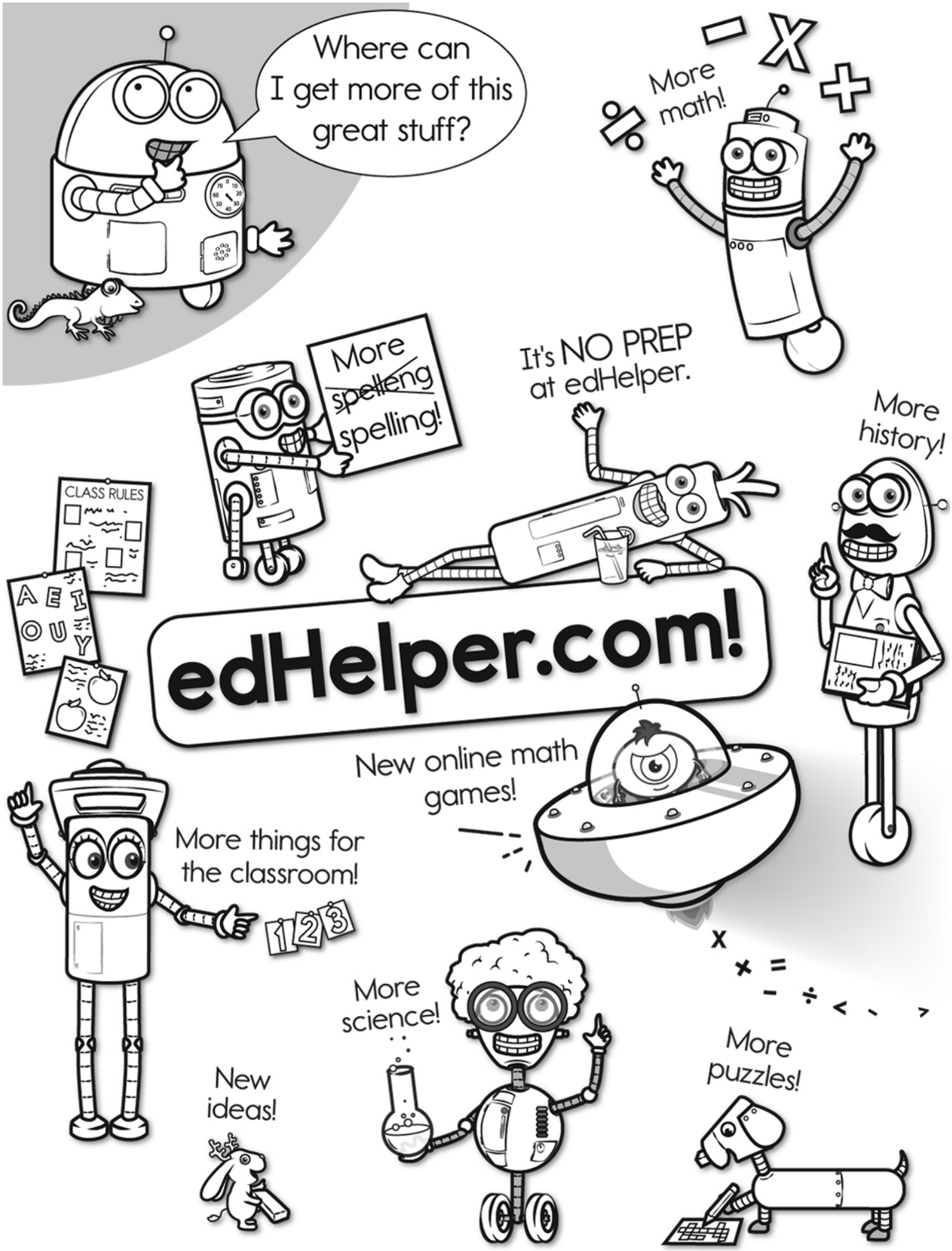

6 + 8

Where can I get more of this great stuff?
More math!
More spelleng spelling!
It's NO PREP at edHelper.
More history!
CLASS RULES
A E I O U Y
edHelper.com!
New online math games!
More things for the classroom!
1 2 3
More science!
More puzzles!
New ideas!

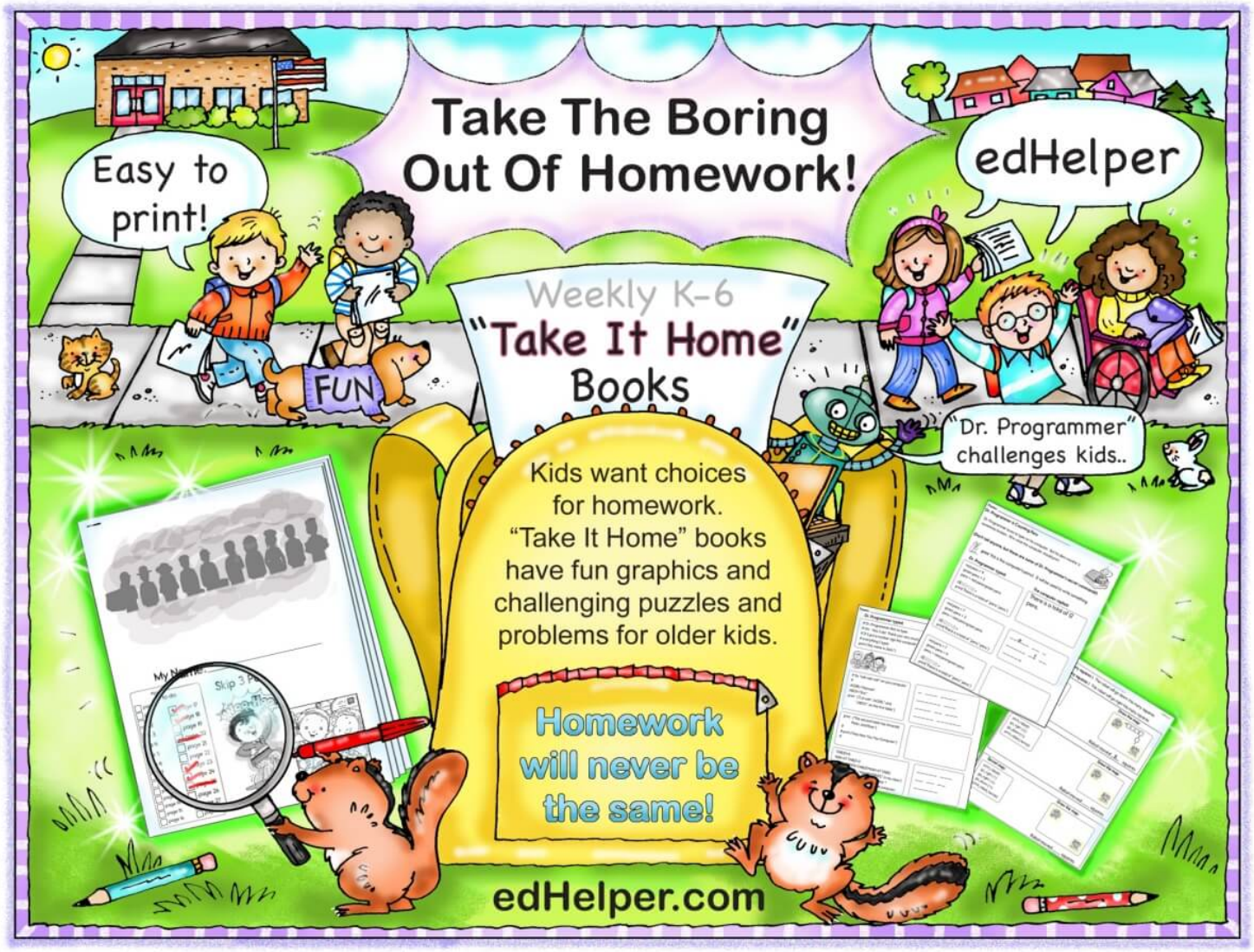
Take The Boring Out Of Homework!
Easy to print!
edHelper
Weekly K-6
"Take It Home" Books
FUN
"Dr. Programmer" challenges kids..
Kids want choices for homework. "Take It Home" books have fun graphics and challenging puzzles and problems for older kids.
Homework will never be the same!
edHelper.com