Name: _____

E, G, I, K, M, O, _____, S,

U, W, Y

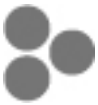

How many?

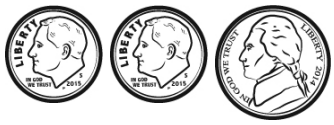

How much is this?

Circle the even numbers.

6 92 15

8 23 31

37 164 979

2 tens + 0 ones

Draw a rectangle that is about 1 cm long on each side. Do not use a ruler. Just guess!

What is ten more than 75?

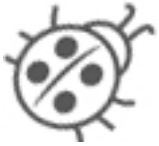

How many dots on the bug?

6, 8, 10, 12, 14, 16, _____,

20

Circle the fourth number.

D, 3, 8, F, Z, 5, 9, B, R, 8,
6, A, X, 5, D, 2, B

Circle the fifth letter.

4, 2, X, 6, D, A, 3, 9, 8,
B, Z, R, 3, 6, F, 2, B

10, 12, 14, 16, 18, 20, _____,

24

Name: _____

Only use a pencil to write the numbers on the blank lines. You do not need any scrap paper! Solve it in your head. If you forget a number, then start over. Cool, huh?

Mental Math

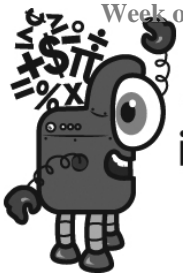

= Do it in your head!

imagine 8 in your head double it Write the number. ____ ____ A B	imagine 8 in your head add 3 add 5 Write the number. ____ ____ C D	imagine 2 in your head add 6 subtract 2 Write the number. ____ E	imagine 7 in your head double it subtract 3 Write the number. ____ ____ F G

What is the sum?

A + B + C + D + E + F + G

____ ____

Wow! Great job! That's the answer, but do you know how to SPELL the number?

____ ____ ____ n ____ y - t ____ ____

3 before 17 _____	5 after 16 _____	7 before 15 _____
1 before 16 _____	2 after 13 _____	6 before 11 _____
4 before 13 _____	6 after 12 _____	5 before 19 _____
8 before 12 _____	8 after 11 _____	2 before 14 _____

Name: _____

1 + 8 =	7 + 3 =	3 + 8 =	9 + 3 =	6 + 3 =	4 + 9 =	3 + 2 =	4 + 5 =	7 + 7 =
9 + 6 = □5	□ + 5 = 12	□ + 7 = 9	1 + □ = 4	□ + 9 = 16	6 + 5 = □1	7 + □ = 13	3 + 5 = 8	6 + □ = 8
6 + 7 =	8 + 5 =	5 + 5 =	7 + 8 =	1 + 1 =	2 + 2 =	5 + 6 =	2 + 3 =	5 + 2 =
8 + 2 = □0	1 + □ = 8	4 + □ = 8	□ + 8 = 14	1 + 4 = 5	□ + 8 = 12	4 + □ = 10	5 + □ = 13	□ + 6 = 12
3 + 6 =	5 + 7 =	2 + 9 =	4 + 2 =	2 + 6 =	1 + 6 =	9 + 8 =	4 + 7 =	8 + 8 =
3 + 1 = 4	4 + 1 = 5	2 + □ = 7	□ + 1 = 6	6 + 9 = □5	9 + 2 = □1	□ + 3 = 7	□ + 5 = 14	8 + □ = 11

Name: _____

Hannah made 10 cookies. She gave 7 cookies to her best friend. How many cookies are left?

It takes 2 minutes to cook one pancake. How many minutes does it take to cook 3 pancakes?

Jacob loved to laugh. He liked to make his friends laugh. He had a book of jokes. There were 14 jokes about horses, 7 about cats, 12 about dogs, and 30 about other animals. How many jokes were there in all?

Leilani put 15 slices of pineapple in a bowl. She ate two slices. Her sister ate three slices. How many slices of pineapple were left?

Add 1 or 10.

16	49	33	26	45

Write the missing days of the week.

Friday, _____, Sunday

Tuesday, _____, Thursday

Write the missing sign.

7 ___ 1 = 8

9 + 8 = ☐

three

word root **di** can mean **away or apart** **digress, digression**

Name: _____

+	8			1
3	11 3 + 8	3 + ___	9 3 + ___	3 + 1
6	6 + 8	7 6 + ___	6 + ___	7 6 + 1
3	3 + 8	4 3 + ___	3 + ___	4 3 + 1
8	8 + 8	8 + ___	14 8 + ___	8 + 1

Complete the pattern.

5 5 0 5 5 0 5 5 ____ ____ ____ ____

Count by 2s.

9 ____ 13

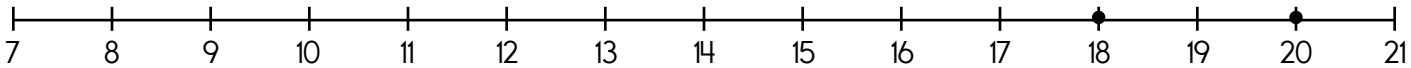

18 + _____ = 20

Which shows a way to take apart 7?

○ 7 - 6 = 1 ○ 8 - 0 = 8

○ 8 - 7 = 1

Which shows a way to make 11?

○ 2 + 5 ○ 7 + 4

○ 7 + 7 ○ 6 + 3

7 + 0 = _____

○ 7 ○ 5 ○ 2

word root **cent** can mean **hundred** **centennial**

Name: _____

There were 7 clowns in the circus. There were 4 happy clowns. The rest were sad. How many clowns were sad?	Maria wrote seven poems. Jason wrote five poems. How many more poems did Maria write?	Anne has seven bathing suits. Only two of them are red. How many are not red?

across →

2. 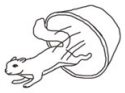 ___u___

4. 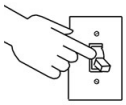 ___ff

down ↓

1. 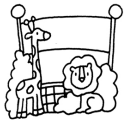 zo___

3. 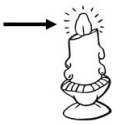 h___ ___

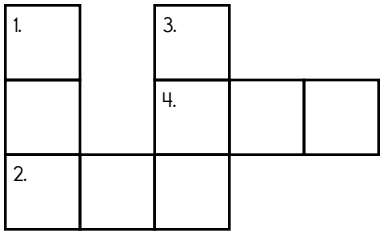

The worm grew very long.

The worm grew very long.

Name: _____

Trace and write.

light light

1 2 3 4 5 6 7 8 9 10 11 12 13 14 15

3

1 2 3 4 5 6 7 8 9 10 11 12 13 14 15

Write the beginning letter.

b p g ___uck

j u f ___ly

c i f ___ast

Complete the pattern.

O T O T O T O T

Name: _____

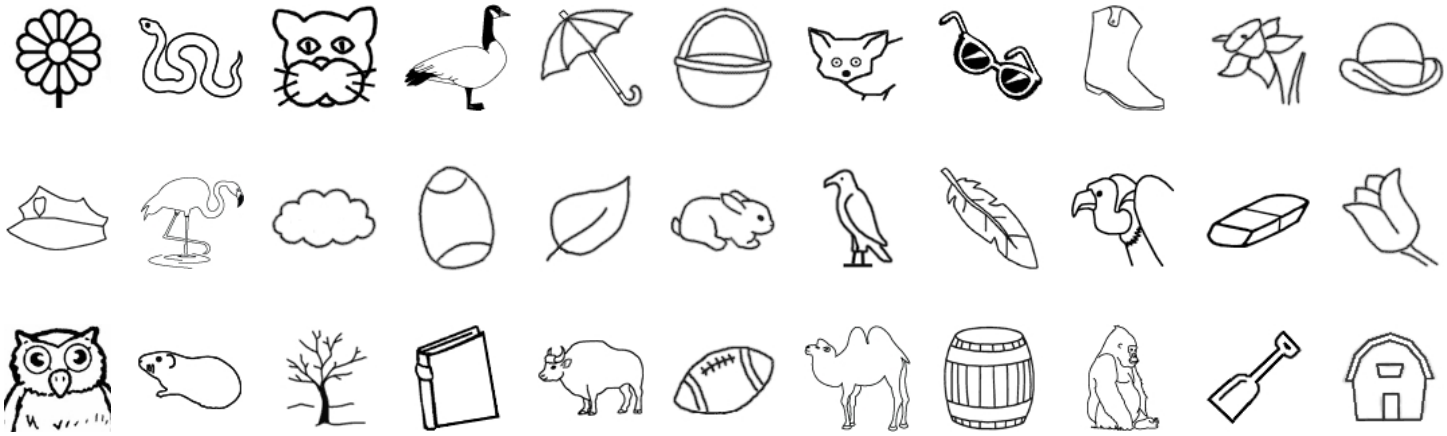

← left → right ↑ above ↓ below

From 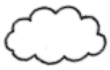 go → go → go ↑ go → go ↓ go → go ←

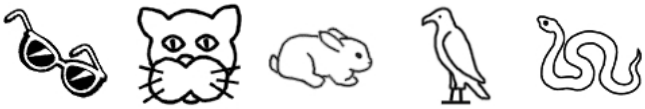

Where are you?

From 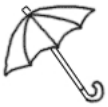 go ← go → go ↓ go ↓ go → go → go →

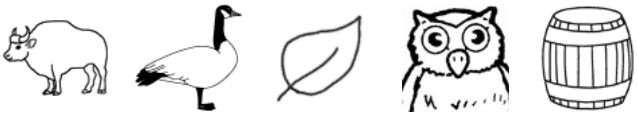

Where are you?

From 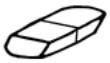 go → go ↓ go ← go ↑ go ↑ go ↓ go →

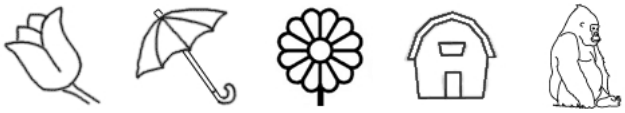

Where are you?

Name: _____

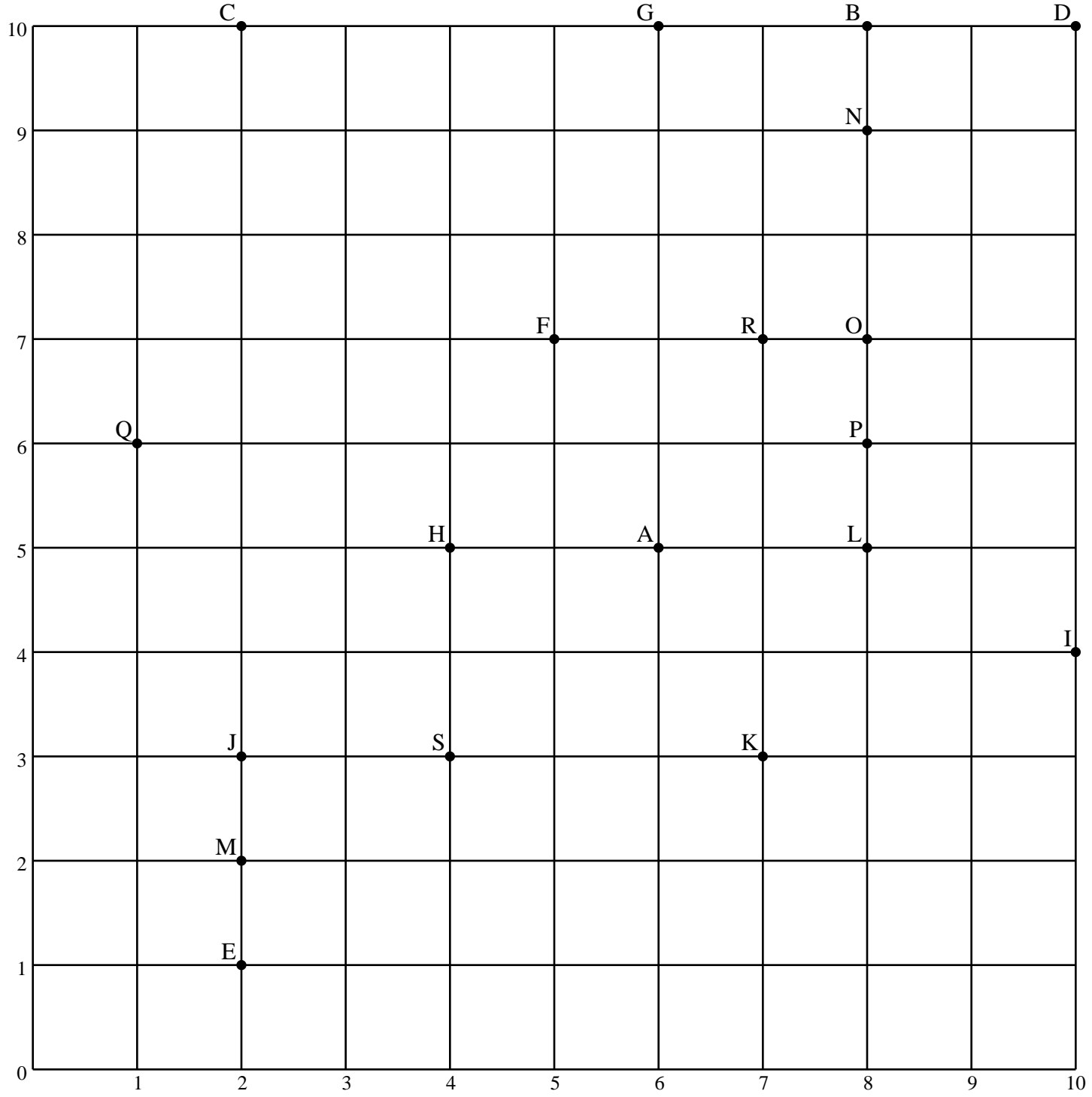

Write the distance (in units) for each line segment on the coordinate grid.

$\overline{CM}$ 8 $\overline{BD}$ _____ $\overline{RF}$ _____

$\overline{SH}$ _____ $\overline{LN}$ _____ $\overline{GA}$ _____

Name: _____

Free choice writing:

Write the words into the boxes.

dog • stove • beat • both • and • few • river • like • her

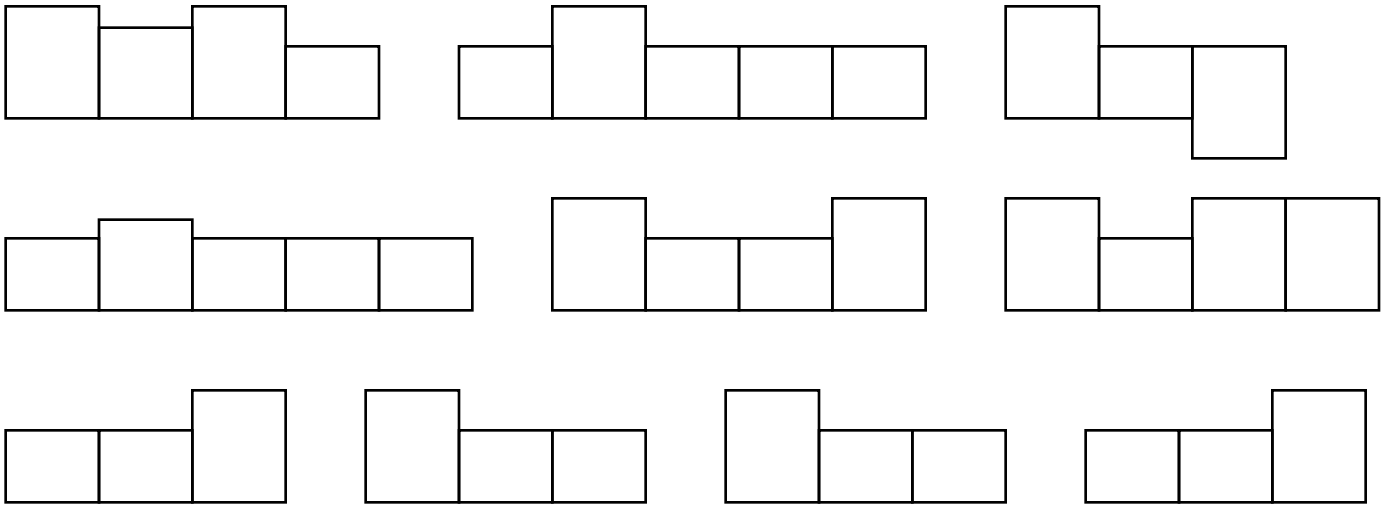

cut

word root **uni** can mean **one** **uniform, unilateral, unison**

Name: _____

I wish I could _____

_____

_____

_____ .

1	2	3	4	5	6	7	8	9	10

7 + 2 = _____

7 + 2 = _____

Draw ○

1	2	3	4	5	6	7	8	9	10

1 + 2 = _____

1 + 2 = _____

Draw □ and ○

1	2	3	4	5	6	7	8	9	10

8 + 2 = _____

8 + 2 = _____

Write the missing vowel.

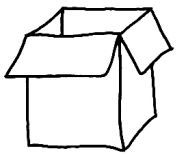

z o f

b___x

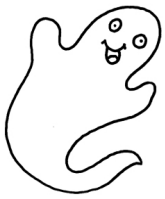

o r v

gh___st

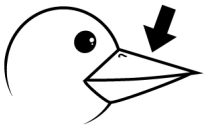

p e a

be___k

What is the difference for 8 - 2?

○ 2 ○ 6 ○ 0 ○ 4

Write the missing letter to spell **light**.

ligh_ li_ht l_ght

seven

nine

word root **act** can mean **drive or do** **actor, action**

Name: _____

Count by 10s.

10 , _____ , _____ , _____ , _____ , _____ , _____ , _____ , _____

Count by 10 minutes.

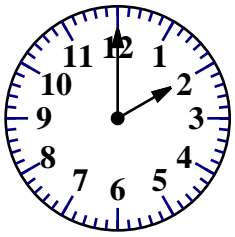
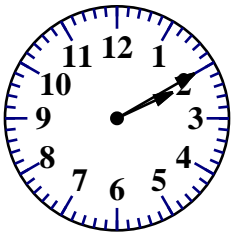
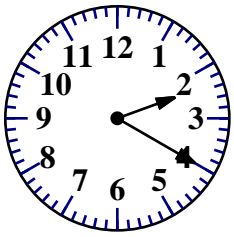
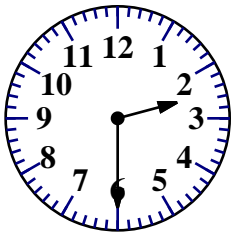
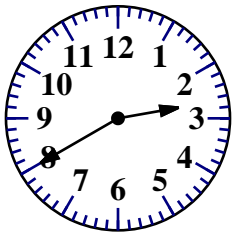

2:00 2:10 _____ _____ _____

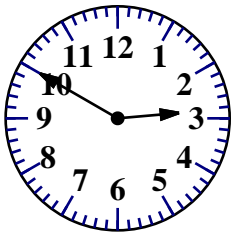
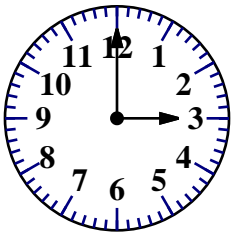
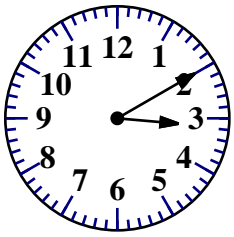
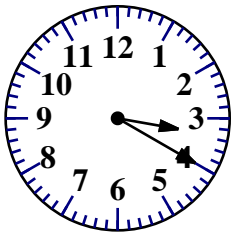
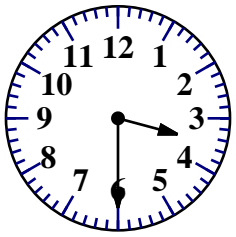

_____ _____ _____ _____ _____

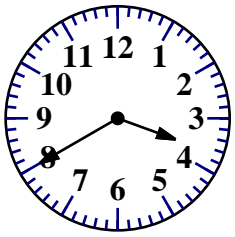
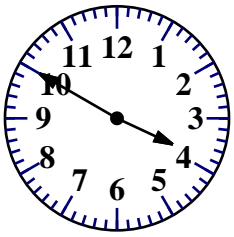
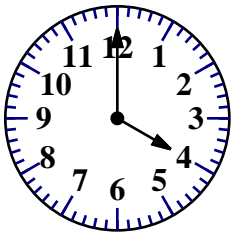
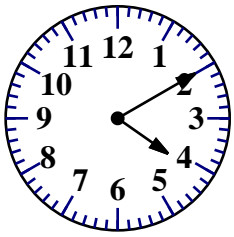
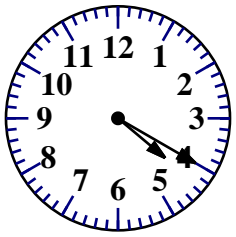

_____ _____ _____ _____ _____

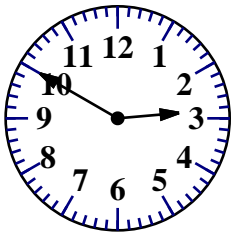

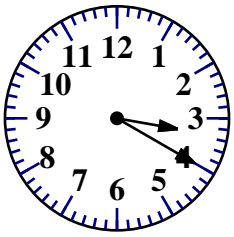

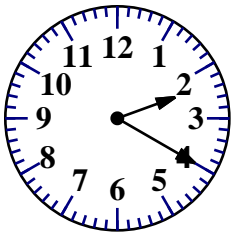

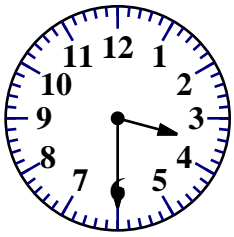

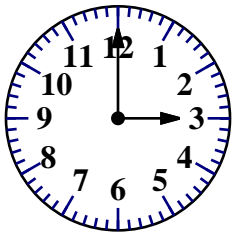

The clocks have been mixed up. Write the time.

_____ _____ _____ _____ _____

Name: _____

Complete the pattern.

2 4 6 8 10 12 14 _____

3 6 9 12 15 18 21 _____

4 8 12 16 20 24 28 _____

1 2 3 4 5 6 7 _____

2	5	3	8	4	3	7	9	2
+ 3	+ 9	+ 3	+ 5	+ 4	+ 4	+ 9	+ 1	+ 6

9, _____, 13, 15, 17, 19, 21, 23

5 + 1 = ___

6 + 1 = ___

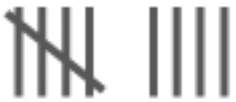

How many?

Subscribe to Get Answer Keys

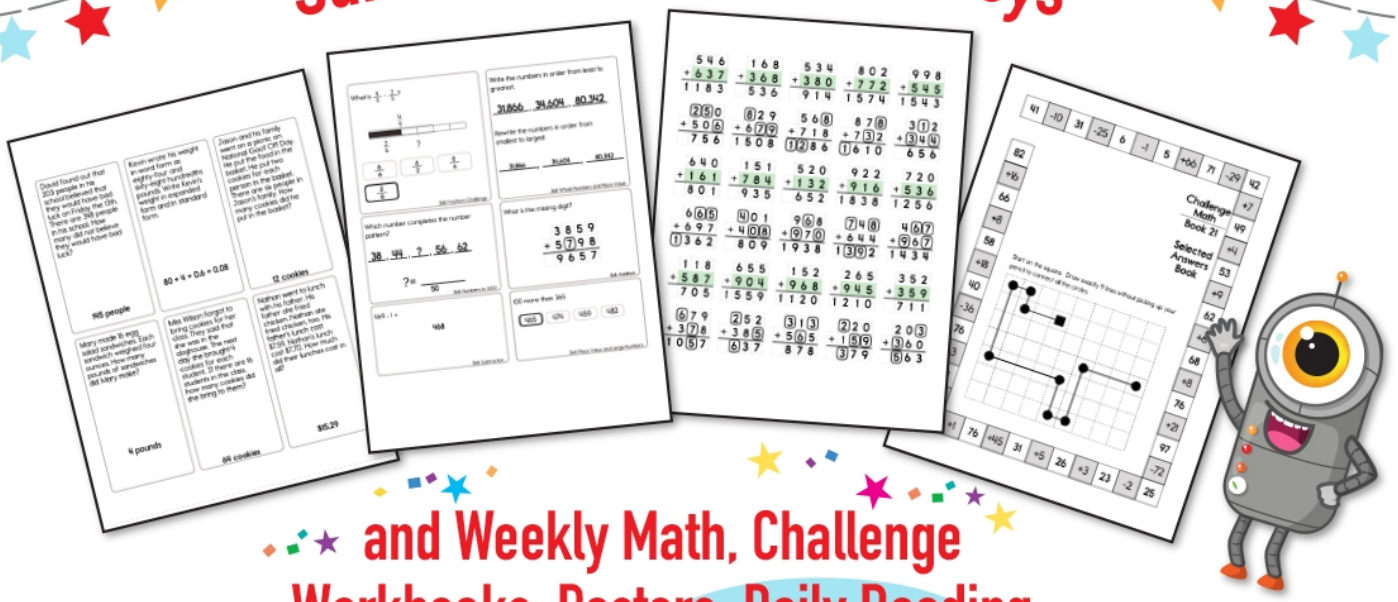

and Weekly Math, Challenge Workbooks, Posters, Daily Reading, and so much more!

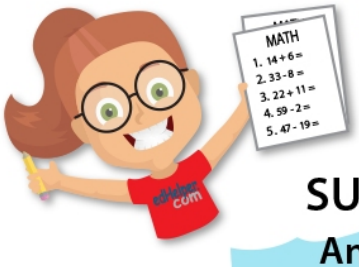

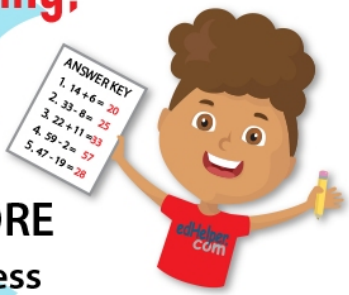

SUBSCRIBE TO RECEIVE EVEN MORE

Answer Keys • Effective Activities • Access to as many printables as you need!

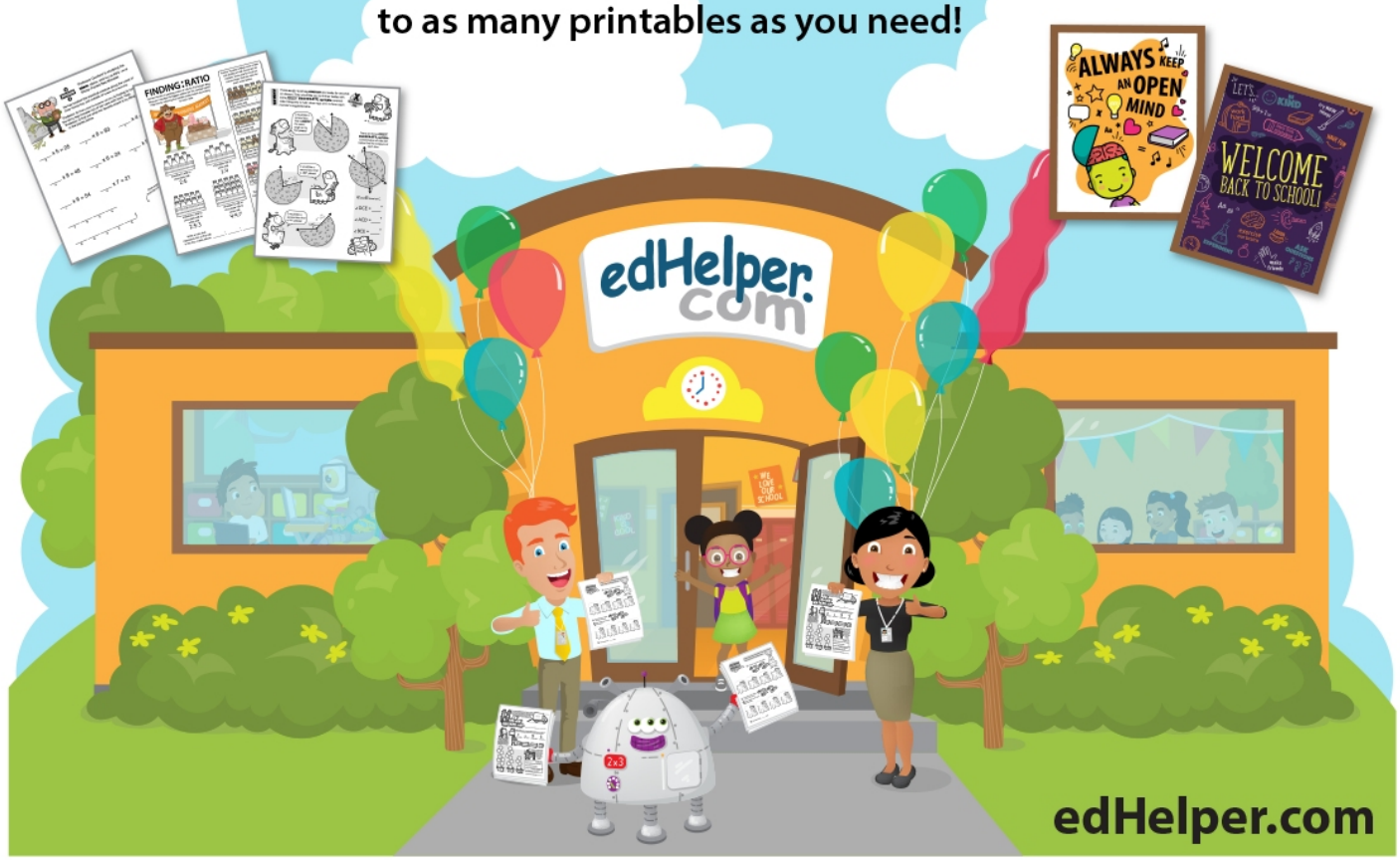

edHelper.com

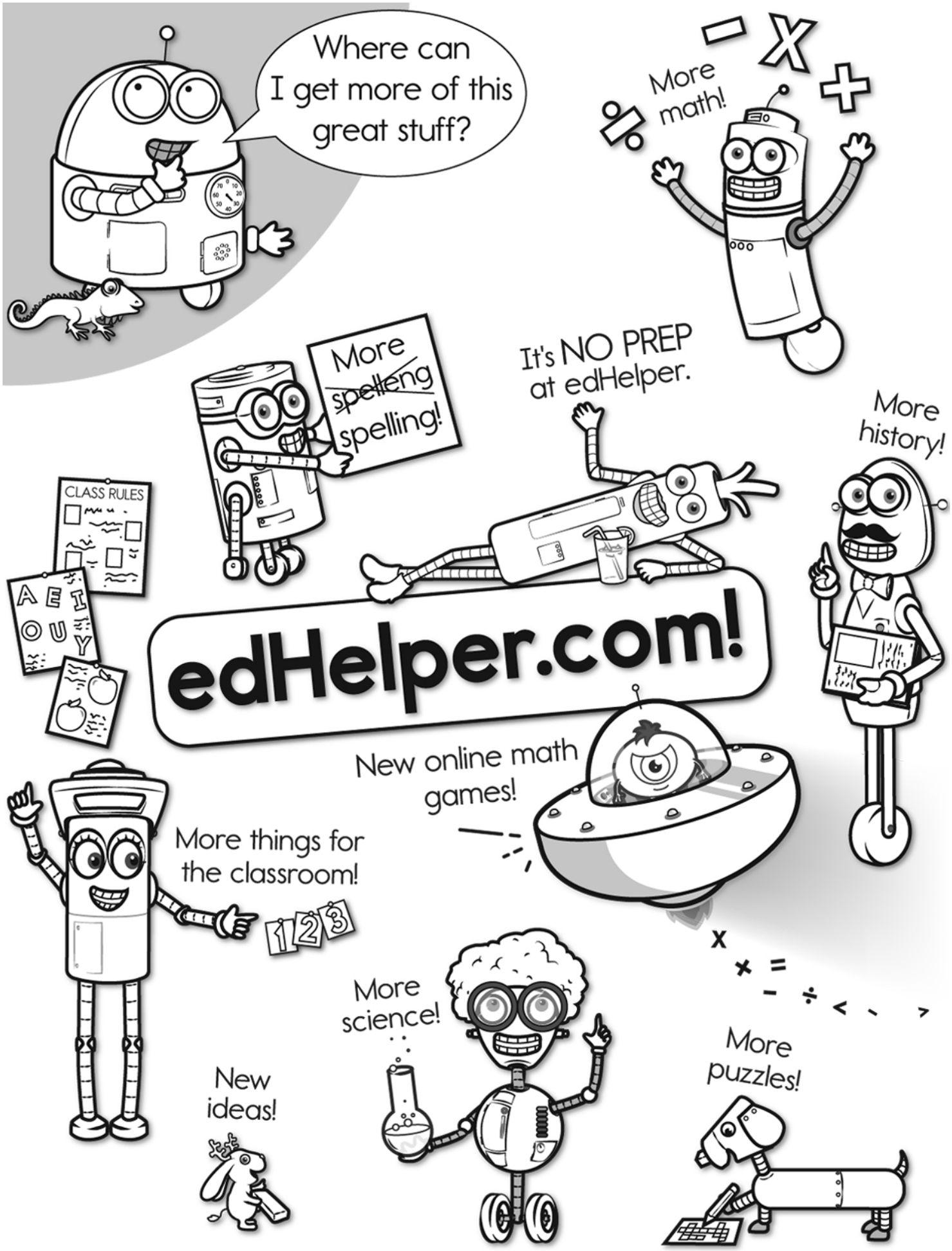
Where can I get more of this great stuff?
More math!
More spelleng spelling!
It's NO PREP at edHelper.
More history!
CLASS RULES
A E I O U Y
edHelper.com!
New online math games!
More things for the classroom!
1 2 3
More science!
More puzzles!
New ideas!

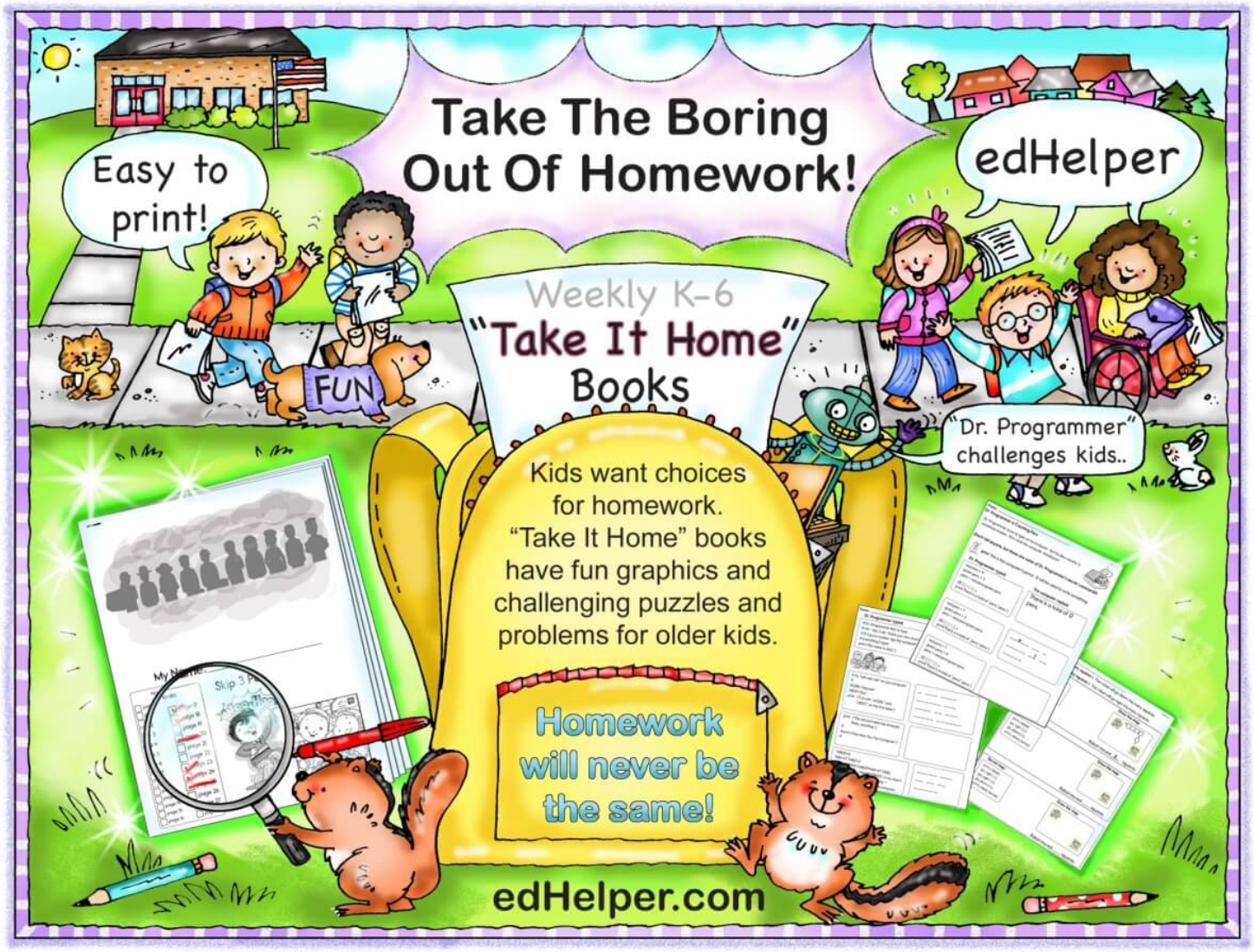
Take The Boring Out Of Homework!
Easy to print!
edHelper
Weekly K-6
"Take It Home" Books
FUN
"Dr. Programmer" challenges kids..
Kids want choices for homework. "Take It Home" books have fun graphics and challenging puzzles and problems for older kids.
Homework will never be the same!
edHelper.com